www.PapaCambridge.com

Cambridge International Examinations
Cambridge International General Certificate of Secondary Education

COMBINED SCIENCE **0653/11**

Paper 1 Multiple Choice **May/June 2014**

45 minutes

Additional Materials: Multiple Choice Answer Sheet
Soft clean eraser
Soft pencil (type B or HB is recommended)

READ THESE INSTRUCTIONS FIRST

Write in soft pencil.
Do not use staples, paper clips, glue or correction fluid.
Write your name, Centre number and candidate number on the Answer Sheet in the spaces provided unless this has been done for you.
DO **NOT** WRITE IN ANY BARCODES.

There are **forty** questions on this paper. Answer **all** questions. For each question there are four possible answers **A**, **B**, **C** and **D**.
Choose the **one** you consider correct and record your choice in **soft pencil** on the separate Answer Sheet.

Read the instructions on the Answer Sheet very carefully.

Each correct answer will score one mark. A mark will not be deducted for a wrong answer.
Any rough working should be done in this booklet.
A copy of the Periodic Table is printed on page 20.
Electronic calculators may be used.

This document consists of **19** printed pages and **1** blank page.

IB14 06_0653_11/5RP
© UCLES 2014

CAMBRIDGE
International Examinations

[Turn over

www.PapaCambridge.com

1 What are characteristics of all living organisms?

A reproduction, nutrition, growth and sensitivity

B respiration, nutrition, digestion and photosynthesis

C respiration, nutrition, digestion and transpiration

D sensitivity, respiration, growth and photosynthesis

2 What causes oxygen to diffuse into the blood from an alveolus in the lungs?

A The oxygen concentration in the alveolus is higher than in the atmosphere.

B The oxygen concentration in the alveolus is lower than in the blood.

C The oxygen concentration in the atmosphere is higher than the carbon dioxide concentration.

D The oxygen concentration in the blood is lower than in the alveolus.

3 Which statements about enzymes are correct?

1 Their activity is always increased at a higher temperature.

2 Their activity is affected by the pH of the solution they are in.

3 They are carbohydrates.

4 They function as biological catalysts.

A 1, 2 and 3 **B** 1, 3 and 4 **C** 1 and 4 **D** 2 and 4

4

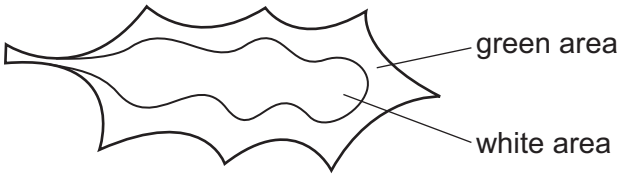

The diagram shows a leaf from a plant kept in the dark for 48 hours.

Which colours will be obtained if the leaf is then tested for starch with iodine solution?

	green area	white area
A	blue-black	blue-black
B	blue-black	brown
C	brown	blue-black
D	brown	brown

© UCLES 2014

www.PapaCambridge.com

5

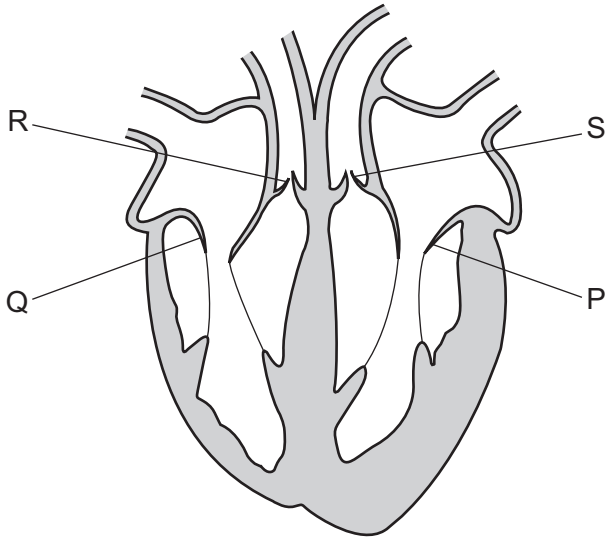

The diagram shows a section through the human heart. The four heart valves are la[illegible] R and S.

Which valves are open when the atria contract?

	P	Q	R	S
A	✓	✓	✗	✗
B	✓	✗	✓	✗
C	✗	✓	✗	✓
D	✗	✗	✓	✓

key
✓ = valve open
✗ = valve closed

6 In which physical state is water when it is absorbed and when it is lost by a plant?

	absorbed	lost
A	liquid	liquid
B	liquid	vapour
C	vapour	liquid
D	vapour	vapour

7 Which equation represents aerobic respiration?

A carbon dioxide + glucose → oxygen + water

B carbon dioxide + water → glucose + oxygen

C glucose + oxygen → carbon dioxide + water

D glucose + water → carbon dioxide + oxygen

© UCLES 2014

www.PapaCambridge.com

8

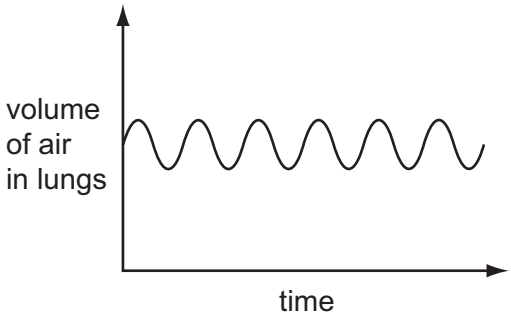

The graph shows the changes in volume of air in a person's lungs while at rest.

The person runs a race.

Which graph shows the changes in the volume of air immediately after the person finishes the race? All five graphs use the same scales.

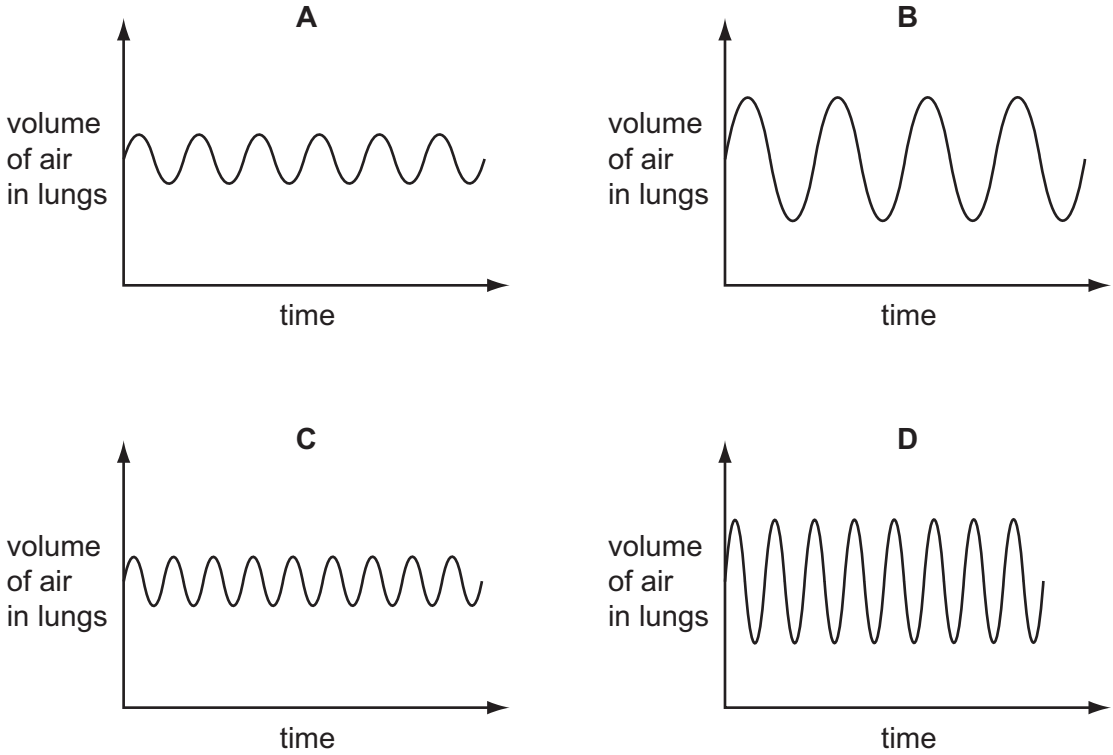

9 Which situation is most likely to cause an increase in the secretion of adrenaline?

A A person eats a meal rich in glucose.

B A person is awoken suddenly by thunder and lightning.

C A person's blood glucose level decreases because they have not eaten.

D A person's pulse rate falls while they are asleep.

© UCLES 2014

www.PapaCambridge.com

10

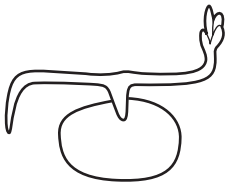

diagram 1

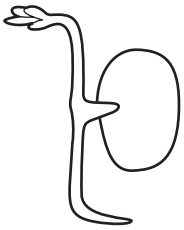

diagram 2

Diagram 1 shows a growing seedling after the first few days' growth.

The seedling was then rotated, held in the position shown in diagram 2 and placed in the d three days.

What is the shape of the seedling three days later?

A

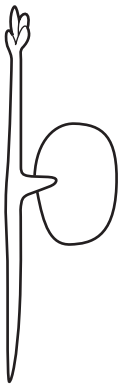

B

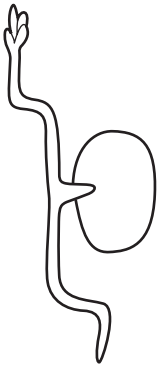

C

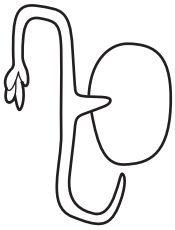

D

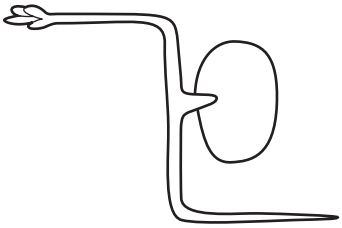

11 What is the function of the sepals in most insect-pollinated plants?

A to attract insects with colour

B to make nectar

C to manufacture pollen

D to protect flower buds

© UCLES 2014

www.PapaCambridge.com

12

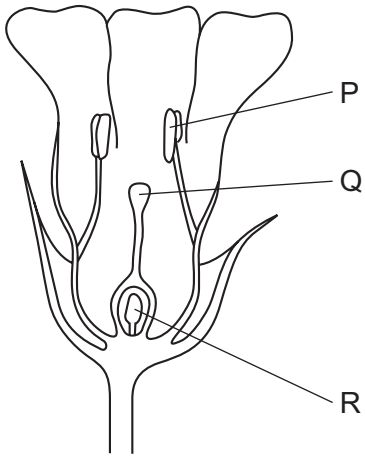

The diagram shows a section through a flower.

Where are the male and female gametes (sex cells) made?

	male gametes	female gametes
A	P	Q
B	P	R
C	Q	P
D	Q	R

13 Which process absorbs carbon dioxide from the atmosphere?

A combustion

B decay

C photosynthesis

D respiration

14 The table shows the formulae of three substances.

substance	formula
methane	CH_4
water	H_2O
oxygen	O_2

Which statement is correct?

A Methane is made from five types of atom.

B Methane, water and oxygen are molecules.

C Only methane and water are molecules.

D Oxygen is made from two types of atom.

© UCLES 2014

www.PapaCambridge.com

15

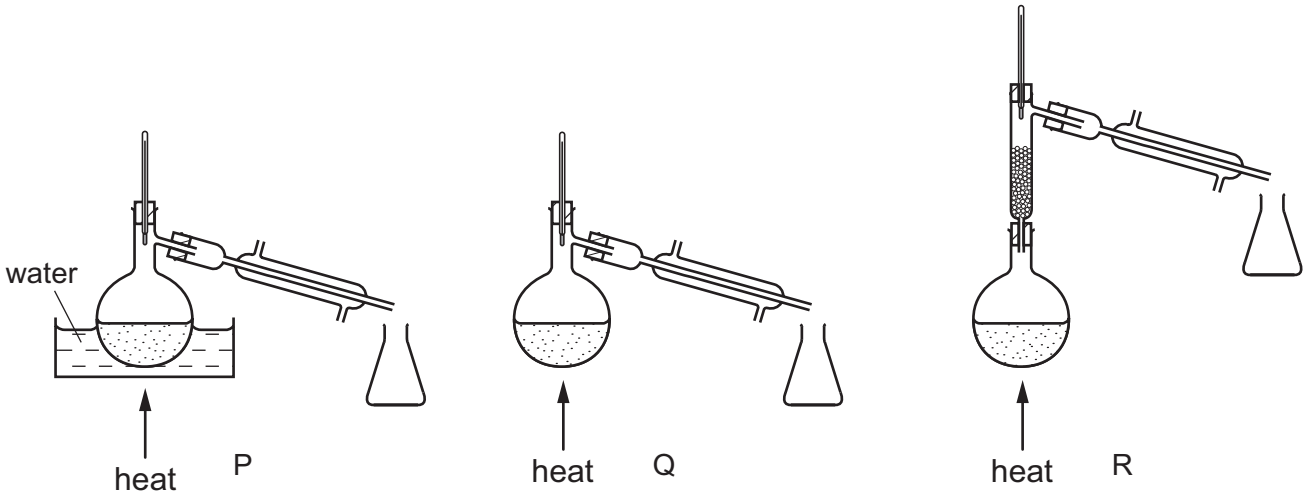

A mixture contains two liquids.

One liquid has a boiling point of 120 °C and the other boils at 160 °C.

They are separated by fractional distillation.

Which apparatus is used to separate the two liquids?

A P and Q **B** P only **C** Q only **D** R only

16

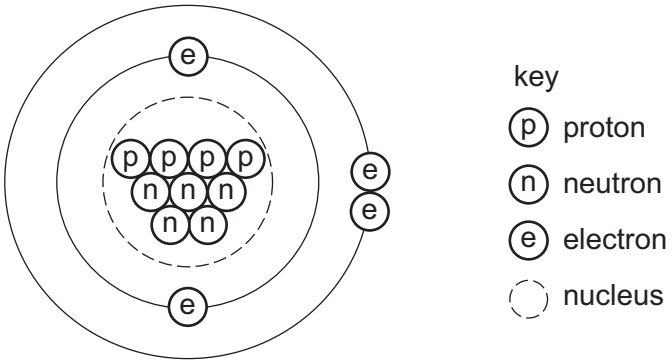

The diagram represents an atom.

What is the nucleon number of this atom?

A 2 **B** 4 **C** 9 **D** 13

© UCLES 2014

www.PapaCambridge.com

17 Sodium and fluorine react together violently to form sodium fluoride.

$$2Na + F_2 \rightarrow 2NaF$$

Which changes occur to each atom when sodium and fluorine react together?

	sodium atom	fluorine atom
A	gains one electron	loses two electrons
B	gains two electrons	loses one electron
C	loses one electron	gains one electron
D	loses two electrons	gains two electrons

18 The formula of the hydrocarbon octane is C_8H_{18}.

What are the products of complete combustion of octane?

A carbon and hydrogen

B carbon and water

C carbon dioxide and water

D carbon monoxide and water

19 A molecule of phosphoric acid contains three hydrogen atoms, one phosphorus atom and four oxygen atoms.

What is the formula of this molecule?

A H_3PO_4 **B** $H_3(PO)_4$ **C** $3HPO_4$ **D** $3HP_4O$

© UCLES 2014

www.PapaCambridge.com

20

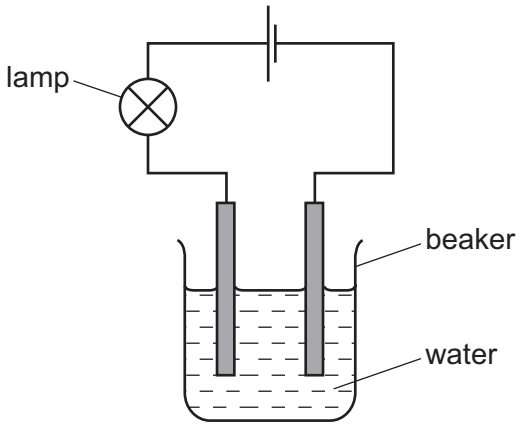

The apparatus shown is used to test a property of compound R.

The lamp does not light when the beaker contains pure water.

When compound R is dissolved in the water, the lamp lights.

Which statements about R are correct?

	type of bonding	elements of compound R
A	covalent	a metal and a non-metal
B	covalent	non-metals only
C	ionic	non-metals only
D	ionic	a metal and a non-metal

21

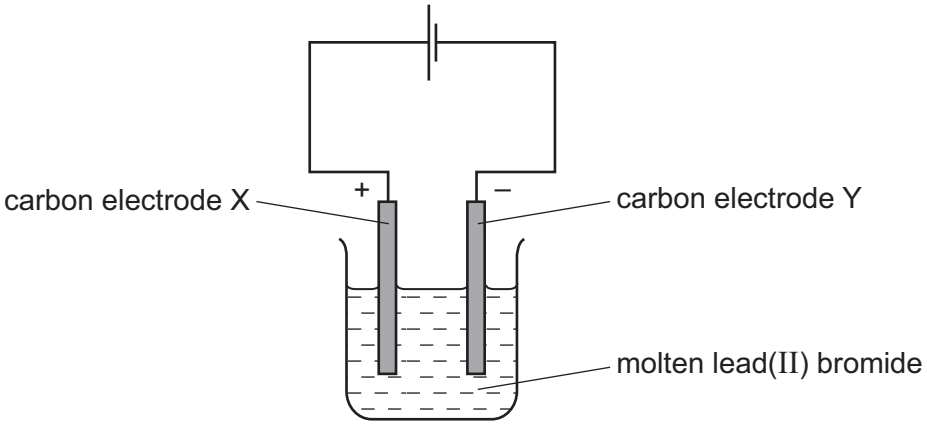

The diagram shows the electrolysis of molten lead(II) bromide.

Which statement is correct?

A Bromine is formed at electrode Y.

B Hydrogen is formed at electrode X.

C Lead is formed at electrode Y.

D Oxygen is formed at electrode X.

© UCLES 2014

www.PapaCambridge.com

22 Limestone chips react with hydrochloric acid.

Which change decreases the speed of the reaction?

A adding a catalyst

B decreasing the temperature

C increasing the concentration of hydrochloric acid

D using limestone powder

23 Which substance does **not** react with dilute hydrochloric acid to form copper(II) chloride?

A copper

B copper carbonate

C copper hydroxide

D copper oxide

24

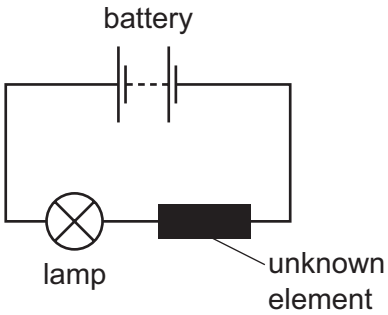

An unknown element is tested using the apparatus shown.

The lamp did not light.

Which statement about the element is correct?

A It is a Group I metal.

B It is an alloy.

C It is a non-metal.

D It is a transition element.

© UCLES 2014

www.PapaCambridge.com

25 Magnesium can be used to extract iron from iron(III) oxide, Fe_2O_3 to give magnesium oxide and iron.

The equation for the reaction is shown.

$$2Mg + Fe_2O_3 \rightarrow Mg_2O_3 + 2Fe$$

Why is magnesium used in this reaction?

A It is less reactive than iron and oxidises iron(III) oxide.

B It is less reactive than iron and reduces iron(III) oxide.

C It is more reactive than iron and oxidises iron(III) oxide.

D It is more reactive than iron and reduces iron(III) oxide.

26

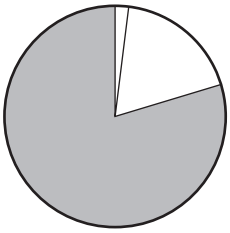

The diagram shows the composition of air.

Which gas is shown by the shaded part?

A carbon dioxide

B nitrogen

C noble gases

D oxygen

27 Which statement describes a hydrocarbon?

A a compound that burns to form carbon dioxide and hydrogen

B a compound that contains carbon and hydrogen only

C a compound that only contains ionic bonds

D a compound that reacts easily with metals

© UCLES 2014

www.PapaCambridge.com

28

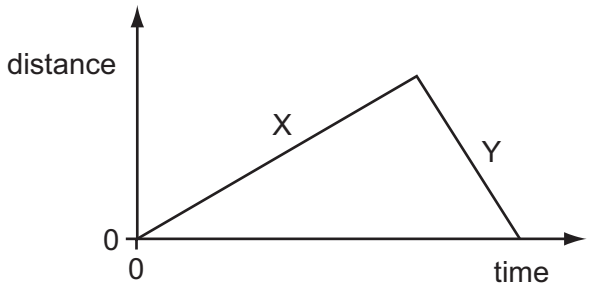

The distance / time graph shows the motion of a car.

Which row describes the speed of the car in section X and the speed of the car in section Y of the graph?

	speed in section X	speed in section Y
A	constant	constant
B	constant	decreasing
C	increasing	constant
D	increasing	decreasing

29

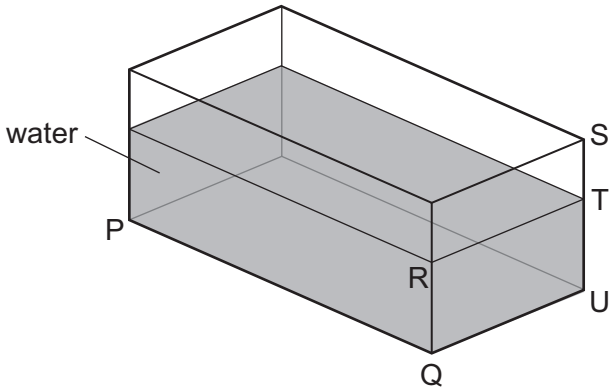

A glass tank contains some water.

Only the length PQ and the width QU of the tank are known.

Which other distance must be known to calculate the volume of the water?

A RT **B** ST **C** SU **D** TU

© UCLES 2014

www.PapaCambridge.com

30 A worker on a building site lifts a heavy concrete block onto a lorry. He then lifts a lighter block the same distance in the same time.

Which row about the work done and the power exerted is correct?

	work done in lifting the blocks	power exerted by worker
A	less for the lighter block	less for the lighter block
B	less for the lighter block	the same for both blocks
C	more for the lighter block	more for the lighter block
D	the same for both blocks	more for the lighter block

31

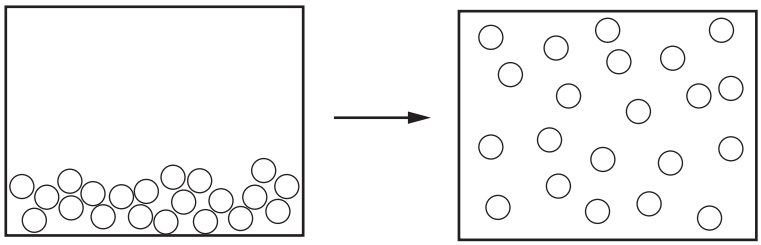

The diagram shows how the arrangement of the atoms in a substance changes during a change of state.

Which change of state is shown?

A gas to liquid

B liquid to gas

C liquid to solid

D solid to liquid

© UCLES 2014

www.PapaCambridge.com

32

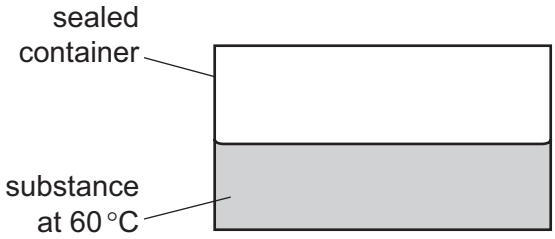

A substance has a melting point of -114 °C and a boiling point of 79 °C. Some of the [illegible] placed in a container that is then sealed.

The substance and the sealed container are kept at a temperature of 60 °C for several hours.

In which state or states is the substance after this time?

A solid only

B solid and liquid

C liquid only

D liquid and gas

© UCLES 2014

www.PapaCambridge.com

33 A solar panel is used to heat water. The hot water is then stored in a water tank. Wa[illegible]n the water tank is returned to the solar panel for further heating when the water cools. T[illegible] pump to move the hot water to the water tank and the cooler water back to the panel.

Which arrangement enables the hot water from the solar panel to move freely to the water ta[illegible] and the cooler water to return to the solar panel?

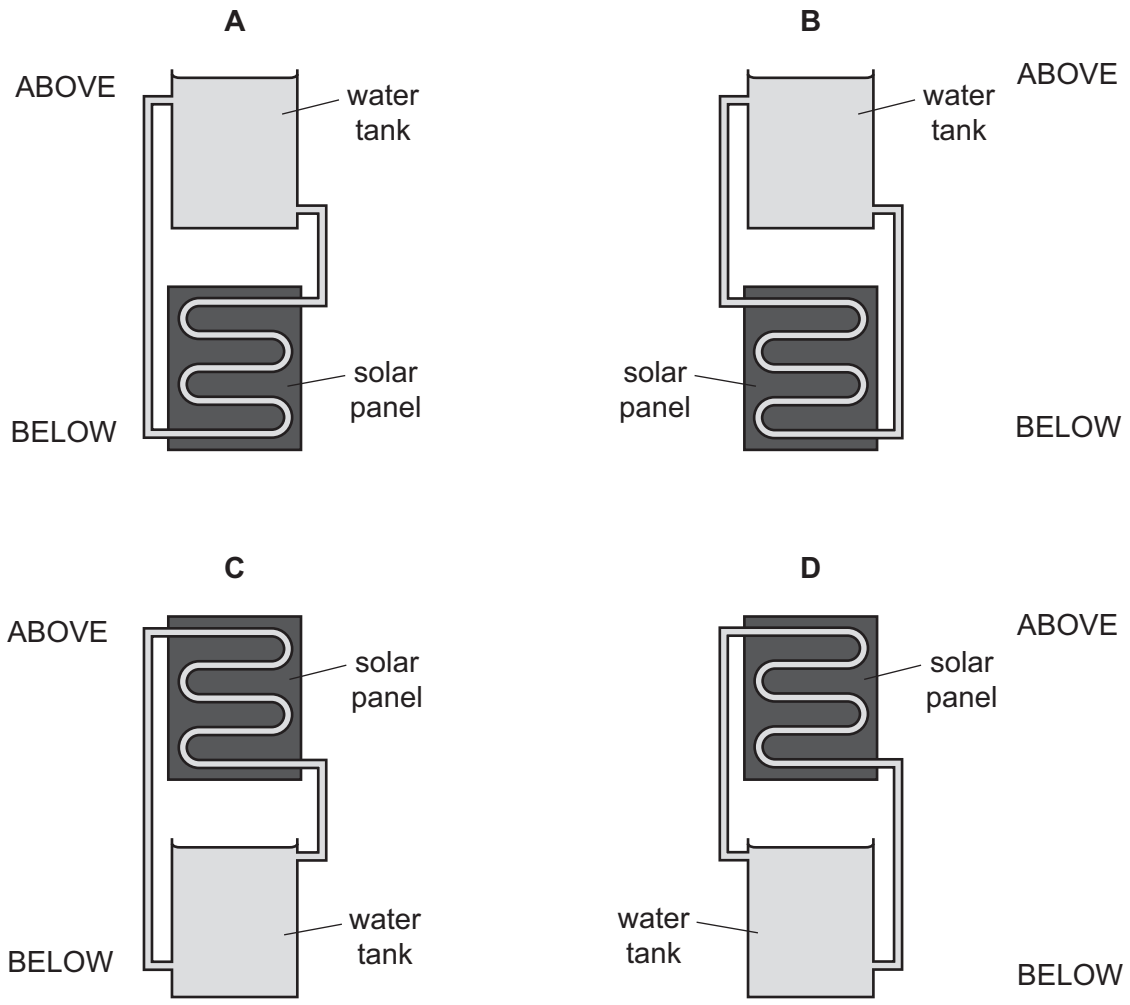

34

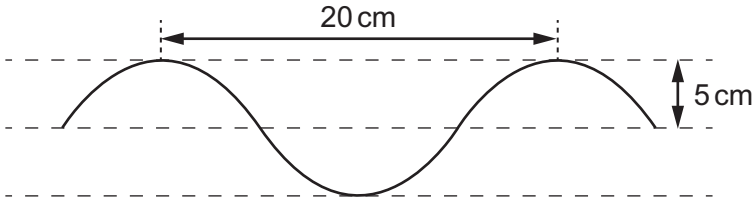

The diagram shows a section of a rope.

Four waves pass along the rope every second.

Each wave travels 80 cm in one second.

What is the speed of the wave?

A 4.0 cm / s **B** 5.0 cm / s **C** 20 cm / s **D** 80 cm / s

© UCLES 2014

www.PapaCambridge.com

35

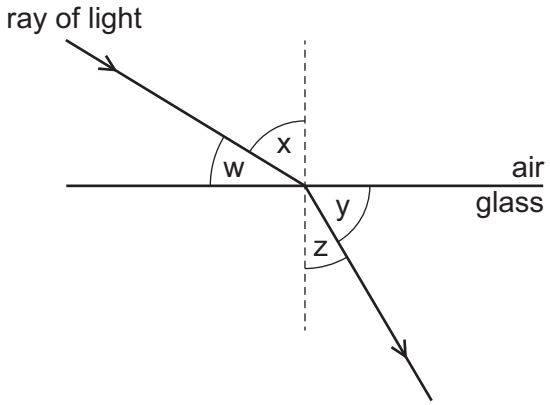

The diagram shows a ray of light passing from air into glass.

Which labelled angles are the angle of incidence and the angle of refraction?

	angle of incidence	angle of refraction
A	w	y
B	w	z
C	x	y
D	x	z

36 The diagram shows the electromagnetic spectrum.

radio waves	microwaves	infra-red waves	visible light	ultraviolet waves	X-rays	gamma rays

Which statement about electromagnetic waves is correct?

A Microwaves are used in television remote controllers.

B Microwaves have larger wavelengths than visible light.

C Radio waves are used to send television signals from satellites to Earth.

D Radio waves have higher frequencies than X-rays.

© UCLES 2014

www.PapaCambridge.com

37

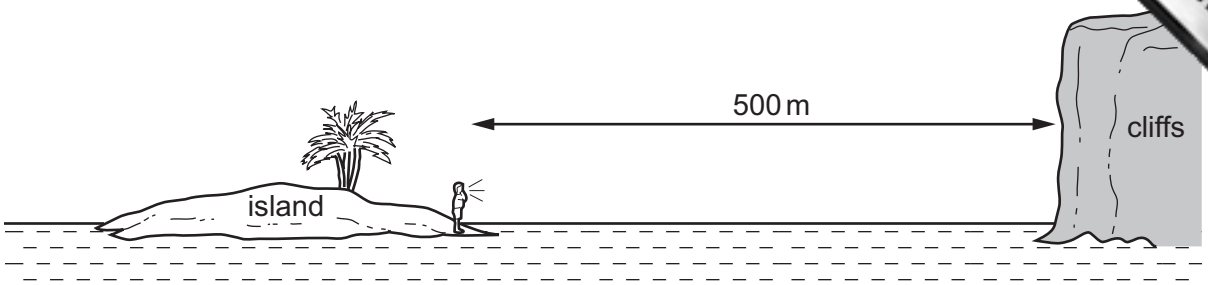

A boy on an island is 500 m from some cliffs.

He shouts and he hears an echo from the cliffs.

Sound travels at 340 m / s through the air.

What is the time interval between when the boy shouts and when he hears the echo?

A $\frac{500}{340}$ s **B** $\frac{2 \times 500}{340}$ s **C** $\frac{340}{500}$ s **D** $\frac{2 \times 340}{500}$ s

38 Which group contains a material that prevents electrical charge from flowing through it?

A aluminium, copper, mercury

B brass, nickel, steel

C glass, gold, zinc

D silver, iron, lead

39

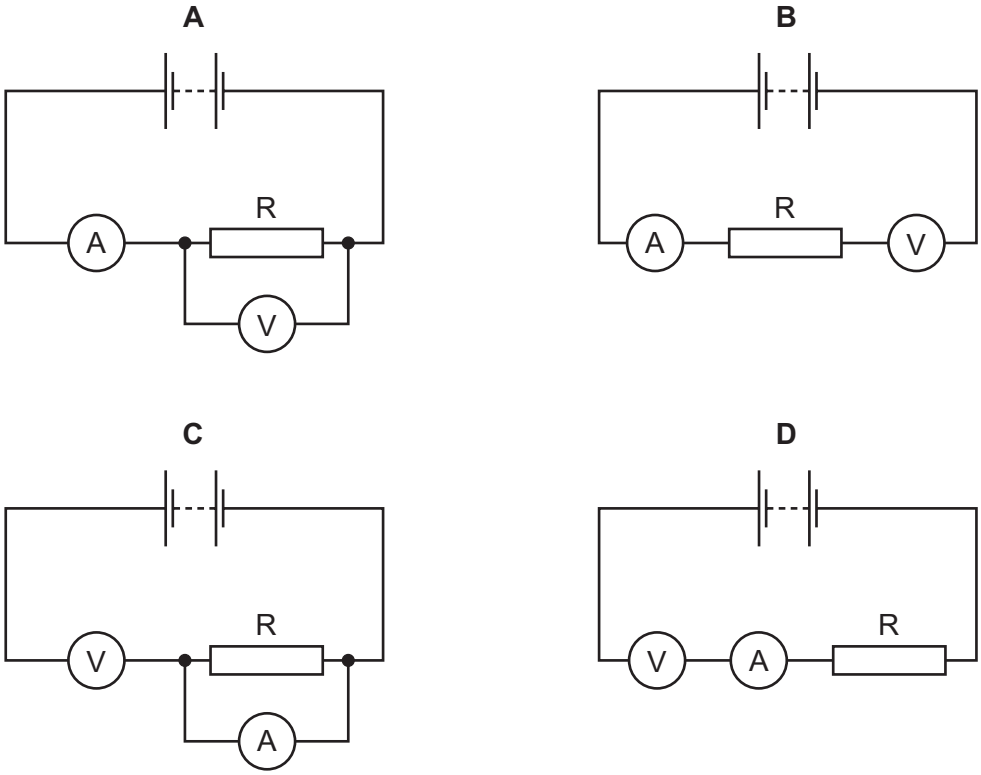

Which circuit can be used to determine the resistance of resistor R?

© UCLES 2014

www.PapaCambridge.com

40

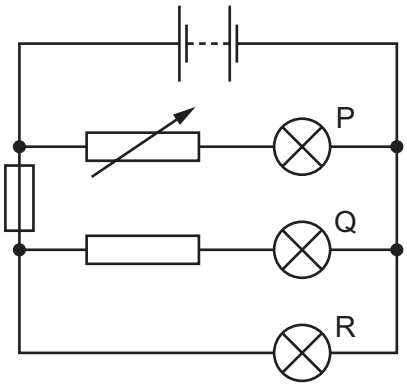

The diagram shows a circuit containing three lamps P, Q and R.

All the lamps are lit.

The fuse melts (blows).

Which lamps go out?

A P and Q **B** P only **C** Q and R **D** Q only

© UCLES 2014

BLANK PAGE

www.PapaCambridge.com

© UCLES 2014

DATA SHEET
The Periodic Table of the Elements

Group I	Group II											Group III	Group IV	Group V	Group VI	Group VII	Group 0
							1 **H** Hydrogen 1										4 **He** Helium 2
7 **Li** Lithium 3	9 **Be** Beryllium 4											11 **B** Boron 5	12 **C** Carbon 6	14 **N** Nitrogen 7	16 **O** Oxygen 8	19 **F** Fluorine 9	20 **Ne** Neon 10
23 **Na** Sodium 11	24 **Mg** Magnesium 12											27 **Al** Aluminium 13	28 **Si** Silicon 14	31 **P** Phosphorus 15	32 **S** Sulfur 16	35.5 **Cl** Chlorine 17	40 **Ar** Argon 18
39 **K** Potassium 19	40 **Ca** Calcium 20	45 **Sc** Scandium 21	48 **Ti** Titanium 22	51 **V** Vanadium 23	52 **Cr** Chromium 24	55 **Mn** Manganese 25	56 **Fe** Iron 26	59 **Co** Cobalt 27	59 **Ni** Nickel 28	64 **Cu** Copper 29	65 **Zn** Zinc 30	70 **Ga** Gallium 31	73 **Ge** Germanium 32	75 **As** Arsenic 33	79 **Se** Selenium 34	80 **Br** Bromine 35	84 **Kr** Krypton 36
85 **Rb** Rubidium 37	88 **Sr** Strontium 38	89 **Y** Yttrium 39	91 **Zr** Zirconium 40	93 **Nb** Niobium 41	96 **Mo** Molybdenum 42	**Tc** Technetium 43	101 **Ru** Ruthenium 44	103 **Rh** Rhodium 45	106 **Pd** Palladium 46	108 **Ag** Silver 47	112 **Cd** Cadmium 48	115 **In** Indium 49	119 **Sn** Tin 50	122 **Sb** Antimony 51	128 **Te** Tellurium 52	127 **I** Iodine 53	131 **Xe** Xenon 54
133 **Cs** Caesium 55	137 **Ba** Barium 56	139 **La** Lanthanum 57 *	178 **Hf** Hafnium 72	181 **Ta** Tantalum 73	184 **W** Tungsten 74	186 **Re** Rhenium 75	190 **Os** Osmium 76	192 **Ir** Iridium 77	195 **Pt** Platinum 78	197 **Au** Gold 79	201 **Hg** Mercury 80	204 **Tl** Thallium 81	207 **Pb** Lead 82	209 **Bi** Bismuth 83	**Po** Polonium 84	**At** Astatine 85	**Rn** Radon 86
Fr Francium 87	226 **Ra** Radium 88	227 **Ac** Actinium 89 †															

140 **Ce** Cerium 58	141 **Pr** Praseodymium 59	144 **Nd** Neodymium 60	**Pm** Promethium 61	150 **Sm** Samarium 62	152 **Eu** Europium 63	157 **Gd** Gadolinium 64	159 **Tb** Terbium 65	162 **Dy** Dysprosium 66	165 **Ho** Holmium 67	167 **Er** Erbium 68	169 **Tm** Thulium 69	173 **Yb** Ytterbium 70	175 **Lu** Lutetium 71
232 **Th** Thorium 90	**Pa** Protactinium 91	238 **U** Uranium 92	**Np** Neptunium 93	**Pu** Plutonium 94	**Am** Americium 95	**Cm** Curium 96	**Bk** Berkelium 97	**Cf** Californium 98	**Es** Einsteinium 99	**Fm** Fermium 100	**Md** Mendelevium 101	**No** Nobelium 102	**Lr** Lawrencium 103

*58-71 Lanthanoid series
†90-103 Actinoid series

Key

a	
X	a = relative atomic mass
	X = atomic symbol
b	b = proton (atomic) number

The volume of one mole of any gas is 24 dm^3 at room temperature and pressure (r.t.p.).

www.PapaCambridge.com

Permission to reproduce items where third-party owned material protected by copyright is included has been sought and cleared where possible. Every reasonable effort has been made by the publisher (UCLES) to trace copyright holders, but if any items requiring clearance have unwittingly been included, the publisher will be pleased to make amends at the earliest possible opportunity.

Cambridge International Examinations is part of the Cambridge Assessment Group. Cambridge Assessment is the brand name of University of Cambridge Local Examinations Syndicate (UCLES), which is itself a department of the University of Cambridge.

© UCLES 2014