www.PapaCambridge.com

**Cambridge International Examinations**
Cambridge International General Certificate of Secondary Education

**COMBINED SCIENCE** **0653/12**

Paper 1 Multiple Choice **October/November 2014**

**45 minutes**

Additional Materials: Multiple Choice Answer Sheet
Soft clean eraser
Soft pencil (type B or HB is recommended)

**READ THESE INSTRUCTIONS FIRST**

Write in soft pencil.
Do not use staples, paper clips, glue or correction fluid.
Write your name, Centre number and candidate number on the Answer Sheet in the spaces provided unless this has been done for you.
DO **NOT** WRITE IN ANY BARCODES.

There are **forty** questions on this paper. Answer **all** questions. For each question there are four possible answers **A**, **B**, **C** and **D**.
Choose the **one** you consider correct and record your choice in **soft pencil** on the separate Answer Sheet.

**Read the instructions on the Answer Sheet very carefully.**

Each correct answer will score one mark. A mark will not be deducted for a wrong answer.
Any rough working should be done in this booklet.
A copy of the Periodic Table is printed on page 20.
Electronic calculators may be used.

This document consists of **18** printed pages and **2** blank pages.

IB14 11_0653_12/FP
© UCLES 2014

CAMBRIDGE
International Examinations

**[Turn over**

www.PapaCambridge.com

**1**

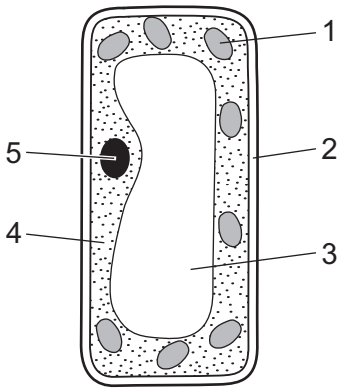

The diagram shows a plant cell.

Which two parts are found in plant cells but **not** in animal cells?

**A** 1 and 5 **B** 2 and 3 **C** 2 and 4 **D** 3 and 5

**2** Which characteristics help to define a living organism?

**A** diffusion, movement, respiration

**B** excretion, nutrition, sensitivity

**C** excretion, reproduction, transpiration

**D** growth, inspiration, nutrition

**3** The table shows the concentration (in parts per million) of three ions inside and outside a plant cell.

| | inside cell | outside cell |
|---|---|---|
| magnesium ions | 38 | 50 |
| nitrate ions | 825 | 700 |
| sulfate ions | 145 | 200 |

In which directions would the ions diffuse?

| | magnesium ions | nitrate ions | sulfate ions |
|---|---|---|---|
| **A** | + | + | + |
| **B** | + | – | + |
| **C** | – | + | – |
| **D** | – | – | – |

key
+ = diffuses into cell
– = diffuses out of cell

© UCLES 2014

www.PapaCambridge.com

**4** Which two nutrients are needed for the development of strong bones and teeth?

**A** vitamin C and calcium

**B** vitamin C and iron

**C** vitamin D and calcium

**D** vitamin D and iron

**5**

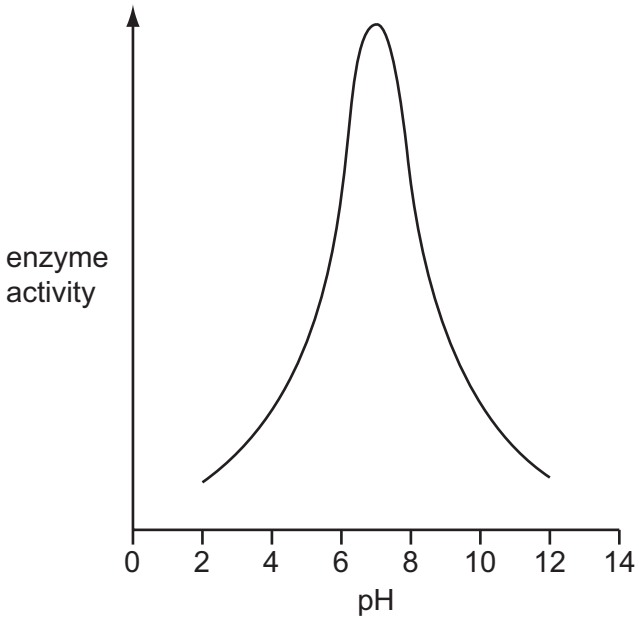

An experiment is carried out to investigate the effect of pH on the activity of an enzyme.

The graph shows the results.

At which pH is this enzyme most active?

**A** 2 **B** 5 **C** 7 **D** 12

**6** Which row describes the movement of a substance in a plant transport tissue?

| | tissue | substance | direction of movement |
|---|---|---|---|
| **A** | phloem | sugar | down only |
| **B** | phloem | sugar | up and down |
| **C** | xylem | water | up and down |
| **D** | xylem | water and mineral ions | down only |

© UCLES 2014

www.PapaCambridge.com

**7**

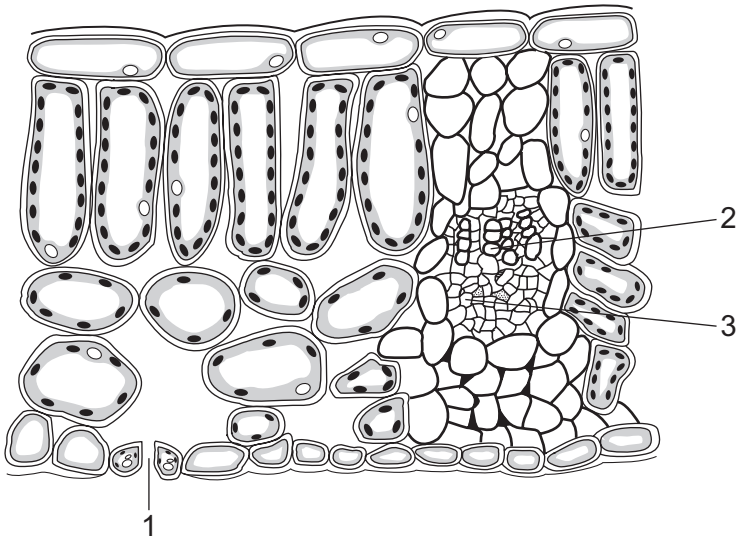

The diagram shows a section through a leaf.

Which part brings water to the leaf and through which part does water leave?

| | brings water | water leaves |
|---|---|---|
| **A** | 1 | 2 |
| **B** | 1 | 3 |
| **C** | 2 | 1 |
| **D** | 3 | 1 |

**8** Which gives these structures in order of their increasing diameter?

**A** bronchi → bronchioles → trachea

**B** bronchi → trachea → bronchioles

**C** bronchioles → bronchi → trachea

**D** trachea → bronchi → bronchioles

**9** When a food is heated with Benedict's solution, an orange colour appears.

Which nutrient must be present in the food?

**A** fat

**B** protein

**C** reducing sugar

**D** starch

© UCLES 2014

www.PapaCambridge.com

**10**

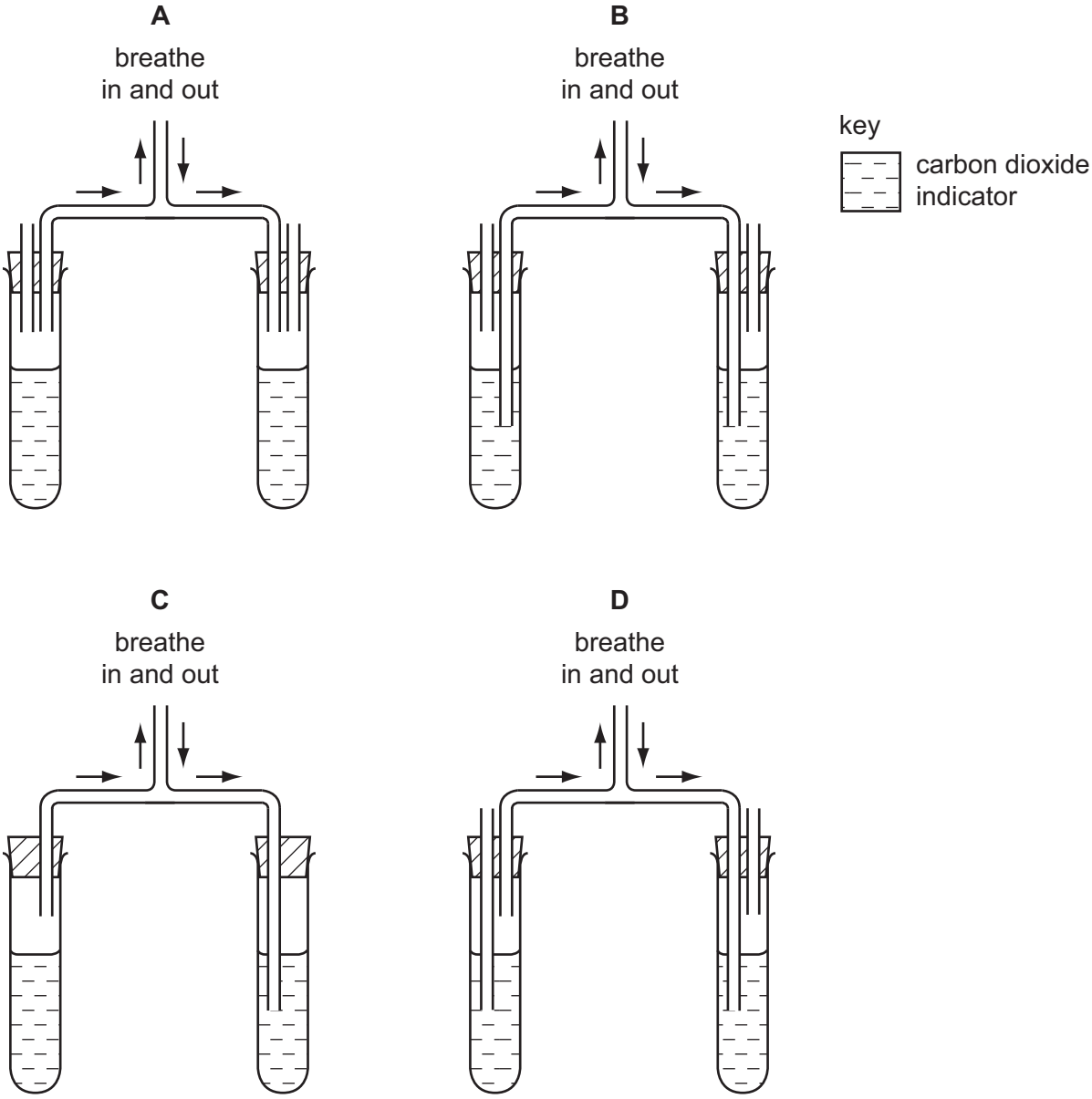

Four students assembled apparatus intended to show that air breathed out contains more carbon dioxide than air breathed in.

Which apparatus is assembled correctly?

**11** Where does a fertilised human egg normally become implanted?

**A** ovary

**B** oviduct

**C** uterus

**D** vagina

© UCLES 2014

www.PapaCambridge.com

**12**

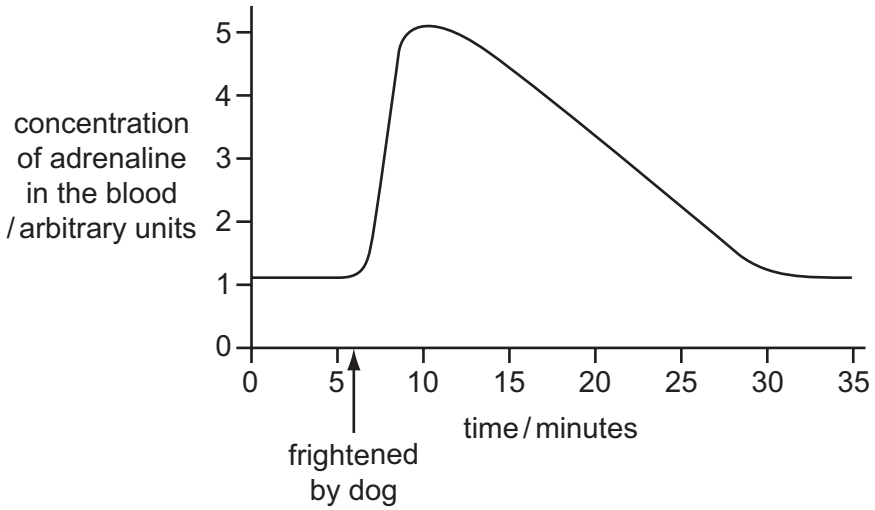

A student is frightened by a dog and runs away.

The changes in the concentration of adrenaline in the student's blood are shown in the gra

What explains the gradual fall in the adrenaline concentration after the fright?

**A** It is destroyed by the liver.

**B** It is reabsorbed by the glands that produced it.

**C** It is respired to release energy.

**D** It is used up by the contracting muscles.

**13** The diagram shows a food chain.

maize → mouse → owl

Which terms correctly describe the organisms in this food chain?

| | maize | mouse | owl |
|---|---|---|---|
| **A** | consumer | carnivore | producer |
| **B** | consumer | herbivore | carnivore |
| **C** | producer | carnivore | herbivore |
| **D** | producer | herbivore | carnivore |

© UCLES 2014

www.PapaCambridge.com

**14** A sweet potato is cut into pieces and cooked.

In which pan does the potato cook most quickly?

**A**

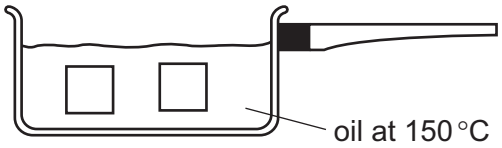


**B**

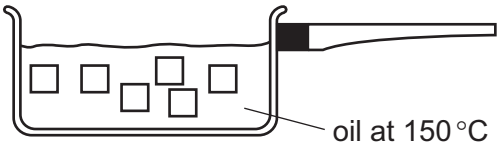


**C**

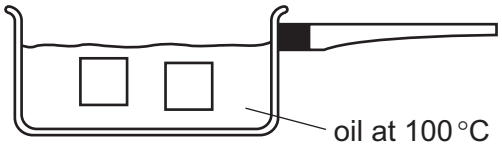


**D**

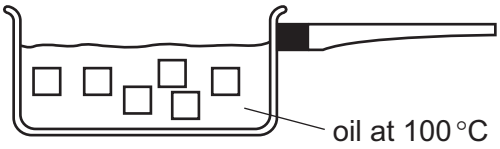


**15** Two liquids are separated by fractional distillation.

This is possible because the liquids differ in their

**A** boiling points.

**B** colour.

**C** density.

**D** solubility in water.

**16** The fertiliser ammonium sulfate has the formula $(NH_4)_2SO_4$.

How many atoms of each element are present?

| | number of hydrogen atoms | number of nitrogen atoms | number of oxygen atoms | number of sulfur atoms |
|---|---|---|---|---|
| **A** | 4 | 1 | 1 | 1 |
| **B** | 4 | 2 | 4 | 1 |
| **C** | 8 | 1 | 4 | 1 |
| **D** | 8 | 2 | 4 | 1 |

© UCLES 2014

www.PapaCambridge.com

**17**

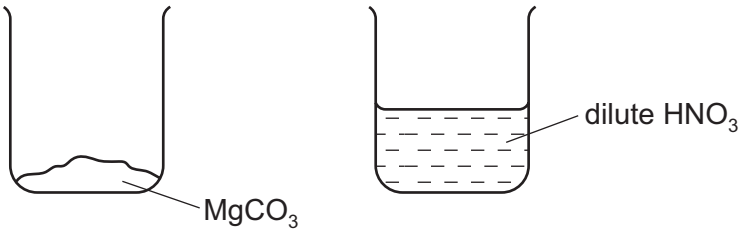

The contents of the two beakers shown are mixed.

Which salt is formed?

**A** magnesium nitrate

**B** magnesium sulfate

**C** manganese nitrate

**D** manganese sulfate

**18**

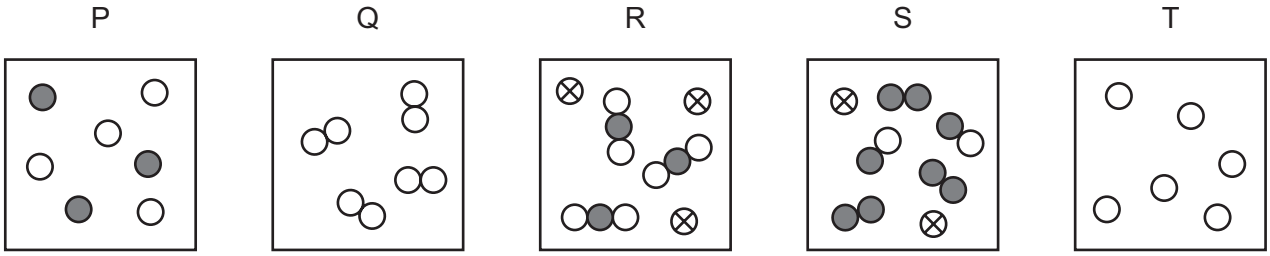

The diagrams represent different substances.

Which row correctly describes the substances?

| | only separate atoms | only molecules | mixture of atoms and molecules |
|---|---|---|---|
| **A** | P | Q | S |
| **B** | Q | T | R |
| **C** | T | P | R |
| **D** | T | Q | P |

© UCLES 2014

www.PapaCambridge.com

**19** Element X forms a basic oxide.

Which row describes element X and its position in the Periodic Table?

| | type of element | position in the Periodic Table |
|---|---|---|
| **A** | metal | on the left |
| **B** | metal | on the right |
| **C** | non-metal | on the left |
| **D** | non-metal | on the right |

**20** The table shows the initial and final temperatures in a series of experiments.

Which experiment is most exothermic?

| | initial temperature / °C | final temperature / °C |
|---|---|---|
| **A** | 16.0 | 24.0 |
| **B** | 18.5 | 27.0 |
| **C** | 17.5 | 26.5 |
| **D** | 18.5 | 14.0 |

**21** Iron(III) oxide, $Fe_2O_3$, reacts with carbon monoxide, CO, to produce iron and carbon dioxide. The equation for the reaction is

$$Fe_2O_3 + 3CO \rightarrow 2Fe + 3CO_2$$

Which statement is **not** correct?

**A** Carbon is neither oxidised nor reduced.

**B** Carbon is oxidised.

**C** Iron is reduced.

**D** This is a redox reaction.

**22** In the electrolysis of molten lead(II) bromide, what is the electrolyte?

**A** anode

**B** bromine

**C** lead

**D** lead bromide

© UCLES 2014

www.PapaCambridge.com

**23** Which statement about Group I elements is correct?

**A** Their melting points increase down the group.

**B** They are relatively soft metals.

**C** They do not react with cold water.

**D** They include sodium, potassium and calcium.

**24** Which statement about transition metals is **not** correct?

**A** They are often used as catalysts.

**B** They form colourless compounds.

**C** They have high densities.

**D** They have high melting points.

**25** Gasoline is a hydrocarbon fuel obtained from crude oil.

Which statement is correct?

**A** Gasoline burns to form carbon dioxide and water.

**B** Gasoline contains the elements carbon, hydrogen and oxygen.

**C** Gasoline is used as a fuel for diesel engines.

**D** The combustion of gasoline is an endothermic reaction.

© UCLES 2014

www.PapaCambridge.com

**26**

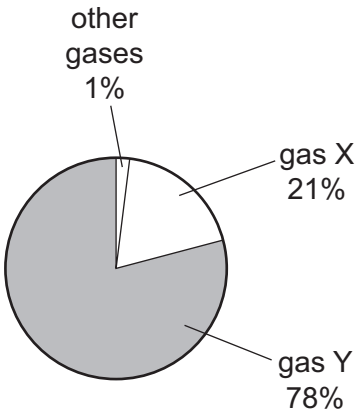

The diagram shows the approximate composition of air.

What are gases X and Y?

| | gas X | gas Y |
|---|---|---|
| **A** | carbon dioxide | oxygen |
| **B** | nitrogen | oxygen |
| **C** | oxygen | carbon dioxide |
| **D** | oxygen | nitrogen |

**27** Copper can be made from copper oxide by reacting it with carbon at a high temperature.

Why is carbon used?

**A** It does not react with copper.

**B** It is a conductor of electricity.

**C** It is a high melting point solid.

**D** It is more reactive than copper.

© UCLES 2014

www.PapaCambridge.com

**28**

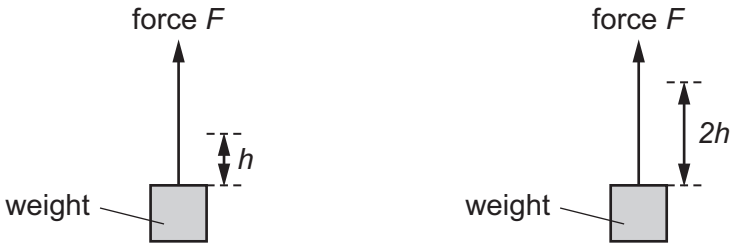

diagram 1 diagram 2

Diagram 1 shows a force *F* lifting a weight through a height *h*.

Diagram 2 shows the same force *F* lifting the same weight through a height 2*h*.

In both diagrams, air resistance and friction are negligible.

Each lift can take either 1 s or 10 s.

Which row shows the greatest power being developed when the weight is lifted?

| | total height lifted | time taken for the lift / s |
|---|---|---|
| **A** | *h* | 1 |
| **B** | *h* | 10 |
| **C** | 2*h* | 1 |
| **D** | 2*h* | 10 |

© UCLES 2014

www.PapaCambridge.com

**29**

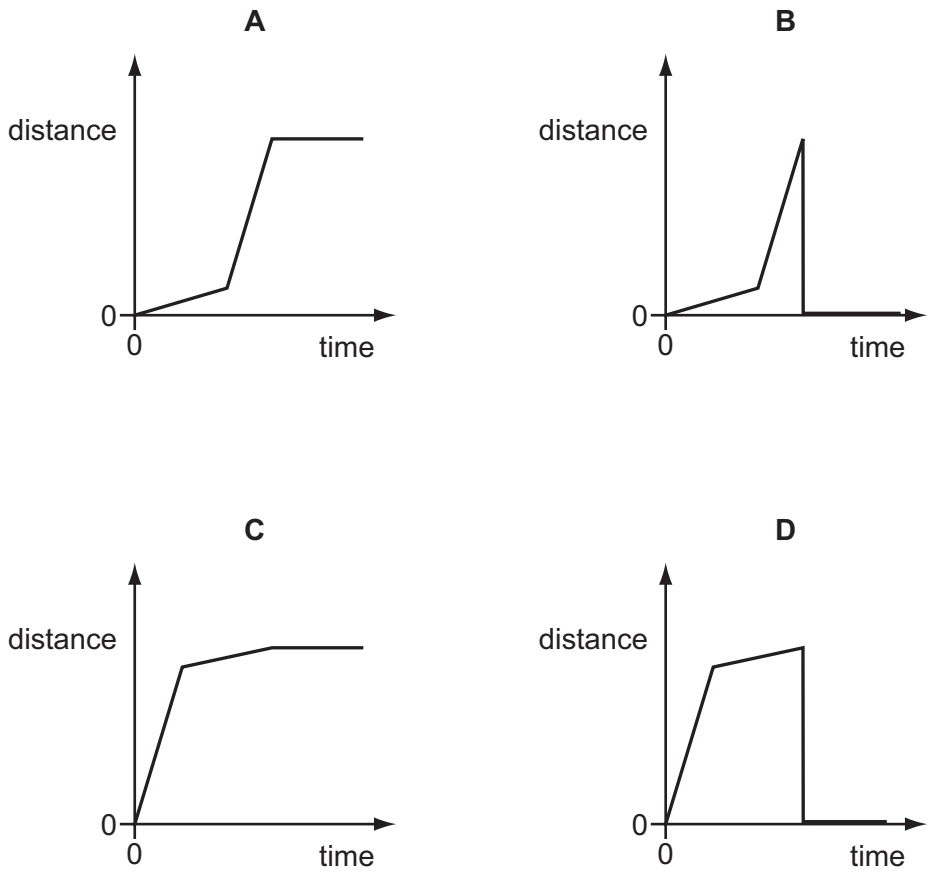

A boy walks along a track. He starts running, and finally stops for a rest.

Which distance / time graph represents his journey?

**30** Which line in the table shows the unit for force, the unit for mass and the unit for weight?

| | force | mass | weight |
|---|---|---|---|
| **A** | kg | kg | N |
| **B** | kg | N | kg |
| **C** | N | kg | N |
| **D** | N | N | kg |

© UCLES 2014

www.PapaCambridge.com

**31**

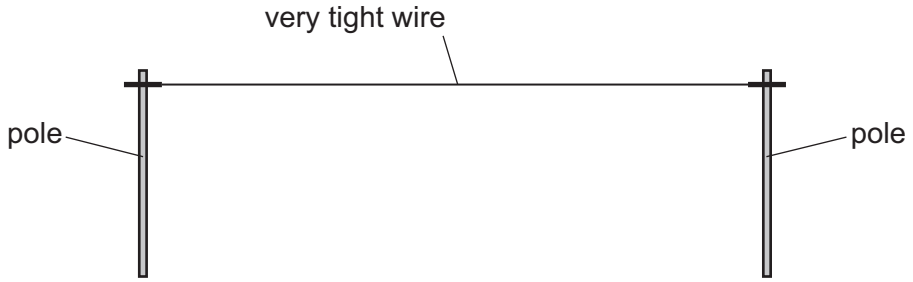

A telephone engineer connects a wire between two poles on a very hot day in a [illegible] makes the wire very tight.

During the night, it becomes very cold.

What could happen to the wire, and why?

| | what could happen | why |
|---|---|---|
| **A** | it breaks | it contracts |
| **B** | it breaks | it expands |
| **C** | it sags lower down | it contracts |
| **D** | it sags lower down | it expands |

**32** A liquid evaporates when molecules leave its surface.

Which molecules leave the surface, and what happens to the temperature of the remaining liquid?

**A** The more energetic molecules leave and the temperature falls.

**B** The more energetic molecules leave and the temperature rises.

**C** The less energetic molecules leave and the temperature falls.

**D** The less energetic molecules leave and the temperature rises.

© UCLES 2014

www.PapaCambridge.com

**33**

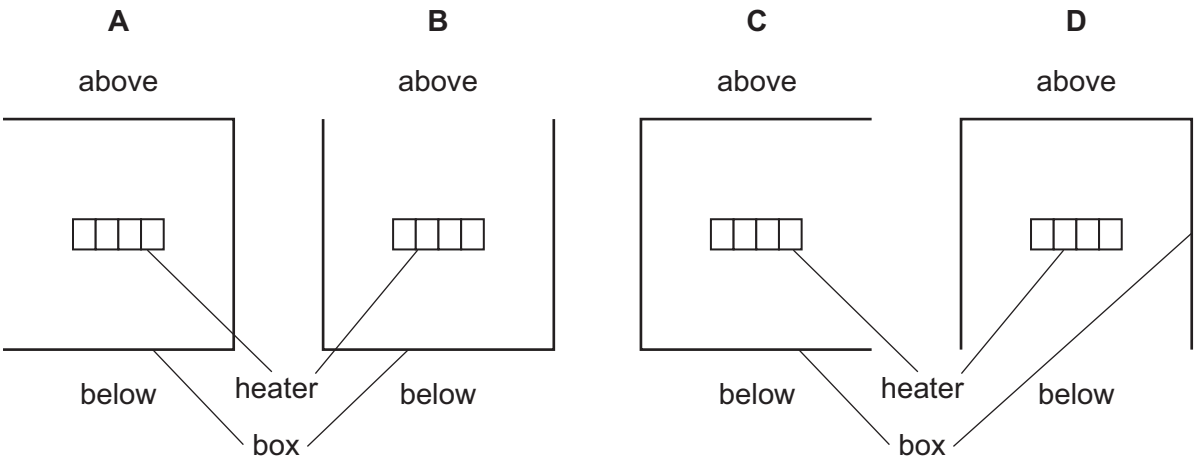

An electric heater is placed inside a metal box which has one side open. The diagram r possible positions of the box.

The heater is switched on for several minutes.

In which position does the box become the hottest?

**34** A plane mirror is on a wall.

Which description of the image formed by the mirror is correct?

**A** upright and smaller than the object

**B** upright and the same size as the object

**C** inverted and smaller than the object

**D** inverted and the same size as the object

**35** The sound from a drum is loud and has a low pitch.

Which row describes the amplitude and the frequency of the sound?

| | amplitude | frequency |
|---|---|---|
| **A** | large | high |
| **B** | large | low |
| **C** | small | high |
| **D** | small | low |

© UCLES 2014

www.PapaCambridge.com

**36**

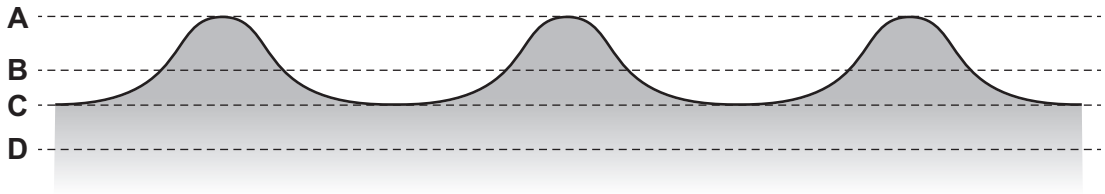

The diagram shows a section through waves on water.

Which dotted line shows the position of the water surface before the wave reaches it?

**37** Which electromagnetic waves have the smallest wavelength and which electromagnetic waves have the highest frequency?

| | shortest wavelength | highest frequency |
|---|---|---|
| **A** | radio waves | gamma rays |
| **B** | microwaves | microwaves |
| **C** | gamma rays | gamma rays |
| **D** | microwaves | radio waves |

**38** When a plastic rod is rubbed with a cloth, the rod becomes positively charged.

How is this explained?

**A** Electrons have been added to the rod.

**B** Electrons have been removed from the rod.

**C** Neutrons have been added to the rod.

**D** Neutrons have been removed from the rod.

© UCLES 2014

www.PapaCambridge.com

**39**

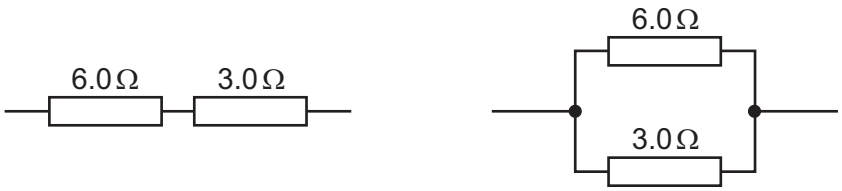

Two resistors of resistance 6.0 ohms and 3.0 ohms are combined first in series and then in parallel.

arrangement 1 arrangement 2

Which row shows the resistance of arrangement 1 and the resistance of arrangement 2?

| | resistance of arrangement 1 | resistance of arrangement 2 |
|---|---|---|
| **A** | 9 Ω | 2 Ω |
| **B** | 9 Ω | 9 Ω |
| **C** | 18 Ω | 2 Ω |
| **D** | 18 Ω | 9 Ω |

**40** Why is a fuse used in an electric circuit in a house?

**A** to increase the resistance of the circuit

**B** to keep the power used at a constant value

**C** to prevent a short circuit from occurring

**D** to stop the cables overheating

© UCLES 2014

BLANK PAGE

www.PapaCambridge.com

© UCLES 2014

BLANK PAGE

www.PapaCambridge.com

© UCLES 2014

## DATA SHEET
## The Periodic Table of the Elements

| Group I | Group II | | | | | | | | | | | Group III | Group IV | Group V | Group VI | Group VII | Group 0 |
|---|---|---|---|---|---|---|---|---|---|---|---|---|---|---|---|---|---|
| | | | | | | | 1 **H** Hydrogen 1 | | | | | | | | | | 4 **He** Helium 2 |
| 7 **Li** Lithium 3 | 9 **Be** Beryllium 4 | | | | | | | | | | | 11 **B** Boron 5 | 12 **C** Carbon 6 | 14 **N** Nitrogen 7 | 16 **O** Oxygen 8 | 19 **F** Fluorine 9 | 20 **Ne** Neon 10 |
| 23 **Na** Sodium 11 | 24 **Mg** Magnesium 12 | | | | | | | | | | | 27 **Al** Aluminium 13 | 28 **Si** Silicon 14 | 31 **P** Phosphorus 15 | 32 **S** Sulfur 16 | 35.5 **Cl** Chlorine 17 | 40 **Ar** Argon 18 |
| 39 **K** Potassium 19 | 40 **Ca** Calcium 20 | 45 **Sc** Scandium 21 | 48 **Ti** Titanium 22 | 51 **V** Vanadium 23 | 52 **Cr** Chromium 24 | 55 **Mn** Manganese 25 | 56 **Fe** Iron 26 | 59 **Co** Cobalt 27 | 59 **Ni** Nickel 28 | 64 **Cu** Copper 29 | 65 **Zn** Zinc 30 | 70 **Ga** Gallium 31 | 73 **Ge** Germanium 32 | 75 **As** Arsenic 33 | 79 **Se** Selenium 34 | 80 **Br** Bromine 35 | 84 **Kr** Krypton 36 |
| 85 **Rb** Rubidium 37 | 88 **Sr** Strontium 38 | 89 **Y** Yttrium 39 | 91 **Zr** Zirconium 40 | 93 **Nb** Niobium 41 | 96 **Mo** Molybdenum 42 | **Tc** Technetium 43 | 101 **Ru** Ruthenium 44 | 103 **Rh** Rhodium 45 | 106 **Pd** Palladium 46 | 108 **Ag** Silver 47 | 112 **Cd** Cadmium 48 | 115 **In** Indium 49 | 119 **Sn** Tin 50 | 122 **Sb** Antimony 51 | 128 **Te** Tellurium 52 | 127 **I** Iodine 53 | 131 **Xe** Xenon 54 |
| 133 **Cs** Caesium 55 | 137 **Ba** Barium 56 | 139 **La** Lanthanum 57 * | 178 **Hf** Hafnium 72 | 181 **Ta** Tantalum 73 | 184 **W** Tungsten 74 | 186 **Re** Rhenium 75 | 190 **Os** Osmium 76 | 192 **Ir** Iridium 77 | 195 **Pt** Platinum 78 | 197 **Au** Gold 79 | 201 **Hg** Mercury 80 | 204 **Tl** Thallium 81 | 207 **Pb** Lead 82 | 209 **Bi** Bismuth 83 | **Po** Polonium 84 | **At** Astatine 85 | **Rn** Radon 86 |
| **Fr** Francium 87 | 226 **Ra** Radium 88 | 227 **Ac** Actinium 89 † | | | | | | | | | | | | | | | |

| | | | | | | | | | | | | | |
|---|---|---|---|---|---|---|---|---|---|---|---|---|---|
| 140 **Ce** Cerium 58 | 141 **Pr** Praseodymium 59 | 144 **Nd** Neodymium 60 | **Pm** Promethium 61 | 150 **Sm** Samarium 62 | 152 **Eu** Europium 63 | 157 **Gd** Gadolinium 64 | 159 **Tb** Terbium 65 | 162 **Dy** Dysprosium 66 | 165 **Ho** Holmium 67 | 167 **Er** Erbium 68 | 169 **Tm** Thulium 69 | 173 **Yb** Ytterbium 70 | 175 **Lu** Lutetium 71 |
| 232 **Th** Thorium 90 | **Pa** Protactinium 91 | 238 **U** Uranium 92 | **Np** Neptunium 93 | **Pu** Plutonium 94 | **Am** Americium 95 | **Cm** Curium 96 | **Bk** Berkelium 97 | **Cf** Californium 98 | **Es** Einsteinium 99 | **Fm** Fermium 100 | **Md** Mendelevium 101 | **No** Nobelium 102 | **Lr** Lawrencium 103 |

*58-71 Lanthanoid series
†90-103 Actinoid series

Key

| a | |
|---|---|
| **X** | a = relative atomic mass |
| | **X** = atomic symbol |
| b | b = proton (atomic) number |

The volume of one mole of any gas is 24 $dm^3$ at room temperature and pressure (r.t.p.).

www.PapaCambridge.com

Permission to reproduce items where third-party owned material protected by copyright is included has been sought and cleared where possible. Every reasonable effort has been made by the publisher (UCLES) to trace copyright holders, but if any items requiring clearance have unwittingly been included, the publisher will be pleased to make amends at the earliest possible opportunity.

Cambridge International Examinations is part of the Cambridge Assessment Group. Cambridge Assessment is the brand name of University of Cambridge Local Examinations Syndicate (UCLES), which is itself a department of the University of Cambridge.

© UCLES 2014