www.PapaCambridge.com

Cambridge International Examinations
Cambridge International General Certificate of Secondary Education

COMBINED SCIENCE **0653/11**

Paper 1 Multiple Choice **May/June 2015**

45 minutes

Additional Materials: Multiple Choice Answer Sheet
Soft clean eraser
Soft pencil (type B or HB is recommended)

READ THESE INSTRUCTIONS FIRST

Write in soft pencil.
Do not use staples, paper clips, glue or correction fluid.
Write your name, Centre number and candidate number on the Answer Sheet in the spaces provided unless this has been done for you.
DO **NOT** WRITE IN ANY BARCODES.

There are **forty** questions on this paper. Answer **all** questions. For each question there are four possible answers **A**, **B**, **C** and **D**.
Choose the **one** you consider correct and record your choice in **soft pencil** on the separate Answer Sheet.

Read the instructions on the Answer Sheet very carefully.

Each correct answer will score one mark. A mark will not be deducted for a wrong answer.
Any rough working should be done in this booklet.
A copy of the Periodic Table is printed on page 20.
Electronic calculators may be used.

This document consists of **17** printed pages and **3** blank pages.

IB15 06_0653_11/4RP
© UCLES 2015

CAMBRIDGE
International Examinations

[Turn over

www.PapaCambridge.com

1 A biologist keeps a potted plant in a laboratory.

Which feature of the potted plant shows that it is a living organism?

A It grows larger over time.

B It has green leaves.

C The compost in the pot dries after he waters it.

D The stems contain xylem.

2

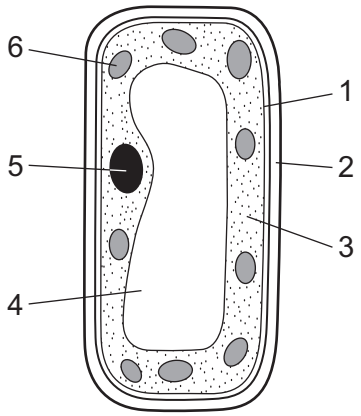

The diagram shows a palisade cell.

Which parts are found in plant cells and **not** in animal cells?

	1	2	3	4	5	6
A	✓	✗	✓	✓	✗	✗
B	✓	✗	✓	✗	✓	✗
C	✗	✓	✗	✓	✗	✓
D	✗	✓	✗	✗	✓	✓

3 Which substances may diffuse into and out of plant cells?

	into plant cells	out of plant cells
A	chlorophyll	oxygen
B	oxygen	water
C	starch	chlorophyll
D	water	starch

© UCLES 2015

www.PapaCambridge.com

4 Proteins that function as biological catalysts are called

A enzymes

B hormones

C solvents

D vitamins

5

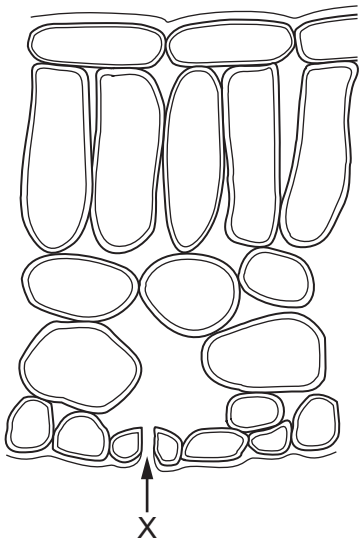

The diagram shows a section through part of a leaf.

The leaf is photosynthesising in bright light.

What enters the leaf at X?

A carbon dioxide

B light

C oxygen

D water

© UCLES 2015

www.PapaCambridge.com

6

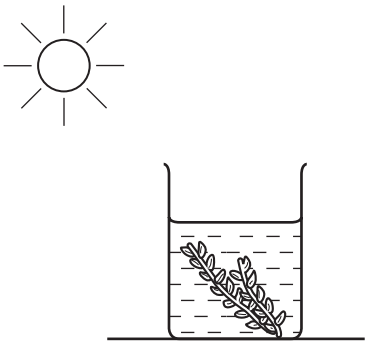

diagram 1

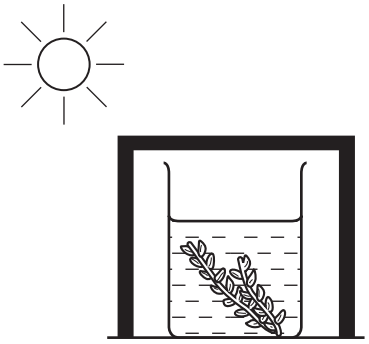

diagram 2

Diagram 1 shows a water plant exposed to sunlight.

What change would take place if a black box is placed over the plant, as in diagram 2, and left for eight hours?

A Carbon dioxide production would fall.

B Oxygen production would fall.

C Stomata would open wider.

D Respiration would stop.

7 A tree has lost most of its leaves.

How does this affect the rate at which water is taken up by the trees?

A Water uptake decreases but does not stop.

B Water uptake increases.

C Water uptake remains the same.

D Water uptake stops.

© UCLES 2015

www.PapaCambridge.com

8

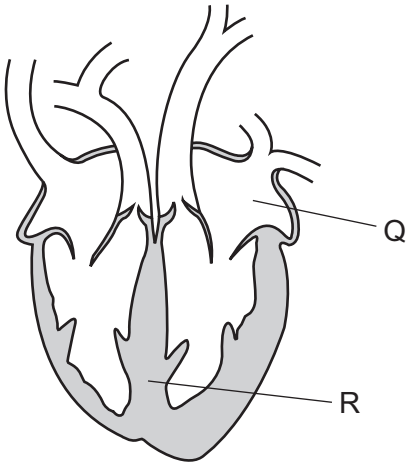

The diagram shows a heart in section and some of its blood vessels.

What are the parts Q and R?

	Q	R
A	aorta	septum
B	aorta	vena cava
C	atrium	septum
D	atrium	vena cava

9 Monstera is a climbing plant. Some of its shoots grow away from light, which helps the plant to find support.

What is this an example of?

A geotropism

B photosynthesis

C phototropism

D respiration

© UCLES 2015

www.PapaCambridge.com

10

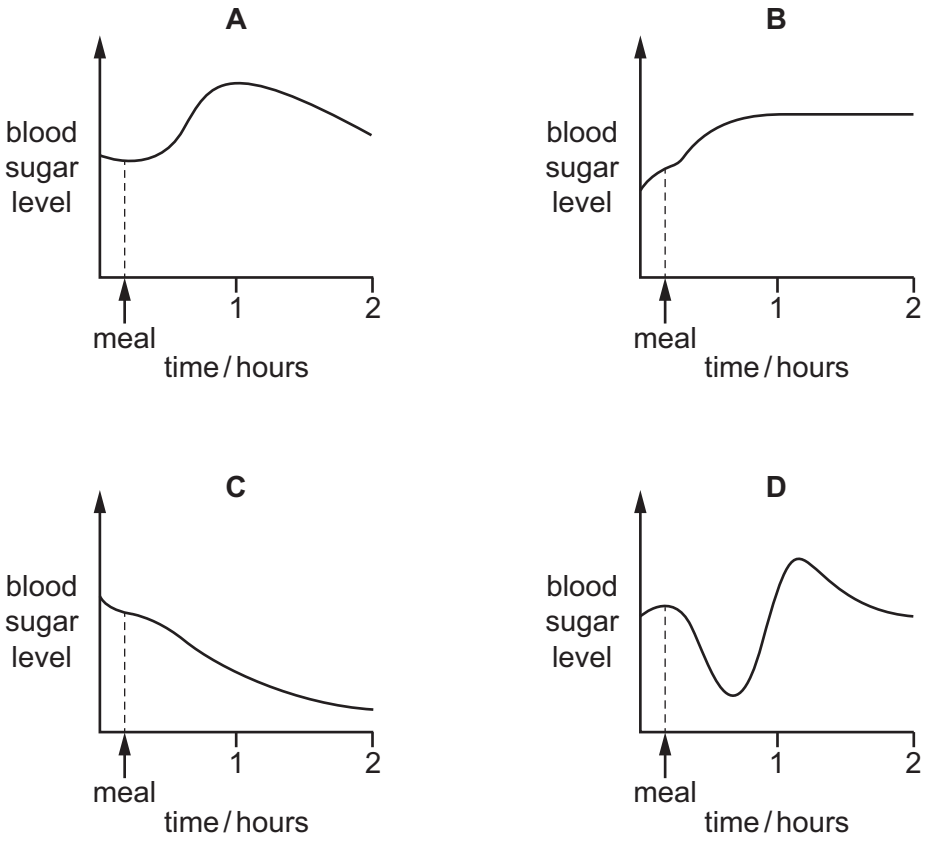

A healthy person does not eat for several hours but then has a meal rich in carbohyd

Which graph shows how the person's blood sugar level changes after the meal?

11

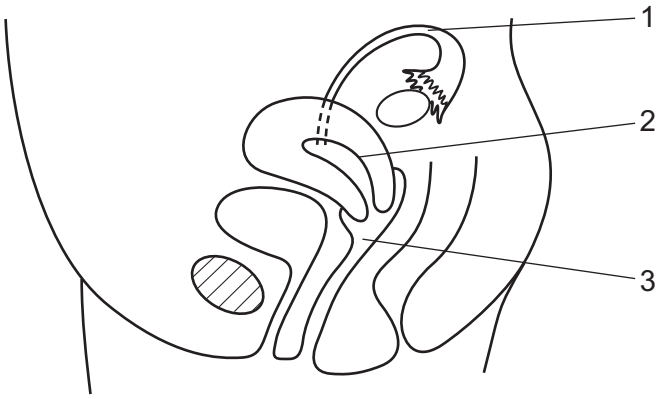

The diagram shows a side view of the female reproductive system in a human.

Where do fertilisation and implantation occur?

	fertilisation	implantation
A	1	2
B	2	1
C	2	3
D	3	2

© UCLES 2015

www.PapaCambridge.com

12

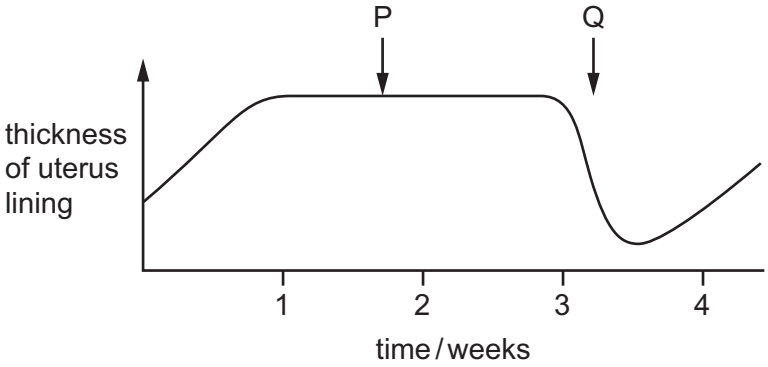

The diagram shows the thickness of the uterus lining of a woman over a 4-week perio

What happens at P and Q?

	P	Q
A	fertilisation	ovulation
B	menstruation	fertilisation
C	menstruation	ovulation
D	ovulation	menstruation

13 An oxpecker bird perches on the back of a buffalo while the buffalo feeds on grass. The bird eats ticks that feed on the blood of the buffalo.

Which food chain represents these feeding relationships?

A grass → buffalo → oxpecker → ticks

B grass → buffalo → ticks → oxpecker

C oxpecker → ticks → buffalo → grass

D ticks → oxpecker → buffalo → grass

14 Which method is used to obtain a solid salt from the salt solution?

A crystallisation

B distillation

C filtration

D fractional distillation

© UCLES 2015

www.PapaCambridge.com

15 Fluorine and chlorine are in Group VII of the Periodic Table.

Which number increases by eight from fluorine to chlorine?

A the number of atoms in one molecule

B the number of electrons in one atom

C the number of electrons in one molecule

D the number of nucleons in one atom

16

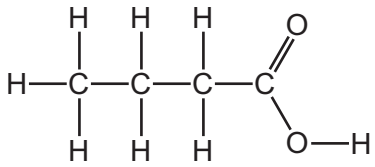

The structure of an organic compound is shown.

What is the formula of the compound?

A $C_3H_8O_2$ **B** C_4H_8O **C** $C_4H_8O_2$ **D** $C_3H_7O_2$

17 Which substances are formed at the electrodes during the electrolysis of aqueous copper chloride?

	anode	cathode
A	chlorine	copper
B	chlorine	hydrogen
C	copper	chlorine
D	hydrogen	copper

18 Sherbet is a mixture of citric acid and sodium hydrogencarbonate.

When sherbet is eaten, the chemicals react and cool the tongue.

Which word describes this type of reaction?

A combustion

B crystallisation

C endothermic

D exothermic

© UCLES 2015

www.PapaCambridge.com

19

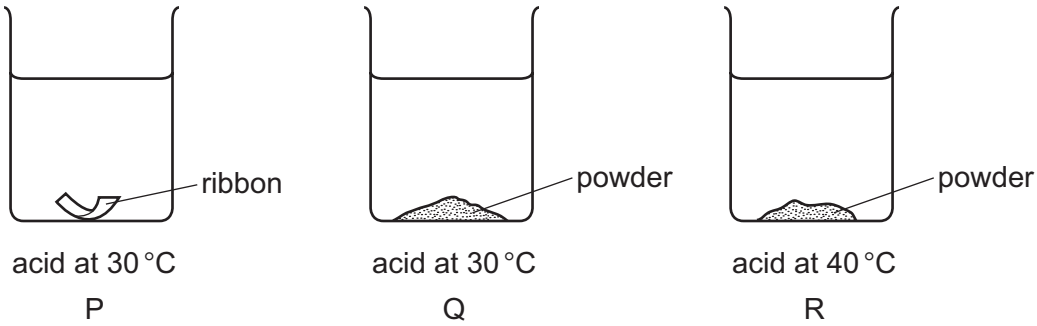

The diagram shows equal masses of magnesium added to equal volumes of acid concentration.

What is the order of the speed of reaction?

	fastest →		slowest
A	P	R	Q
B	Q	R	P
C	R	P	Q
D	R	Q	P

20 In the blast furnace, iron(III) oxide reacts with carbon forming iron and carbon monoxide.

What happens to the iron(III) oxide?

A It is oxidised by gaining oxygen.

B It is oxidised by losing oxygen.

C It is reduced by gaining oxygen.

D It is reduced by losing oxygen.

21 The table shows the results of tests on an aqueous solution of X.

test	result
blue litmus paper	turns red
aqueous silver nitrate	white precipitate formed

What is X?

A HCl **B** HNO_3 **C** $NaCl$ **D** NaOH

© UCLES 2015

www.PapaCambridge.com

22 Which element has similar chemical properties to bromine?

A argon

B iodine

C selenium

D sulfur

23 An electrical cable contains a copper wire surrounded by a layer of plastic.

Which properties explain why copper and plastic are used in this cable?

	copper	plastic
A	electrical conductor	electrical insulator
B	high melting point	low melting point
C	no reaction with acids	no reaction with acids
D	shiny surface	dull surface

24 A new alloy is resistant to corrosion.

It costs about the same as aluminium but it is slightly poisonous.

Its density, compared with stainless steel and aluminium, is shown.

	aluminium	new alloy	stainless steel
density / g/cm^3	2.7	2.8	7.9

What is this new alloy used to make?

A aircraft frames

B cutlery

C electrical insulators

D food containers

© UCLES 2015

www.PapaCambridge.com

25

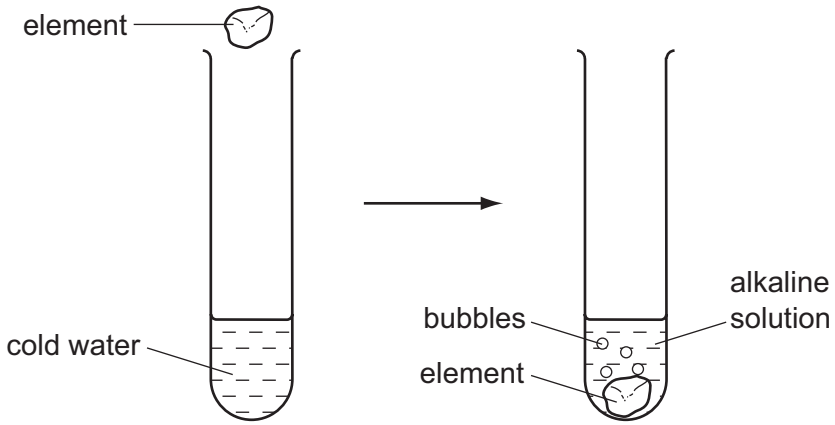

The diagram shows an element being added to cold water to form a gas and an alkali.

What is the element?

A calcium

B carbon

C copper

D sulfur

26

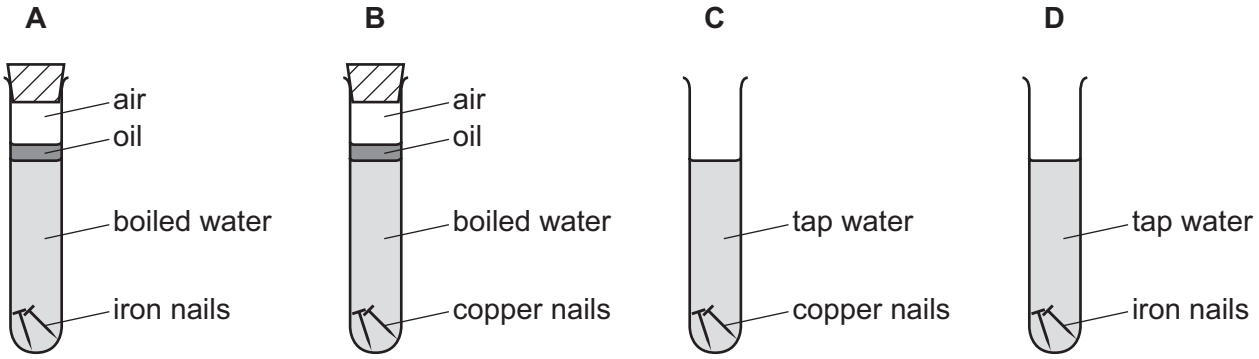

In which test-tube does a chemical change take place most quickly?

27 Which compound is the main constituent of natural gas?

A butane

B ethane

C methane

D propane

© UCLES 2015

www.PapaCambridge.com

28 An athlete runs 10 000 metres in 30 minutes.

What is her average speed?

A 3 km / hour

B 5 km / hour

C 10 km / hour

D 20 km / hour

29

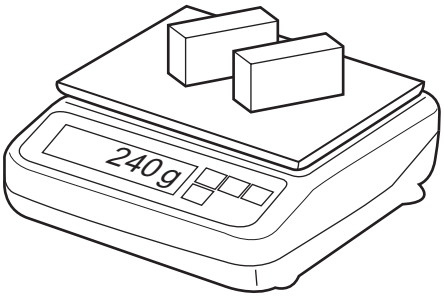

A shop-keeper places **two** identical blocks of cheese on a balance.

The combined mass of the two blocks of cheese is 240 g.

Each block measures 2.0 cm × 5.0 cm × 10.0 cm.

What is the density of the cheese?

A 0.42 g / cm^3 **B** 0.83 g / cm^3 **C** 1.2 g / cm^3 **D** 2.4 g / cm^3

30

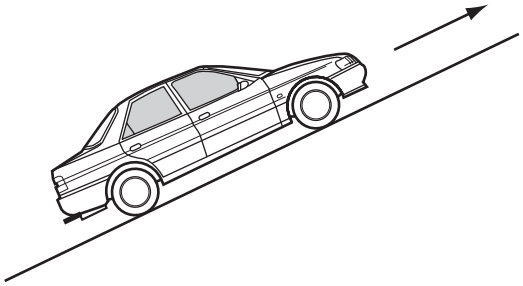

The speed of a car increases as it moves up a hill.

Which energy changes are taking place?

	gravitational energy	kinetic energy
A	decreasing	decreasing
B	increasing	decreasing
C	decreasing	increasing
D	increasing	increasing

© UCLES 2015

www.PapaCambridge.com

31 Cold water evaporates as molecules leave it.

Which molecules leave the water and from which part of the water do they leave?

	molecules that leave the water	where they leave from
A	least energetic	the surface only
B	least energetic	throughout the water
C	most energetic	the surface only
D	most energetic	throughout the water

32 The table shows the melting points and boiling points of four substances.

Which substance is a liquid at a room temperature of 20 °C?

	melting point / °C	boiling point / °C
A	–101	–35
B	–39	357
C	30	2100
D	327	1750

33 Which row is correct?

	conduction of heat	convection of heat
A	can happen in a solid	can happen in a solid
B	can happen in a solid	only happens in liquids and gases
C	only happens in liquids and gases	can happen in a solid
D	only happens in liquids and gases	only happens in liquids and gases

© UCLES 2015

www.PapaCambridge.com

34

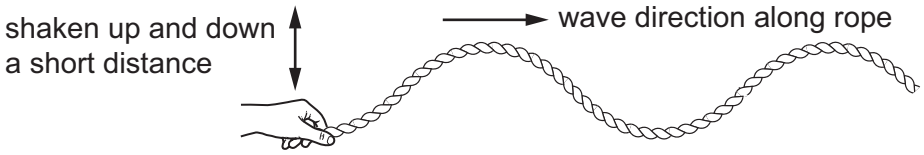

A student shakes one end of a long rope up and down. A wave travels along the rope in the direction shown.

The student now moves the rope up and down through a larger distance. He also shakes it fewer times each minute.

Which row shows the effects of these two changes?

	amplitude of the wave	frequency of the wave
A	decreases	decreases
B	decreases	increases
C	increases	decreases
D	increases	increases

35 Which diagram shows a ray of light passing through a glass block in air?

A

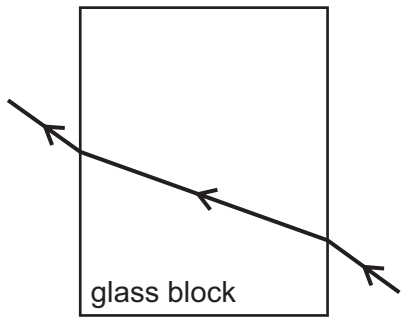

B

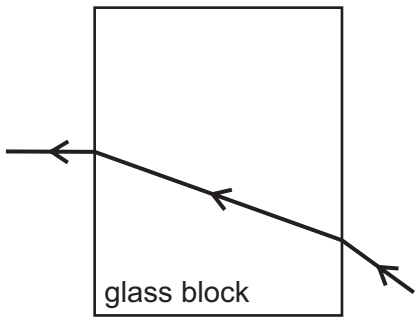

C

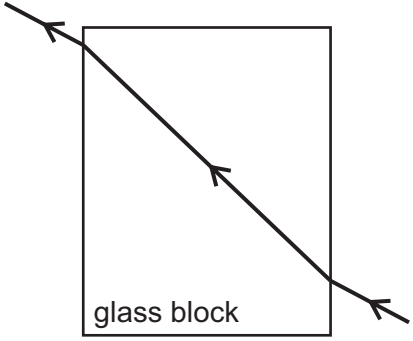

D

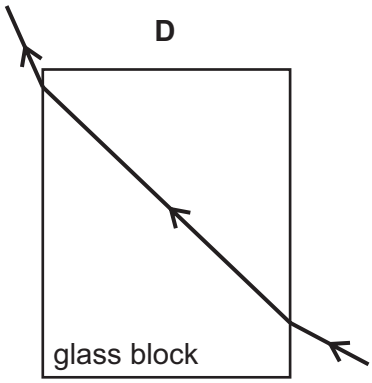

© UCLES 2015

www.PapaCambridge.com

36

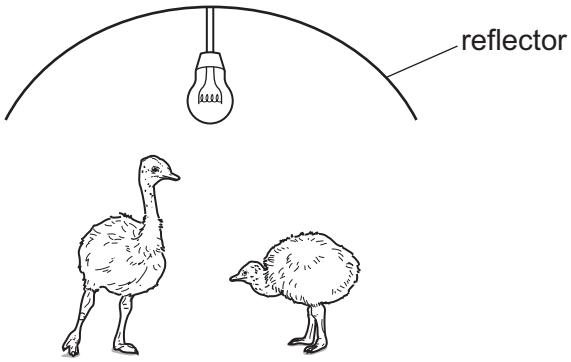

A filament lamp is used in a zoo to keep young animals warm.

What are the main types of wave given out by the lamp?

A visible light and infra-red

B visible light and microwaves

C visible light and radio waves

D visible light and X-rays

37 A loudspeaker is made to vibrate at four different frequencies.

Which frequency **cannot** produce a sound that a human can hear?

A 60 Hz **B** 600 Hz **C** 6.0 kHz **D** 60 kHz

38 A mains circuit can safely supply a current of 40 A.

A hairdryer takes 2 A. It is connected to the circuit by a lead which can safely carry up to 5 A.

Which fuse should be used to protect the hairdryer?

A 1 A fuse **B** 3 A fuse **C** 10 A fuse **D** 50 A fuse

© UCLES 2015

www.PapaCambridge.com

39 A voltmeter and an ammeter are used to determine the resistance of a lamp.

Which circuit shows the meters connected to take the necessary measurements?

A

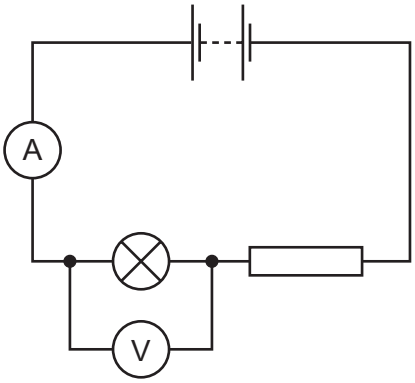

B

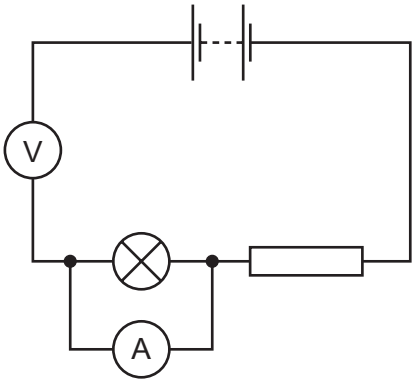

C

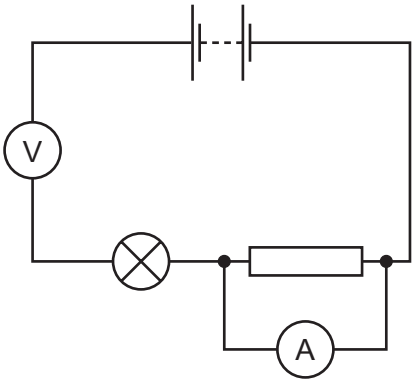

D

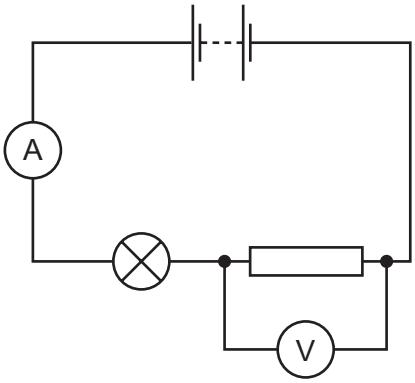

40

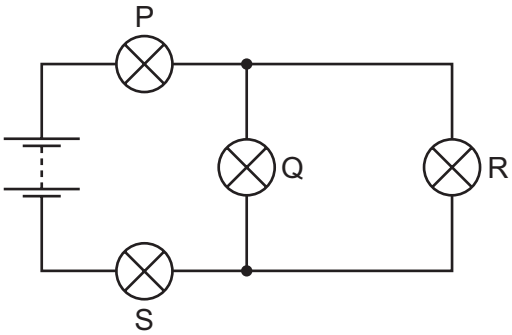

The diagram shows a circuit with four identical bulbs P, Q, R and S.

Which statement about the brightness of the bulbs is correct?

A P is the same brightness as Q.

B P is the same brightness as S.

C Q is brighter than S.

D R is brighter than P.

© UCLES 2015

BLANK PAGE

www.PapaCambridge.com

© UCLES 2015

BLANK PAGE

www.PapaCambridge.com

© UCLES 2015

BLANK PAGE

www.PapaCambridge.com

© UCLES 2015

DATA SHEET
The Periodic Table of the Elements

Group I	Group II											Group III	Group IV	Group V	Group VI	Group VII	Group 0
							1 **H** Hydrogen 1										4 **He** Helium 2
7 **Li** Lithium 3	9 **Be** Beryllium 4											11 **B** Boron 5	12 **C** Carbon 6	14 **N** Nitrogen 7	16 **O** Oxygen 8	19 **F** Fluorine 9	20 **Ne** Neon 10
23 **Na** Sodium 11	24 **Mg** Magnesium 12											27 **Al** Aluminium 13	28 **Si** Silicon 14	31 **P** Phosphorus 15	32 **S** Sulfur 16	35.5 **Cl** Chlorine 17	40 **Ar** Argon 18
39 **K** Potassium 19	40 **Ca** Calcium 20	45 **Sc** Scandium 21	48 **Ti** Titanium 22	51 **V** Vanadium 23	52 **Cr** Chromium 24	55 **Mn** Manganese 25	56 **Fe** Iron 26	59 **Co** Cobalt 27	59 **Ni** Nickel 28	64 **Cu** Copper 29	65 **Zn** Zinc 30	70 **Ga** Gallium 31	73 **Ge** Germanium 32	75 **As** Arsenic 33	79 **Se** Selenium 34	80 **Br** Bromine 35	84 **Kr** Krypton 36
85 **Rb** Rubidium 37	88 **Sr** Strontium 38	89 **Y** Yttrium 39	91 **Zr** Zirconium 40	93 **Nb** Niobium 41	96 **Mo** Molybdenum 42	**Tc** Technetium 43	101 **Ru** Ruthenium 44	103 **Rh** Rhodium 45	106 **Pd** Palladium 46	108 **Ag** Silver 47	112 **Cd** Cadmium 48	115 **In** Indium 49	119 **Sn** Tin 50	122 **Sb** Antimony 51	128 **Te** Tellurium 52	127 **I** Iodine 53	131 **Xe** Xenon 54
133 **Cs** Caesium 55	137 **Ba** Barium 56	139 **La** Lanthanum 57 *	178 **Hf** Hafnium 72	181 **Ta** Tantalum 73	184 **W** Tungsten 74	186 **Re** Rhenium 75	190 **Os** Osmium 76	192 **Ir** Iridium 77	195 **Pt** Platinum 78	197 **Au** Gold 79	201 **Hg** Mercury 80	204 **Tl** Thallium 81	207 **Pb** Lead 82	209 **Bi** Bismuth 83	**Po** Polonium 84	**At** Astatine 85	**Rn** Radon 86
Fr Francium 87	226 **Ra** Radium 88	227 **Ac** Actinium 89 †															

140 **Ce** Cerium 58	141 **Pr** Praseodymium 59	144 **Nd** Neodymium 60	**Pm** Promethium 61	150 **Sm** Samarium 62	152 **Eu** Europium 63	157 **Gd** Gadolinium 64	159 **Tb** Terbium 65	162 **Dy** Dysprosium 66	165 **Ho** Holmium 67	167 **Er** Erbium 68	169 **Tm** Thulium 69	173 **Yb** Ytterbium 70	175 **Lu** Lutetium 71
232 **Th** Thorium 90	**Pa** Protactinium 91	238 **U** Uranium 92	**Np** Neptunium 93	**Pu** Plutonium 94	**Am** Americium 95	**Cm** Curium 96	**Bk** Berkelium 97	**Cf** Californium 98	**Es** Einsteinium 99	**Fm** Fermium 100	**Md** Mendelevium 101	**No** Nobelium 102	**Lr** Lawrencium 103

*58-71 Lanthanoid series
†90-103 Actinoid series

Key

a	
X	a = relative atomic mass
	X = atomic symbol
b	b = proton (atomic) number

The volume of one mole of any gas is 24 dm^3 at room temperature and pressure (r.t.p.).

www.PapaCambridge.com

To avoid the issue of disclosure of answer-related information to candidates, all copyright acknowledgements are reproduced online in the Cambridge International Examinations Copyright Acknowledgements Booklet. This is produced for each series of examinations and is freely available to download at www.cie.org.uk after the live examination series.

© UCLES 2015