www.PapaCambridge.com

Cambridge International Examinations
Cambridge International General Certificate of Secondary Education

COMBINED SCIENCE **0653/13**

Paper 1 Multiple Choice **May/June 2015**

45 minutes

Additional Materials: Multiple Choice Answer Sheet
Soft clean eraser
Soft pencil (type B or HB is recommended)

READ THESE INSTRUCTIONS FIRST

Write in soft pencil.
Do not use staples, paper clips, glue or correction fluid.
Write your name, Centre number and candidate number on the Answer Sheet in the spaces provided unless this has been done for you.
DO **NOT** WRITE IN ANY BARCODES.

There are **forty** questions on this paper. Answer **all** questions. For each question there are four possible answers **A**, **B**, **C** and **D**.
Choose the **one** you consider correct and record your choice in **soft pencil** on the separate Answer Sheet.

Read the instructions on the Answer Sheet very carefully.

Each correct answer will score one mark. A mark will not be deducted for a wrong answer.
Any rough working should be done in this booklet.
A copy of the Periodic Table is printed on page 16.
Electronic calculators may be used.

This document consists of **16** printed pages.

© UCLES 2015

www.PapaCambridge.com

1 Which process produces an element that is excreted?

A fertilisation

B photosynthesis

C respiration

D transpiration

2

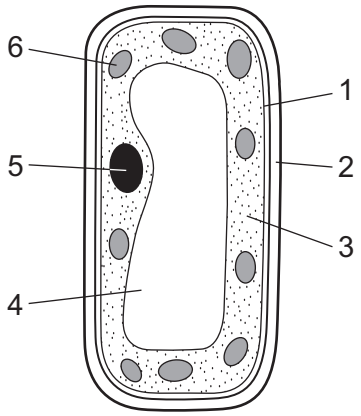

The diagram shows a palisade cell.

Which parts are found in plant cells and **not** in animal cells?

	1	2	3	4	5	6
A	✓	✗	✓	✓	✗	✗
B	✓	✗	✓	✗	✓	✗
C	✗	✓	✗	✓	✗	✓
D	✗	✓	✗	✗	✓	✓

3 Which substances may diffuse into and out of plant cells?

	into plant cells	out of plant cells
A	chlorophyll	oxygen
B	oxygen	water
C	starch	chlorophyll
D	water	starch

© UCLES 2015

www.PapaCambridge.com

4 When an apple is cut, the cut surface quickly turns brown. This is due to enzyme acti

Which action destroys the enzyme?

A brushing the cut surface with a strong sugar solution

B cutting the apple into smaller pieces

C dipping the cut apple in boiling water

D dipping the cut apple in cold water

5 Which nutrients are needed in the diet to produce strong bones?

	calcium	iron	vitamin C	vitamin D
A	✓	✓	✗	✗
B	✓	✗	✗	✓
C	✗	✓	✗	✓
D	✗	✗	✓	✓

6

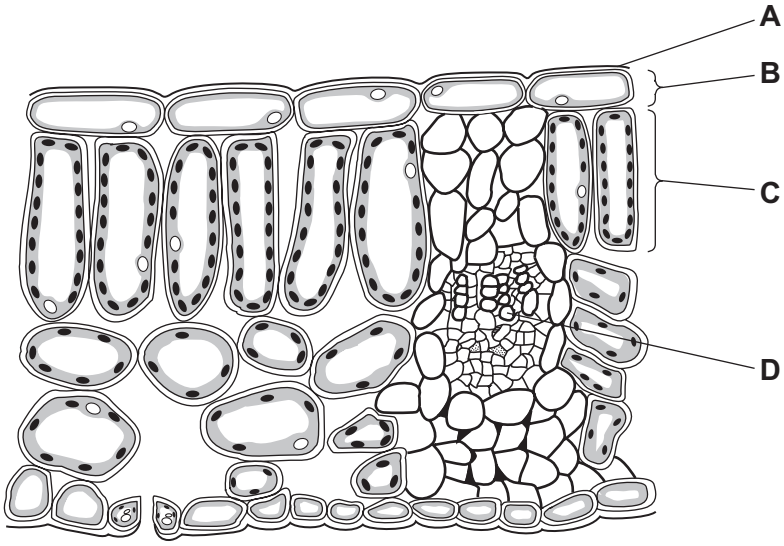

The diagram shows a section through a leaf.

Where are there cells that contain the light-absorbing structures?

www.PapaCambridge.com

7

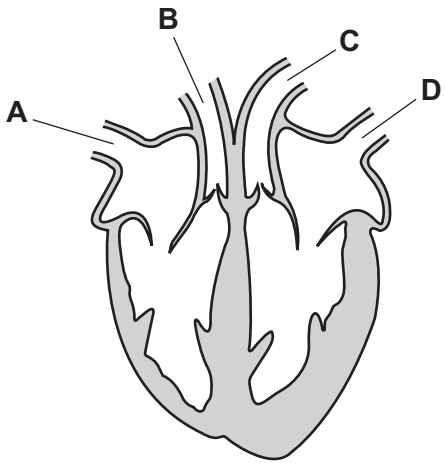

The diagram represents the human heart and associated blood vessels.

Which blood vessel carries deoxygenated blood away from the heart?

8 Which word is missing from the equation for a chemical reaction which takes place in living cells?

carbon dioxide + …… → oxygen + glucose

A enzyme

B fat

C starch

D water

9 Where in the body are hormones destroyed?

A gall bladder

B kidney

C liver

D pancreas

© UCLES 2015

www.PapaCambridge.com

10

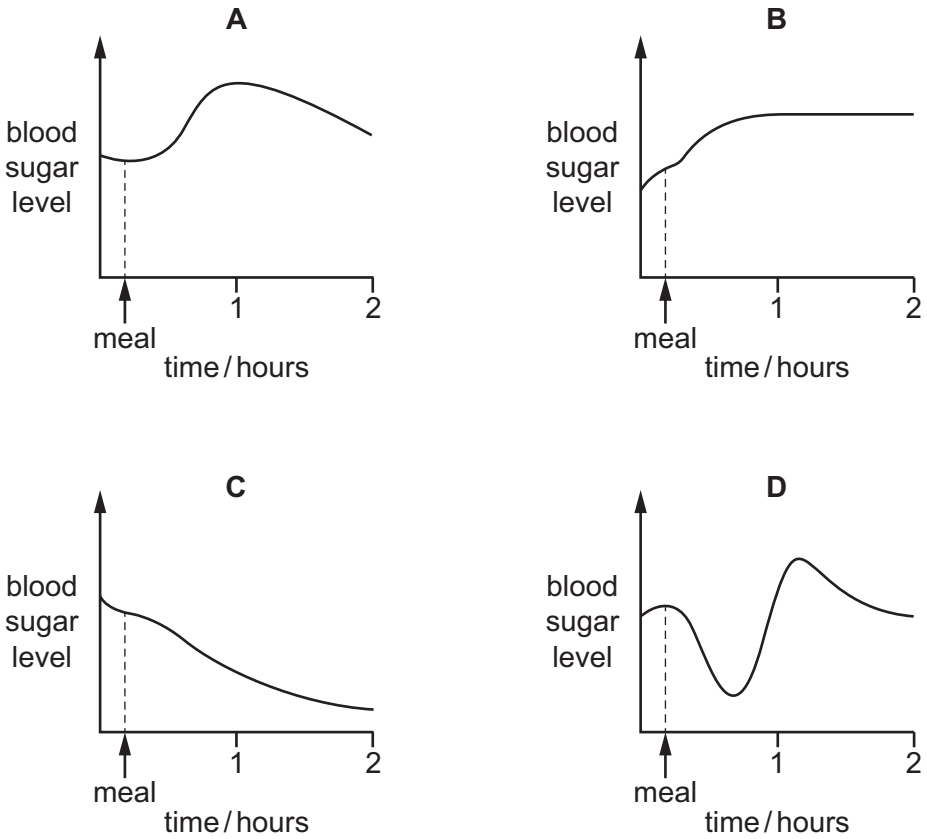

A healthy person does not eat for several hours but then has a meal rich in carbohyd

Which graph shows how the person's blood sugar level changes after the meal?

11

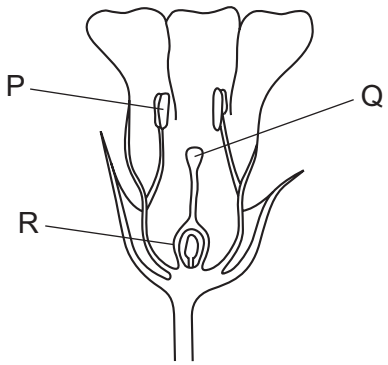

The diagram shows a section through a flower.

Which row correctly identifies the labelled parts of the flower?

	P	Q	R
A	anther	ovary	stigma
B	anther	stigma	ovary
C	stamen	carpel	sepal
D	stamen	sepal	carpel

© UCLES 2015

www.PapaCambridge.com

12

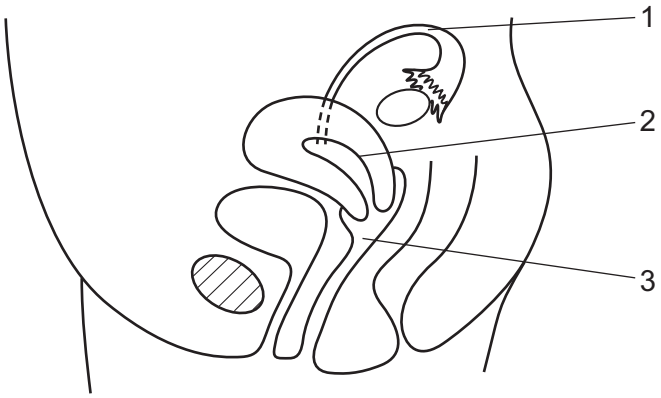

The diagram shows a side view of the female reproductive system in a human.

Where do fertilisation and implantation occur?

	fertilisation	implantation
A	1	2
B	2	1
C	2	3
D	3	2

13 When fossil fuels are burnt, what is released?

	energy	carbon dioxide	oxygen
A	✓	✓	✓
B	✓	✓	✗
C	✓	✗	✓
D	✗	✓	✓

© UCLES 2015

www.PapaCambridge.com

14

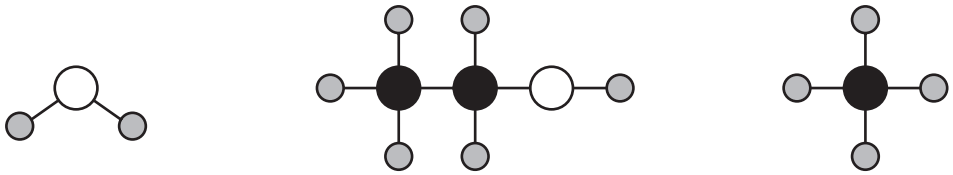

The structures of three molecules are shown.

water ethanol methane

How many atoms are in each of these molecules?

	water	ethanol	methane
A	2	3	2
B	2	4	5
C	3	3	2
D	3	9	5

15 Which method is used to determine the number of dyes present in ink?

A chromatography

B crystallisation

C distillation

D filtration

16 Fluorine and chlorine are in Group VII of the Periodic Table.

Which number increases by eight from fluorine to chlorine?

A the number of atoms in one molecule

B the number of electrons in one atom

C the number of electrons in one molecule

D the number of nucleons in one atom

17 Sodium nitrate contains one atom of sodium, one atom of nitrogen and three atoms of oxygen.

What is the formula of sodium nitrate?

A NaN_3O **B** $NaNO_3$ **C** SN_3O **D** SNO_3

© UCLES 2015

www.PapaCambridge.com

18 During the electrolysis of aqueous copper chloride, inert electrodes are placed in the

The copper chloride solution is the ……1…… .

Copper is deposited on the ……2…… when electricity is passed through the solution.

Which words correctly complete the gaps?

	gap 1	gap 2
A	electrode	anode
B	electrode	cathode
C	electrolyte	anode
D	electrolyte	cathode

19 Which change **must** take place in an endothermic reaction?

A Bubbles of gas are released.

B The mass decreases.

C The temperature decreases.

D The temperature increases.

20

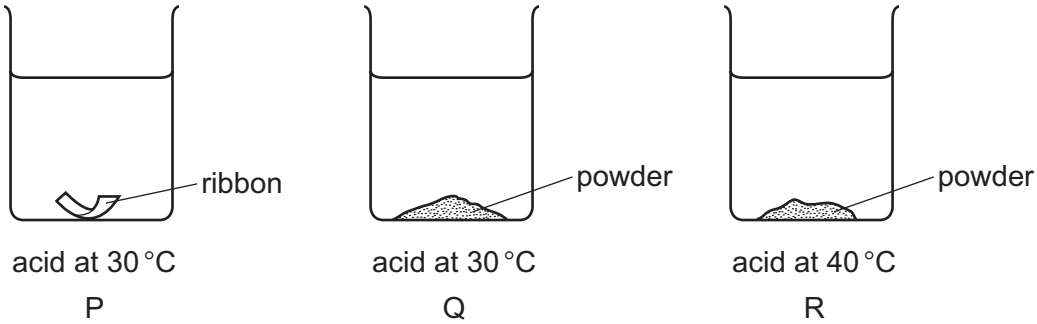

The diagram shows equal masses of magnesium added to equal volumes of acid of the same concentration.

What is the order of the speed of reaction?

	fastest →		slowest
A	P	R	Q
B	Q	R	P
C	R	P	Q
D	R	Q	P

© UCLES 2015

www.PapaCambridge.com

21 The following reactions occur in the blast furnace.

reaction 1: iron oxide + carbon monoxide → iron + carbon dioxide

reaction 2: iron oxide + carbon → iron + carbon monoxide

Which two substances are oxidised in these reactions?

A carbon and carbon monoxide

B carbon monoxide and carbon dioxide

C iron and carbon dioxide

D iron and iron oxide

22 The table shows the results of tests on an aqueous solution of X.

test	result
blue litmus paper	turns red
aqueous silver nitrate	white precipitate formed

What is X?

A HCl **B** HNO_3 **C** $NaCl$ **D** NaOH

23 Chromium is a transition metal.

Which properties are shown by chromium?

	high melting point	low density	acts as a catalyst
A	✓	✓	✓
B	✓	✓	✗
C	✓	✗	✓
D	✗	✓	✓

key
✓ = yes
✗ = no

© UCLES 2015

www.PapaCambridge.com

24 A new alloy is resistant to corrosion.

It costs about the same as aluminium but it is slightly poisonous.

Its density, compared with stainless steel and aluminium, is shown.

	aluminium	new alloy	stainless steel
density / g/cm^3	2.7	2.8	7.9

What is this new alloy used to make?

A aircraft frames

B cutlery

C electrical insulators

D food containers

25

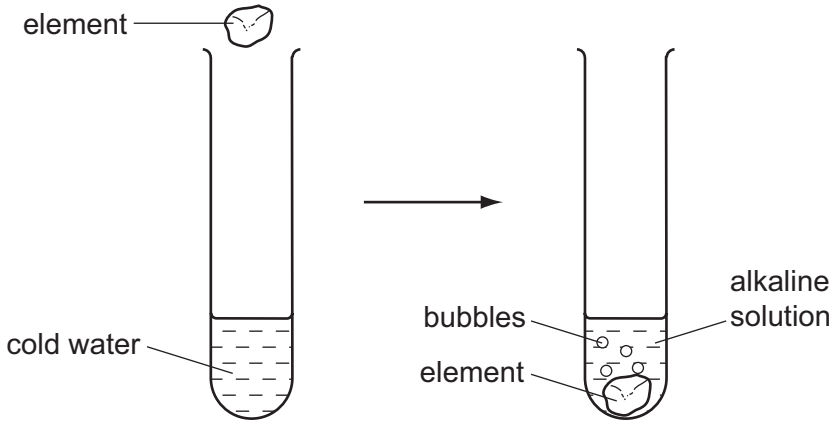

The diagram shows an element being added to cold water to form a gas and an alkaline solution.

What is the element?

A calcium

B carbon

C copper

D sulfur

26 Which process does **not** produce carbon dioxide?

A combustion of coal

B reaction of calcium carbonate with hydrochloric acid

C respiration

D rusting of iron

© UCLES 2015

www.PapaCambridge.com

27 Which gas is the main constituent of natural gas?

A carbon dioxide

B methane

C nitrogen

D oxygen

28 A student travels a distance of 6.0 km at a steady speed. She completes her journey in a time of 5.0 minutes.

What is her speed?

A 1.2 m / s **B** 20 m / s **C** 30 m / s **D** 50 m / s

29

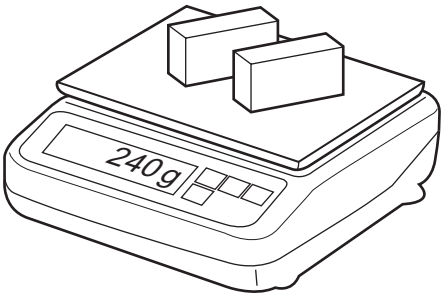

A shop-keeper places **two** identical blocks of cheese on a balance.

The combined mass of the two blocks of cheese is 240 g.

Each block measures 2.0 cm × 5.0 cm × 10.0 cm.

What is the density of the cheese?

A 0.42 g / cm^3 **B** 0.83 g / cm^3 **C** 1.2 g / cm^3 **D** 2.4 g / cm^3

30 Energy is stored in petrol and in a box of matches.

In which form is the energy stored in each?

	petrol	a box of matches
A	chemical	chemical
B	chemical	thermal
C	kinetic	chemical
D	kinetic	thermal

© UCLES 2015

www.PapaCambridge.com

31 A container of milk is wrapped in a wet cloth. Air blows over the cloth. The temperature of the milk changes as the water in the cloth evaporates.

Which statement is correct?

A The temperature of the milk falls because the less energetic water molecules escape from the cloth.

B The temperature of the milk falls because the more energetic water molecules escape from the cloth.

C The temperature of the milk rises because the less energetic water molecules escape from the cloth.

D The temperature of the milk rises because the more energetic water molecules escape from the cloth.

32

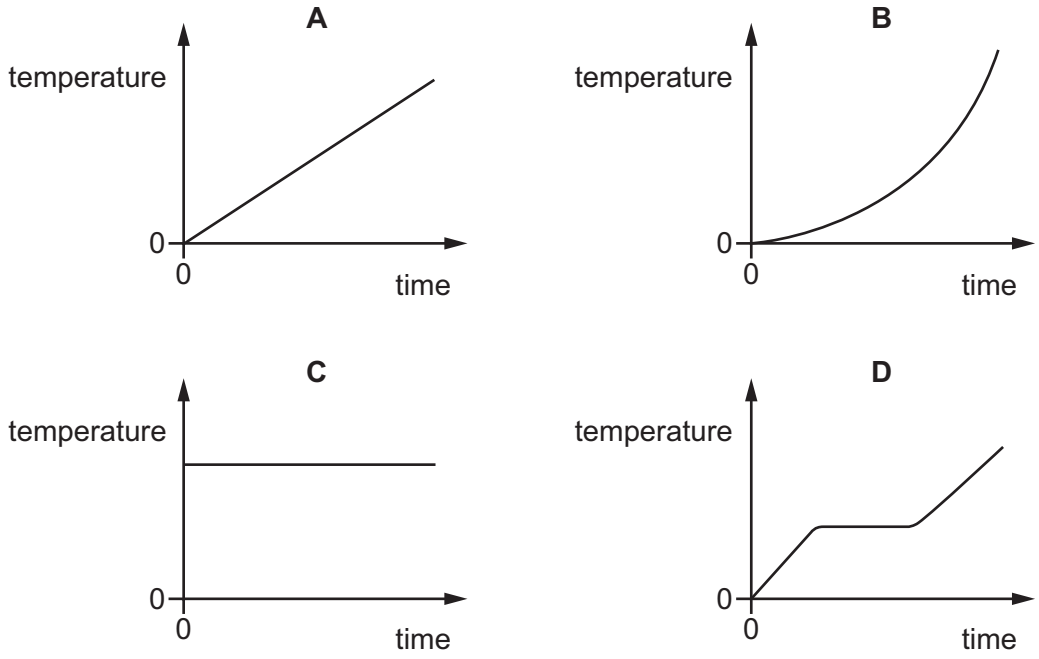

A pure solid is heated until it all becomes a liquid, and is then heated further.

Which graph shows how its temperature changes with time?

33 Which row is correct?

	conduction of heat	convection of heat
A	can happen in a solid	can happen in a solid
B	can happen in a solid	only happens in liquids and gases
C	only happens in liquids and gases	can happen in a solid
D	only happens in liquids and gases	only happens in liquids and gases

© UCLES 2015

www.PapaCambridge.com

34 Waves cause a small boat to move regularly up and down.

A student calculates the number of times that the boat moves up and down in one second.

Which wave property has he calculated?

A amplitude

B frequency

C speed

D wavelength

35

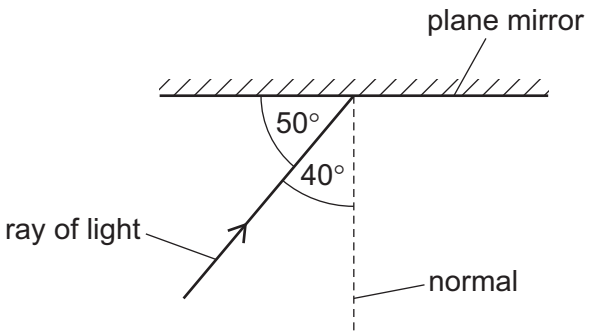

The diagram shows a ray of light striking a plane mirror.

The angle between the ray and the mirror is 50°.

What is the angle of reflection of the ray when it is reflected from the mirror?

A 40° **B** 50° **C** 80° **D** 100°

36

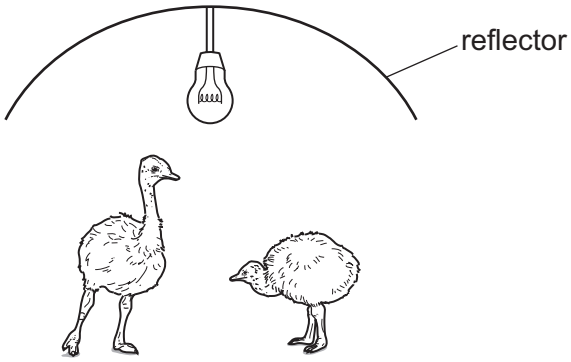

A filament lamp is used in a zoo to keep young animals warm.

What are the main types of wave given out by the lamp?

A visible light and infra-red

B visible light and microwaves

C visible light and radio waves

D visible light and X-rays

© UCLES 2015

www.PapaCambridge.com

37 A whistle produces a sound that dogs can hear. It cannot be heard by humans.

What is a possible frequency for the sound of the whistle?

A 0.025 kHz **B** 0.25 kHz **C** 2.5 kHz **D** 25 kHz

38

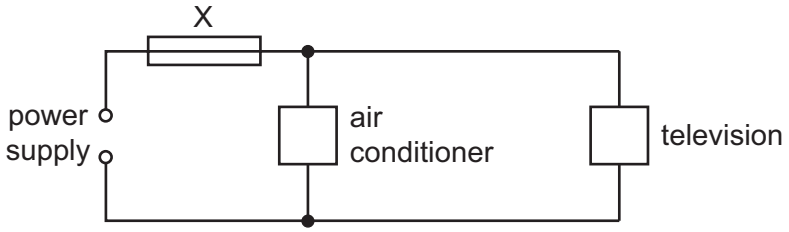

An air conditioner and a television are both connected to the same electrical circuit.

The current in the air conditioner is 9.0 A and the current in the television is 2.0 A.

Several different fuses are available.

Which fuse should be connected at X?

A 1 A **B** 3 A **C** 7 A **D** 13 A

39

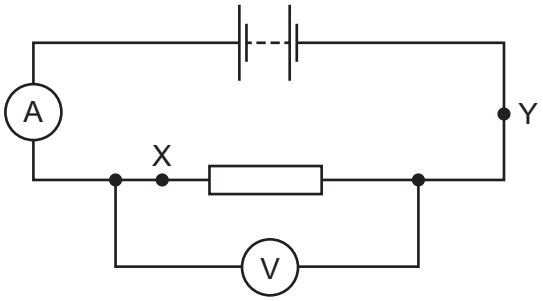

A student wishes to determine the resistance of a resistor. He sets up the circuit shown.

Which statement about the circuit is true?

A The ammeter and the voltmeter should change places.

B The circuit is correct.

C The voltmeter should be in position X.

D The voltmeter should be in position Y.

© UCLES 2015

www.PapaCambridge.com

40 The diagrams show different arrangements of identical resistors.

Which arrangement has the least resistance?

A

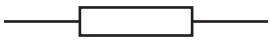

B

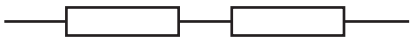

C

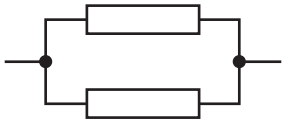

D

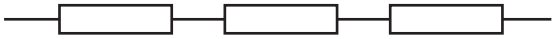

© UCLES 2015

DATA SHEET
The Periodic Table of the Elements

Group I	Group II											Group III	Group IV	Group V	Group VI	Group VII	Group 0
							1 **H** Hydrogen 1										4 **He** Helium 2
7 **Li** Lithium 3	9 **Be** Beryllium 4											11 **B** Boron 5	12 **C** Carbon 6	14 **N** Nitrogen 7	16 **O** Oxygen 8	19 **F** Fluorine 9	20 **Ne** Neon 10
23 **Na** Sodium 11	24 **Mg** Magnesium 12											27 **Al** Aluminium 13	28 **Si** Silicon 14	31 **P** Phosphorus 15	32 **S** Sulfur 16	35.5 **Cl** Chlorine 17	40 **Ar** Argon 18
39 **K** Potassium 19	40 **Ca** Calcium 20	45 **Sc** Scandium 21	48 **Ti** Titanium 22	51 **V** Vanadium 23	52 **Cr** Chromium 24	55 **Mn** Manganese 25	56 **Fe** Iron 26	59 **Co** Cobalt 27	59 **Ni** Nickel 28	64 **Cu** Copper 29	65 **Zn** Zinc 30	70 **Ga** Gallium 31	73 **Ge** Germanium 32	75 **As** Arsenic 33	79 **Se** Selenium 34	80 **Br** Bromine 35	84 **Kr** Krypton 36
85 **Rb** Rubidium 37	88 **Sr** Strontium 38	89 **Y** Yttrium 39	91 **Zr** Zirconium 40	93 **Nb** Niobium 41	96 **Mo** Molybdenum 42	**Tc** Technetium 43	101 **Ru** Ruthenium 44	103 **Rh** Rhodium 45	106 **Pd** Palladium 46	108 **Ag** Silver 47	112 **Cd** Cadmium 48	115 **In** Indium 49	119 **Sn** Tin 50	122 **Sb** Antimony 51	128 **Te** Tellurium 52	127 **I** Iodine 53	131 **Xe** Xenon 54
133 **Cs** Caesium 55	137 **Ba** Barium 56	139 **La** Lanthanum 57 *	178 **Hf** Hafnium 72	181 **Ta** Tantalum 73	184 **W** Tungsten 74	186 **Re** Rhenium 75	190 **Os** Osmium 76	192 **Ir** Iridium 77	195 **Pt** Platinum 78	197 **Au** Gold 79	201 **Hg** Mercury 80	204 **Tl** Thallium 81	207 **Pb** Lead 82	209 **Bi** Bismuth 83	**Po** Polonium 84	**At** Astatine 85	**Rn** Radon 86
Fr Francium 87	226 **Ra** Radium 88	227 **Ac** Actinium 89 †															

140 **Ce** Cerium 58	141 **Pr** Praseodymium 59	144 **Nd** Neodymium 60	**Pm** Promethium 61	150 **Sm** Samarium 62	152 **Eu** Europium 63	157 **Gd** Gadolinium 64	159 **Tb** Terbium 65	162 **Dy** Dysprosium 66	165 **Ho** Holmium 67	167 **Er** Erbium 68	169 **Tm** Thulium 69	173 **Yb** Ytterbium 70	175 **Lu** Lutetium 71
232 **Th** Thorium 90	**Pa** Protactinium 91	238 **U** Uranium 92	**Np** Neptunium 93	**Pu** Plutonium 94	**Am** Americium 95	**Cm** Curium 96	**Bk** Berkelium 97	**Cf** Californium 98	**Es** Einsteinium 99	**Fm** Fermium 100	**Md** Mendelevium 101	**No** Nobelium 102	**Lr** Lawrencium 103

*58-71 Lanthanoid series
†90-103 Actinoid series

Key

a	
X	a = relative atomic mass
	X = atomic symbol
b	b = proton (atomic) number

The volume of one mole of any gas is 24 dm^3 at room temperature and pressure (r.t.p.).

www.PapaCambridge.com

To avoid the issue of disclosure of answer-related information to candidates, all copyright acknowledgements are reproduced online in the Cambridge International Examinations Copyright Acknowledgements Booklet. This is produced for each series of examinations and is freely available to download at www.cie.org.uk after the live examination series.

© UCLES 2015