Centre Number	Candidate Number	Name

www.PapaCambridge.com

CAMBRIDGE INTERNATIONAL EXAMINATIONS
International General Certificate of Secondary Education

CO-ORDINATED SCIENCES **0654/01**

Paper 1 Multiple Choice

May/June 2003

45 minutes

Additional Materials: Multiple Choice Answer Sheet
Soft clean eraser
Soft pencil (type B or HB is recommended)

READ THESE INSTRUCTIONS FIRST

Write in soft pencil.
Do not use staples, paper clips, highlighters, glue or correction fluid.
Write your name, Centre number and candidate number on the answer sheet in the spaces provided unless this has been done for you.

There are **forty** questions on this paper. Answer **all** questions. For each question there are four possible answers **A**, **B**, **C**, and **D**.
Choose the **one** you consider correct and record your choice in **soft pencil** on the separate answer sheet.

Read the instructions on the Answer Sheet very carefully.

Each correct answer will score one mark. A mark will not be deducted for a wrong answer.
Any rough working should be done in this booklet.
A copy of the Periodic Table is printed on page 20.

This document consists of **17** printed pages and **3** blank pages.

UNIVERSITY of CAMBRIDGE

www.PapaCambridge.com

1

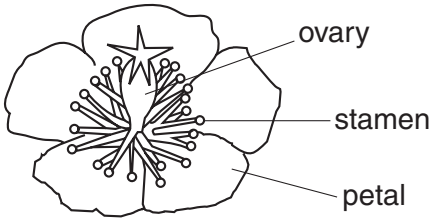

The diagram shows a flower.

Use the key to identify the flower.

1	Petals four	go to 2
	Petals five	go to 3
2	Ovary above the petals	flower **A**
	Ovary below the petals	flower **B**
3	Stamens less than five	flower **C**
	Stamens more than five	flower **D**

2

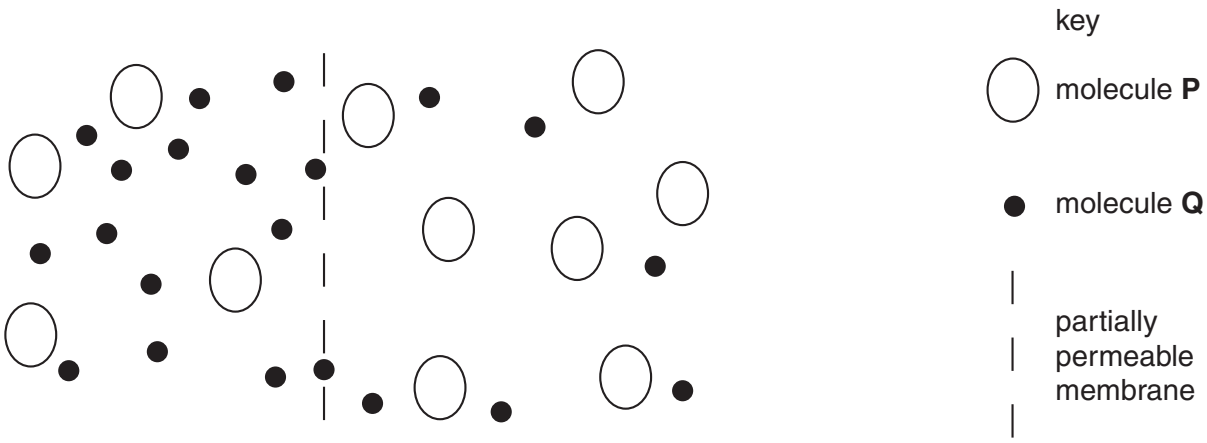

The diagram shows a partially permeable membrane through which molecules pass only by osmosis.

What is molecule **Q**?

A amino acid

B starch

C sugar

D water

www.PapaCambridge.com

3 What is the main support for the stems of woody plants?

A cartilage

B lignin

C phloem

D turgidity

4

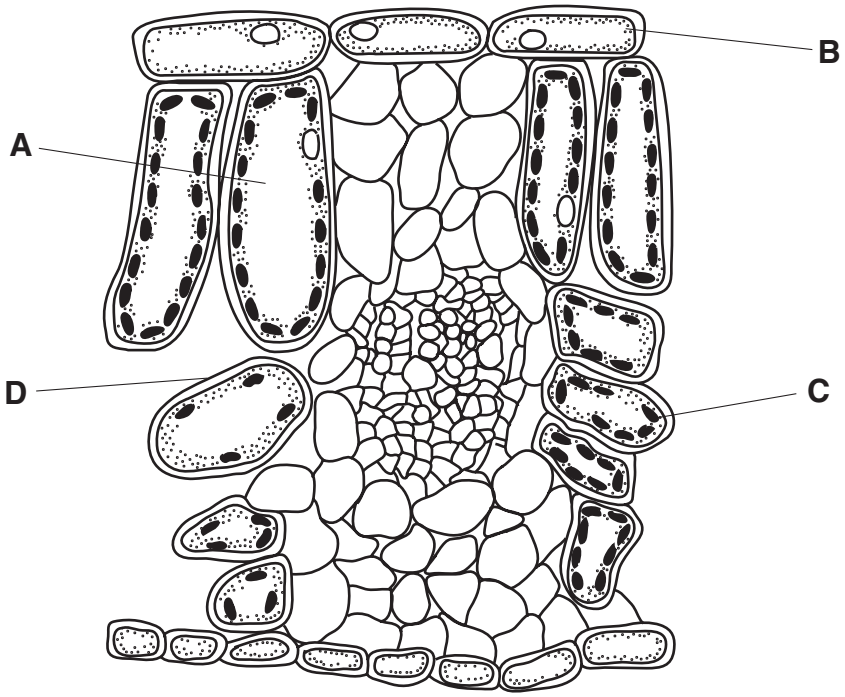

The diagram shows a section through a green leaf.

Where are carbohydrates made?

5 Which are products of respiration?

A carbon dioxide and nitrogen

B carbon dioxide and water

C nitrogen and water

D oxygen and carbon dioxide

www.PapaCambridge.com

6

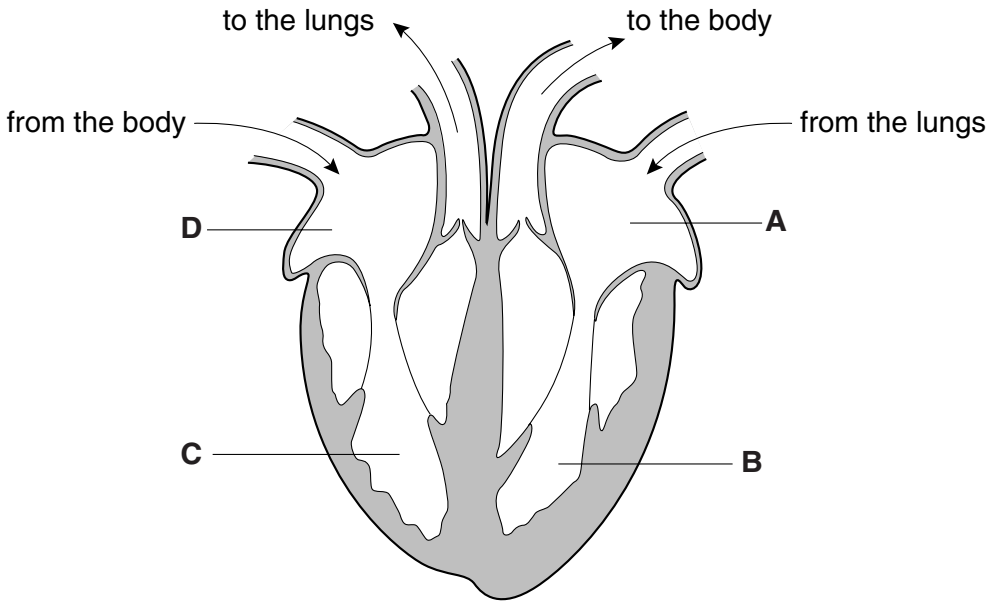

From which chamber of the human heart is blood pumped most strongly?

Mackean (adapted)

7 Which of the following is part of a haemoglobin molecule?

A calcium

B iron

C vitamin C

D vitamin D

8 The table shows the amount of protein and fat in 100 g samples of some foods.

foods	protein / g	fat / g
meat	18.0	17.0
bread	9.0	1.5
fish	18.0	0.5
eggs	13.0	11.0
potato chips	4.0	9.0

Which foods are the best value for body-building?

A bread and meat

B bread and potato chips

C meat and eggs

D meat and fish

www.PapaCambridge.com

9 What is **always** released when respiration takes place?

A carbon dioxide

B energy

C lactic acid

D water

10

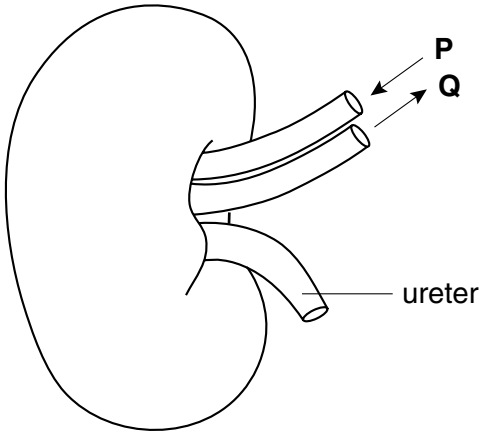

The diagram shows a human kidney and its blood supply.

Compared with the blood in vessel **P**, the blood in **Q** has

A less urea and less oxygen.

B less urea and more oxygen.

C more urea and less oxygen.

D more urea and more oxygen.

11 A student placed four sets of seeds in different conditions.

Which set of conditions must be kept constant to show the effect of temperature on germination?

A temperature and water only

B temperature only

C temperature, water and oxygen

D water, oxygen and light intensity

www.PapaCambridge.com

12

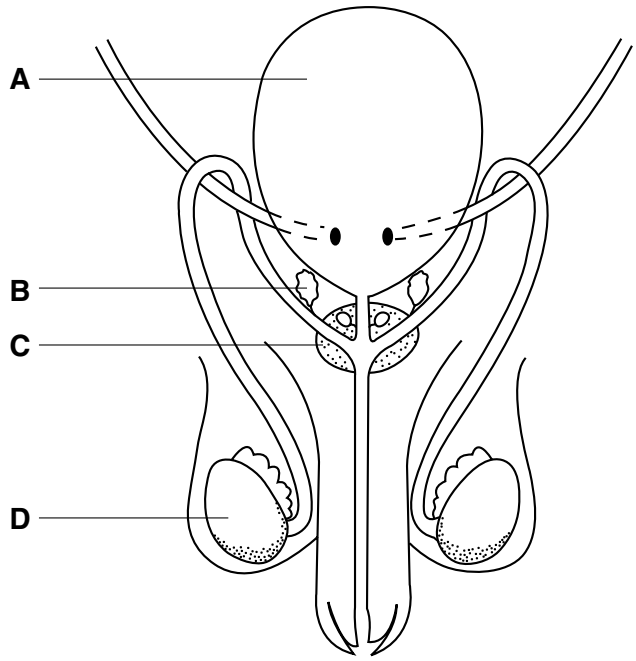

The diagram shows the human male reproductive system.

In which region are sperms produced?

13 A heterozygous tall plant was crossed with a pure-breeding short plant of the same species. The resulting seeds were collected and grown to produce the next generation.

What were the approximate percentages of tall and short offspring?

	percentage of tall offspring	percentage of short offspring
A	25	75
B	50	50
C	75	25
D	100	0

14

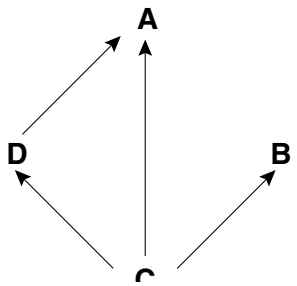

The diagram shows a food web of four organisms. The arrows in the diagram show the flow of energy in the food web.

Which organism is a producer?

www.PapaCambridge.com

15

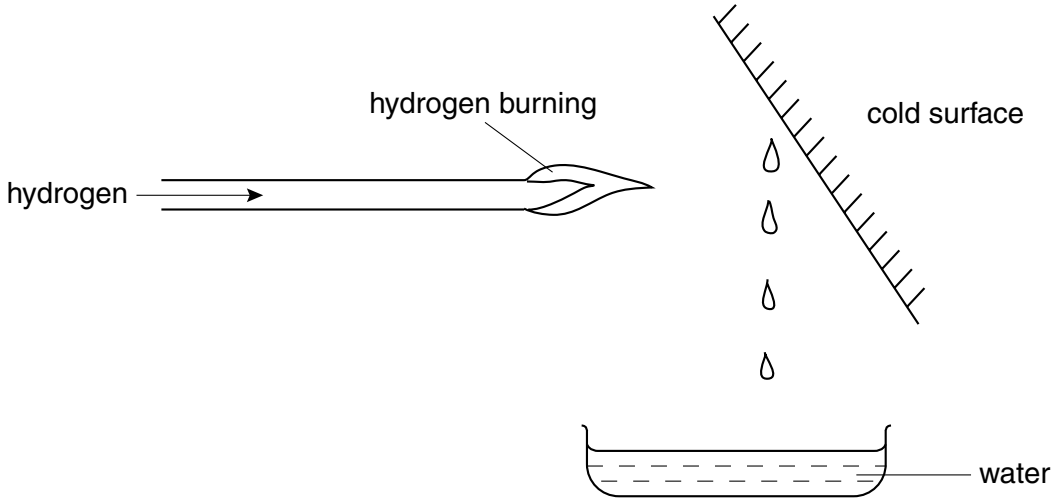

Hydrogen is burnt in air, as shown.

What happens?

A Atoms of water are formed.

B The element water is formed.

C The compound water is formed.

D The mixture water is formed.

16 Element X can form 4 covalent bonds. Element Y can form 2 covalent bonds.

What is the simplest formula of the compound formed by X and Y?

A XY_2

B X_2Y

C X_2Y_4

D X_4Y_2

www.PapaCambridge.com

17 Samples of four different materials are tested in the experiments shown.

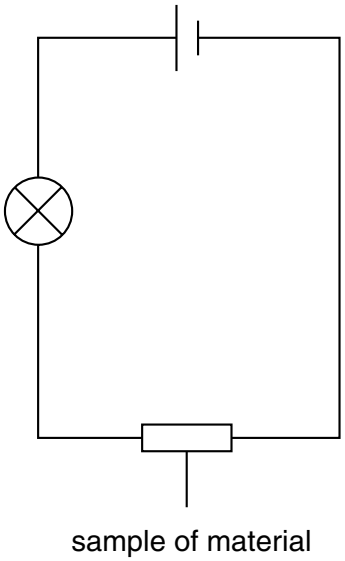

experiment 1

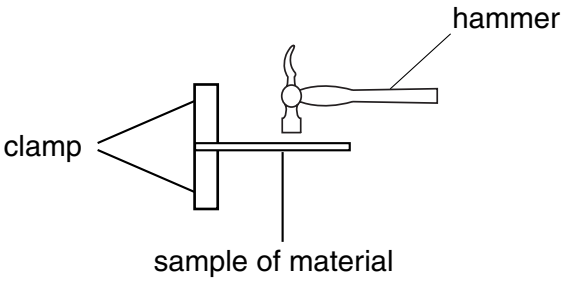

experiment 2

The results are given in the table.

Which material is a metal?

material	experiment 1	experiment 2
A	lamp does not light	bends
B	lamp does not light	breaks
C	lamp lights	bends
D	lamp lights	breaks

18 Which words correctly complete the gaps below?

Molecules of .....1..... join together to form .....2..... that is thermoplastic and .....3..... on heating.

	gap 1	gap 2	gap 3
A	a monomer	a polymer	hardens
B	a monomer	a polymer	softens
C	a polymer	a monomer	hardens
D	a polymer	a monomer	softens

www.PapaCambridge.com

19

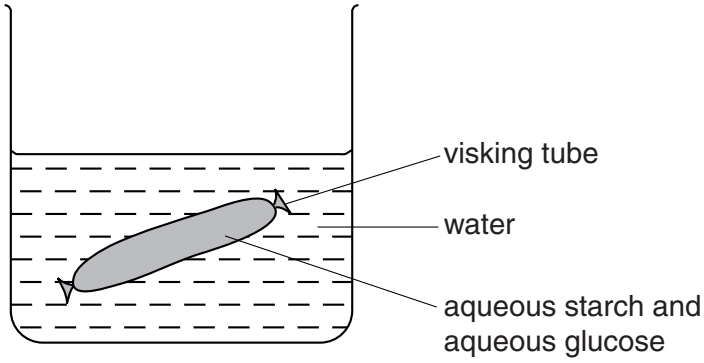

Visking tubing is partially permeable. A length of this tubing is filled with aqueous starch and glucose, placed in pure water and left for an hour.

Iodine tests and Benedict's tests are then carried out. The results are shown below.

liquid tested	iodine test	Benedict's test
inside visking tubing	blue/black	orange/red suspension
outside visking tubing	no change	orange/red suspension

Which substances can pass through the tubing?

A both glucose and starch

B only glucose

C only starch

D neither glucose nor starch

20

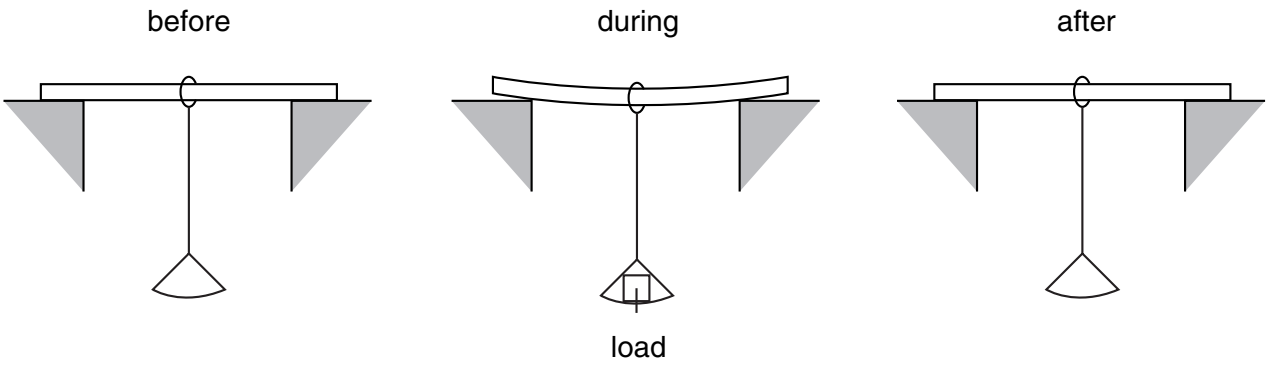

A material is tested as shown.

Which property of the material is being tested?

A elasticity

B electrical conductivity

C hardness

D porosity

www.PapaCambridge.com

21 The names and formulae of four minerals are shown.

Which mineral does **not** contain a metallic element?

bauxite	Al_2O_3
galena	PbS
horn silver	AgCl
quartz	SiO_2

A bauxite

B galena

C horn silver

D quartz

22 The catalytic converter in the exhaust of a car brings about the following reaction.

$$2NO + 2CO \longrightarrow 2CO_2 + N_2$$

Which changes take place?

	oxidation	reduction
A	✓	✓
B	✓	✗
C	✗	✓
D	✗	✗

23 Tests on some 10 cm^3 samples of tap water give the following results.

test	result
add 2 cm^3 of soap solution and shake	no lather
boil the tap water, add 2 cm^3 of soap solution and shake	lather
add acidified aqueous barium nitrate	white precipitate

What do the results show about the tap water?

A It is hard and contains chloride ions.

B It is hard and contains sulphate ions.

C It is soft and contains chloride ions.

D It is soft and contains sulphate ions.

www.PapaCambridge.com

24 Which of the following is formed as a result of the weathering of rocks?

A limestone

B methane

C soil

D water

25 Which metal is used with aqueous sodium hydroxide to test for nitrate ions in solution?

A aluminium

B copper

C magnesium

D tin

26

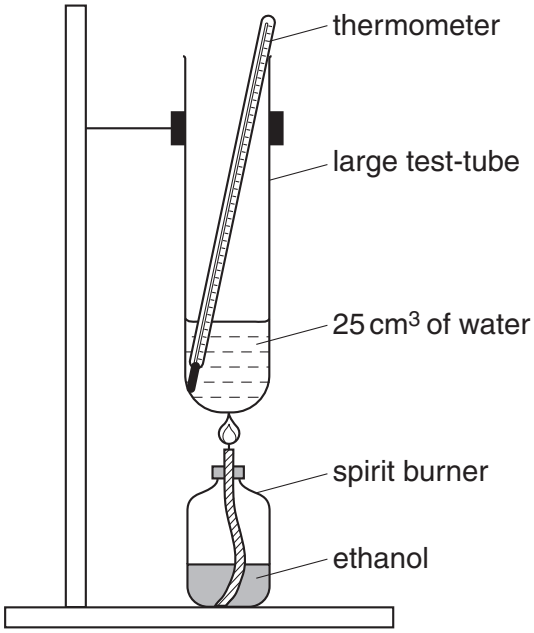

Ethanol is burnt in a spirit burner as shown.

The mass of the burner and its contents is measured before and after the experiment. The thermometer is read before and after the experiment.

What are the expected results?

	mass of burner and contents	thermometer reading
A	decreases	increases
B	decreases	stays the same
C	increases	increases
D	increases	stays the same

www.PapaCambridge.com

27 The order of reactivity of three metals **X**, **Y** and **Z** is shown.

least reactive ⟶ most reactive

X **Y** **Z**

Which statement is correct?

A **X** displaces **Y** from its salts.

B **X** displaces **Z** from its salts.

C **Y** displaces **Z** from its salts.

D **Z** displaces **X** from its salts.

28

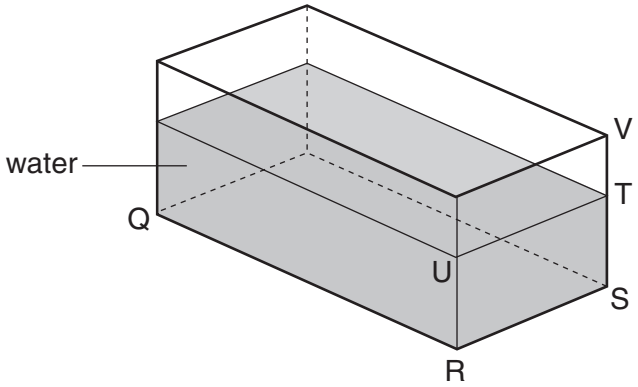

A glass tank contains some water.

The length QR and the width RS of the tank are known.

What other distance needs to be measured in order to be able to calculate the volume of the water?

A ST **B** SV **C** TU **D** TV

29 A tunnel has a length of 50 km. A car takes 20 min to travel between the two ends of the tunnel.

What is the average speed of the car?

A 2.5 km / h

B 16.6 km / h

C 150 km / h

D 1000 km / h

www.PapaCambridge.com

30

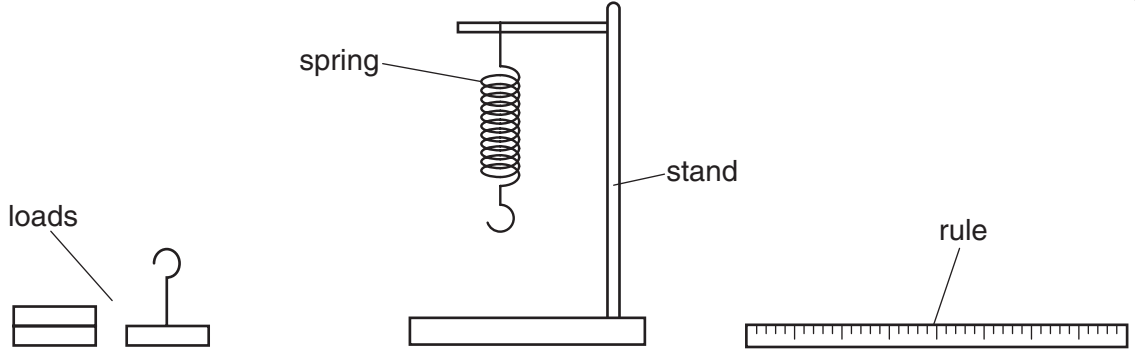

A spring is suspended from a stand. Loads are added and the extensions are measu

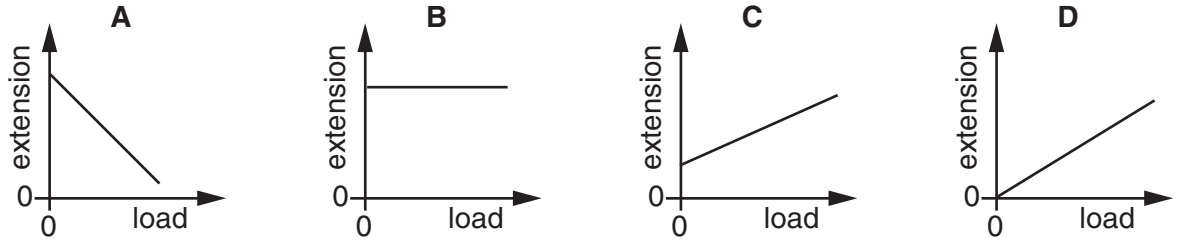

Which graph shows the result of plotting extension against load?

31 When water evaporates, some molecules escape.

Which molecules escape?

A the molecules at the bottom of the liquid with less energy than others

B the molecules at the bottom of the liquid with more energy than others

C the molecules at the surface with less energy than others

D the molecules at the surface with more energy than others

32 A person holds a glass beaker in one hand and fills it quickly with hot water. It takes several seconds before his hand starts to feel the heat.

Why is there this delay?

A Glass is a poor conductor of heat.

B Glass is a good conductor of heat.

C Water is a poor conductor of heat.

D Water is a good conductor of heat.

www.PapaCambridge.com

33 What causes refraction when light travels from air into glass?

A The amplitude of the light waves changes.

B The colour of the light changes.

C The frequency of the light waves changes.

D The speed of the light changes.

34 A woman tunes her radio to a station broadcasting on 200 m.

What does the 200 m tell her about the radio wave?

A its amplitude

B its frequency

C its speed

D its wavelength

35 Which diagram correctly shows rays passing through a camera lens?

A

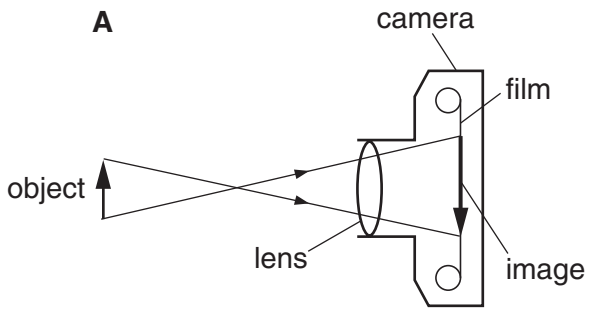

B

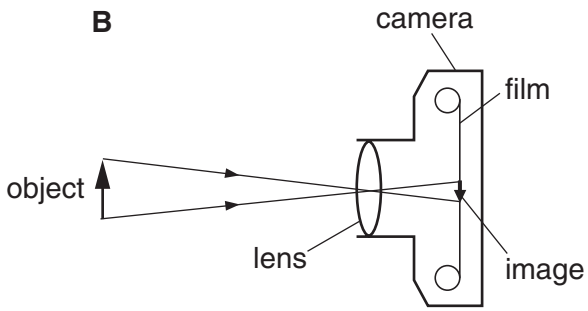

C

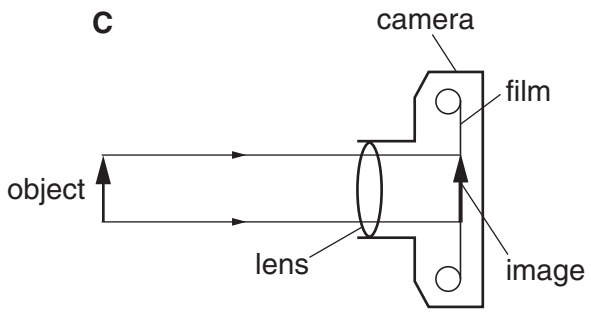

D

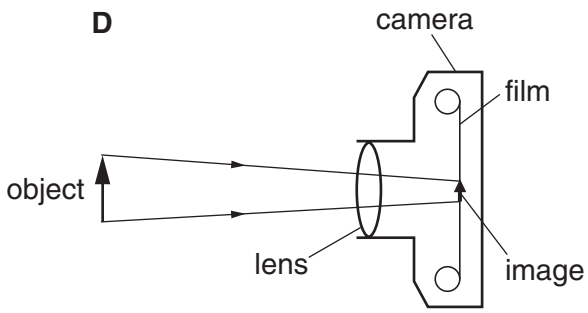

www.PapaCambridge.com

36

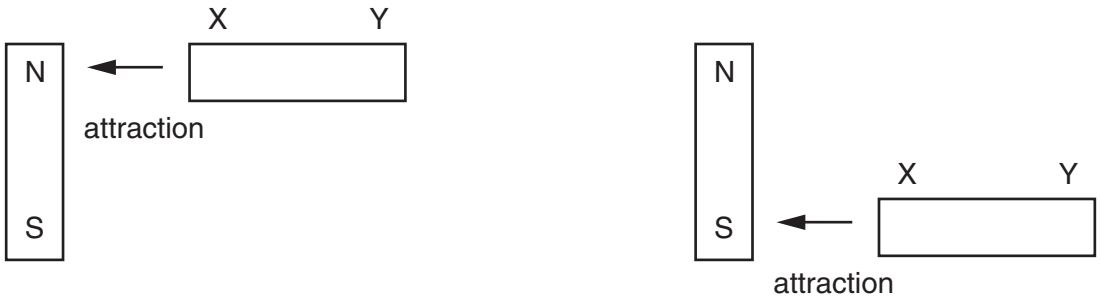

A metal rod XY is placed near a magnet. End X is attracted when it is placed near the north pole of the magnet, and also when it is placed near to the south pole.

How does end Y behave when it is placed, in turn, near to the two poles of the magnet?

	Y near north pole	Y near south pole
A	attraction	attraction
B	attraction	repulsion
C	repulsion	attraction
D	repulsion	repulsion

37

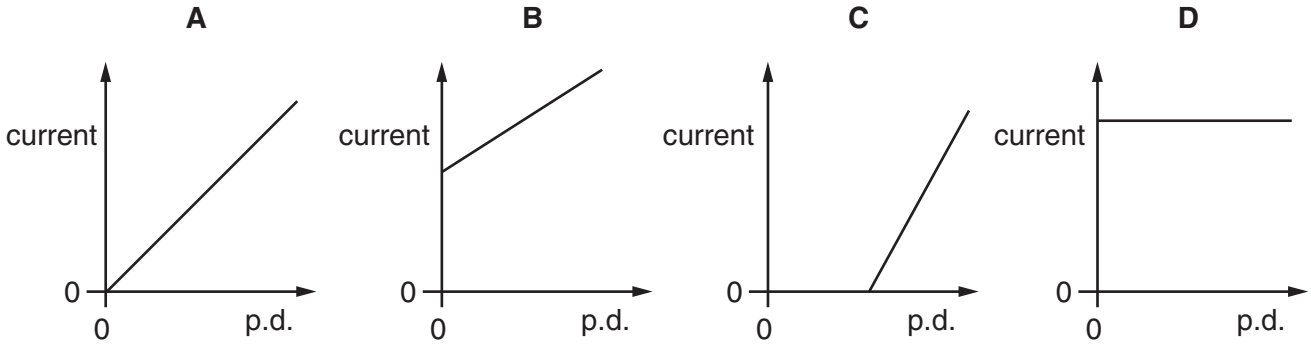

When the potential difference (p.d.) across a piece of resistance wire is changed, the current through the wire also changes.

The temperature of the wire is kept the same.

Which graph shows how the p.d. and current are related?

www.PapaCambridge.com

38

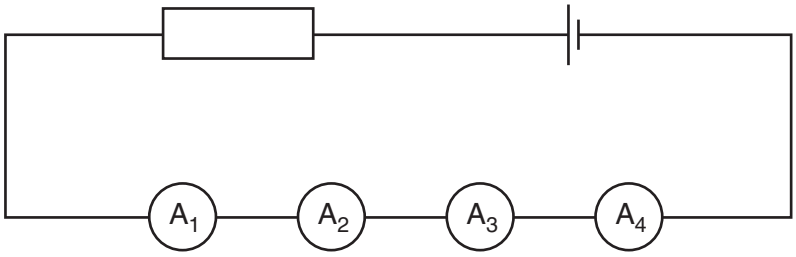

Two faulty ammeters and two perfect ammeters are connected in series in the circuit

The readings on the ammeters are

A_1 2.9 A

A_2 3.1 A

A_3 3.1 A

A_4 3.3 A

Which two ammeters are faulty?

A A_1 and A_2 **B** A_1 and A_4 **C** A_2 and A_3 **D** A_3 and A_4

39 Which type of radiation can be stopped by a sheet of paper?

A α-particles

B β-particles

C γ-rays

D X-rays

40 The half-life of a radioactive substance is 5 hours. A sample is tested and found to contain 0.48 g of the substance.

How much of the substance was present in the sample 20 hours before the sample was tested?

A 0.03 g

B 0.12 g

C 1.92 g

D 7.68 g

BLANK PAGE

www.PapaCambridge.com

BLANK PAGE

www.PapaCambridge.com

BLANK PAGE

www.PapaCambridge.com

DATA SHEET
The Periodic Table of the Elements

Group

I	II											III	IV	V	VI	VII	0
							1 **H** Hydrogen 1										4 **He** Helium 2
7 **Li** Lithium	9 **Be** Beryllium 4											11 **B** Boron 5	12 **C** Carbon 6	14 **N** Nitrogen 7	16 **O** Oxygen 8	19 **F** Fluorine 9	20 **Ne** Neon 10
23 **Na** Sodium	24 **Mg** Magnesium 12											27 **Al** Aluminium 13	28 **Si** Silicon 14	31 **P** Phosphorus 15	32 **S** Sulphur 16	35.5 **Cl** Chlorine 17	40 **Ar** Argon 18
39 **K** otassium	40 **Ca** Calcium 20	45 **Sc** Scandium 21	48 **Ti** Titanium 22	51 **V** Vanadium 23	52 **Cr** Chromium 24	55 **Mn** Manganese 25	56 **Fe** Iron 26	59 **Co** Cobalt 27	59 **Ni** Nickel 28	64 **Cu** Copper 29	65 **Zn** Zinc 30	70 **Ga** Gallium 31	73 **Ge** Germanium 32	75 **As** Arsenic 33	79 **Se** Selenium 34	80 **Br** Bromine 35	84 **Kr** Krypton 36
85 **Rb** Rubidium	88 **Sr** Strontium 38	89 **Y** Yttrium 39	91 **Zr** Zirconium 40	93 **Nb** Niobium 41	96 **Mo** Molybdenum 42	**Tc** Technetium 43	101 **Ru** Ruthenium 44	103 **Rh** Rhodium 45	106 **Pd** Palladium 46	108 **Ag** Silver 47	112 **Cd** Cadmium 48	115 **In** Indium 49	119 **Sn** Tin 50	122 **Sb** Antimony 51	128 **Te** Tellurium 52	127 **I** Iodine 53	131 **Xe** Xenon 54
133 **Cs** Caesium	137 **Ba** Barium 56	139 **La** Lanthanum 57 *	178 **Hf** Hafnium 72	181 **Ta** Tantalum 73	184 **W** Tungsten 74	186 **Re** Rhenium 75	190 **Os** Osmium 76	192 **Ir** Iridium 77	195 **Pt** Platinum 78	197 **Au** Gold 79	201 **Hg** Mercury 80	204 **Tl** Thallium 81	207 **Pb** Lead 82	209 **Bi** Bismuth 83	**Po** Polonium 84	**At** Astatine 85	**Rn** Radon 86
Fr Francium	226 **Ra** Radium 88	227 **Ac** Actinium 89 †															

140 **Ce** Cerium 58	141 **Pr** Praseodymium 59	144 **Nd** Neodymium 60	**Pm** Promethium 61	150 **Sm** Samarium 62	152 **Eu** Europium 63	157 **Gd** Gadolinium 64	159 **Tb** Terbium 65	162 **Dy** Dysprosium 66	165 **Ho** Holmium 67	167 **Er** Erbium 68	169 **Tm** Thulium 69	173 **Yb** Ytterbium 70	175 **Lu** Lutetium 71
232 **Th** Thorium 90	**Pa** Protactinium 91	238 **U** Uranium 92	**Np** Neptunium 93	**Pu** Plutonium 94	**Am** Americium 95	**Cm** Curium 96	**Bk** Berkelium 97	**Cf** Californium 98	**Es** Einsteinium 99	**Fm** Fermium 100	**Md** Mendelevium 101	**No** Nobelium 102	**Lr** Lawr 10

3-71 Lanthanoid series
0-103 Actinoid series

a **X** b	a = relative atomic mass X = atomic symbol b = proton (atomic) number

The volume of one mole of any gas is 24 dm^3 at room temperature and pressure (r.t.p.).

www.PapaCambridge.com