www.PapaCambridge.com

UNIVERSITY OF CAMBRIDGE INTERNATIONAL EXAMINATIONS
International General Certificate of Secondary Education

**CO-ORDINATED SCIENCES** **0654/01**

Paper 1 Multiple Choice

May/June 2006

**45 minutes**

Additional Materials: Multiple Choice Answer Sheet
Soft clean eraser
Soft pencil (type B or HB is recommended)

**READ THESE INSTRUCTIONS FIRST**

Write in soft pencil.
Do not use staples, paper clips, highlighters, glue or correction fluid.
Write your name, Centre number and candidate number on the Answer Sheet in the spaces provided unless this has been done for you.

There are **forty** questions on this paper. Answer **all** questions. For each question there are four possible answers **A**, **B**, **C** and **D**.
Choose the **one** you consider correct and record your choice in **soft pencil** on the separate Answer Sheet.

**Read the instructions on the Answer Sheet very carefully.**

Each correct answer will score one mark. A mark will not be deducted for a wrong answer.
Any rough working should be done in this booklet.
A copy of the Periodic Table is printed on page 20.

This document consists of **17** printed pages and **3** blank pages.

IB06 06_0654_01/3RP
© UCLES 2006

www.PapaCambridge.com

**1**

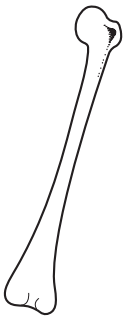

The diagram shows a bone from the human arm.

Use the key to identify the bone.

i Has a distinct socket at one end..... go to ii
Has no distinct socket at one end..... go to iii

ii Broad and flat in shape..... **A**
Rod-like in shape..... **B**

iii Has a rounded structure that fits into a socket..... **C**
Has no rounded structure..... **D**

**2**

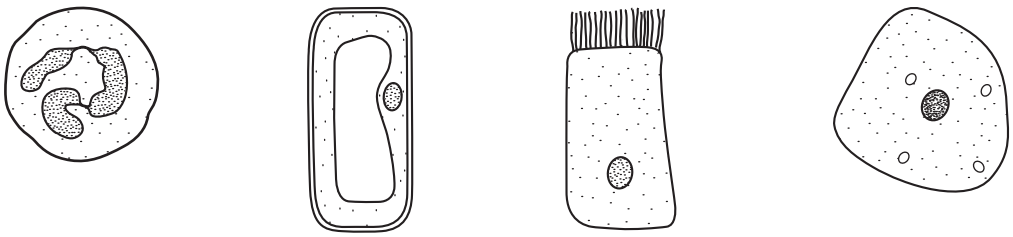

The diagram shows four cells.

Which cell is a plant cell?

**A** **B** **C** **D**

www.PapaCambridge.com

**3**

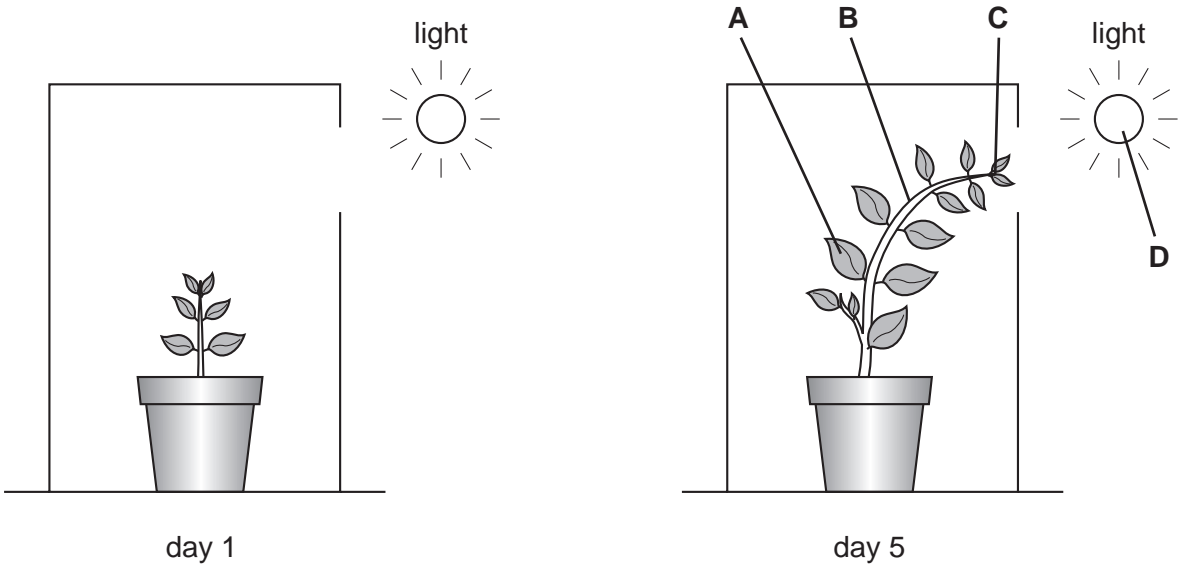

The diagram shows two stages in the growth of a plant inside a black box.

Light enters the box through a hole in one side.

Which part is the effector?

**4** Air is moved in and out of the lungs by changes in the volume of the chest cavity.

In which structure are there muscles that help to bring this about?

**A** alveolus

**B** bronchus

**C** diaphragm

**D** trachea

**5**

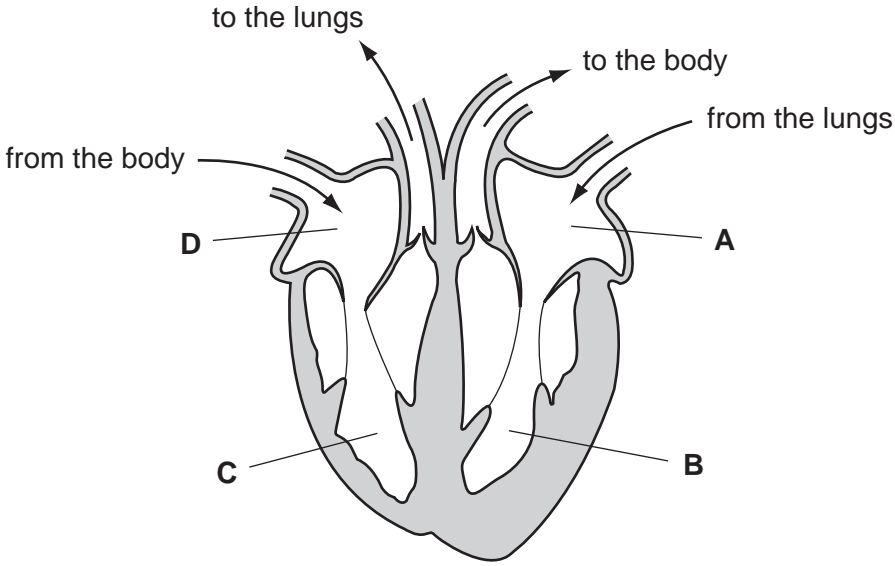

From which chamber of the human heart is blood pumped most strongly?

www.PapaCambridge.com

**6**

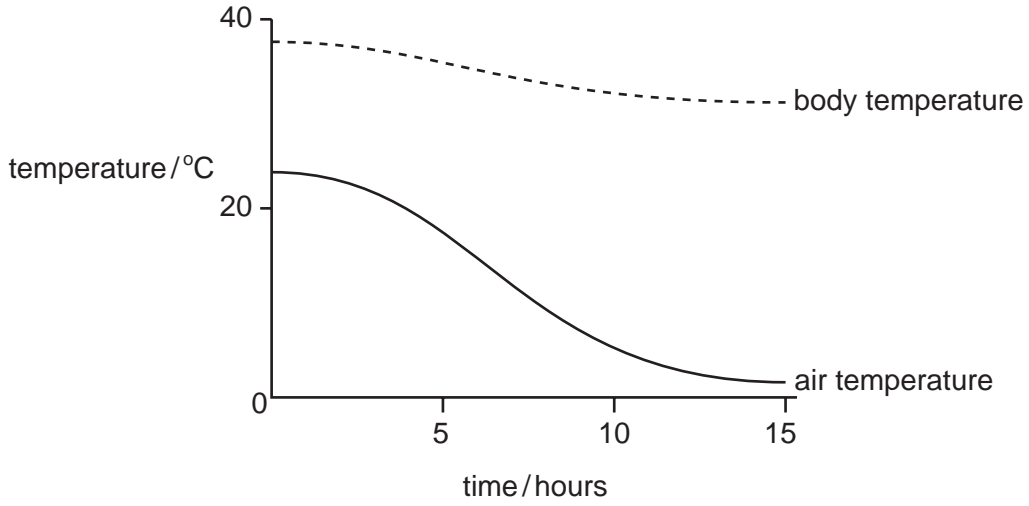

The graph shows how a person's body temperature changes with changing air tempe

Which process provides the energy for maintaining the body temperature as shown in the graph?

**A** breathing

**B** digestion

**C** excretion

**D** respiration

**7** A food contains reducing sugar, but no starch.

What colours will be obtained if samples of the food are tested with Benedict's reagent and with iodine solution?

| | Benedict's test | iodine test |
|---|---|---|
| **A** | blue | blue-black |
| **B** | blue | brown |
| **C** | red-orange | blue-black |
| **D** | red-orange | brown |

**8** Which bones form a joint at the shoulder?

**A** humerus and radius

**B** humerus and scapula

**C** ulna and radius

**D** ulna and scapula

www.PapaCambridge.com

**9**

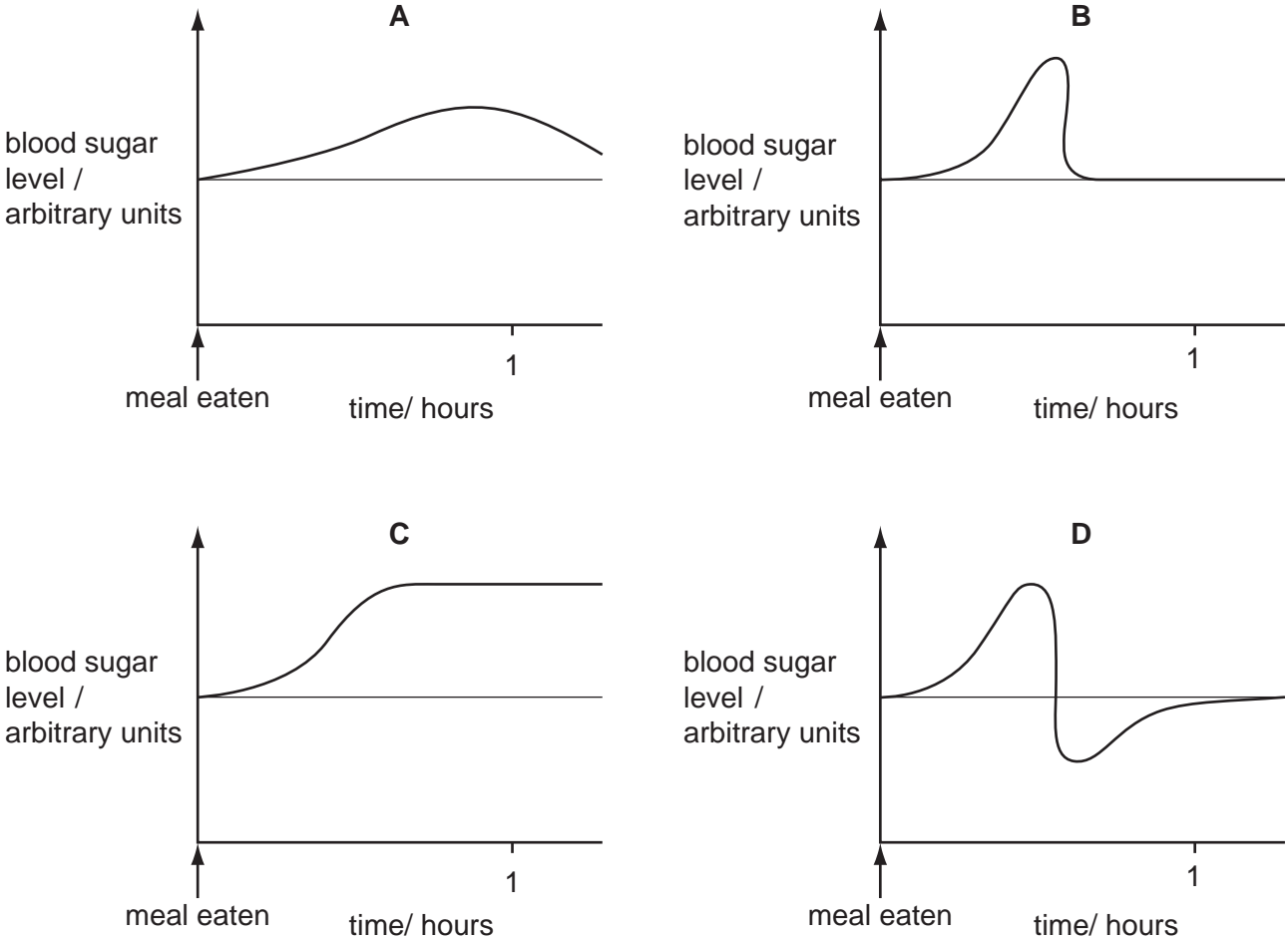

The graphs show changes in the amount of sugar in the blood after a person has ea meal.

Which graph shows changes in the amount of blood sugar of a person with untreated diabete

**10** Where does fertilisation take place in a flowering plant?

**A** anther

**B** bud

**C** ovule

**D** stigma

**11** An organism has 28 chromosomes in each body cell.

How many chromosomes would there be in a gamete of the same organism?

**A** 7 **B** 14 **C** 28 **D** 56

www.PapaCambridge.com

**12** Dung beetles lay their eggs in the dung of plant-eating mammals like buffalo. Bu[illegible]lt beetles and their young stages eat the undigested food in the dung.

Which shows this food relationship?

**A** buffalo → dung beetles
buffalo → grass

**B** dung beetles → grass → buffalo

**C** grass → dung beetles → buffalo

**D** grass → buffalo
grass → dung beetles

**13** Which organisms increase the amount of nitrogen gas in the air?

**A** decomposing bacteria

**B** denitrifying bacteria

**C** nitrifying bacteria

**D** nitrogen fixing bacteria

**14**

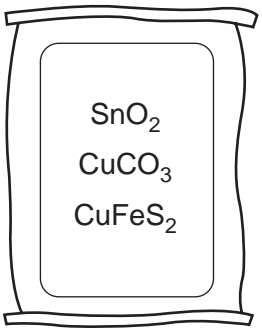

The diagram shows a sack containing a mixture of three minerals.

Which element is **not** present in the mixture?

**A** cobalt

**B** copper

**C** iron

**D** tin

www.PapaCambridge.com

**15** Heating a metal compound in a Bunsen flame turns the flame green.

Which metal ion is present in the compound?

**A** calcium

**B** copper

**C** potassium

**D** sodium

**16** Which process produces molecules with longer chains?

**A** combustion of hydrocarbon

**B** cracking

**C** fractional distillation of crude oil

**D** polymerisation

**17**

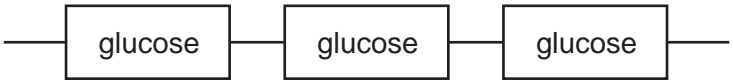

The diagram shows part of a polymer molecule.

Which polymers can be represented by this diagram?

| | cellulose | protein | starch |
|---|---|---|---|
| **A** | ✓ | ✓ | ✓ |
| **B** | ✓ | ✓ | ✗ |
| **C** | ✓ | ✗ | ✓ |
| **D** | ✗ | ✓ | ✓ |

www.PapaCambridge.com

**18** The table shows the name and formula of four metal ores.

| | name | formula |
|---|---|---|
| 1 | chalcopyrite | $CuFeS_2$ |
| 2 | ilmenite | $FeTiO_3$ |
| 3 | malachite | $Cu_2CO_3(OH)_2$ |
| 4 | wolframite | $FeWO_4$ |

Which metal ores contain two different metals?

**A** 1 and 3 only

**B** 2 and 4 only

**C** 1, 2 and 4 only

**D** 2, 3 and 4 only

**19** Compound **X** is an important industrial raw material.

Products obtained from the electrolysis of its concentrated aqueous solution include:

- a gas that bleaches damp litmus paper,
- a gas that ignites with a pop,
- an alkali.

What is compound **X**?

**A** copper(II) sulphate

**B** hydrochloric acid

**C** sodium carbonate

**D** sodium chloride

www.PapaCambridge.com

**20** Small amounts of barium nitrate and sand are shaken with separate samples of w
test-tubes. The test-tubes are left to stand.

Which two diagrams show the behaviour of the barium nitrate and sand?

**A**

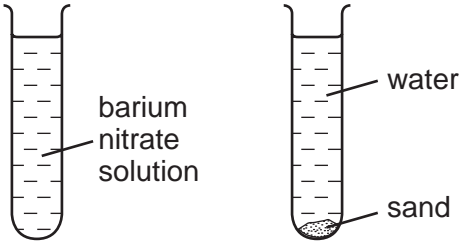


**B**

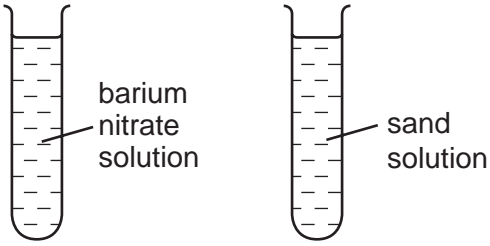


**C**

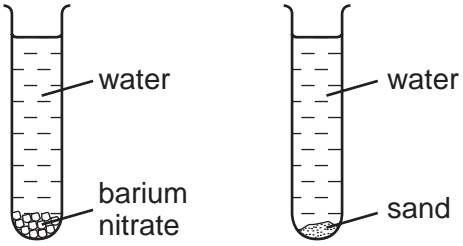


**D**

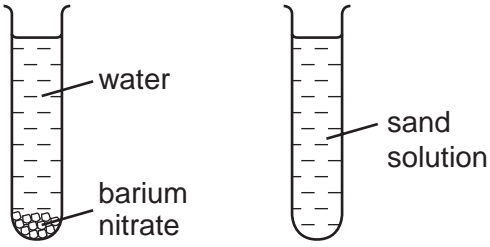


**21** A sample of tap water forms a scum, rather than a lather, with soap solution.

This shows that the tap water is …X… and that it contains …Y… ions.

What are X and Y?

| | X | Y |
|---|---|---|
| **A** | hard | calcium |
| **B** | hard | sodium |
| **C** | soft | calcium |
| **D** | soft | sodium |

www.PapaCambridge.com

**22** Modern synthetic dyes have largely replaced natural plant dyes.

This is because, compared with natural plant dyes, synthetic dyes …X… readily fade in s
and can be made in a …Y… choice of colours.

Which words correctly complete gaps X and Y?

| | X | Y |
|---|---|---|
| **A** | less | bigger |
| **B** | less | smaller |
| **C** | more | bigger |
| **D** | more | smaller |

**23** How may the compounds in chlorophyll be separated?

**A** chemotherapy

**B** chromatography

**C** distillation

**D** emulsification

**24** A fuel used for cooking food is the hydrocarbon …X… that burns in an …Y… reaction.

Which words correctly complete gaps X and Y?

| | X | Y |
|---|---|---|
| **A** | coke | endothermic |
| **B** | coke | exothermic |
| **C** | methane | endothermic |
| **D** | methane | exothermic |

www.PapaCambridge.com

**25** The table shows the results of adding three metals, X, Y and Z, to water and to dilute hydrochloric acid.

| metal | reaction with | |
|---|---|---|
| | water | dilute hydrochloric acid |
| X | no reaction | no reaction |
| Y | violent reaction | explodes |
| Z | bubbles slowly | bubbles vigorously |

What is the order of reactivity of the three metals?

| | most reactive → | | least reactive |
|---|---|---|---|
| **A** | X | Y | Z |
| **B** | Y | X | Z |
| **C** | Y | Z | X |
| **D** | Z | Y | X |

**26** An element X has a high melting point and its oxide, $X_2O_3$, is coloured.

How are X and $X_2O_3$ described?

| | X | $X_2O_3$ |
|---|---|---|
| **A** | transition metal | acidic |
| **B** | transition metal | basic |
| **C** | non-metal | acidic |
| **D** | non-metal | basic |

**27**

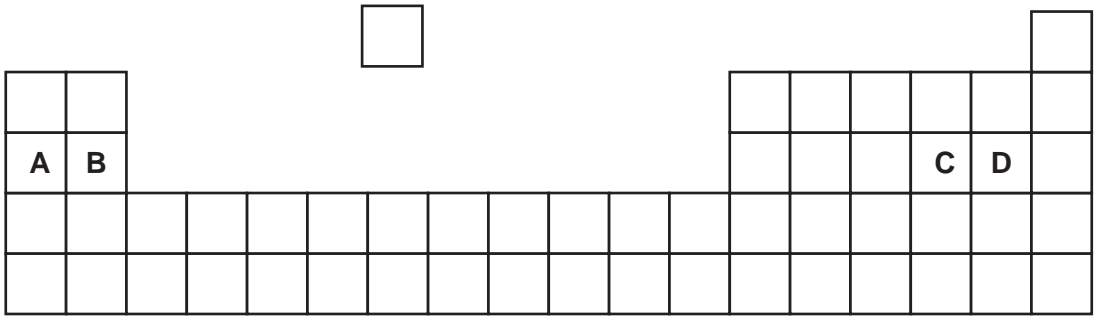

The positions of four elements are shown on the outline of part of the Periodic Table.

Which element would form an ion with two positive charges?

www.PapaCambridge.com

**28**

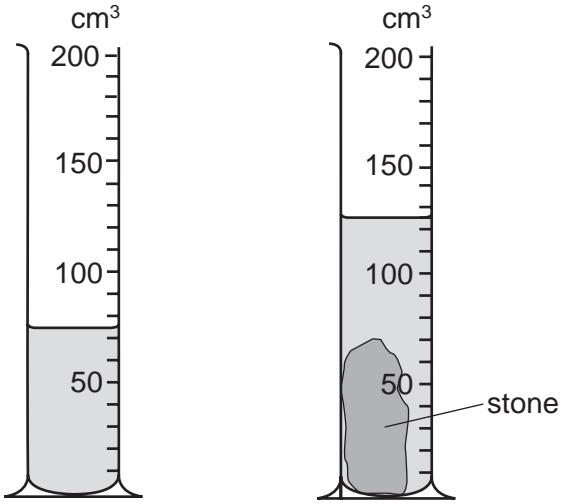

A measuring cylinder contains some water. When a stone is put in the water, the leve

What is the volume of the stone?

**A** 50 $cm^3$ **B** 70 $cm^3$ **C** 75 $cm^3$ **D** 125 $cm^3$

**29**

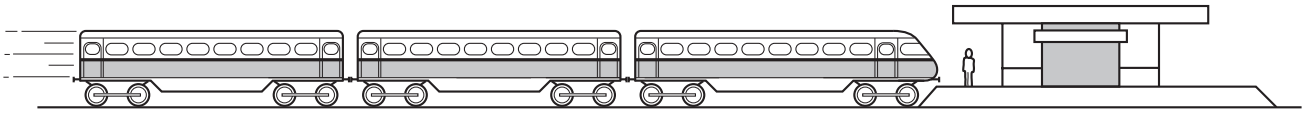

A child is standing on the platform of a station, watching the trains.

A train travelling at 30 m / s takes 3 s to pass the child.

What is the length of the train?

**A** 10m **B** 30m **C** 90m **D** 135m

**30** Which form of energy do we receive directly from the Sun?

**A** chemical

**B** light

**C** nuclear

**D** sound

www.PapaCambridge.com

**31**

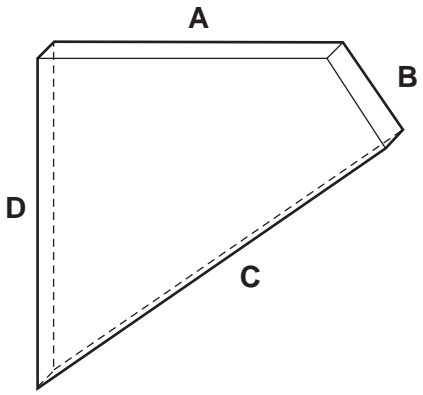

The diagram shows a thick sheet of glass.

Which edge must it stand on to cause the greatest pressure?

**32**

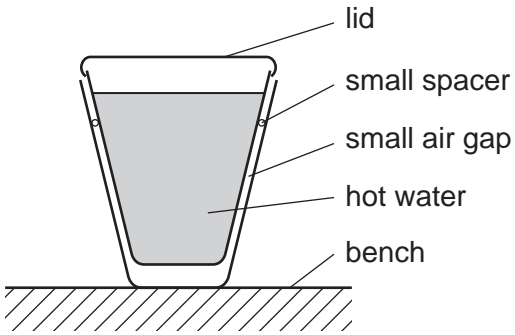

Two plastic cups are placed one inside the other. Hot water is poured into the inner cup and a lid is put on top as shown.

Which statement is correct?

**A** Heat loss by radiation is prevented by the small air gap.

**B** No heat passes through the sides of either cup.

**C** The bench is heated by convection from the bottom of the outer cup.

**D** The lid is used to reduce heat loss by convection.

**33** Which is the best description of the speed of a water wave?

**A** the distance between one wave crest and the next

**B** the distance between the crest of a wave and a trough

**C** the distance that a particle of water moves up and down in one second

**D** the distance that a wavefront moves along the surface in one second

www.PapaCambridge.com

**34**

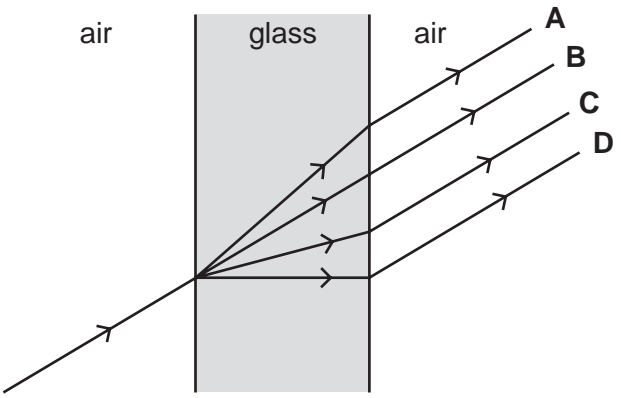

A ray of light passes through a window.

Which path does it take?

**35** Sounds are made by vibrating objects. A certain object vibrates but a person nearby cannot hear any sound.

Which statement might explain why nothing is heard?

**A** The amplitude of the sound waves is too large.

**B** The frequency of the vibration is too high.

**C** The sound waves are transverse.

**D** The speed of the sound waves is too high.

**36** A student investigates which end of a magnetic compass needle is attracted to a bar magnet.

What does the investigation show?

**A** Both ends of the compass needle are attracted by the north pole of the magnet.

**B** Both ends of the compass needle are attracted by the south pole of the magnet.

**C** One end of the compass needle is attracted by the north pole and the other end by the south pole.

**D** The compass needle is not attracted by either end of the magnet.

www.PapaCambridge.com

**37**

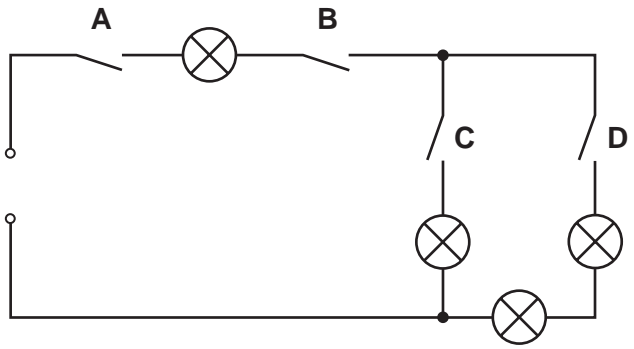

Four lamps and four switches are connected to a power supply as shown in the circuit.

When all the switches are closed, all the lamps are lit.

When one of the switches is then opened, only **one** lamp goes out.

Which switch is opened?

**38** An electric power tool is being used outdoors in a shower of rain.

What is the greatest hazard to the user?

**A** The cable gets hot and causes burns.

**B** The circuit-breaker cuts off the current.

**C** The current passes through water and causes a shock.

**D** The tool rusts.

www.PapaCambridge.com

**39**

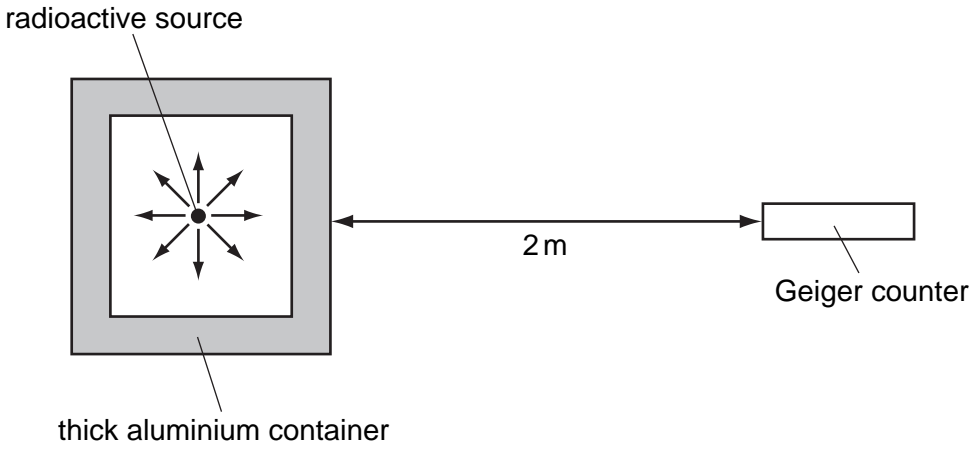

A Geiger counter detects radiation from radioactive sources.

A radioactive source is inside a thick aluminium container as shown.

Which type of radiation from this source is being detected?

**A** alpha-particles

**B** beta-particles

**C** gamma-rays

**D** radio waves

**40** A thermistor is a device whose resistance decreases as its temperature increases.

The table shows the voltage needed at different times during the day to cause a current of 0.02 A in a particular thermistor.

| time of day | 09:00 | 12:00 | 15:00 |
|---|---|---|---|
| voltage / V | 12.0 | 6.0 | 4.0 |

Which statement describes how the temperature changed during the period 09:00 to 15:00?

**A** The temperature decreased throughout this period.

**B** The temperature increased throughout this period.

**C** The temperature was greatest at 12:00.

**D** The temperature was least at 12:00.

BLANK PAGE

www.PapaCambridge.com

BLANK PAGE

www.PapaCambridge.com

**BLANK PAGE**

www.PapaCambridge.com

Permission to reproduce items where third-party owned material protected by copyright is included has been sought and cleared where possible. Every reasonable effort has been made by the publisher (UCLES) to trace copyright holders, but if any items requiring clearance have unwittingly been included, the

## DATA SHEET
## The Periodic Table of the Elements

| Group I | Group II | | | | | | | | | | | Group III | Group IV | Group V | Group VI | Group VII | Group 0 |
|---|---|---|---|---|---|---|---|---|---|---|---|---|---|---|---|---|---|
| | | | | | | | 1 **H** Hydrogen 1 | | | | | | | | | | 4 **He** Helium 2 |
| 7 **Li** Lithium 3 | 9 **Be** Beryllium 4 | | | | | | | | | | | 11 **B** Boron 5 | 12 **C** Carbon 6 | 14 **N** Nitrogen 7 | 16 **O** Oxygen 8 | 19 **F** Fluorine 9 | 20 **Ne** Neon 10 |
| 23 **Na** Sodium 11 | 24 **Mg** Magnesium 12 | | | | | | | | | | | 27 **Al** Aluminium 13 | 28 **Si** Silicon 14 | 31 **P** Phosphorus 15 | 32 **S** Sulphur 16 | 35.5 **Cl** Chlorine 17 | 40 **Ar** Argon 18 |
| 39 **K** Potassium 19 | 40 **Ca** Calcium 20 | 45 **Sc** Scandium 21 | 48 **Ti** Titanium 22 | 51 **V** Vanadium 23 | 52 **Cr** Chromium 24 | 55 **Mn** Manganese 25 | 56 **Fe** Iron 26 | 59 **Co** Cobalt 27 | 59 **Ni** Nickel 28 | 64 **Cu** Copper 29 | 65 **Zn** Zinc 30 | 70 **Ga** Gallium 31 | 73 **Ge** Germanium 32 | 75 **As** Arsenic 33 | 79 **Se** Selenium 34 | 80 **Br** Bromine 35 | 84 **Kr** Krypton 36 |
| 85 **Rb** Rubidium 37 | 88 **Sr** Strontium 38 | 89 **Y** Yttrium 39 | 91 **Zr** Zirconium 40 | 93 **Nb** Niobium 41 | 96 **Mo** Molybdenum 42 | **Tc** Technetium 43 | 101 **Ru** Ruthenium 44 | 103 **Rh** Rhodium 45 | 106 **Pd** Palladium 46 | 108 **Ag** Silver 47 | 112 **Cd** Cadmium 48 | 115 **In** Indium 49 | 119 **Sn** Tin 50 | 122 **Sb** Antimony 51 | 128 **Te** Tellurium 52 | 127 **I** Iodine 53 | 131 **Xe** Xenon 54 |
| 133 **Cs** Caesium 55 | 137 **Ba** Barium 56 | 139 **La** Lanthanum 57 * | 178 **Hf** Hafnium 72 | 181 **Ta** Tantalum 73 | 184 **W** Tungsten 74 | 186 **Re** Rhenium 75 | 190 **Os** Osmium 76 | 192 **Ir** Iridium 77 | 195 **Pt** Platinum 78 | 197 **Au** Gold 79 | 201 **Hg** Mercury 80 | 204 **Tl** Thallium 81 | 207 **Pb** Lead 82 | 209 **Bi** Bismuth 83 | **Po** Polonium 84 | **At** Astatine 85 | **Rn** Radon 86 |
| **Fr** Francium 87 | 226 **Ra** Radium 88 | 227 **Ac** Actinium 89 † | | | | | | | | | | | | | | | |

| | | | | | | | | | | | | | |
|---|---|---|---|---|---|---|---|---|---|---|---|---|---|
| 140 **Ce** Cerium 58 | 141 **Pr** Praseodymium 59 | 144 **Nd** Neodymium 60 | **Pm** Promethium 61 | 150 **Sm** Samarium 62 | 152 **Eu** Europium 63 | 157 **Gd** Gadolinium 64 | 159 **Tb** Terbium 65 | 162 **Dy** Dysprosium 66 | 165 **Ho** Holmium 67 | 167 **Er** Erbium 68 | 169 **Tm** Thulium 69 | 173 **Yb** Ytterbium 70 | 175 **Lu** Lutetium 71 |
| 232 **Th** Thorium 90 | **Pa** Protactinium 91 | 238 **U** Uranium 92 | **Np** Neptunium 93 | **Pu** Plutonium 94 | **Am** Americium 95 | **Cm** Curium 96 | **Bk** Berkelium 97 | **Cf** Californium 98 | **Es** Einsteinium 99 | **Fm** Fermium 100 | **Md** Mendelevium 101 | **No** Nobelium 102 | **Lr** Lawrencium 103 |

*58-71 Lanthanoid series
†90-103 Actinoid series

Key

| | |
|---|---|
| a **X** b | a = relative atomic mass<br>X = atomic symbol<br>b = proton (atomic) number |

The volume of one mole of any gas is 24 $dm^3$ at room temperature and pressure (r.t.p.).

www.PapaCambridge.com

University of Cambridge International Examinations is part of the University of Cambridge Local Examinations Syndicate (UCLES), which is itself a department