www.PapaCambridge.com

UNIVERSITY OF CAMBRIDGE INTERNATIONAL EXAMINATIONS
International General Certificate of Secondary Education

CANDIDATE NAME	

CENTRE NUMBER						CANDIDATE NUMBER				

8196068261

CO-ORDINATED SCIENCES **0654/51**

Paper 5 Practical Test **May/June 2010**

2 hours

Candidates answer on the Question Paper.

Additional Materials: As listed in Instructions to Supervisors

READ THESE INSTRUCTIONS FIRST

Write your Centre number, candidate number and name on all the work you hand in.
Write in dark blue or black pen.
You may use a pencil for any diagrams, graphs or rough working.
Do not use staples, paper clips, highlighters, glue or correction fluid.
DO **NOT** WRITE IN ANY BARCODES.

Answer **all** questions.
Chemistry practical notes for this paper are printed on page 12.

At the end of the examination, fasten all your work securely together.
The number of marks is given in brackets [ ] at the end of each question or part question.

For Examiner's Use	
1	
2	
3	
Total	

This document consists of **11** printed pages and **1** blank page.

© UCLES 2010

BLANK PAGE

www.PapaCambridge.com

www.PapaCambridge.com

For Examiner's

1 Some plants show differences between a leaf growing in a sunny area (sun leaf), and growing in a shaded area (shade leaf) of the plant.

(a) **(i)** You are supplied with two leaves, labelled **sun leaf** and another leaf labelled **shade leaf.**

Make drawings of the two leaves in the spaces provided to show the difference in size.

sun leaf **shade leaf**

[2]

length of sun leaf = ... mm length of shaded leaf = ... mm [2]

(ii) Measure the maximum length of each leaf on your drawing, excluding the petiole (stalk). Write your measurements below each diagram.

(b) One leaf has a larger surface area than the other.

Suggest an advantage to the leaf with the larger surface.

.....

.....

..... [1]

www.PapaCambridge.com

For Examiner's

(c)

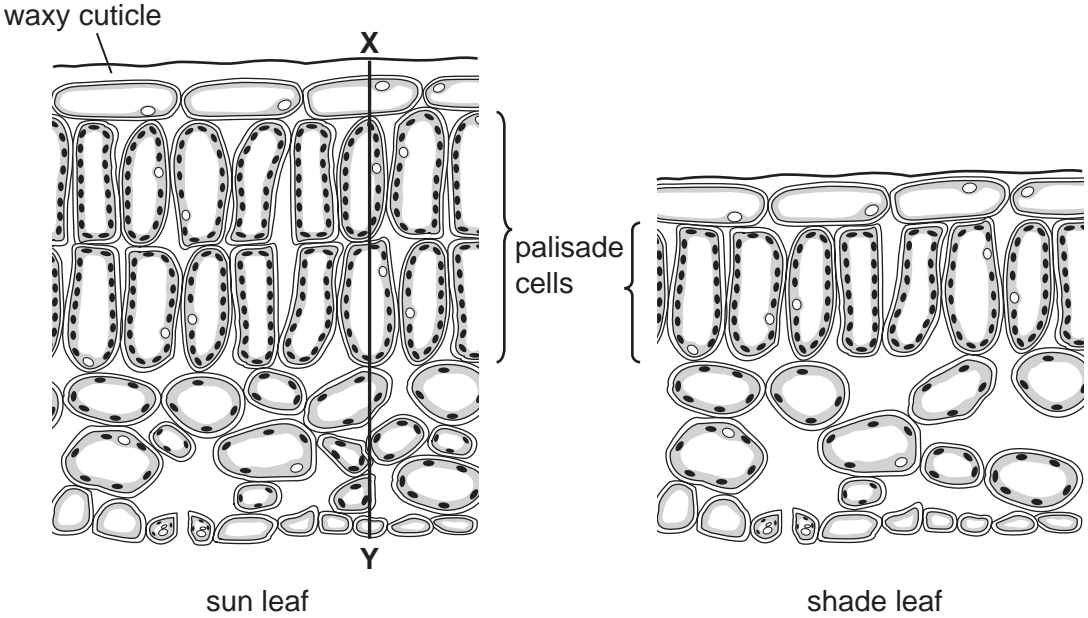

Fig. 1.1

Fig. 1.1 shows cross sections of a sun leaf and a shade leaf as viewed u microscope.

(i) Construct a table to compare the two diagrams shown in Fig. 1.1. Include the following features**; thickness of leaf, number of palisade cells, size of air spaces**.

[4]

www.PapaCambridge.com

For Examiner's

(ii) Study the differences, shown in Fig.1.1 between the sun leaf and the shade

Choose **one** difference and explain how this difference affects the rate photosynthesis, in the leaves.

difference .....

.....

explanation .....

..... [2]

(iii) The sun leaf usually has a thicker cuticle than the shade leaf. The cuticle is a waxy layer covering the leaf.

Suggest an advantage that this thicker cuticle gives to the sun leaf.

..... [1]

(d) (i) You are going to calculate the magnification of the leaf section in Fig. 1.1.

Measure the length of the line in **XY** in Fig. 1.1.

length = ... mm [1]

(ii) The real length of the line **XY** is 0.2 mm.

Use this fact and your answer to **d(i)** to calculate the magnification of the leaf in Fig. 1.1.

magnification = ... [2]

www.PapaCambridge.com

For Examiner's

2 You are going to make some measurements on a test-tube before using it to determ density of **liquid P**.

(a) Measure and record the length, l, and the internal diameter, **D**, of the test-tube.

l = ... mm **D** = ... mm

Using these measurements, calculate the volume of the tube using the formula

$$\pi \times \left(\frac{\mathbf{D}}{2}\right)^2 \times l$$

volume of test-tube = ... mm^3 [3]

(b)

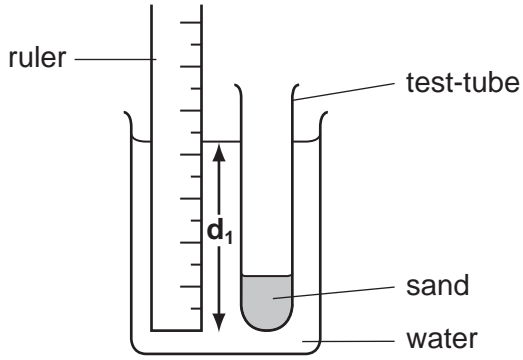

Fig. 2.1

(i) Hold the test-tube in the glass beaker labelled **water** and add dry sand to the tube until it floats with its open end about 10 mm above the surface. Place a rule in the water beside the tube and measure the depth, $\mathbf{d_1}$ from the water surface to the bottom of the test-tube. See Fig. 2.1. You may need to hold the tube upright to do this.

Record this value, $\mathbf{d_1}$ in Table 2.2 on page 7.

(ii) Remove the test-tube from the water and wipe the outside, taking care not to lose any sand. Do not let water splash into the test-tube. Place the test-tube in the beaker labelled **liquid P** and as before, measure the depth, $\mathbf{d_2}$.

Record this value, $\mathbf{d_2}$ in the first line of Table 2.2.

(iii) Remove the test-tube and wipe the outside. Empty out a small amount of sand so that it floats in the water with the open end about 12 or 13 mm above the surface.

Measure and record $\mathbf{d_1}$, the new depth in Table 2.2.

www.PapaCambridge.com

For Examiner's

As before, wipe the outside of the test-tube and transfer it to the **liquid P**.

Measure and record the new depth $\mathbf{d_2}$ in Table 2.2.

(iv) Repeat the process with the tube floating about 2 or 3 mm higher in water each time, until you have five sets of readings of $\mathbf{d_1}$ and $\mathbf{d_2}$.

Record all your values in Table 2.2.

Table 2.2

d_1 in water / mm	d_2 in liquid P / mm

[3]

(c)

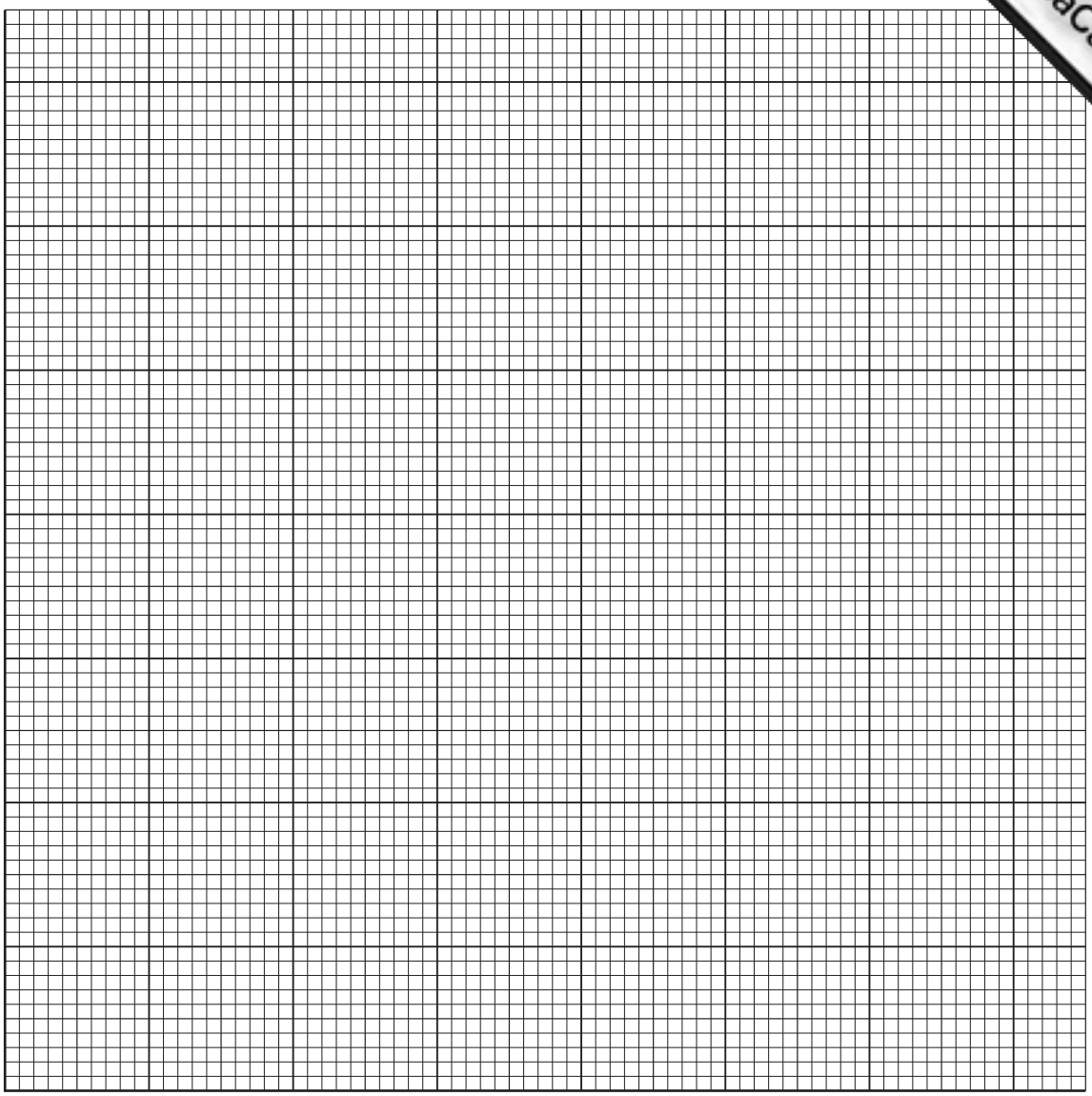

On the grid provided on page 8 (Fig. 2.2), plot a graph of $\mathbf{d_1}$ (vertical axis) against $\mathbf{d_2}$.

Draw the best straight line through your points.

www.PapaCambridge.com

For Examiner's

[4]

Fig. 2.2

(d) Calculate the gradient of the line, indicating on your graph the values chosen to enable you to do this. The gradient is numerically equal to the density of **liquid P** in grams per cubic centimetre.

gradient of line = ... [3]

www.PapaCambridge.com

For Examiner's Use

(e) Describe another method for finding the density of **liquid P** using a pipette or bu
balance and a suitable container. You do not have to carry out the experiment.

.....

.....

.....

..... [2]

www.PapaCambridge.com

For Examiner's

3 **X**, **Y** and **Z** are solutions of the same acid but different concentrations. You will use solution **A**, to find which of the acid solutions is the most concentrated. You will also carry out tests to identify the acid.

(a) Using the dropping pipette provided, and no other apparatus, estimate the volume of a single drop of liquid.

volume of 1 drop = ... cm^3 [1]

(b) **(i)** Using the small measuring cylinder, place 5 cm^3 of solution **X** in a test-tube. Add 2 drops of the indicator. Use the dropping pipette to add the alkali, **A**, a drop at a time, counting the drops, Shake the tube after each addition, until a pink colour is produced.

Record the number of drops in Table 3.1.

(ii) Repeat the procedure using solution, **Y**, and then **Z**.

Record the number of drops in Table 3.1.

Table 3.1

solution	number of drops
X	
Y	
Z	

[3]

(c) Which of the solutions is the most concentrated? Explain your answer.

.....

..... [1]

(d) Place about 2 cm^3 of solution **X** in a test-tube. Add a piece of magnesium. Test any gas given off with a glowing splint and a lighted splint.

Record your observation and name the gas given off.

glowing splint .....

lighted splint .....

name of the gas ..... [3]

www.PapaCambridge.com

(e) Place about 2 cm^3 of solution **X** in a test-tube and add a few drops of aqueous nitrate.

Record your observation and name the acid in solution **X**.

observation .....

name of the acid ..... [2]

(f) Place about 2 cm^3 of solution **A** in a test-tube. Add a little solid ammonium chloride and warm gently. Test the gas with litmus paper.

Record your observation and name the gas.

observation .....

name of the gas ..... [2]

(g) Describe a different experiment using magnesium ribbon to enable you to find out which of the acid solutions **X**, **Y** and **Z** is the most concentrated. You do not have to carry out the experiment.

.....

.....

.....

..... [3]

www.PapaCambridge.com

CHEMISTRY PRACTICAL NOTES

Test for anions

anion	*test*	*test result*
carbonate (CO_3^{2-})	add dilute acid	effervescence, carbon dioxide produced
chloride (Cl^-) [in solution]	acidify with dilute nitric acid, then add aqueous silver nitrate	white ppt.
nitrate (NO_3^-) [in solution]	add aqueous sodium hydroxide then aluminium foil; warm carefully	ammonia produced
sulfate (SO_4^{2-}) [in solution]	acidify then add aqueous barium chloride *or* aqueous barium nitrate	white ppt.

Test for aqueous cations

cation	*effect of aqueous sodium hydroxide*	*effect of aqueous ammonia*
ammonium (NH_4^+)	ammonia produced on warming	-
copper(II) (Cu^{2+})	light blue ppt., insoluble in excess	light blue ppt., soluble in excess giving a dark blue solution
iron(II) (Fe^{2+})	green ppt., insoluble in excess	green ppt., insoluble in excess
iron(III) (Fe^{3+})	red-brown ppt., insoluble in excess	red-brown ppt., insoluble in excess
zinc (Zn^{2+})	white ppt., soluble in excess giving a colourless solution	white ppt., soluble in excess giving a colourless solution

Test for gases

gas	*test and test results*
ammonia (NH_3)	turns damp red litmus paper blue
carbon dioxide (CO_2)	turns limewater milky
chlorine (Cl_2)	bleaches damp litmus paper
hydrogen (H_2)	“pops” with a lighted splint
oxygen (O_2)	relights a glowing splint

Permission to reproduce items where third-party owned material protected by copyright is included has been sought and cleared where possible. Every reasonable effort has been made by the publisher (UCLES) to trace copyright holders, but if any items requiring clearance have unwittingly been included, the publisher will be pleased to make amends at the earliest possible opportunity.

University of Cambridge International Examinations is part of the Cambridge Assessment Group. Cambridge Assessment is the brand name of University of