Cambridge Assessment International Education

# Cambridge IGCSE™

**CO-ORDINATED SCIENCES** **0654/22**

Paper 2 Multiple Choice (Extended) **October/November 2022**

**45 minutes**

You must answer on the multiple choice answer sheet.

You will need: Multiple choice answer sheet
Soft clean eraser
Soft pencil (type B or HB is recommended)

**INSTRUCTIONS**

- There are **forty** questions on this paper. Answer **all** questions.
- For each question there are four possible answers **A**, **B**, **C** and **D**. Choose the **one** you consider correct and record your choice in soft pencil on the multiple choice answer sheet.
- Follow the instructions on the multiple choice answer sheet.
- Write in soft pencil.
- Write your name, centre number and candidate number on the multiple choice answer sheet in the spaces provided unless this has been done for you.
- Do **not** use correction fluid.
- Do **not** write on any bar codes.
- You may use a calculator.

**INFORMATION**

- The total mark for this paper is 40.
- Each correct answer will score one mark.
- Any rough working should be done on this question paper.
- The Periodic Table is printed in the question paper.

This document has **16** pages. Any blank pages are indicated.

IB22 11_0654_22/3RP
© UCLES 2022

**1** What do plants need for their nutrition?

**A** carbon dioxide, ions, organic compounds and light

**B** carbon dioxide, ions, organic compounds and water

**C** carbon dioxide, ions, light and water

**D** carbon dioxide, organic compounds, light and water

**2** What is found in plant cells but **not** in animal cells?

**A** cell membrane

**B** cell wall

**C** nucleus

**D** cytoplasm

**3** Glycerol is a component of which large molecules?

**A** fats

**B** glycogen

**C** proteins

**D** starch

**4**

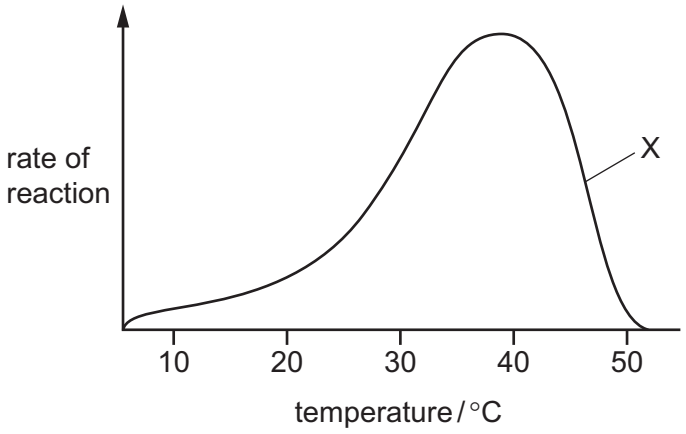

The graph shows the rate of reaction of salivary amylase at different temperatures.

What does the graph show at point X?

**A** The enzyme has stopped working.

**B** The reaction is nearly completed.

**C** The reaction rate is controlled by pH.

**D** The temperature is higher than the optimum.

**5**

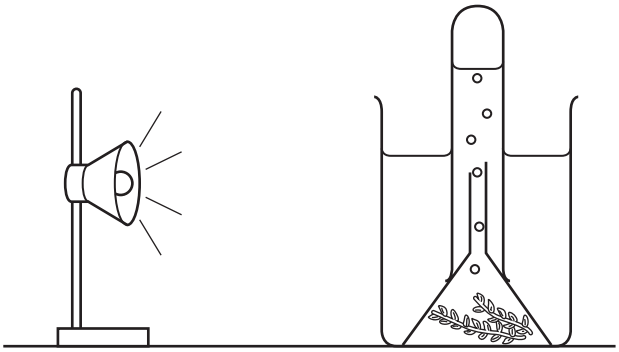

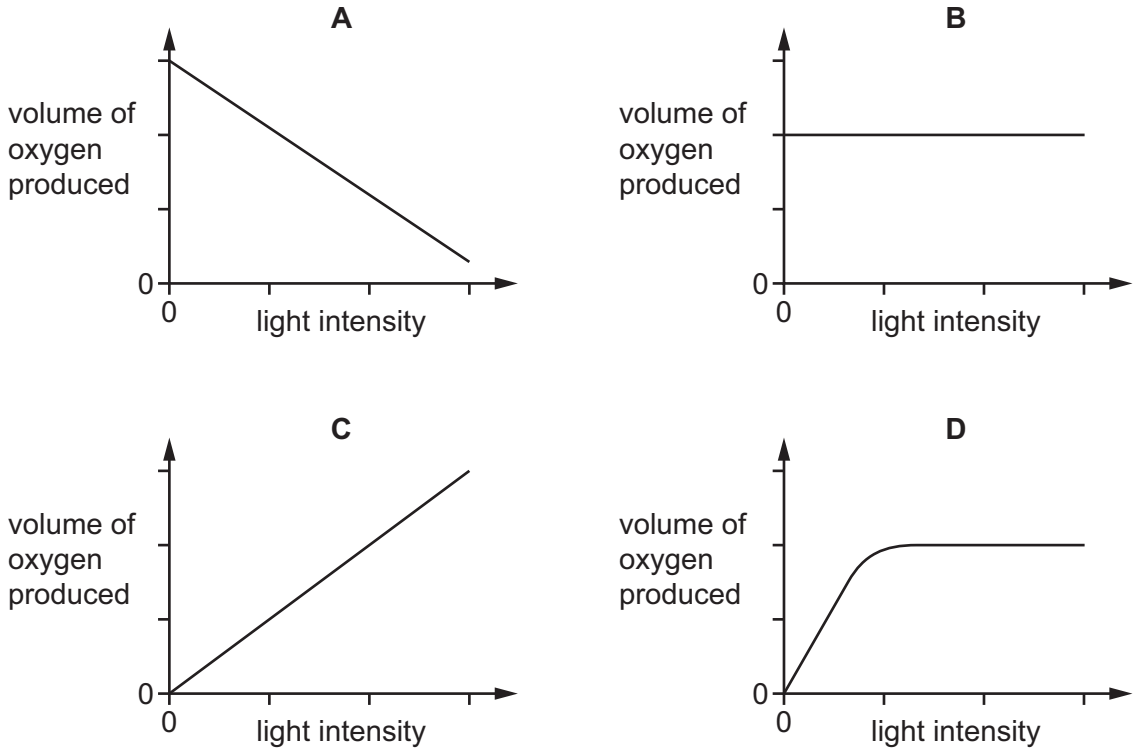

The volume of oxygen produced by a submerged aquatic plant is investigated at different light intensities as shown.

Which graph shows how the volume of oxygen produced varies with light intensity?

**6** Which features of villi help to maximise the absorption of digested food?

1 a good blood supply

2 a large surface area

3 the presence of enzymes

4 the presence of lacteals

**A** 1, 2 and 4 **B** 1, 3 and 4 **C** 1 and 3 only **D** 2 and 4 only

**7** Which statement explains the effect of a higher temperature on the rate of transpiration?

**A** More water evaporates from the stomata, creating a water potential gradient that draws a column of water molecules up the xylem.

**B** Less water evaporates from the stomata, creating a water potential gradient that draws a column of water molecules up the xylem.

**C** More water evaporates from the stomata, creating a water potential gradient that draws a column of water molecules up the phloem.

**D** Less water evaporates from the stomata, creating a water potential gradient that draws a column of water molecules up the phloem.

**8**

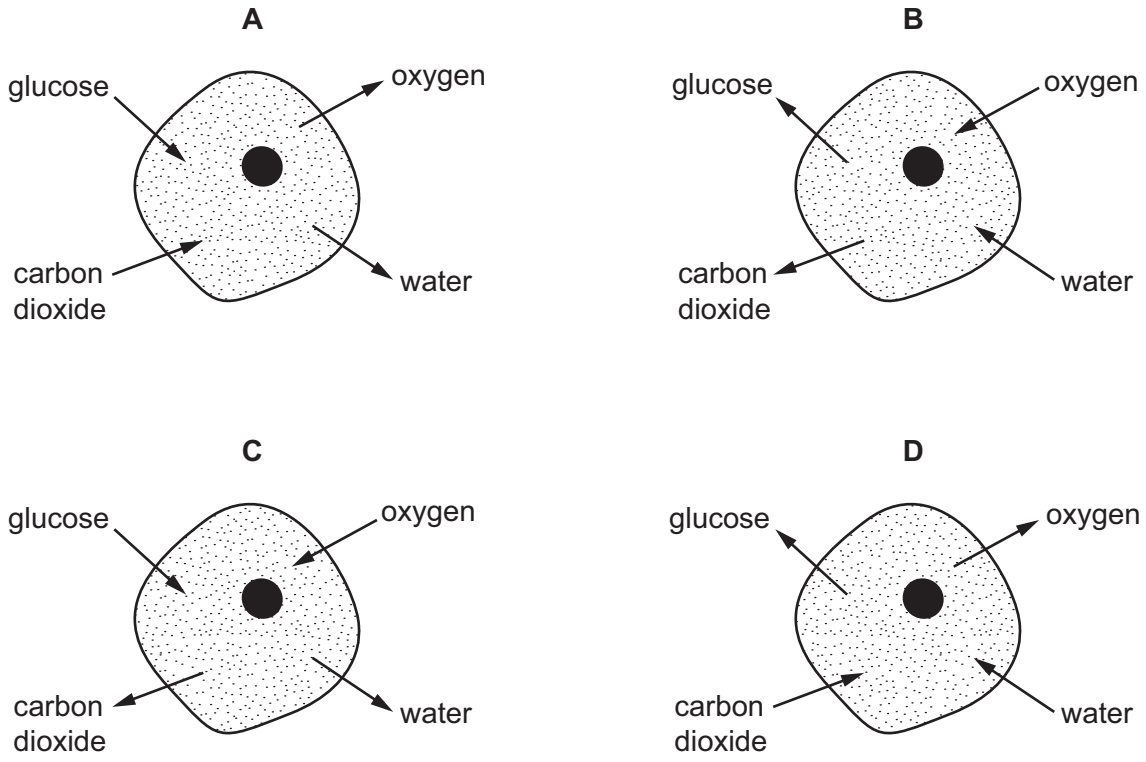

Which diagram of a cell shows the correct movement of substances for the process of aerobic respiration?

**9** When a person moves from a brightly lit room into a dark room, the pupils in their eyes change in size.

Which row correctly describes the change in size and explains what causes this change?

| | pupil size | radial muscles | circular muscles |
|---|---|---|---|
| **A** | decreases | contract | relax |
| **B** | decreases | relax | contract |
| **C** | increases | contract | relax |
| **D** | increases | relax | contract |

**10** What is most likely to describe a flower that is wind-pollinated?

**A** Anthers are small and inside the flower.

**B** Anthers are large and outside the flower.

**C** Stigmas are large and inside the flower.

**D** Stigmas are small and outside the flower.

**11**

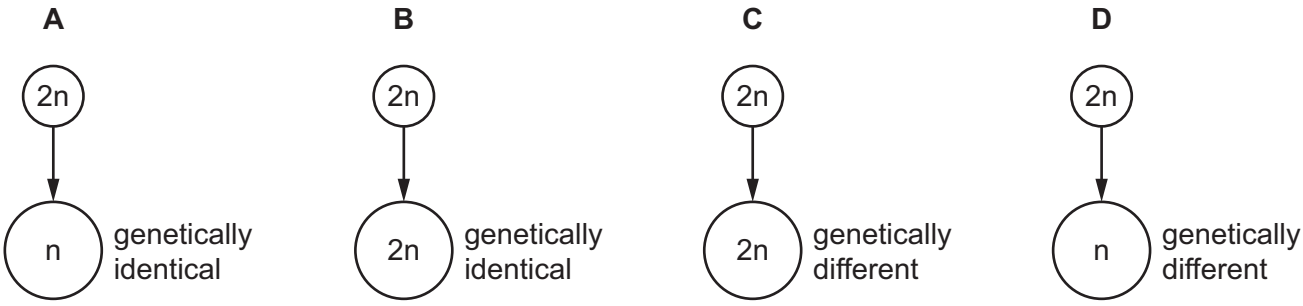

If 2n is the diploid number of chromosomes in a nucleus, which diagram is correct for meiosis?

**12** What is a producer in a food web?

**A** an organism that gets its energy by digesting plants

**B** an organism that makes its own food using light energy

**C** an organism that obtains energy from digested animals

**D** an organism that gets its energy from dead or waste organic matter

**13** What is an undesirable effect of deforestation?

**A** It increases the oxygen concentration of the atmosphere.

**B** It leads to erosion and loss of soil.

**C** It makes land available for agriculture.

**D** It pollutes the air with methane.

**14**

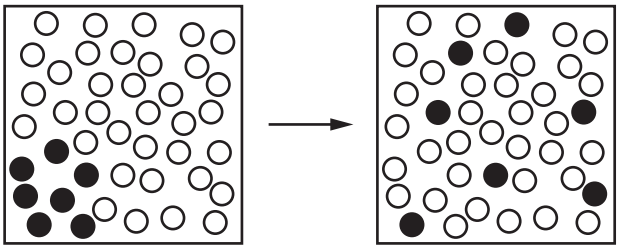

Which change is represented by the diagram?

**A** condensation

**B** diffusion

**C** evaporation

**D** solidification

**15** An atom of an element contains 9 protons, 10 neutrons and 9 electrons.

What is the nucleon number (mass number) of this element?

**A** 9 **B** 10 **C** 19 **D** 28

**16** Which statements about the reaction between a metal and a non-metal are correct?

1 Metal atoms gain electrons.

2 Metal atoms lose electrons.

3 The non-metal is the reducing agent.

4 The non-metal is the oxidising agent.

**A** 1 and 3 **B** 1 and 4 **C** 2 and 3 **D** 2 and 4

**17** 1 g of hydrogen contains $6 \times 10^{23}$ atoms.

The relative atomic mass of helium is 4.

How many atoms does 1 g of helium contain?

**A** $1.5 \times 10^{23}$ **B** $3 \times 10^{23}$ **C** $6 \times 10^{23}$ **D** $2.4 \times 10^{24}$

**18** Which ions gain and lose electrons during the electrolysis of concentrated aqueous sodium chloride?

| | ions gaining electrons | ions losing electrons |
|---|---|---|
| **A** | $H^+$ | $Cl^-$ |
| **B** | $H^+$ | $OH^-$ |
| **C** | $Na^+$ | $Cl^-$ |
| **D** | $Na^+$ | $OH^-$ |

**19** Which row describes the type of energy change and the energy transfer when bonds are broken during a chemical reaction?

| | type of change | energy transfer |
|---|---|---|
| **A** | endothermic | given out |
| **B** | endothermic | taken in |
| **C** | exothermic | given out |
| **D** | exothermic | taken in |

**20** The equations for reactions in the blast furnace are shown.

1 $C + O_2 \rightarrow CO_2$

2 $CO_2 + C \rightarrow 2CO$

3 $Fe_2O_3 + 3CO \rightarrow 2Fe + 3CO_2$

4 $CaO + SiO_2 \rightarrow CaSiO_3$

Which statement is correct?

**A** In reaction 1, carbon is reduced.

**B** In reaction 2, carbon dioxide is oxidised.

**C** In reaction 3, carbon monoxide is oxidised.

**D** In reaction 4, silicon dioxide is reduced.

**21** Which statements about the elements in Group VII of the Periodic Table are correct?

1 Only one of them is a liquid at room temperature.

2 Their colours become darker down the group.

3 Their melting points and boiling points decrease down the group.

4 They are all metallic elements called halogens.

**A** 1 and 2 **B** 1 and 4 **C** 2 and 3 **D** 3 and 4

**22** Filament lamps require an inert atmosphere.

Which gas is used to fill these lamps?

**A** argon

**B** helium

**C** hydrogen

**D** oxygen

**23** Alloys are formed by dissolving one metal in another.

Alloys are ……1…… .

……2…… alloys conduct electricity.

Which words complete gaps 1 and 2?

| | 1 | 2 |
|---|---|---|
| **A** | compounds | All |
| **B** | compounds | Some |
| **C** | mixtures | All |
| **D** | mixtures | Some |

**24** Part of the reactivity series is shown.

| | |
|---|---|
| calcium | most reactive |
| carbon | ↓ |
| iron | |
| hydrogen | |
| lead | |
| copper | |
| gold | least reactive |

Which statement is correct?

**A** Calcium can be extracted by heating its oxide with hydrogen.

**B** Copper forms an oxide that can be reduced by heating with gold.

**C** Gold forms an oxide that cannot be reduced by heating with carbon.

**D** Lead can be extracted by passing hydrogen over its heated oxide.

**25** Sulfur dioxide is oxidised to sulfur trioxide in the Contact process.

The equation for this reaction is shown.

$$2SO_2 + O_2 \rightleftharpoons 2SO_3$$

Which row describes the conditions for this reaction?

| | catalyst | temperature / °C | pressure / atm |
|---|---|---|---|
| **A** | Fe | 200 | 2 |
| **B** | Fe | 450 | 250 |
| **C** | $V_2O_5$ | 200 | 250 |
| **D** | $V_2O_5$ | 450 | 2 |

**26** What is **not** a use of limestone?

**A** manufacture of calcium oxide

**B** neutralising industrial waste products

**C** purifying water

**D** treating acidic soil

**27** Which diagram represents the structure of nylon?

**A**

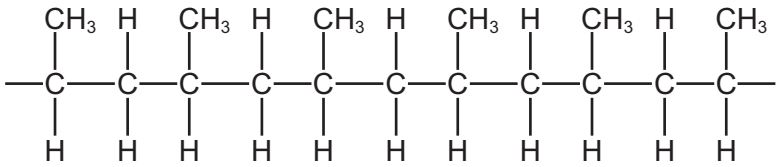

**B**

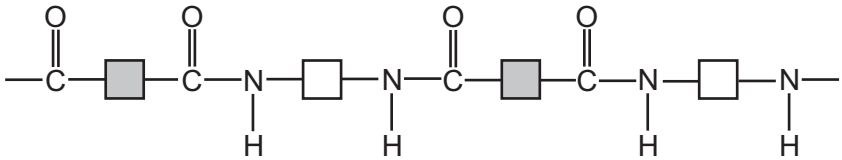

**C**

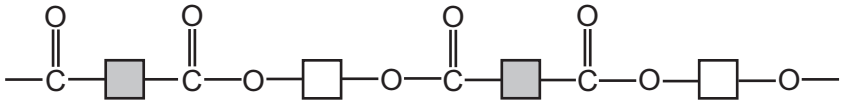

**D**

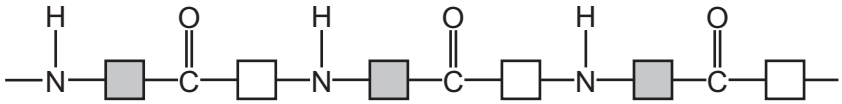

**28** A rock has a mass of 360 g.

A large measuring cylinder contains 500 $cm^3$ of water.

The rock is now lowered into the water and completely submerged. The water level in the measuring cylinder rises to 650 $cm^3$.

Which calculation gives the density of the rock?

**A** $\frac{360}{150}$ $g/cm^3$

**B** $360 \times 150$ $g/cm^3$

**C** $\frac{360}{650}$ $g/cm^3$

**D** $360 \times 650$ $g/cm^3$

**29**

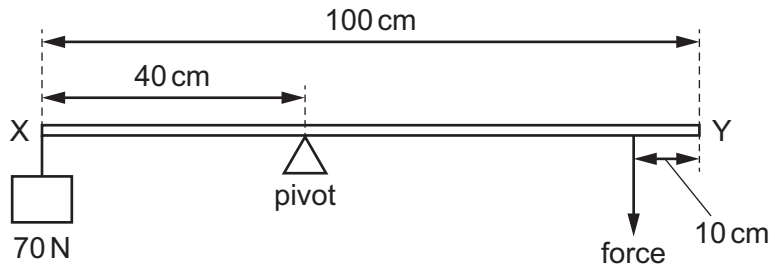

The diagram shows a beam XY of length 100 cm. The weight of the beam can be ignored. There is a pivot at 40 cm from end X and a load of weight 70 N is suspended at end X.

The beam is balanced by a force acting at 10 cm from end Y.

What is the magnitude of this force?

**A** 47 N **B** 56 N **C** 70 N **D** 280 N

**30** A force acting on an object increases the kinetic energy of the object from 20 J to 50 J in 5.0 s.

What is the average power produced by the force?

**A** 4.0 W **B** 6.0 W **C** 10 W **D** 14 W

**31** From which type of energy is electrical energy transferred in a hydroelectric power station?

**A** chemical potential energy

**B** elastic potential (strain) energy

**C** gravitational potential energy

**D** nuclear energy

**32** The liquid in a liquid-in-glass thermometer is replaced with a different liquid that expands more for the same increase in temperature.

The scale on the thermometer is changed because of the new liquid.

What happens to the sensitivity and what happens to the range of the thermometer?

| | sensitivity | range |
|---|---|---|
| **A** | decreases | decreases |
| **B** | decreases | increases |
| **C** | increases | decreases |
| **D** | increases | increases |

**33** One cause of air movement in the atmosphere is convection.

Which statement describes air that rises in the atmosphere due to convection?

**A** It is cooler and less dense than the surrounding air.

**B** It is cooler and more dense than the surrounding air.

**C** It is warmer and less dense than the surrounding air.

**D** It is warmer and more dense than the surrounding air.

**34** The critical angle for diamond in air is 25°. Light travels faster in air than in diamond.

Which diagram shows the path of light passing from diamond into air?

**A**

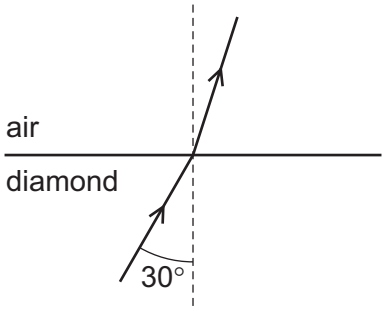


**B**

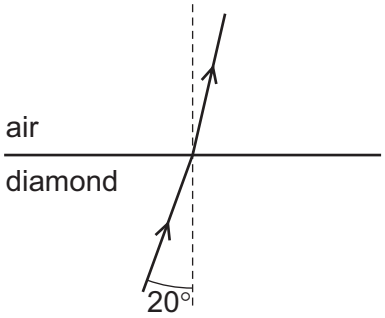


**C**

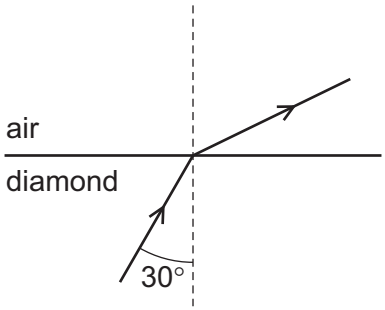


**D**

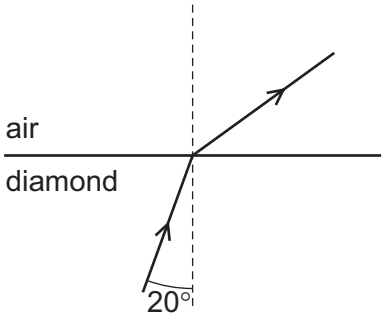


**35** The speeds of sound in three different states of the same substance are 480 m / s, 1500 m / s and 1800 m / s.

Which row gives the state for each of these speeds?

| | 480 m / s | 1500 m / s | 1800 m / s |
|---|---|---|---|
| **A** | gas | liquid | solid |
| **B** | gas | solid | liquid |
| **C** | solid | gas | liquid |
| **D** | solid | liquid | gas |

**36** Which type of magnet can be switched on and off many times per second?

**A** an electromagnet only

**B** a permanent magnet only

**C** both electromagnets and permanent magnets

**D** neither electromagnets or permanent magnets

**37** A plastic rod is rubbed with a cloth causing a negative charge on the rod.

Which statements are correct?

1 The rod gains electrons.

2 The cloth loses electrons.

3 The cloth becomes positively charged.

**A** 1 and 2 only **B** 1 and 3 only **C** 2 and 3 only **D** 1, 2 and 3

**38** The maximum current in a food mixer during normal use is 3.1 A.

What is the most suitable rating for a fuse used to protect the mixer?

**A** 1 A **B** 3 A **C** 5 A **D** 8 A

**39**

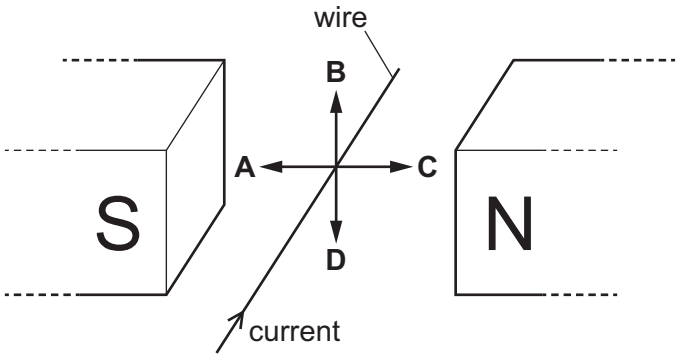

A current-carrying wire is placed between the poles of a magnet, as shown.

The current direction in the wire is shown.

A force is produced on the wire.

In which labelled direction does the force act?

**40**

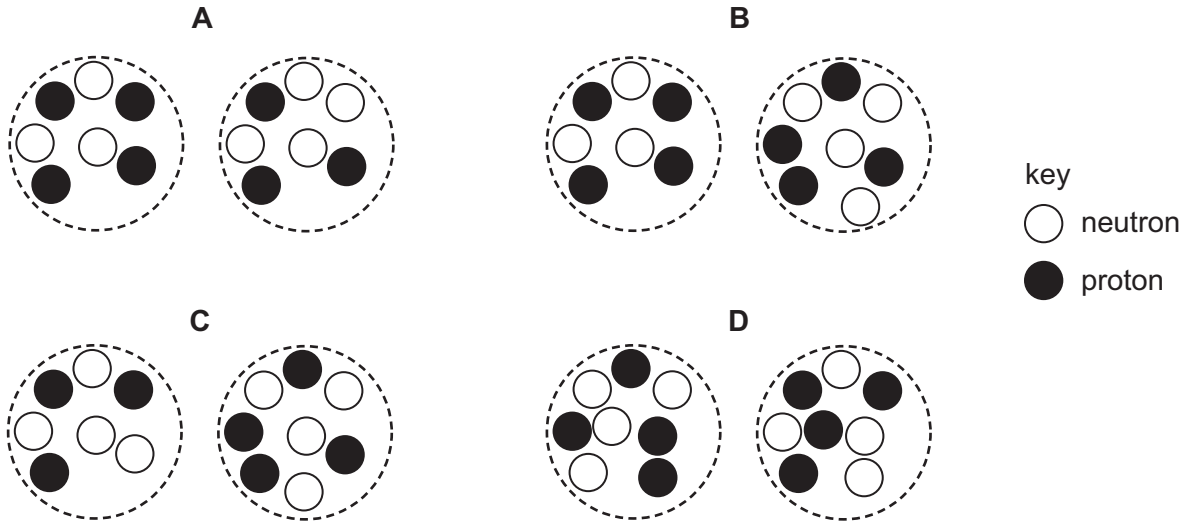

The diagrams represent pairs of nuclei of some atoms.

Which pair shows nuclei of different isotopes of the same element?

**BLANK PAGE**

Permission to reproduce items where third-party owned material protected by copyright is included has been sought and cleared where possible. Every reasonable effort has been made by the publisher (UCLES) to trace copyright holders, but if any items requiring clearance have unwittingly been included, the publisher will be pleased to make amends at the earliest possible opportunity.

To avoid the issue of disclosure of answer-related information to candidates, all copyright acknowledgements are reproduced online in the Cambridge Assessment International Education Copyright Acknowledgements Booklet. This is produced for each series of examinations and is freely available to download at www.cambridgeinternational.org after the live examination series.

Cambridge Assessment International Education is part of Cambridge Assessment. Cambridge Assessment is the brand name of the University of Cambridge Local Examinations Syndicate (UCLES), which is a department of the University of Cambridge.

© UCLES 2022 

## The Periodic Table of Elements

**Key**

| atomic number |
|---|
| **atomic symbol** |
| name |
| relative atomic mass |

| Group | | | | | | | | | | | | | | | | | |
|---|---|---|---|---|---|---|---|---|---|---|---|---|---|---|---|---|---|
| I | II | | | | | | | | | | | III | IV | V | VI | VII | VIII |
| | | | | | | | 1<br>H<br>hydrogen<br>1 | | | | | | | | | | 2<br>He<br>helium<br>4 |
| 3<br>Li<br>lithium<br>7 | 4<br>Be<br>beryllium<br>9 | | | | | | | | | | | 5<br>B<br>boron<br>11 | 6<br>C<br>carbon<br>12 | 7<br>N<br>nitrogen<br>14 | 8<br>O<br>oxygen<br>16 | 9<br>F<br>fluorine<br>19 | 10<br>Ne<br>neon<br>20 |
| 11<br>Na<br>sodium<br>23 | 12<br>Mg<br>magnesium<br>24 | | | | | | | | | | | 13<br>Al<br>aluminium<br>27 | 14<br>Si<br>silicon<br>28 | 15<br>P<br>phosphorus<br>31 | 16<br>S<br>sulfur<br>32 | 17<br>Cl<br>chlorine<br>35.5 | 18<br>Ar<br>argon<br>40 |
| 19<br>K<br>potassium<br>39 | 20<br>Ca<br>calcium<br>40 | 21<br>Sc<br>scandium<br>45 | 22<br>Ti<br>titanium<br>48 | 23<br>V<br>vanadium<br>51 | 24<br>Cr<br>chromium<br>52 | 25<br>Mn<br>manganese<br>55 | 26<br>Fe<br>iron<br>56 | 27<br>Co<br>cobalt<br>59 | 28<br>Ni<br>nickel<br>59 | 29<br>Cu<br>copper<br>64 | 30<br>Zn<br>zinc<br>65 | 31<br>Ga<br>gallium<br>70 | 32<br>Ge<br>germanium<br>73 | 33<br>As<br>arsenic<br>75 | 34<br>Se<br>selenium<br>79 | 35<br>Br<br>bromine<br>80 | 36<br>Kr<br>krypton<br>84 |
| 37<br>Rb<br>rubidium<br>85 | 38<br>Sr<br>strontium<br>88 | 39<br>Y<br>yttrium<br>89 | 40<br>Zr<br>zirconium<br>91 | 41<br>Nb<br>niobium<br>93 | 42<br>Mo<br>molybdenum<br>96 | 43<br>Tc<br>technetium<br>– | 44<br>Ru<br>ruthenium<br>101 | 45<br>Rh<br>rhodium<br>103 | 46<br>Pd<br>palladium<br>106 | 47<br>Ag<br>silver<br>108 | 48<br>Cd<br>cadmium<br>112 | 49<br>In<br>indium<br>115 | 50<br>Sn<br>tin<br>119 | 51<br>Sb<br>antimony<br>122 | 52<br>Te<br>tellurium<br>128 | 53<br>I<br>iodine<br>127 | 54<br>Xe<br>xenon<br>131 |
| 55<br>Cs<br>caesium<br>133 | 56<br>Ba<br>barium<br>137 | 57–71<br>lanthanoids | 72<br>Hf<br>hafnium<br>178 | 73<br>Ta<br>tantalum<br>181 | 74<br>W<br>tungsten<br>184 | 75<br>Re<br>rhenium<br>186 | 76<br>Os<br>osmium<br>190 | 77<br>Ir<br>iridium<br>192 | 78<br>Pt<br>platinum<br>195 | 79<br>Au<br>gold<br>197 | 80<br>Hg<br>mercury<br>201 | 81<br>Tl<br>thallium<br>204 | 82<br>Pb<br>lead<br>207 | 83<br>Bi<br>bismuth<br>209 | 84<br>Po<br>polonium<br>– | 85<br>At<br>astatine<br>– | 86<br>Rn<br>radon<br>– |
| 87<br>Fr<br>francium<br>– | 88<br>Ra<br>radium<br>– | 89–103<br>actinoids | 104<br>Rf<br>rutherfordium<br>– | 105<br>Db<br>dubnium<br>– | 106<br>Sg<br>seaborgium<br>– | 107<br>Bh<br>bohrium<br>– | 108<br>Hs<br>hassium<br>– | 109<br>Mt<br>meitnerium<br>– | 110<br>Ds<br>darmstadtium<br>– | 111<br>Rg<br>roentgenium<br>– | 112<br>Cn<br>copernicium<br>– | | 114<br>Fl<br>flerovium<br>– | | 116<br>Lv<br>livermorium<br>– | | |

| | | | | | | | | | | | | | | | | |
|---|---|---|---|---|---|---|---|---|---|---|---|---|---|---|---|---|
| lanthanoids | 57<br>La<br>lanthanum<br>139 | 58<br>Ce<br>cerium<br>140 | 59<br>Pr<br>praseodymium<br>141 | 60<br>Nd<br>neodymium<br>144 | 61<br>Pm<br>promethium<br>– | 62<br>Sm<br>samarium<br>150 | 63<br>Eu<br>europium<br>152 | 64<br>Gd<br>gadolinium<br>157 | 65<br>Tb<br>terbium<br>159 | 66<br>Dy<br>dysprosium<br>163 | 67<br>Ho<br>holmium<br>165 | 68<br>Er<br>erbium<br>167 | 69<br>Tm<br>thulium<br>169 | 70<br>Yb<br>ytterbium<br>173 | 71<br>Lu<br>lutetium<br>175 |
| actinoids | 89<br>Ac<br>actinium<br>– | 90<br>Th<br>thorium<br>232 | 91<br>Pa<br>protactinium<br>231 | 92<br>U<br>uranium<br>238 | 93<br>Np<br>neptunium<br>– | 94<br>Pu<br>plutonium<br>– | 95<br>Am<br>americium<br>– | 96<br>Cm<br>curium<br>– | 97<br>Bk<br>berkelium<br>– | 98<br>Cf<br>californium<br>– | 99<br>Es<br>einsteinium<br>– | 100<br>Fm<br>fermium<br>– | 101<br>Md<br>mendelevium<br>– | 102<br>No<br>nobelium<br>– | 103<br>Lr<br>lawrencium<br>– |

The volume of one mole of any gas is 24 $dm^3$ at room temperature and pressure (r.t.p.).

© UCLES 2022