www.PapaCambridge.com

UNIVERSITY OF CAMBRIDGE INTERNATIONAL EXAMINATIONS
International General Certificate of Secondary Education

CO-ORDINATED SCIENCES (US) **0442/13**

Paper 1 Multiple Choice **October/November 2013**

45 minutes

Additional Materials: Multiple Choice Answer Sheet
Soft clean eraser
Soft pencil (type B or HB is recommended)

* 9 8 0 8 2 1 8 2 5 2 *

READ THESE INSTRUCTIONS FIRST

Write in soft pencil.
Do not use staples, paper clips, highlighters, glue or correction fluid.
Write your name, Center number and candidate number on the Answer Sheet in the spaces provided unless this has been done for you.
DO **NOT** WRITE IN ANY BARCODES.

There are **forty** questions on this paper. Answer **all** questions. For each question there are four possible answers **A**, **B**, **C** and **D**.
Choose the **one** you consider correct and record your choice in **soft pencil** on the separate Answer Sheet.

Read the instructions on the Answer Sheet very carefully.

Each correct answer will score one mark. A mark will not be deducted for a wrong answer.
Any rough working should be done in this booklet.
A copy of the Periodic Table is printed on page 20.
Electronic calculators may be used.

This document consists of **19** printed pages and **1** blank page.

© UCLES 2013

www.PapaCambridge.com

1 A student was walking through some grass when he saw an object with a hole covering. When touched, a jet of fluid came out of the hole and the object moved away.

Which characteristics of living organisms has the object shown?

A excretion, nutrition

B movement, respiration

C movement, sensitivity

D nutrition, sensitivity

2

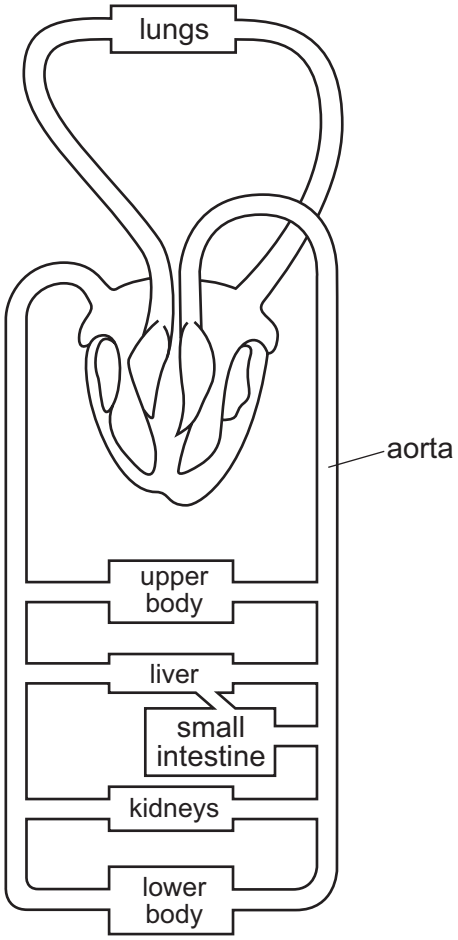

The diagram shows the blood circulatory system of a human.

How many times must a blood cell pass through the heart on its way from the kidneys to the aorta?

A once only

B twice only

C four times

D more than four times

© UCLES 2013

www.PapaCambridge.com

3

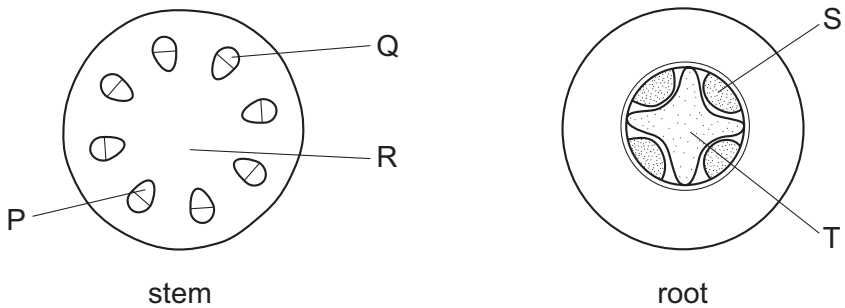

The diagrams show sections through a stem and a root.

Which indicate the positions of the phloem?

A P and S **B** P and T **C** Q and S **D** R and T

4

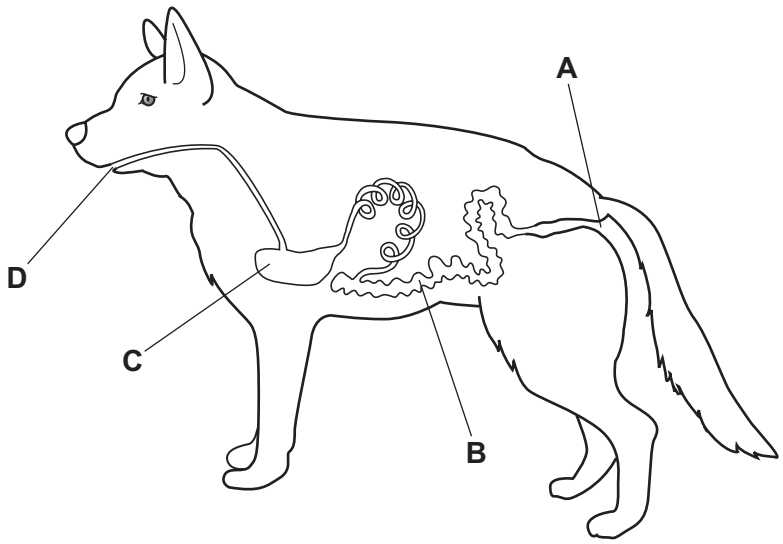

The diagram shows the alimentary canal of a dog.

Where does egestion occur?

5 Which statement about asexual reproduction is correct?

A It involves the formation of a haploid zygote.

B It involves the fusion of haploid nuclei.

C It produces offspring that are genetically dissimilar to their parents.

D It produces offspring that are genetically identical to one another.

© UCLES 2013

www.PapaCambridge.com

6 Which structures make up the nervous system?

A brain, nerves, spinal cord

B effectors, impulses, spinal cord

C impulses, muscles, nerves

D effectors, receptors, stimuli

7

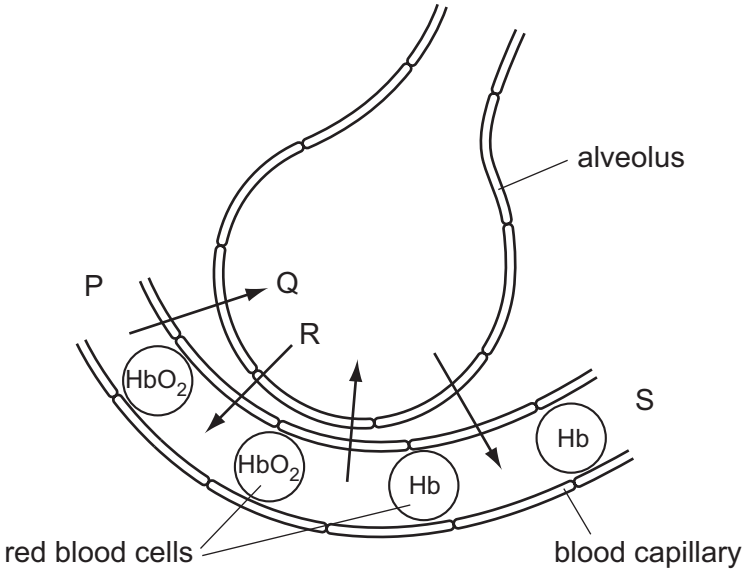

The diagram shows an alveolus, a blood capillary and some red blood cells.

key

Hb = hemoglobin
HbO_2 = hemoglobin combined with oxygen

What is the direction of blood flow in the capillary and the direction of diffusion of oxygen?

	blood flow	oxygen diffusion
A	P to S	Q
B	P to S	R
C	S to P	Q
D	S to P	R

© UCLES 2013

www.PapaCambridge.com

8

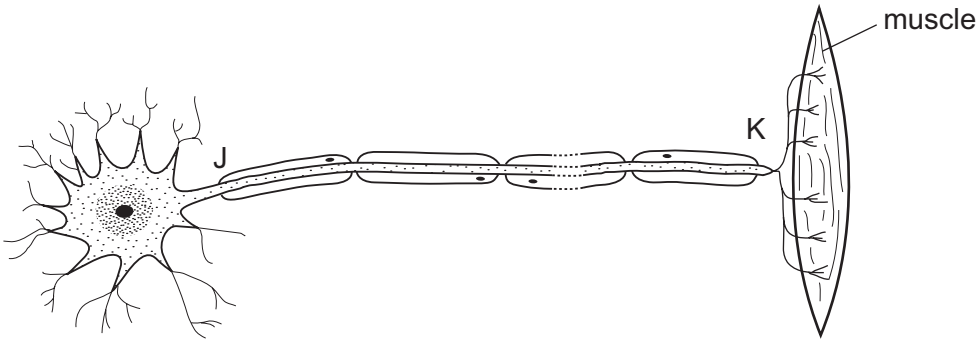

The diagram shows a nerve cell and associated structures.

What type of nerve cell is it and in which direction do impulses travel?

	type of nerve cell	direction of impulse
A	motor	J to K
B	motor	K to J
C	sensory	J to K
D	sensory	K to J

9

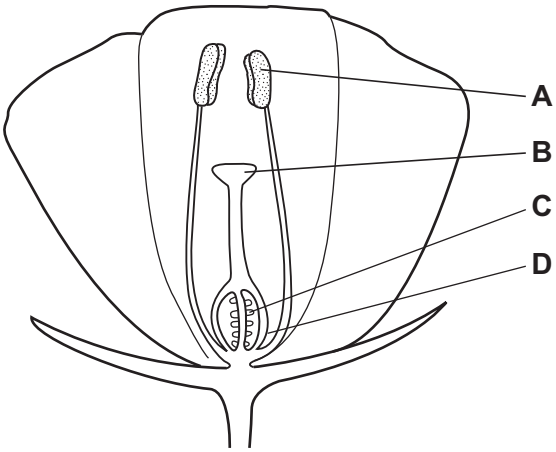

The diagram shows a section through an insect-pollinated flower.

When pollination occurs where must the pollen grains reach?

© UCLES 2013

www.PapaCambridge.com

10

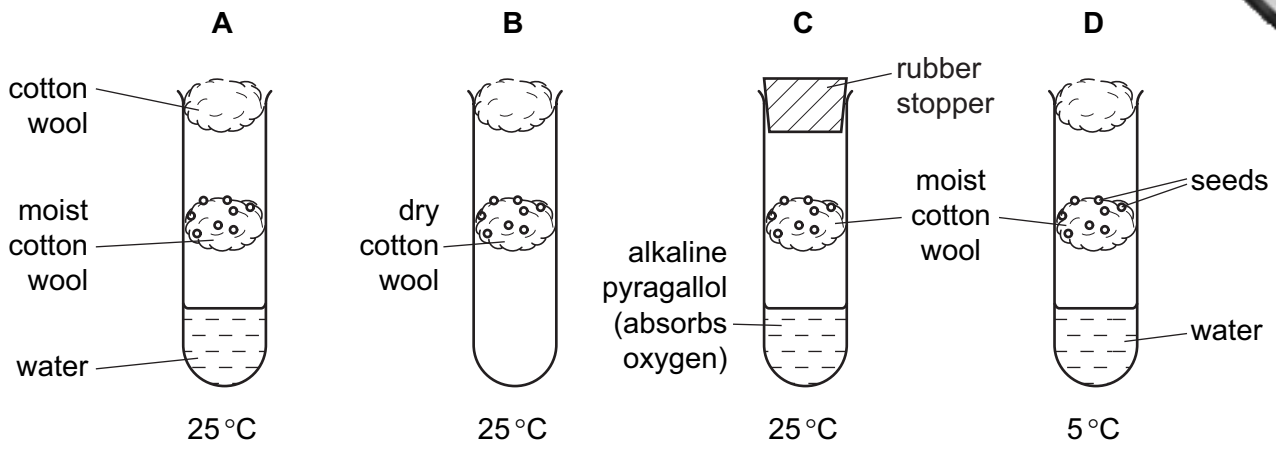

Seeds were placed on cotton wool in each of the tubes shown in the diagrams.

In which tube would germination start first?

11 The alleles for a particular character are H and h.

Which term describes an organism whose genotype is HH?

A heterozygous

B homozygous

C phenotype

D recessive

12 Dung beetles lay their eggs in the faeces of plant-eating mammals like buffalo. Both the adult beetles and their young stages eat the **undigested** food in the faeces.

Which shows this food relationship?

A buffalo → dung beetles; buffalo → grass

B dung beetles → grass → buffalo

C grass → dung beetles → buffalo

D grass → buffalo; grass → dung beetles

© UCLES 2013

www.PapaCambridge.com

13

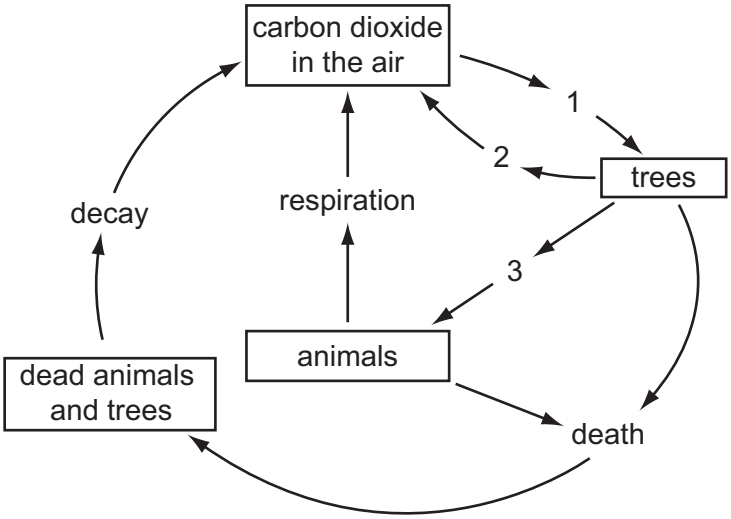

The diagram shows part of the carbon cycle in a forest. The numbers represent processes.

Which of these processes is reduced as a result of deforestation?

A 1 only

B 1 and 2 only

C 2 and 3 only

D 1, 2 and 3

14 Small amounts of barium chloride and sand are shaken with separate samples of water in two test-tubes. The test-tubes are left to stand for 24 hours.

Which diagram shows how the test-tubes appear at the end?

A

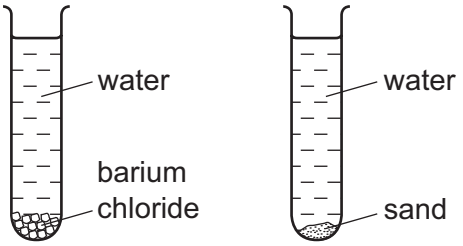

B

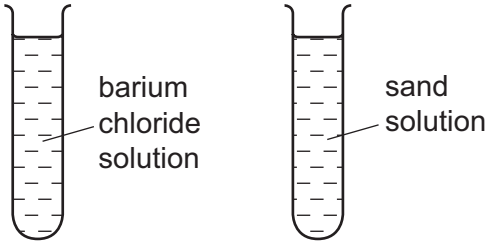

C

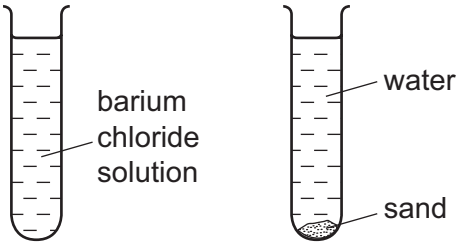

D

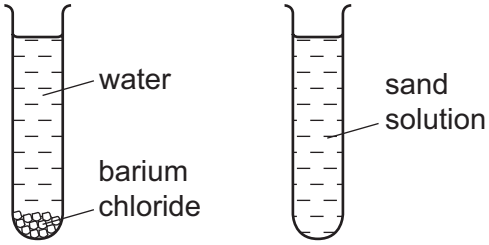

© UCLES 2013

www.PapaCambridge.com

15 Which of the substances can conduct electricity?

	solid copper	molten copper	solid sodium chloride	molten sodium chloride
A	✓	✓	✓	✓
B	✓	✓	✗	✓
C	✗	✓	✓	✓
D	✗	✓	✗	✓

key
✓ = conduct
✗ = does not conduct

16

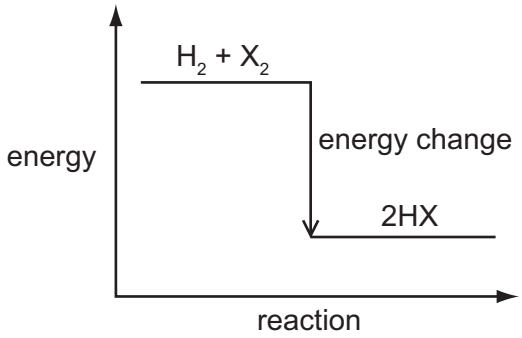

The diagram shows the energy change for the reactions between hydrogen and the halogens.

The size of the energy change is different for each halogen.

The reaction is $H_2 + X_2 \rightarrow 2HX$

The diagram shows that the reactions are ……1…… .

The most reactive halogen is ……2…… and therefore the energy change for this element is ……3…… .

Which words complete gaps 1, 2 and 3?

	1	2	3
A	endothermic	fluorine	least
B	endothermic	iodine	least
C	exothermic	fluorine	greatest
D	exothermic	iodine	greatest

© UCLES 2013

www.PapaCambridge.com

17

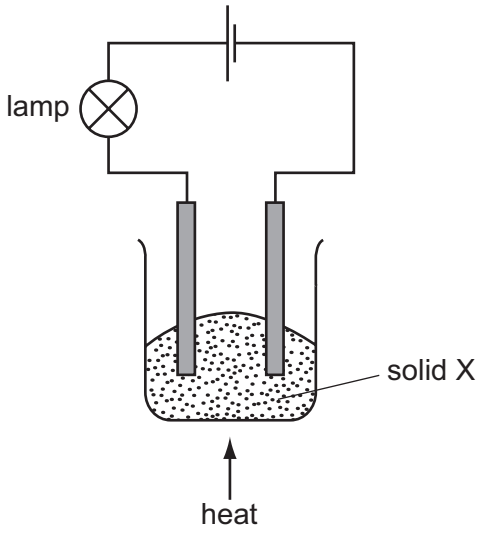

The experiment shown is used to investigate the properties of solid X.

At first, the lamp does not light.

On heating, solid X melts and the lamp lights.

What type of substance is X?

A a compound of a metal and a nonmetal

B a compound of two nonmetals

C a metallic element

D a nonmetallic element

18

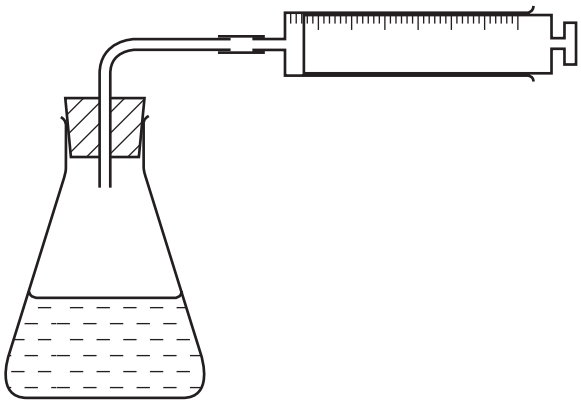

The diagram shows apparatus used to investigate the speed of a reaction.

Which other item is essential for this investigation?

A a Bunsen burner

B a graduated cylinder

C a stopclock

D a thermometer

© UCLES 2013

www.PapaCambridge.com

19 Brine is a mixture of salt (sodium chloride) and water.

Which row describes these substances?

	solute	solvent	solution
A	brine	salt	water
B	brine	water	salt
C	salt	brine	water
D	salt	water	brine

20

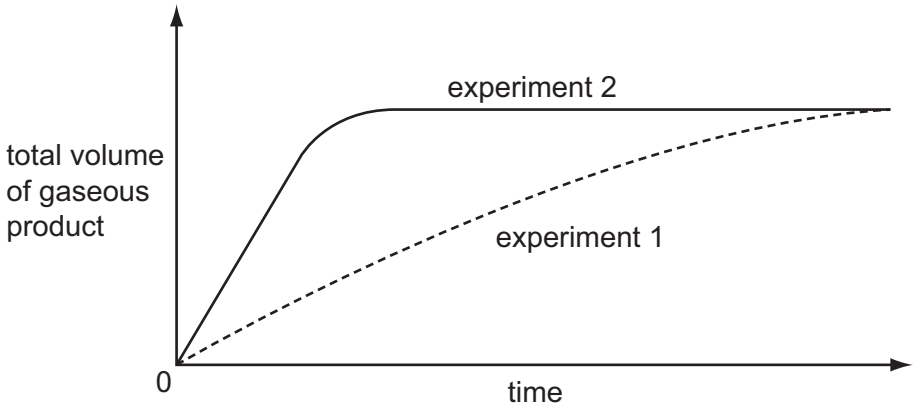

Substance X does not react with dilute acid. Substance Y reacts with dilute acid, forming a gas.

The graph shows the results of two experiments.

experiment 1 Y + dilute acid
experiment 2 X + Y + dilute acid

What do these results show?

	X is a catalyst	X is quickly used up
A	✓	✓
B	✓	✗
C	✗	✓
D	✗	✗

key
✓ = true
✗ = false

21 The box shows four substances.

Br_2	CO	Cu	Na

Which substance is an element that forms a basic oxide and colored compounds?

A Br_2 **B** CO **C** Cu **D** Na

© UCLES 2013

www.PapaCambridge.com

22 A cup is made of copper.

Why is the cup **not** used for hot drinks?

A Copper is a good conductor of heat.

B Copper is a good electrical conductor.

C Copper is brightly colored.

D Copper reacts with saliva.

23

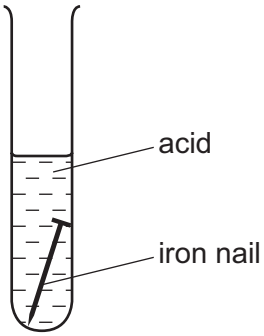

An iron nail dissolves in an acid to form a salt solution.

The salt solution forms a green precipitate with sodium hydroxide solution.

The salt solution also forms a white precipitate with barium chloride solution.

What is the salt solution?

A iron(II) chloride

B iron(III) chloride

C iron(II) sulfate

D iron(III) sulfate

24 Which type of reaction and which temperature change take place when an acid reacts with an alkali?

	type of reaction	temperature change
A	endothermic	decrease
B	endothermic	increase
C	exothermic	decrease
D	exothermic	increase

© UCLES 2013

www.PapaCambridge.com

25 The elements in a Group of the Periodic Table are solid at 20 °C.

The reactivity of the elements increases down the group.

Which statements about this group of elements and their oxides are correct?

	the elements are in	their oxides are
A	Group I	acidic
B	Group I	basic
C	Group VII	acidic
D	Group VII	basic

26 In which experiment does limewater become milky?

A

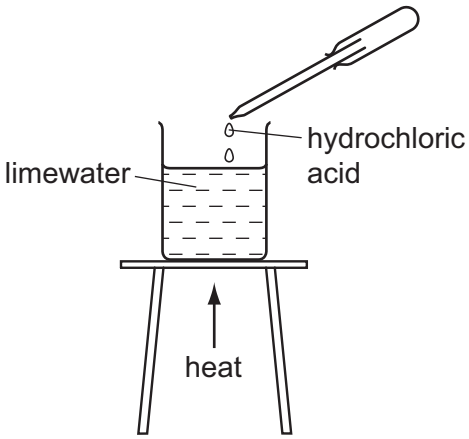

B

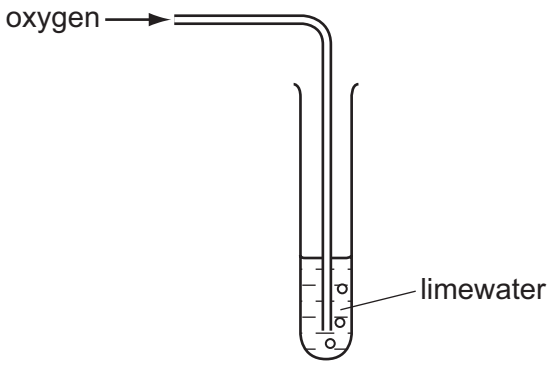

C

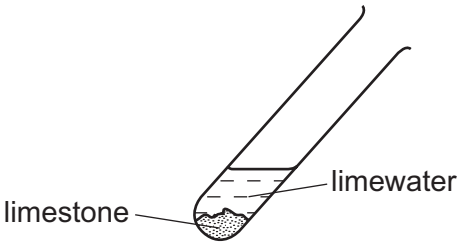

D

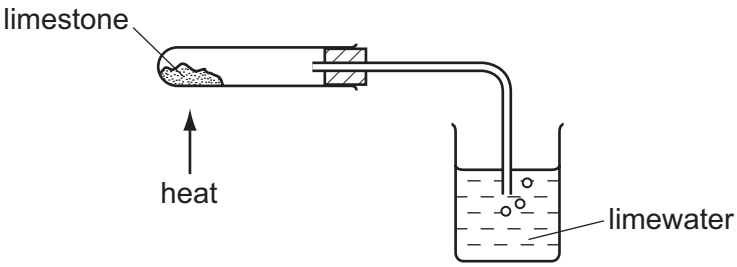

© UCLES 2013

www.PapaCambridge.com

27

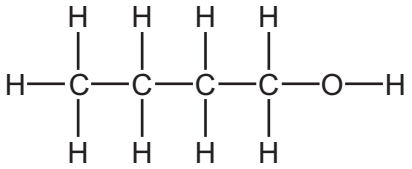

The structure of compound P is shown.

Which type of compound is P?

A acid

B alcohol

C alkane

D alkene

28

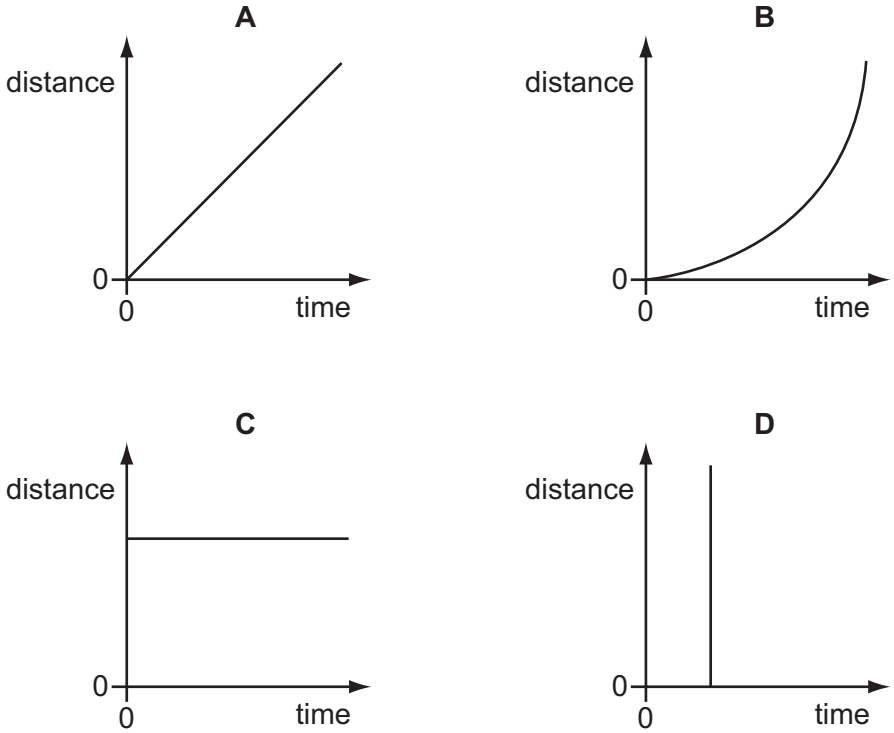

Which is the distance / time graph for an object moving with constant speed?

© UCLES 2013

www.PapaCambridge.com

29

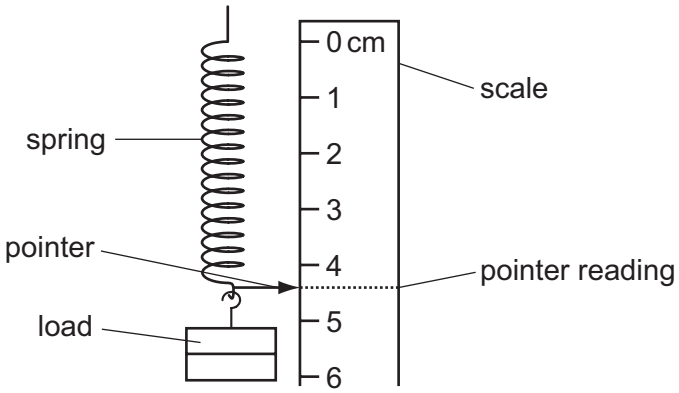

The diagram shows the arrangement a student uses in an experiment.

She writes down the steps in the order that she follows them, so that she can plot an extension / load graph for the spring.

Which step is **not** correct?

A Each pointer reading is plotted against the corresponding load.

B She subtracts the original length of the spring from each pointer reading.

C The load is added in stages to the lower end of the spring.

D The reading of the pointer against the scale is recorded for each different load.

30

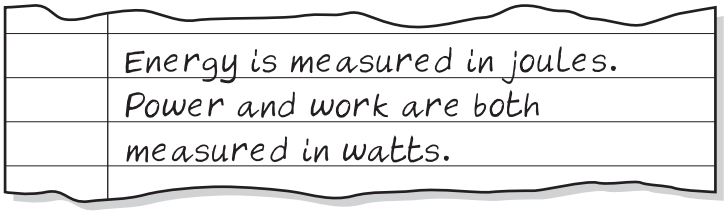

A student writes an answer.

Why is this incorrect?

A Energy is measured in watts.

B Power is measured in joules.

C Power is measured in newtons.

D Work is measured in joules.

© UCLES 2013

www.PapaCambridge.com

31 Liquid in a beaker evaporates quickly.

Which row shows what happens to the mass and to the temperature of the liquid in the bea

	mass	temperature
A	decreases	decreases
B	decreases	increases
C	increases	decreases
D	increases	increases

32 Two identical metal rods are 25 cm long at room temperature (20 °C).

One rod is put into a freezer at a temperature of –18 °C. The other rod is put into an oven at a temperature of 200 °C. The rods are left for several hours.

Which row shows the new length of each rod?

	length of rod at –18 °C	length of rod at 200 °C
A	25 cm	25 cm
B	25 cm	more than 25 cm
C	less than 25 cm	25 cm
D	less than 25 cm	more than 25 cm

© UCLES 2013

www.PapaCambridge.com

33

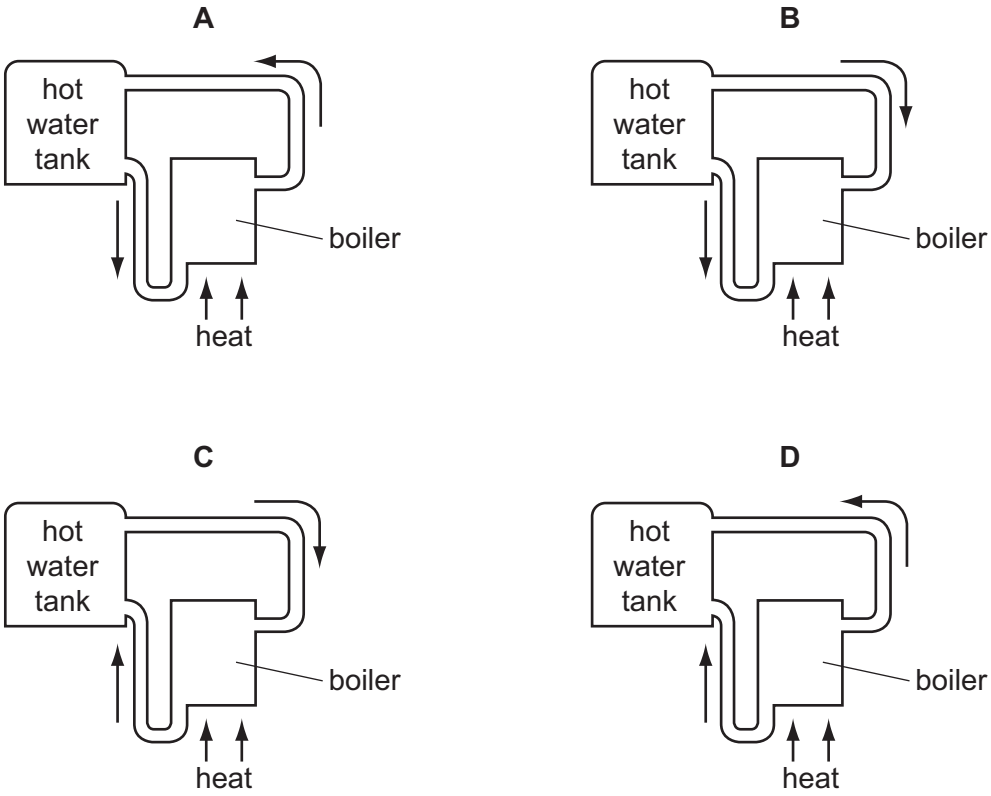

The diagrams show part of a water-heating system which is working by convection.

Which diagram shows the flow of water in the system?

34 Which type of wave is longitudinal?

A light wave

B radio wave

C sound wave

D water wave

35 A plane mirror forms an image of an object placed in front of it.

Which row describes the image?

	image type	image size
A	real	same size as object
B	real	smaller than object
C	virtual	same size as object
D	virtual	smaller than object

© UCLES 2013

www.PapaCambridge.com

36 Red light and violet light have different frequencies and different wavelengths.

Which color light has the higher frequency and which has the larger wavelength?

	higher frequency	larger wavelength
A	red	red
B	red	violet
C	violet	red
D	violet	violet

37 What is the approximate value of the frequency of the highest-pitched sound that can be heard by a young person?

A 20 Hz **B** 200 Hz **C** 2000 Hz **D** 20 000 Hz

38

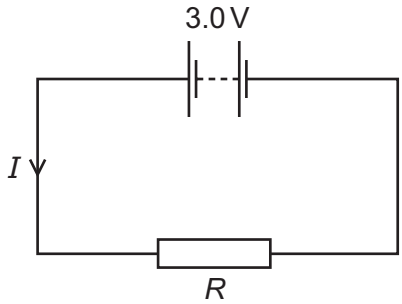

The circuit shows a current I in a resistor of resistance R.

Which row gives possible values of I and of R?

	I / A	R / Ω
A	1.5	1.5
B	1.5	2.0
C	6.0	2.0
D	4.0	12.0

© UCLES 2013

www.PapaCambridge.com

39 Which row shows how lamps are connected in a domestic lighting circuit, and gives a[illegible]e of connecting them in this way?

	how lamps are connected	advantage of connecting them in this way
A	in parallel	they can be switched separately
B	in parallel	they share the voltage
C	in series	they can be switched separately
D	in series	they share the voltage

40 An atom of beryllium is represented by $^{9}_{4}Be$.

How many neutrons are in the nucleus of this type of beryllium atom?

A 4 **B** 5 **C** 9 **D** 13

© UCLES 2013

BLANK PAGE

www.PapaCambridge.com

© UCLES 2013

DATA SHEET
The Periodic Table of the Elements

Group I	Group II											Group III	Group IV	Group V	Group VI	Group VII	Group 0
							1 **H** Hydrogen 1										4 **He** Helium 2
7 **Li** Lithium 3	9 **Be** Beryllium 4											11 **B** Boron 5	12 **C** Carbon 6	14 **N** Nitrogen 7	16 **O** Oxygen 8	19 **F** Fluorine 9	20 **Ne** Neon 10
23 **Na** Sodium 11	24 **Mg** Magnesium 12											27 **Al** Aluminum 13	28 **Si** Silicon 14	31 **P** Phosphorus 15	32 **S** Sulfur 16	35.5 **Cl** Chlorine 17	40 **Ar** Argon 18
39 **K** Potassium 19	40 **Ca** Calcium 20	45 **Sc** Scandium 21	48 **Ti** Titanium 22	51 **V** Vanadium 23	52 **Cr** Chromium 24	55 **Mn** Manganese 25	56 **Fe** Iron 26	59 **Co** Cobalt 27	59 **Ni** Nickel 28	64 **Cu** Copper 29	65 **Zn** Zinc 30	70 **Ga** Gallium 31	73 **Ge** Germanium 32	75 **As** Arsenic 33	79 **Se** Selenium 34	80 **Br** Bromine 35	84 **Kr** Krypton 36
85 **Rb** Rubidium 37	88 **Sr** Strontium 38	89 **Y** Yttrium 39	91 **Zr** Zirconium 40	93 **Nb** Niobium 41	96 **Mo** Molybdenum 42	**Tc** Technetium 43	101 **Ru** Ruthenium 44	103 **Rh** Rhodium 45	106 **Pd** Palladium 46	108 **Ag** Silver 47	112 **Cd** Cadmium 48	115 **In** Indium 49	119 **Sn** Tin 50	122 **Sb** Antimony 51	128 **Te** Tellurium 52	127 **I** Iodine 53	131 **Xe** Xenon 54
133 **Cs** Caesium 55	137 **Ba** Barium 56	139 **La** Lanthanum 57 *	178 **Hf** Hafnium 72	181 **Ta** Tantalum 73	184 **W** Tungsten 74	186 **Re** Rhenium 75	190 **Os** Osmium 76	192 **Ir** Iridium 77	195 **Pt** Platinum 78	197 **Au** Gold 79	201 **Hg** Mercury 80	204 **Tl** Thallium 81	207 **Pb** Lead 82	209 **Bi** Bismuth 83	**Po** Polonium 84	**At** Astatine 85	**Rn** Radon 86
Fr Francium 87	226 **Ra** Radium 88	227 **Ac** Actinium 89 †															

140 **Ce** Cerium 58	141 **Pr** Praseodymium 59	144 **Nd** Neodymium 60	**Pm** Promethium 61	150 **Sm** Samarium 62	152 **Eu** Europium 63	157 **Gd** Gadolinium 64	159 **Tb** Terbium 65	162 **Dy** Dysprosium 66	165 **Ho** Holmium 67	167 **Er** Erbium 68	169 **Tm** Thulium 69	173 **Yb** Ytterbium 70	175 **Lu** Lutetium 71
232 **Th** Thorium 90	**Pa** Protactinium 91	238 **U** Uranium 92	**Np** Neptunium 93	**Pu** Plutonium 94	**Am** Americium 95	**Cm** Curium 96	**Bk** Berkelium 97	**Cf** Californium 98	**Es** Einsteinium 99	**Fm** Fermium 100	**Md** Mendelevium 101	**No** Nobelium 102	**Lr** Lawrencium 103

*58-71 Lanthanoid series
†90-103 Actinoid series

Key

a **X** b	a = relative atomic mass **X** = atomic symbol b = proton (atomic) number

The volume of one mole of any gas is 24 dm^3 at room temperature and pressure (r.t.p.).

Permission to reproduce items where third-party owned material protected by copyright is included has been sought and cleared where possible. Every reasonable effort has been made by the publisher (UCLES) to trace copyright holders, but if any items requiring clearance have unwittingly been included, the publisher will be pleased to make amends at the earliest possible opportunity.

University of Cambridge International Examinations is part of the Cambridge Assessment Group. Cambridge Assessment is the brand name of University of Cambridge Local Examinations Syndicate (UCLES), which is itself a department of the University of Cambridge.

© UCLES 2013

www.PapaCambridge.com