# Human gas exchange

## Question Paper

| | |
|---|---|
| Level | O Level |
| Subject | Biology |
| Exam Board | Cambridge International Examinations |
| Topic | Respiration |
| Sub Topic | Human gas exchange |
| Booklet | Question Paper |

**Time Allowed:** **56 minutes**

**Score:** **/46**

**Percentage:** **/100**

**1** The diagram shows the human gas exchange system.

Which structure is the trachea?

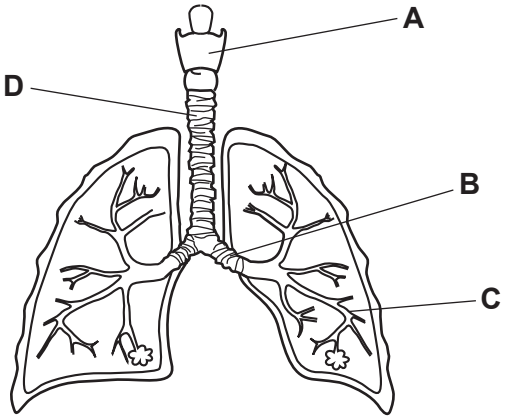


2 The diagram represents some of the muscles involved with breathing.

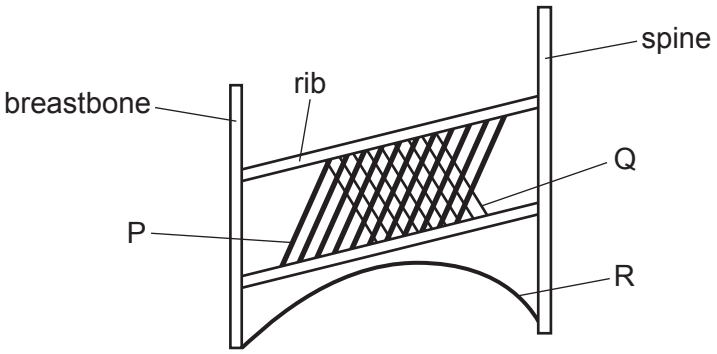


Which muscles are contracting during breathing in?

**A** P and Q **B** Q and R **C** P and R **D** P, Q and R

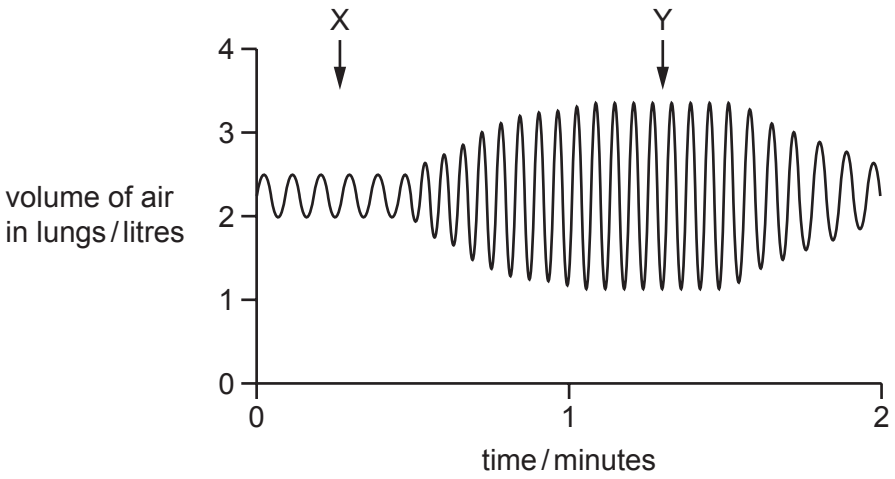

3 The diagram shows changes in the volume of a person's lungs over a period of two minutes.

What could cause the change in the pattern of the graph between points X and Y?

**A** changing from running to walking

**B** changing from walking to running

**C** increased frequency of contractions of the internal intercostal muscles

**D** increased strength of contractions of the internal intercostal muscles

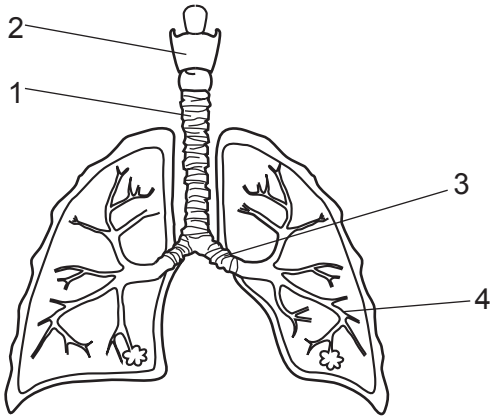

4 The diagram shows part of the human gas exchange system.

What are the labelled structures?

| | larynx | trachea | bronchus | bronchiole |
|---|---|---|---|---|
| **A** | 1 | 2 | 3 | 4 |
| **B** | 2 | 1 | 3 | 4 |
| **C** | 1 | 2 | 4 | 3 |
| **D** | 2 | 1 | 4 | 3 |

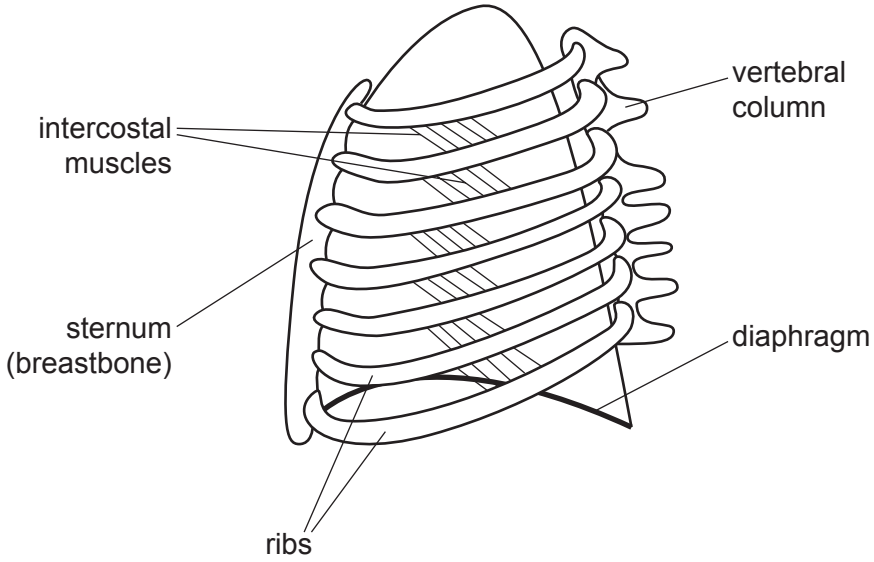

5 The diagram shows the rib cage and some of the muscles involved in breathing as seen from the side.

What happens when the intercostal muscles shown in the diagram contract?

**A** The diaphragm moves down.

**B** The lungs inflate.

**C** The pressure inside the lungs decreases.

**D** The ribs move down.

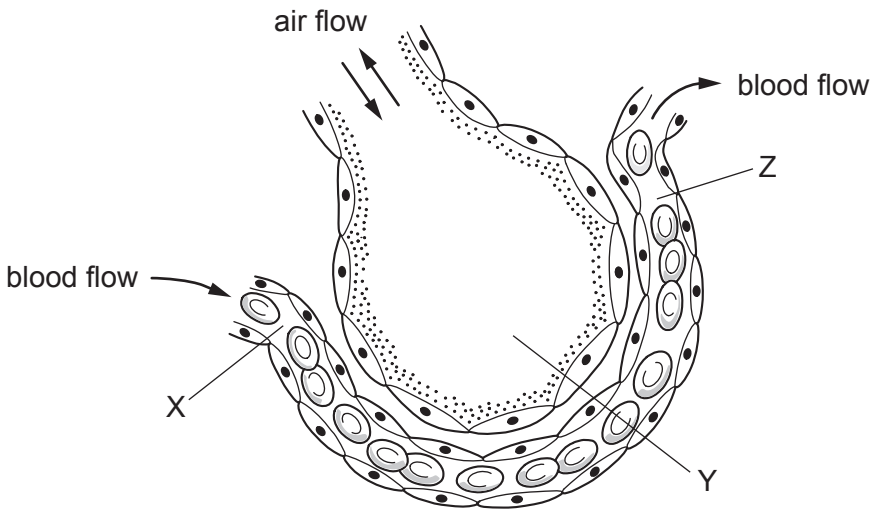

6 The diagram shows a section of an alveolus and a capillary in a lung.

What are the relative concentrations of **carbon dioxide** at X, Y and Z?

| | X | Y | Z |
|---|---|---|---|
| **A** | high | high | high |
| **B** | high | low | low |
| **C** | low | high | high |
| **D** | low | high | low |

**7** The table shows the effect of exercise on the rate and depth of breathing.

| | breathing rate / breaths per minute | volume of each breath / $cm^3$ |
|---|---|---|
| at rest | 12 | 500 |
| after exercise | 24 | 1000 |

What is the increase in the volume of air exchanged per minute after exercise, compared to at rest?

**A** 1000 $cm^3$ **B** 6000 $cm^3$ **C** 18 000 $cm^3$ **D** 24 000 $cm^3$

8 What is the composition of expired air?

| gas | composition (%) | | | |
|---|---|---|---|---|
| | A | B | C | D |
| oxygen | 4 | 16 | 16 | 21 |
| carbon dioxide | 21 | 4 | 0.04 | 0.04 |
| nitrogen | 74 | 78 | 78 | 78 |
| water vapour | variable | saturated | saturated | variable |

9 What happens when we breathe out with force?

| | diaphragm | external intercostal muscles | internal intercostal muscles |
|---|---|---|---|
| A | contracts | contract | relax |
| B | contracts | relax | relax |
| C | relaxes | contract | contract |
| D | relaxes | relax | contract |

10 Which changes occur as a person exercises?

| | depth of breathing | breathing rate |
|---|---|---|
| A | decreases | decreases |
| B | decreases | increases |
| C | increases | decreases |
| D | increases | increases |

**11** What happens to the diaphragm and the external intercostal muscles when breathing in?

| | diaphragm | external intercostal muscles |
|---|---|---|
| **A** | contracts | contract |
| **B** | contracts | relax |
| **C** | relaxes | contract |
| **D** | relaxes | relax |

**12**

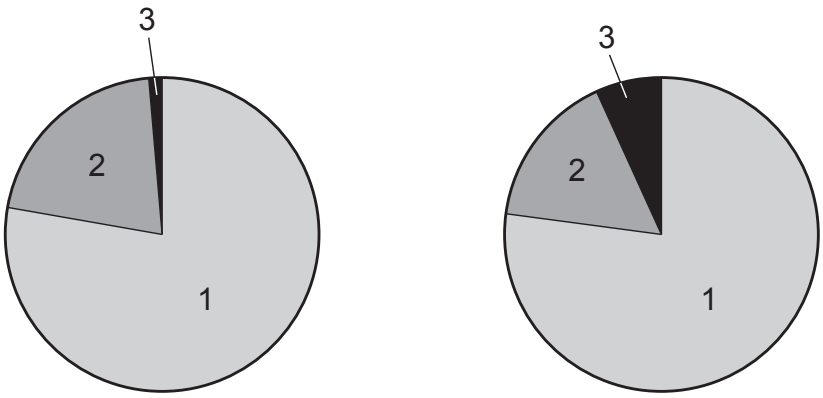

The pie charts show the proportion of gases in samples of dried inspired and expired air.

inspired air  expired air

Which segments represent which gases?

| | segment 1 | segment 2 | segment 3 |
|---|---|---|---|
| **A** | nitrogen | other gases | oxygen |
| **B** | nitrogen | oxygen | other gases |
| **C** | oxygen | other gases | nitrogen |
| **D** | oxygen | other gases | carbon dioxide |

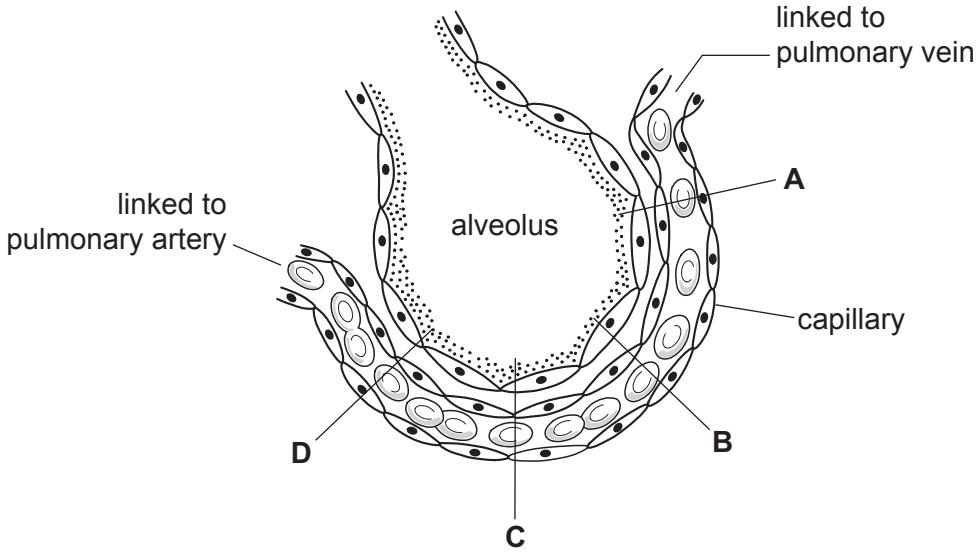

13 The diagram shows an alveolus and an associated blood capillary.

At which point will the greatest rate of diffusion of carbon dioxide occur?

14 What happens to the volume of the thorax and the air pressure in the lungs during breathing out?

| | volume of thorax | air pressure in lungs |
|---|---|---|
| **A** | decreases | increases |
| **B** | decreases | remains constant |
| **C** | increases | increases |
| **D** | increases | remains constant |

15 What happens to the diaphragm muscles and to the internal and external intercostal muscles when a person breathes out during exercise?

| | diaphragm | external intercostal muscles | internal intercostal muscles |
|---|---|---|---|
| **A** | contracts | contract | relax |
| **B** | contracts | relax | contract |
| **C** | relaxes | contract | relax |
| **D** | relaxes | relax | contract |

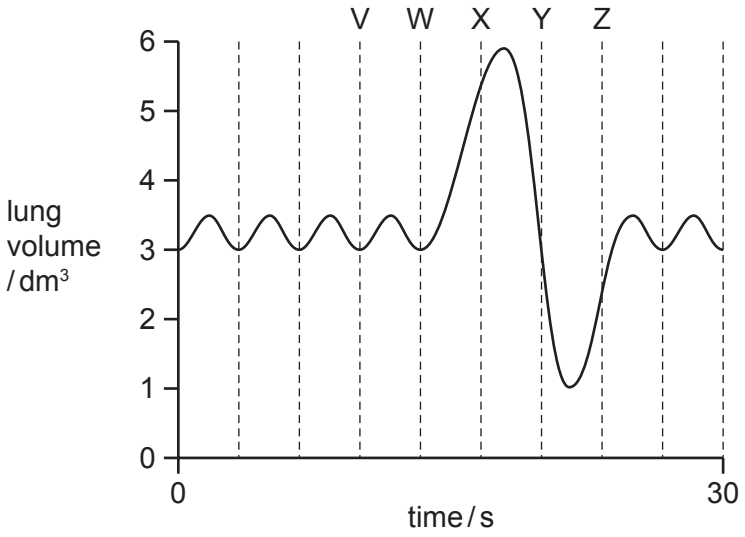

16 The graph shows changes in the amount of air in a person's lungs over a period of 30 seconds.

Between which time periods is the rate of breathing fastest?

**A** V to W **B** W to X **C** X to Y **D** Y to Z

17 In the human breathing system, which features maintain the carbon dioxide gradient between the alveoli and the outside air?

1 blood continually pumped to the alveoli

2 breathing in and out

3 moist alveolar surfaces

4 thin alveolar walls

**A** 1 and 2 **B** 1 and 4 **C** 2 and 3 **D** 3 and 4

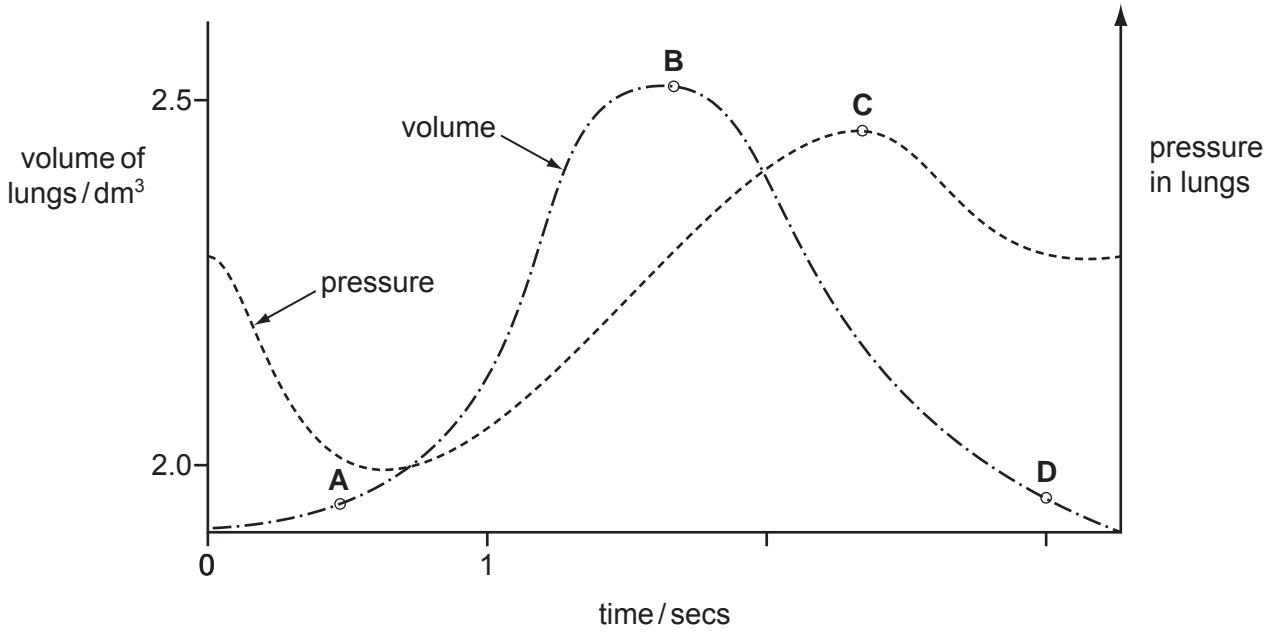

18 The graph shows how the pressure and volume inside the lungs change during one complete breath.

At which point are the muscles of the diaphragm starting to contract?

19 Which processes help the excretion of carbon dioxide from the lungs?

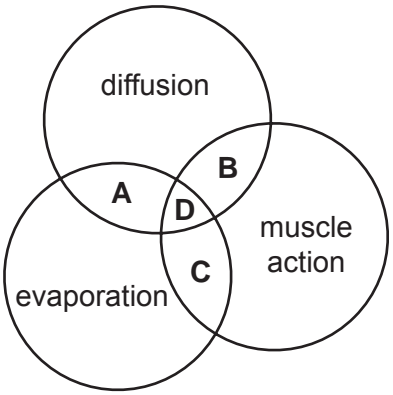

20 The diagram represents the human respiratory system.

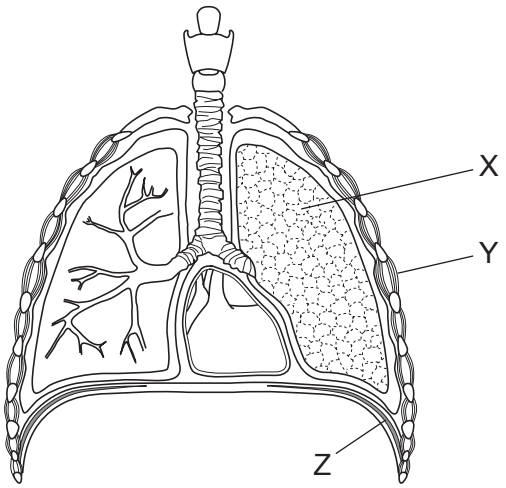


Which structures contain muscles that contract when breathing in?

**A** X only

**B** X and Y only

**C** Y and Z only

**D** X, Y and Z

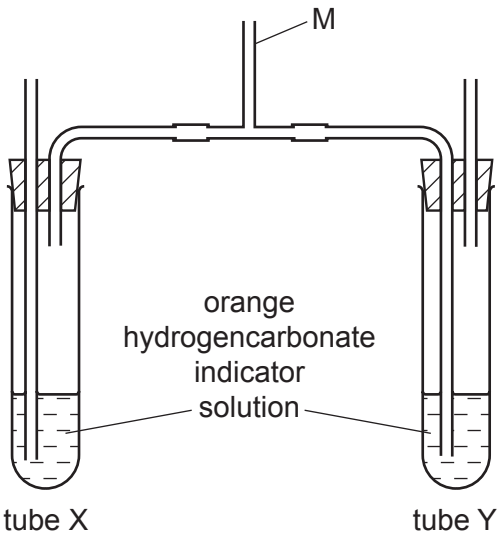

21 The diagram shows apparatus used to investigate breathing.

At the start, both tubes contain orange hydrogencarbonate indicator solution.

The solution is orange when atmospheric air passes through it.
The solution changes to red when air with less carbon dioxide passes through it.
The solution changes to yellow when air with more carbon dioxide passes through it.

Which changes occur to the hydrogencarbonate indicator solution in tubes X and Y when a person breathes in and out through the tube M?

| | solution in tube X | solution in tube Y |
|---|---|---|
| **A** | becomes red | becomes yellow |
| **B** | becomes yellow | becomes red |
| **C** | stays orange | becomes red |
| **D** | stays orange | becomes yellow |

22 The table shows the percentage composition of four samples of air.

Which sample has been breathed out by a person?

| | oxygen | carbon dioxide | water vapour |
|---|---|---|---|
| **A** | 16 | 0.3 | saturated |
| **B** | 16 | 4 | saturated |
| **C** | 21 | 0.03 | trace |
| **D** | 21 | 3 | trace |

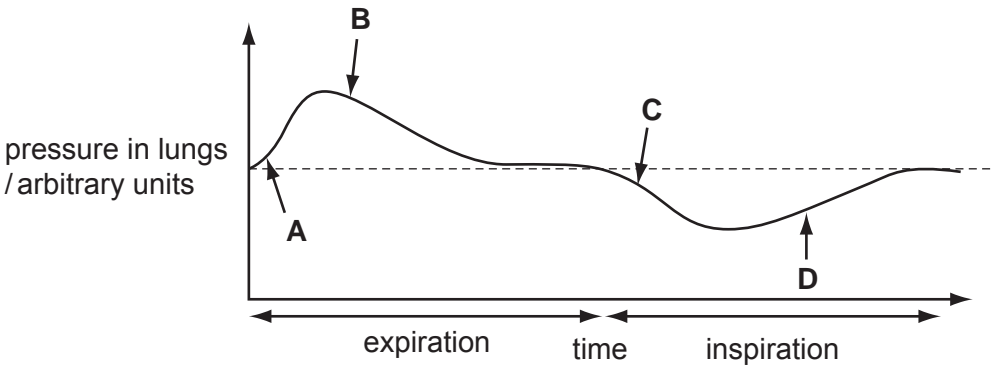

23 The diagram illustrates changes in air pressure taking place inside the lungs during a complete cycle of breathing.

Which position on the graph corresponds to the point at which the ribs are beginning to be lowered?

24 What properties make the alveoli walls efficient at gas exchange?

| | elastic tissue in walls | equal oxygen concentrations inside and out | walls one cell thick |
|---|---|---|---|
| **A** | ✓ | ✓ | ✗ |
| **B** | ✓ | ✓ | ✓ |
| **C** | ✓ | ✗ | ✓ |
| **D** | ✗ | ✓ | ✓ |

25 Which muscles contract when breathing out powerfully, such as when playing the trumpet?

| | diaphragm | external intercostals | internal intercostals |
|---|---|---|---|
| **A** | no | no | yes |
| **B** | no | yes | no |
| **C** | yes | no | yes |
| **D** | yes | yes | no |

26 What happens to the diaphragm when breathing in?

| | muscle action | shape becomes |
|---|---|---|
| **A** | contraction | domed |
| **B** | relaxation | domed |
| **C** | contraction | flattened |
| **D** | relaxation | flattened |

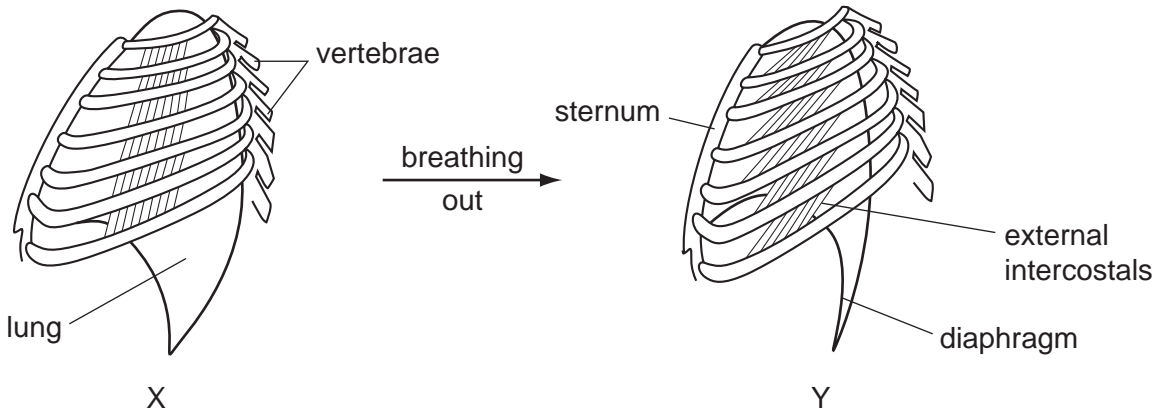

27 The diagram shows the ribs and some of the muscles used in breathing.

Which muscles relax in moving from position X to position Y?

| | diaphragm | external intercostals |
|---|---|---|
| **A** | no | no |
| **B** | no | yes |
| **C** | yes | no |
| **D** | yes | yes |

28 The table shows the composition of inspired and expired air.

| | inspired air % | expired air % |
|---|---|---|
| carbon dioxide | 0.04 | X |
| oxygen | 20 | 16 |
| nitrogen and inert gases | 79.96 | Y |

What are the likely percentages at X and Y?

| | X | Y |
|---|---|---|
| **A** | 0.04 | 83.96 |
| **B** | 4.04 | 79.96 |
| **C** | 20.04 | 63.96 |
| **D** | 83.96 | 0.04 |

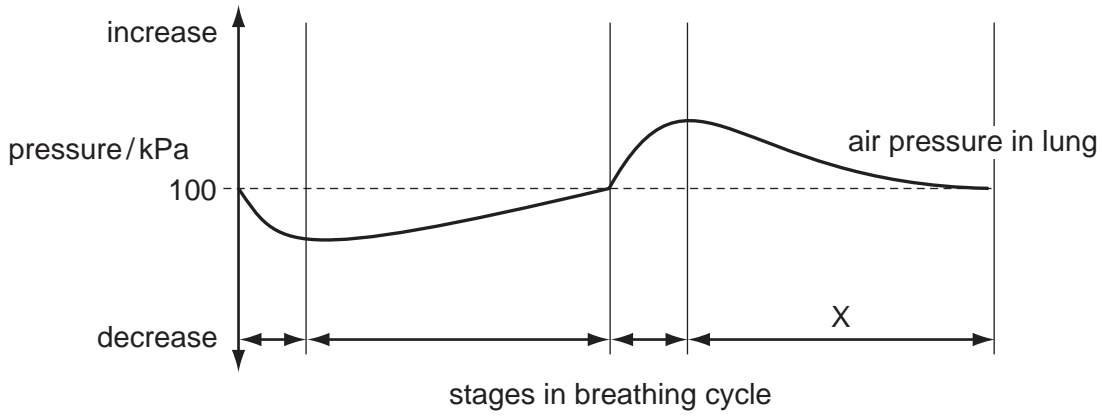

29 The graph shows changes in the air pressure within the lungs during one breathing cycle.

What causes the change in air pressure during stage X?

**A** contraction of diaphragm muscles

**B** increase in volume of lungs

**C** outflow of air from lungs

**D** relaxation of internal intercostal muscles

30 What do the cilia do in the bronchi of the lungs?

| | trap bacteria | move mucus out of the lungs |
|---|---|---|
| **A** | ✓ | ✓ |
| **B** | ✓ | ✗ |
| **C** | ✗ | ✓ |
| **D** | ✗ | ✗ |

key
✓ = function of the cilia
✗ = not a function of the cilia

31 The following changes take place in an athlete's body during a 100 m race.

Which change occurs first?

**A** increased availability of oxygen to muscles

**B** increased breathing rate

**C** increased carbon dioxide concentration in the blood

**D** increased production of carbon dioxide by muscles

32 What happens to the muscles of the diaphragm, the external intercostal muscles and the position of the diaphragm when breathing in?

| | diaphragm muscles | external intercostal muscles | diaphragm movement |
|---|---|---|---|
| **A** | contract | contract | downward |
| **B** | contract | relax | upward |
| **C** | relax | contract | upward |
| **D** | relax | relax | downward |

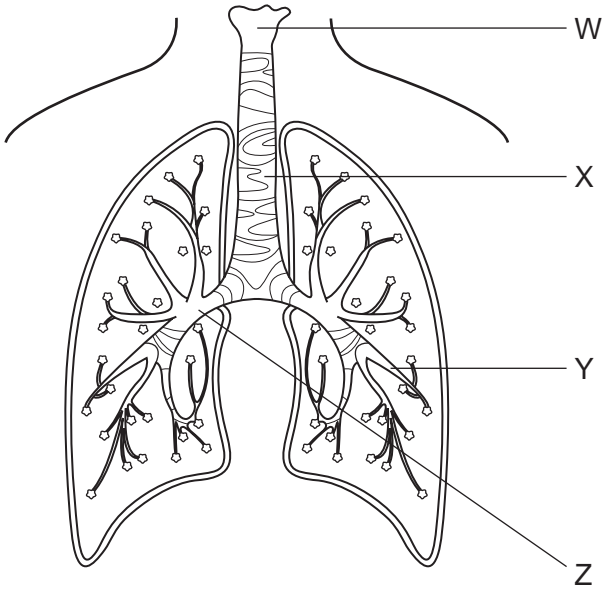

33 The diagram shows part of the human gas exchange system.

What are W, X, Y and Z?

| | bronchus | bronchiole | larynx | trachea |
|---|---|---|---|---|
| **A** | W | X | Z | Y |
| **B** | X | Z | Y | W |
| **C** | Y | W | X | Z |
| **D** | Z | Y | W | X |

34 When breathing out, which changes occur in the volume of the thorax, the rib cage and the diaphragm?

| | volume of thorax | rib cage | diaphragm |
|---|---|---|---|
| **A** | decreases | lowered | rises |
| **B** | decreases | raised | pulled down |
| **C** | increases | lowered | rises |
| **D** | increases | raised | pulled down |

35 The composition of inhaled air and exhaled air is different.

Which analysis is correct?

| | inhaled air | exhaled air |
|---|---|---|
| **A** | more carbon dioxide | less oxygen |
| **B** | less oxygen | less carbon dioxide |
| **C** | more oxygen | more carbon dioxide |
| **D** | less carbon dioxide | more oxygen |

36 The table shows the composition of inspired and expired air.

| | inspired air % | expired air % |
|---|---|---|
| oxygen | 20 | 16 |
| carbon dioxide | 0.04 | X |
| nitrogen and inert gases | 79.96 | Y |

What are the likely percentages at X and Y?

| | X | Y |
|---|---|---|
| **A** | 0.04 | 83.96 |
| **B** | 4 | 80 |
| **C** | 20 | 64 |
| **D** | 83.96 | 0.04 |

37 Which feature of alveoli decreases the distance over which oxygen and carbon dioxide molecules diffuse?

**A** Each alveolus has a large blood supply.

**B** Each alveolus is only 0.1-0.2 mm in diameter.

**C** There are approximately 150 million alveoli in each lung.

**D** The walls of the alveoli are only one cell thick.

38 Which changes occur as a person breathes in deeply?

| | diaphragm muscle | external intercostal muscles |
|---|---|---|
| A | contracts | contract |
| B | contracts | no change |
| C | relaxes | contract |
| D | relaxes | relax |

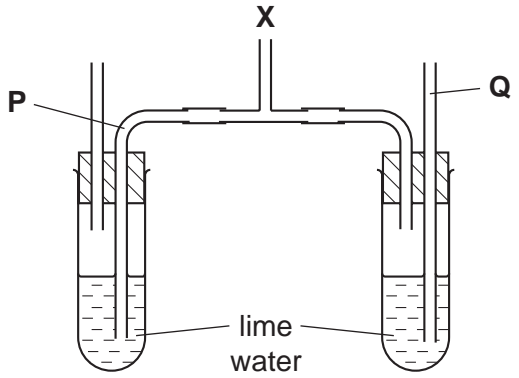

39 The diagram shows apparatus to investigate inspired and expired air. A person breathes in and out through tube **X**.

What are the carbon dioxide concentrations at **P** and **Q**?

| | $CO_2$ at **P** (%) | $CO_2$ at **Q** (%) |
|---|---|---|
| A | 16 | 20 |
| B | 0.04 | 4.00 |
| C | 4.00 | 0.04 |
| D | 20 | 16 |

40 The table shows the percentage composition of a gas in inspired and in expired air.

| % composition | |
|---|---|
| inspired air | expired air |
| 21.0 | 16.0 |

What is the gas?

**A** carbon dioxide

**B** nitrogen

**C** oxygen

**D** water vapour

41 Through which sequence does carbon dioxide pass as it leaves the lungs?

**A** alveolar wall → in the alveoli → blood → capillary wall

**B** blood → capillary wall → alveolar wall → in the alveoli

**C** capillary wall → blood → in the alveoli → alveolar wall

**D** in the alveoli → alveolar wall → capillary wall → blood

42 The table shows ventilation rates of an adult while resting and while exercising.

| adult | volume of air inhaled per breath / $cm^3$ | number of breaths per minute | volume of air exchanged per minute / $cm^3$ |
|---|---|---|---|
| resting | 400 | 20 | 8000 |
| exercising | 1200 | 40 | ? |

What is the volume of air exchanged per minute while exercising?

**A** 16 000 $cm^3$ **B** 24 000 $cm^3$ **C** 32 000 $cm^3$ **D** 48 000 $cm^3$

43 Why does emphysema cause severe breathlessness?

**A** The alveoli become coated with tar.

**B** The cilia lining the trachea are destroyed.

**C** The lungs become cancerous.

**D** The surface area of the lungs is reduced.

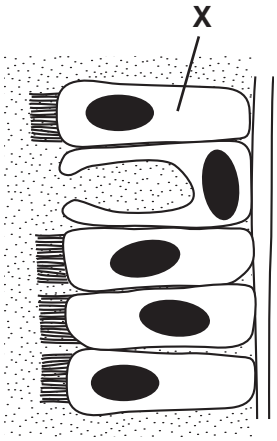

44 The diagram shows part of the lining of the human trachea.

What is the function of cell **X**?

**A** gaseous exchange

**B** mucus removal

**C** phagocytosis

**D** secretion of mucus

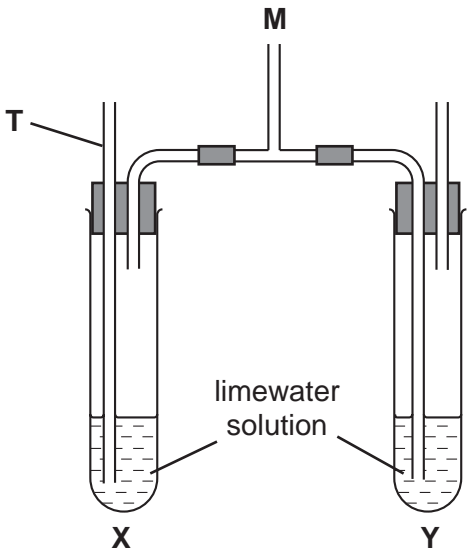

45 The apparatus shown is used to investigate gas exchange during breathing.

What would occur when a person breaths out through tube **M**?

**A** The solutions in **X** and **Y** both turn cloudy.

**B** The solution in **X** remains clear, but that in **Y** turns cloudy.

**C** The solution in **X** turns cloudy, but that in **Y** remains clear.

**D** The solution in **X** is forced out through the tube **T**.

**46** Which sequence of structures does an oxygen molecule pass through as it is taken into the body?

| | first → last | | | | | | |
|---|---|---|---|---|---|---|---|
| **A** | larynx | → | trachea | → | bronchioles | → | capillaries |
| **B** | trachea | → | larynx | → | bronchioles | → | capillaries |
| **C** | larynx | → | trachea | → | capillaries | → | bronchioles |
| **D** | trachea | → | larynx | → | capillaries | → | bronchioles |