www.PapaCambridge.com

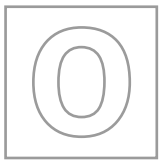

UNIVERSITY OF CAMBRIDGE INTERNATIONAL EXAMINATIONS
General Certificate of Education Ordinary Level

GEOGRAPHY **2217/13**

Paper 1 **October/November 2010**

INSERT

1 hour 45 minutes

READ THESE INSTRUCTIONS FIRST

This Insert contains Photographs A and B for Question 2, Photograph C for Question 4, Figs 8A and 8B for Question 5 and Photograph D for Question 6.

This document consists of **5** printed pages and **3** blank pages.

DC (SLM) 34955/1
© UCLES 2010

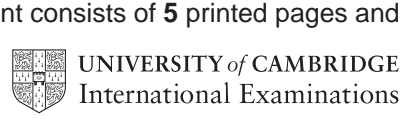

www.PapaCambridge.com

Photograph A showing area A for Question 2

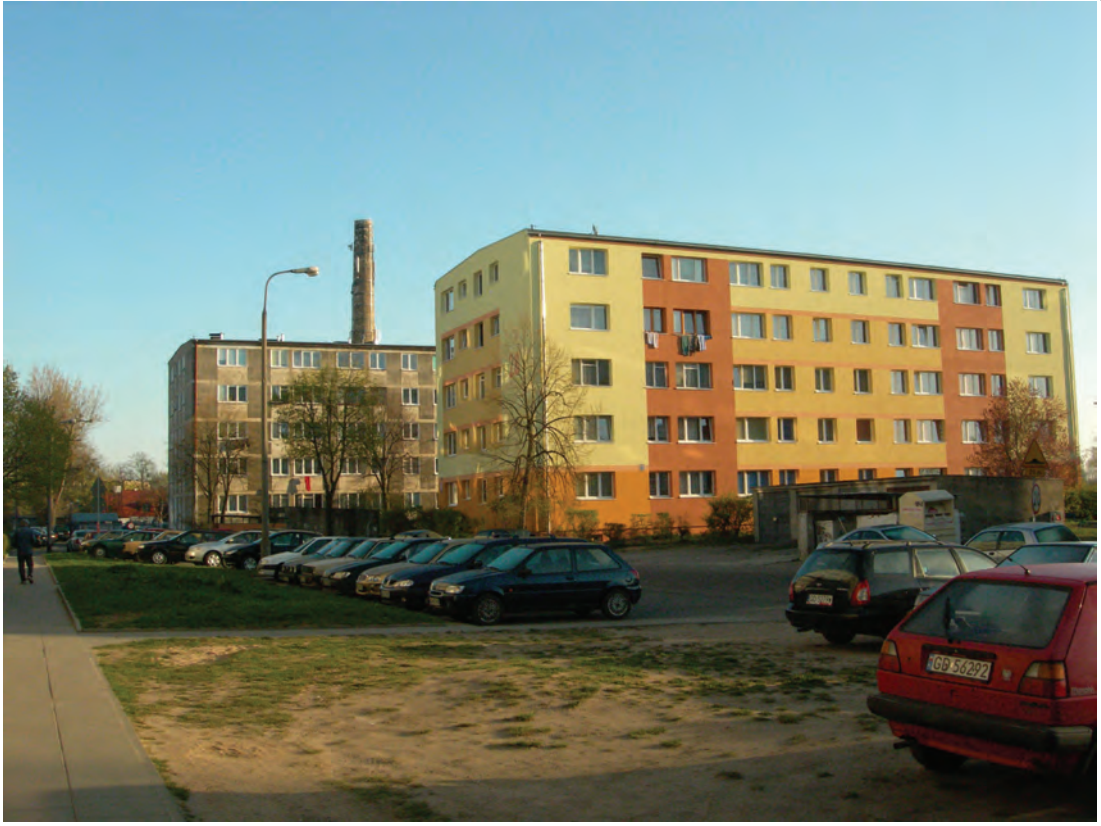

Photograph B showing area B for Question 2

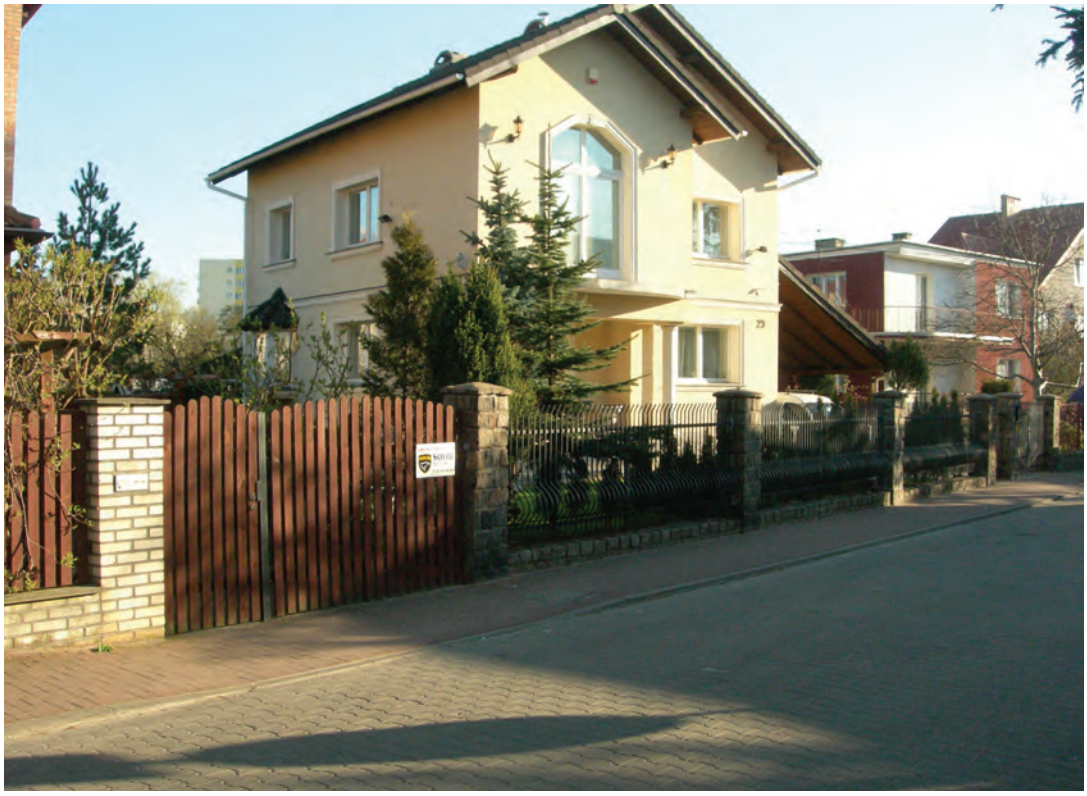

Photograph C for Question 4

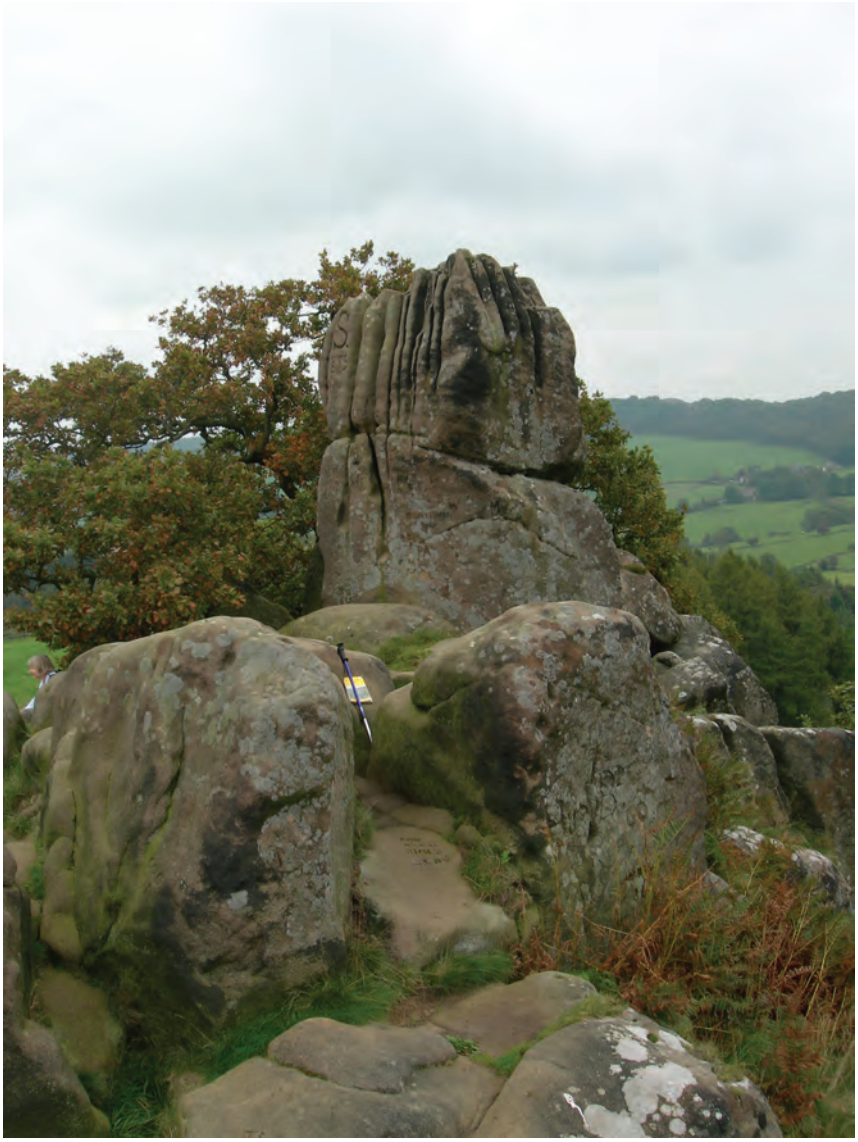

www.PapaCambridge.com

www.PapaCambridge.com

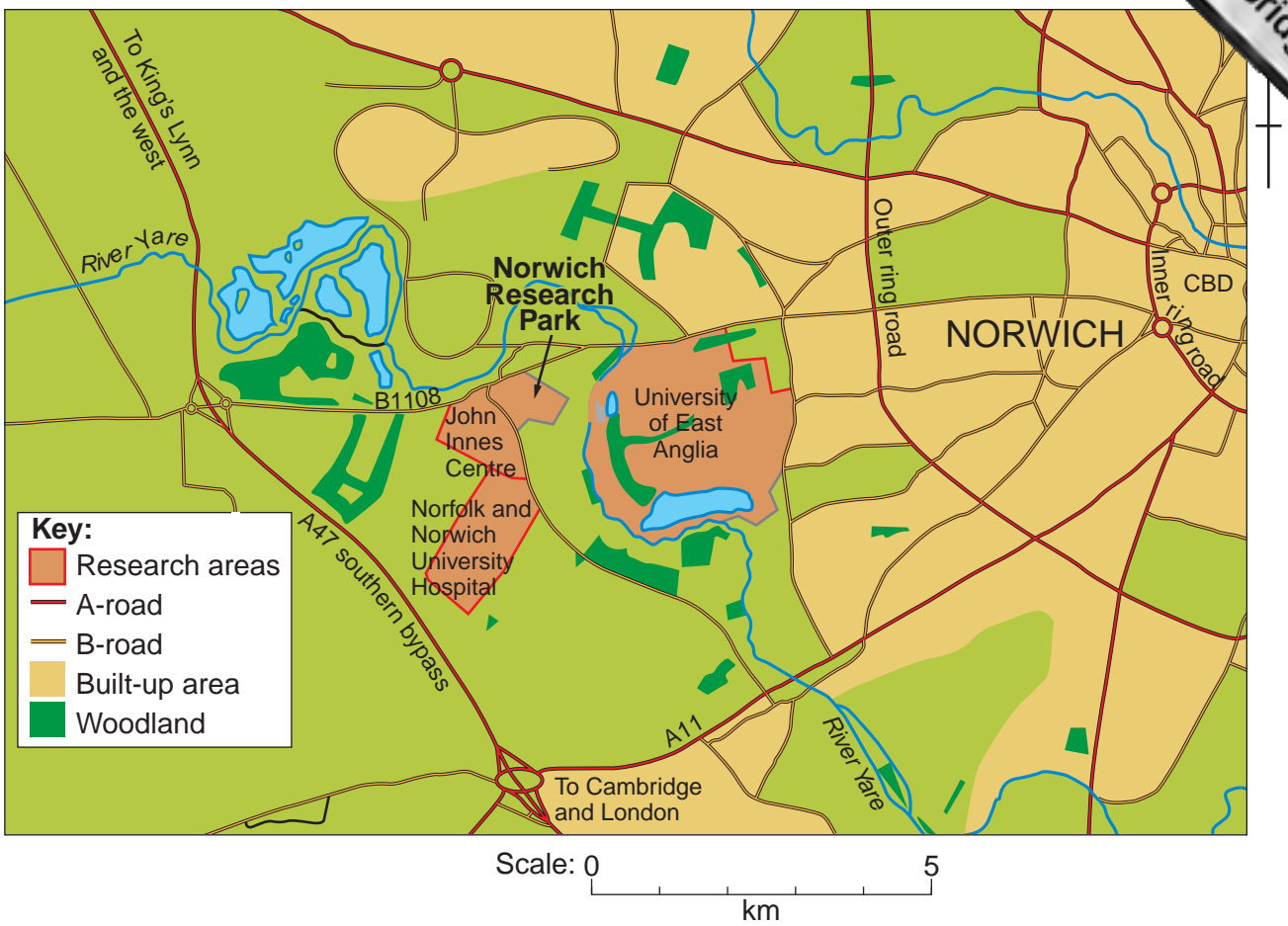

Fig. 8A for Question 5

Fig. 8B for Question 5

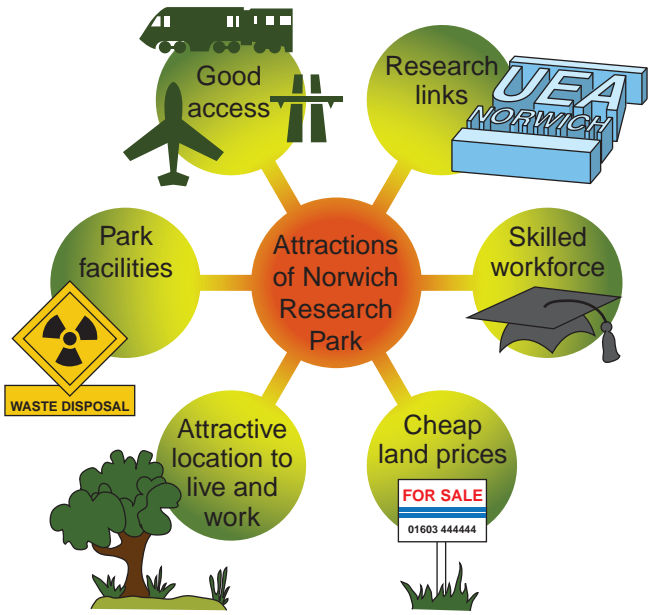

Photograph D for Question 6

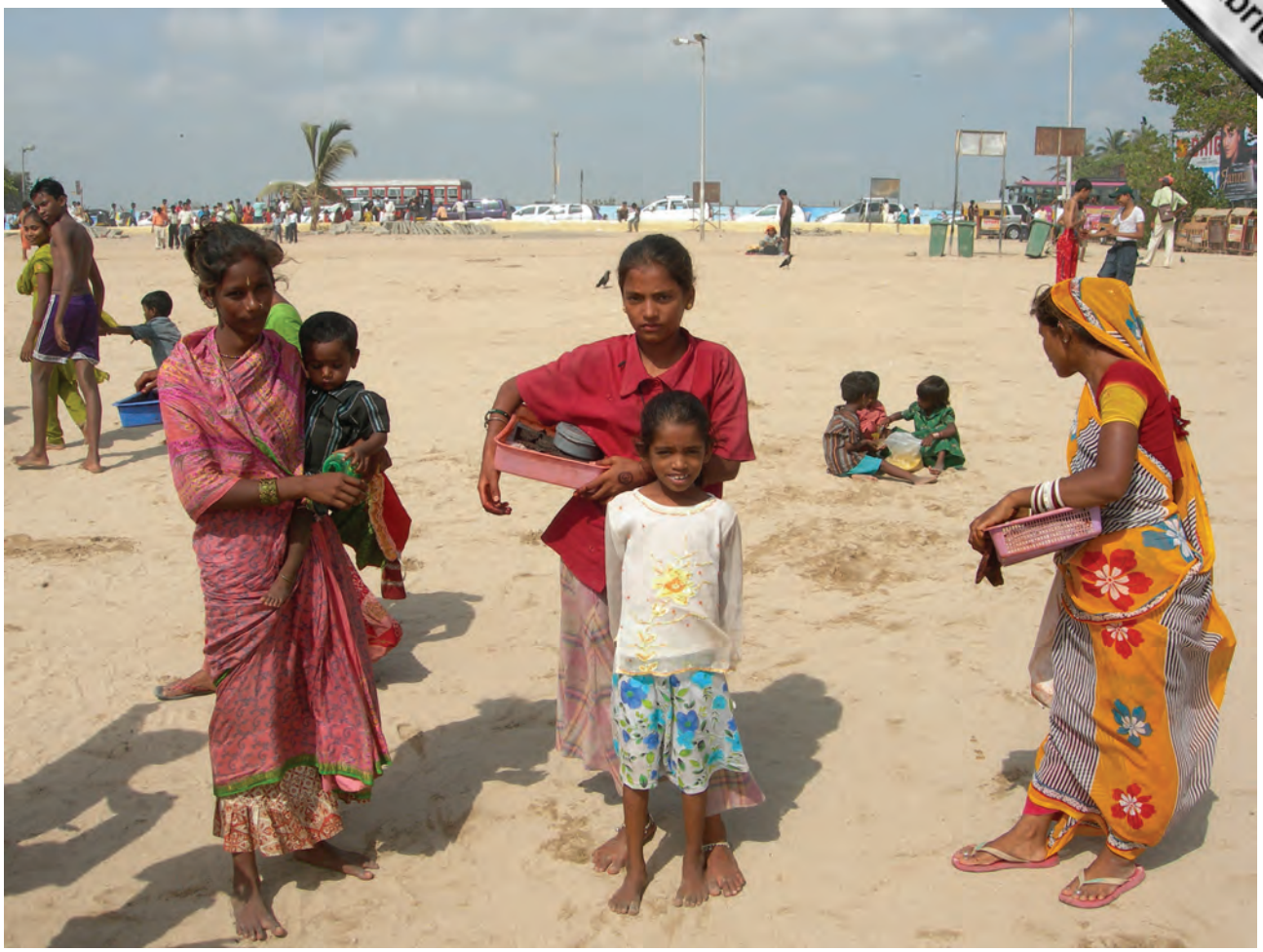

www.PapaCambridge.com

BLANK PAGE

www.PapaCambridge.com

BLANK PAGE

www.PapaCambridge.com

BLANK PAGE

www.PapaCambridge.com

University of Cambridge International Examinations is part of the Cambridge Assessment Group. Cambridge Assessment is the brand name of University of Cambridge Local Examinations Syndicate (UCLES), which is itself a department of the University of Cambridge.