www.PapaCambridge.com

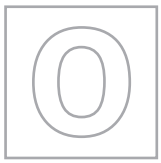

UNIVERSITY OF CAMBRIDGE INTERNATIONAL EXAMINATIONS
General Certificate of Education Ordinary Level

GEOGRAPHY **2217/12**

Paper 1 **October/November 2011**

INSERT

1 hour 45 minutes

READ THESE INSTRUCTIONS FIRST

The Insert contains Photograph A for Question 2, Photographs B, C and D for Question 3 and Photograph E for Question 4.

This document consists of **4** printed pages.

DC (RW/DJ) 46723
© UCLES 2011

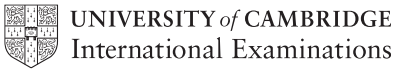

www.PapaCambridge.com

Photograph A for Question 2

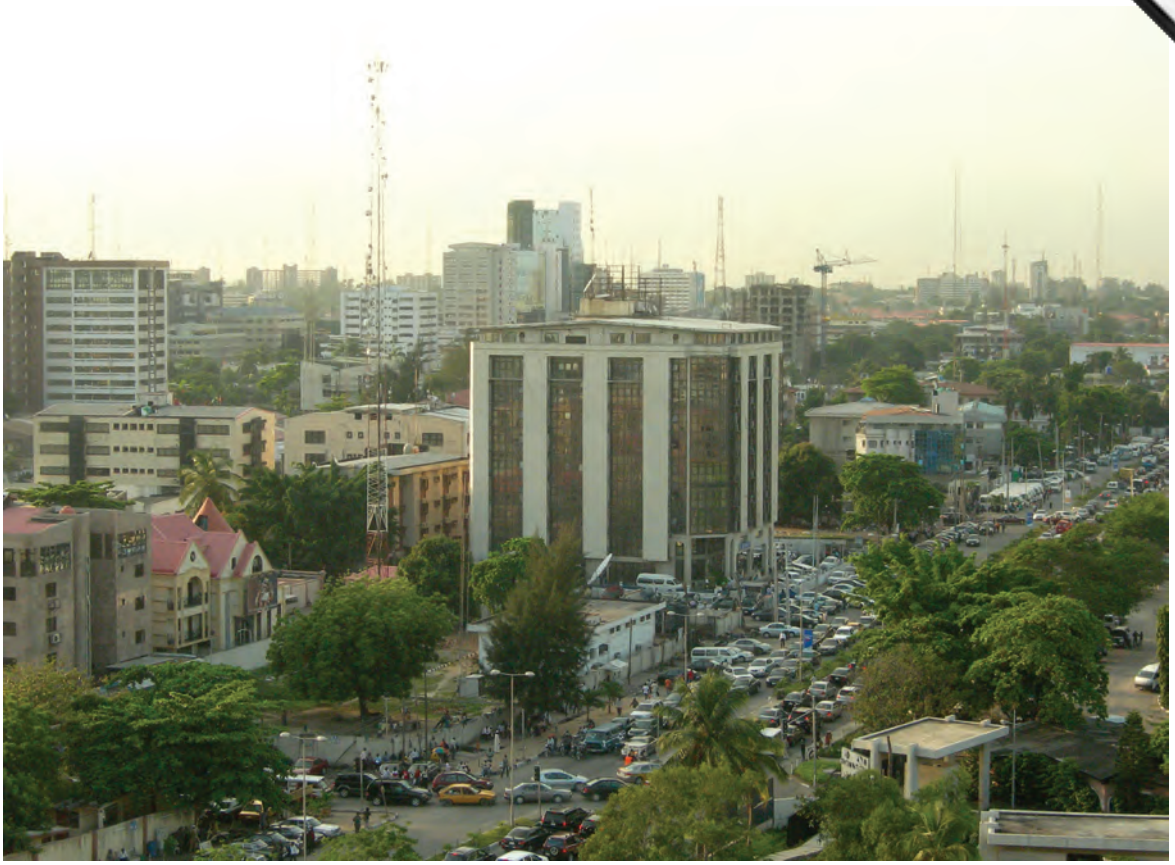

Photograph B for Question 3

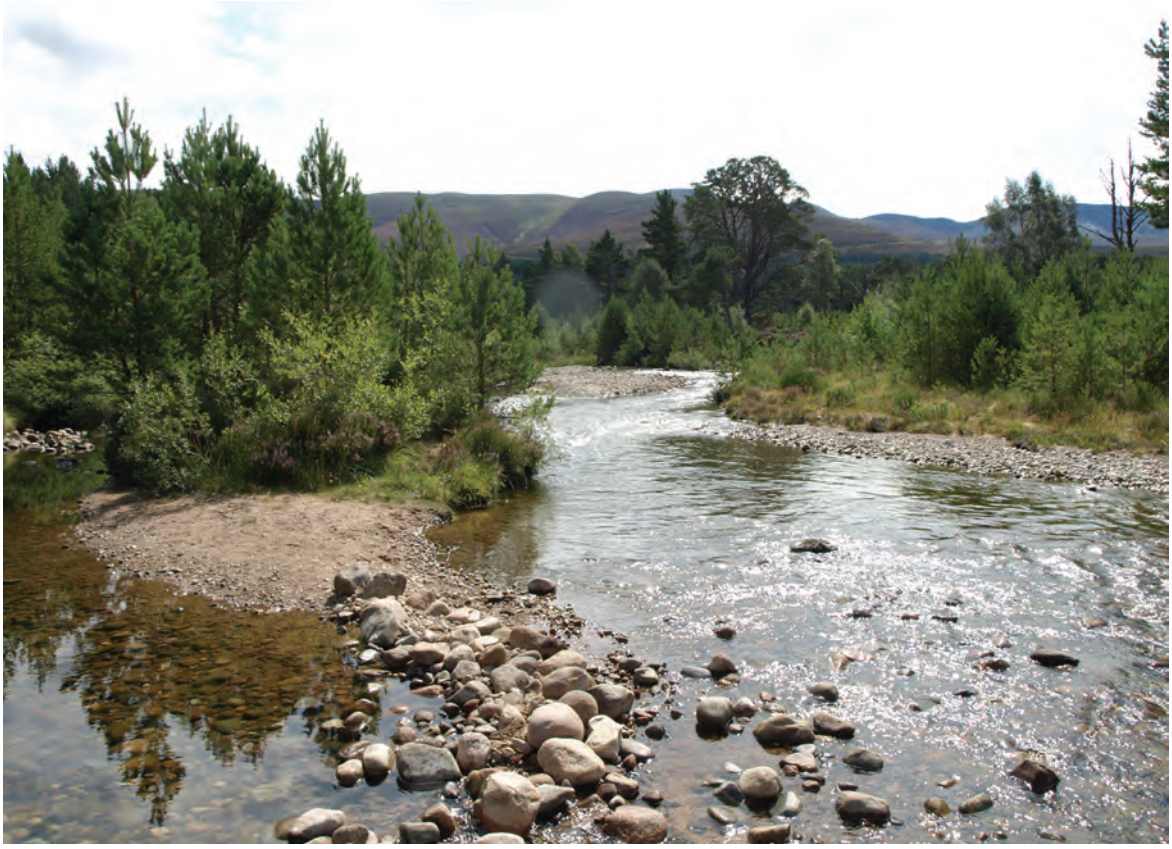

www.PapaCambridge.com

Photograph C for Question 3

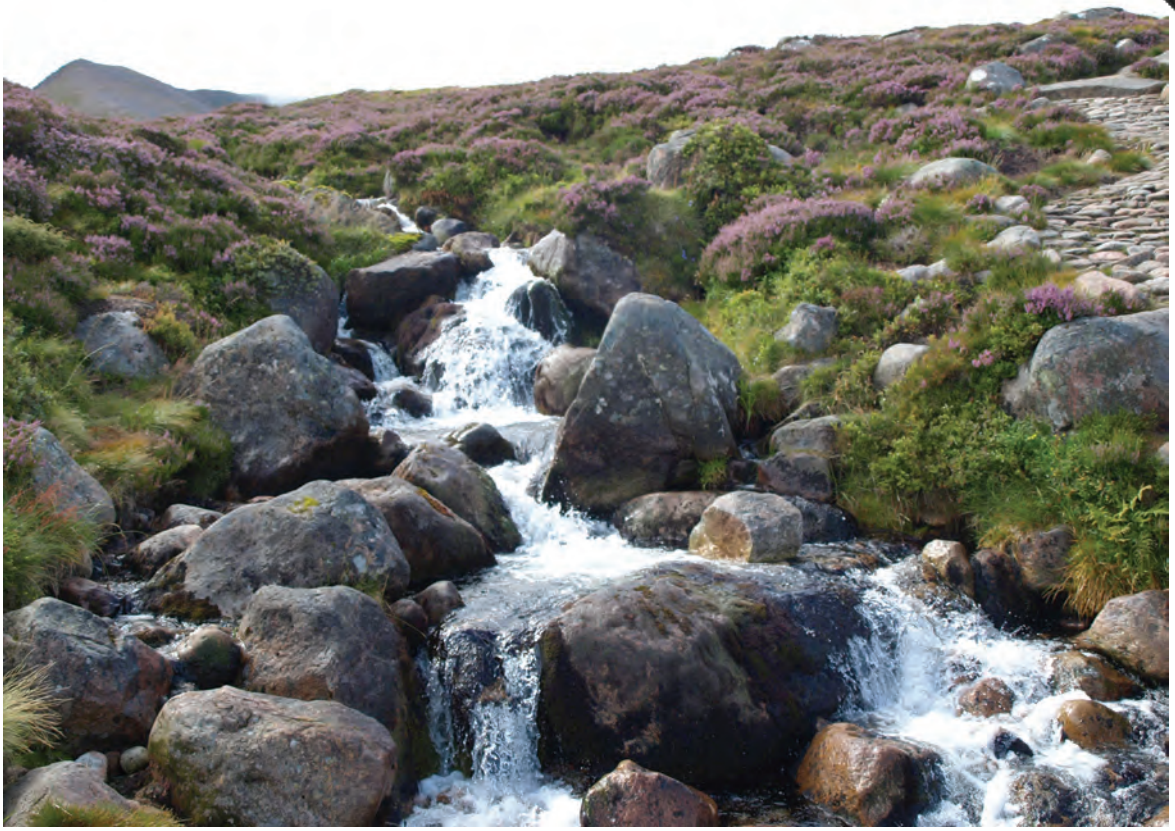

Photograph D for Question 3

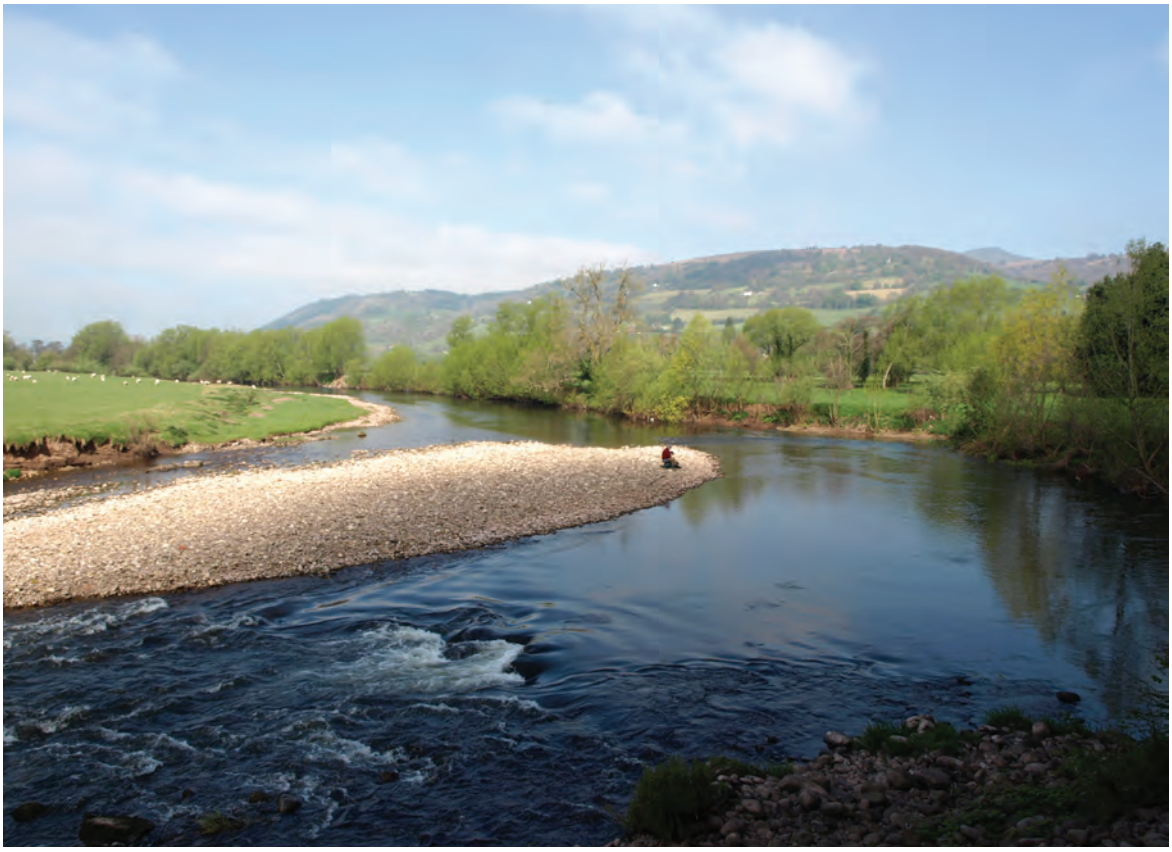

www.PapaCambridge.com

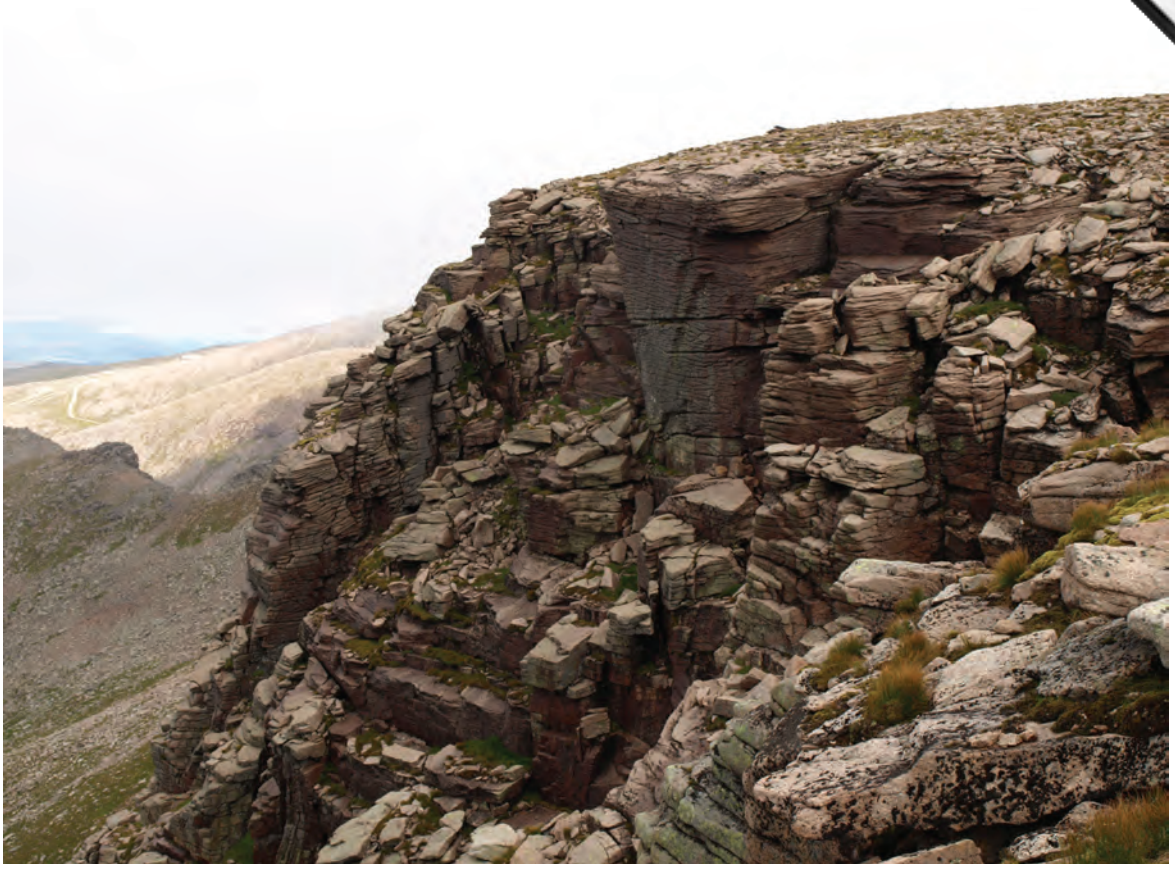

Photograph E for Question 4

Permission to reproduce items where third-party owned material protected by copyright is included has been sought and cleared where possible. Every reasonable effort has been made by the publisher (UCLES) to trace copyright holders, but if any items requiring clearance have unwittingly been included, the publisher will be pleased to make amends at the earliest possible opportunity.

University of Cambridge International Examinations is part of the Cambridge Assessment Group. Cambridge Assessment is the brand name of University of