www.PapaCambridge.com

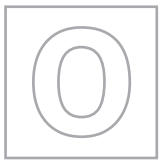

UNIVERSITY OF CAMBRIDGE INTERNATIONAL EXAMINATIONS
General Certificate of Education Ordinary Level

GEOGRAPHY **2217/23**

Paper 2 **May/June 2012**

INSERT

2 hours 15 minutes

READ THESE INSTRUCTIONS FIRST

This Insert contains Photograph A for Question 3, Fig. 10 for Question 7, and Figs 13 and 14 for Question 8.

The Insert is **not** required by the Examiner.

This document consists of **4** printed pages.

DC (NH/SW) 47720/4
© UCLES 2012

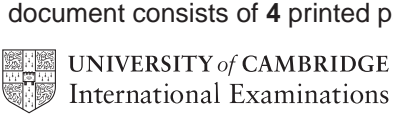

Photograph A for Question 3

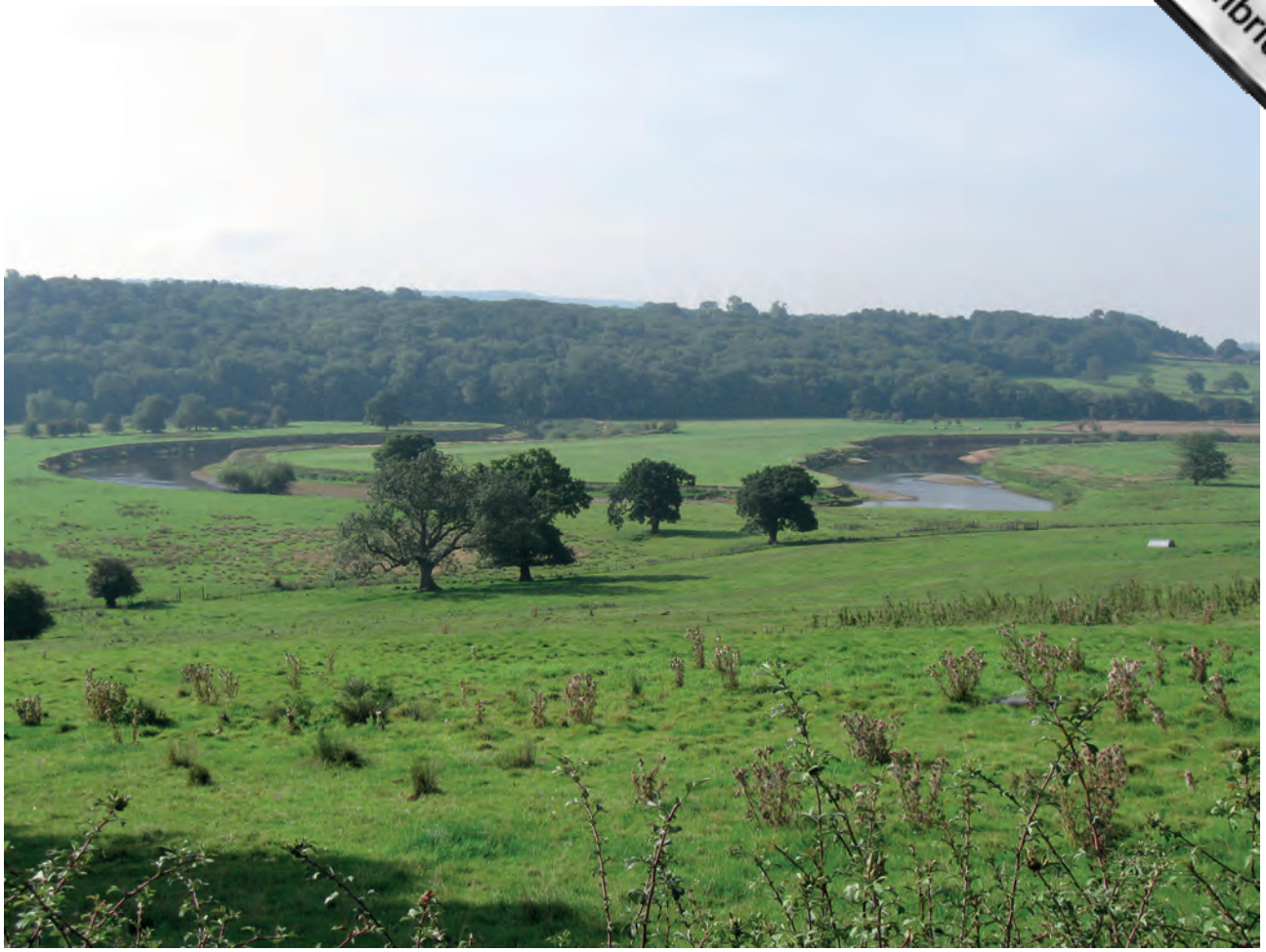

www.PapaCambridge.com

www.PapaCambridge.com

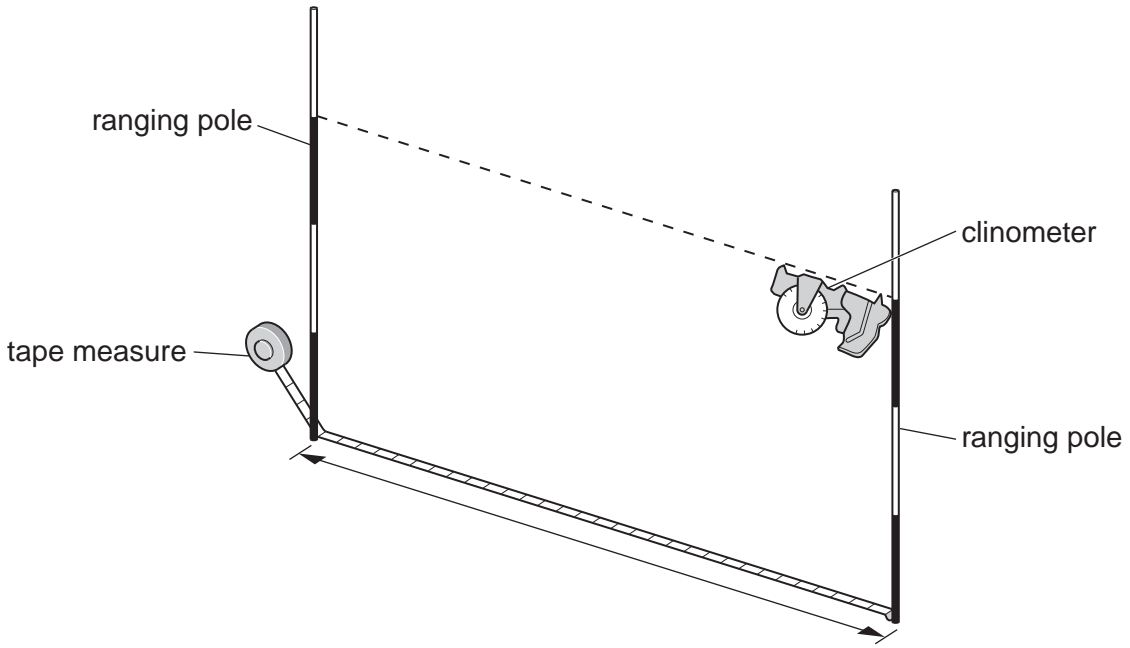

Fig. 10 for Question 7

Measuring equipment

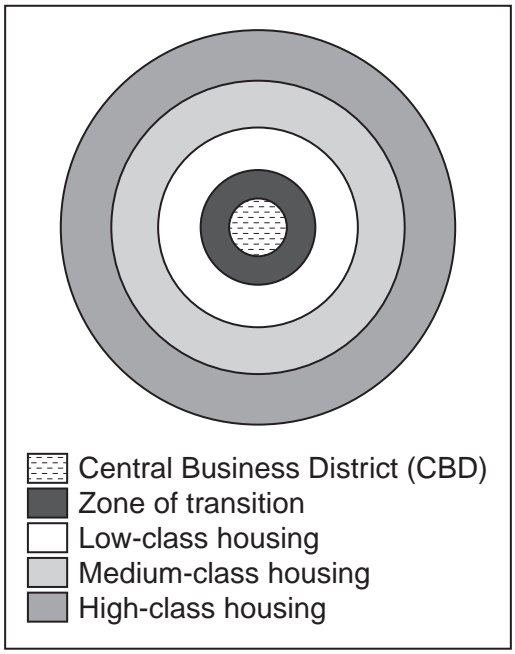

Fig. 13 for Question 8

Textbook model of land use

www.PapaCambridge.com

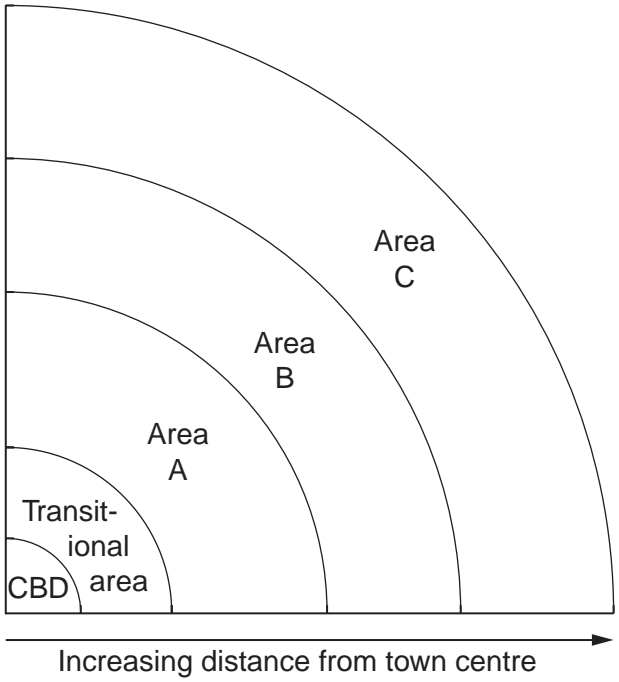

Fig. 14 for Question 8

Different housing areas used in the survey

Key

Area A: terraced houses built around 1900

Area B: semi-detached houses built in the 1930s

Area C: detached houses built since 2000

University of Cambridge International Examinations is part of the Cambridge Assessment Group. Cambridge Assessment is the brand name of University of