Cambridge O Level

Cambridge International Examinations
Cambridge Ordinary Level

GEOGRAPHY **2217/23**

Paper 2 **May/June 2014**

INSERT

2 hours 15 minutes

6431428735-I

READ THESE INSTRUCTIONS FIRST

This Insert contains Photograph A for Question 3, Photograph B, Figs 9, 10 and 11 and Tables 2 and 3 for Question 7, and Tables 4 and 5 for Question 8.

The Insert is **not** required by the Examiner.

This document consists of **8** printed pages.

DC (LK/CGW) 81396/3
© UCLES 2014

CAMBRIDGE International Examinations

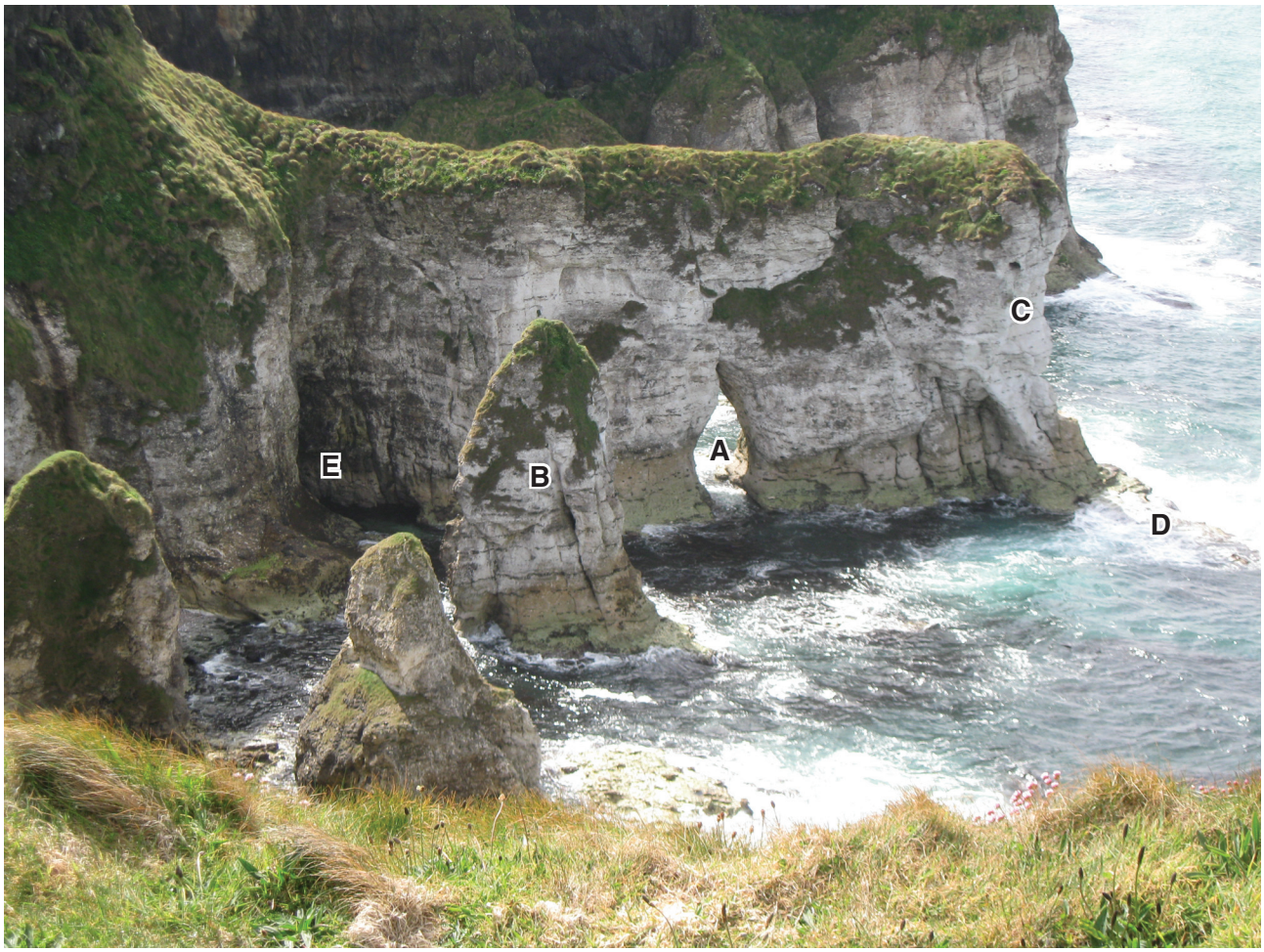

Photograph A for Question 3

© UCLES 2014

Fig. 9 for Question 7

Location of Pretoria and Cape Town

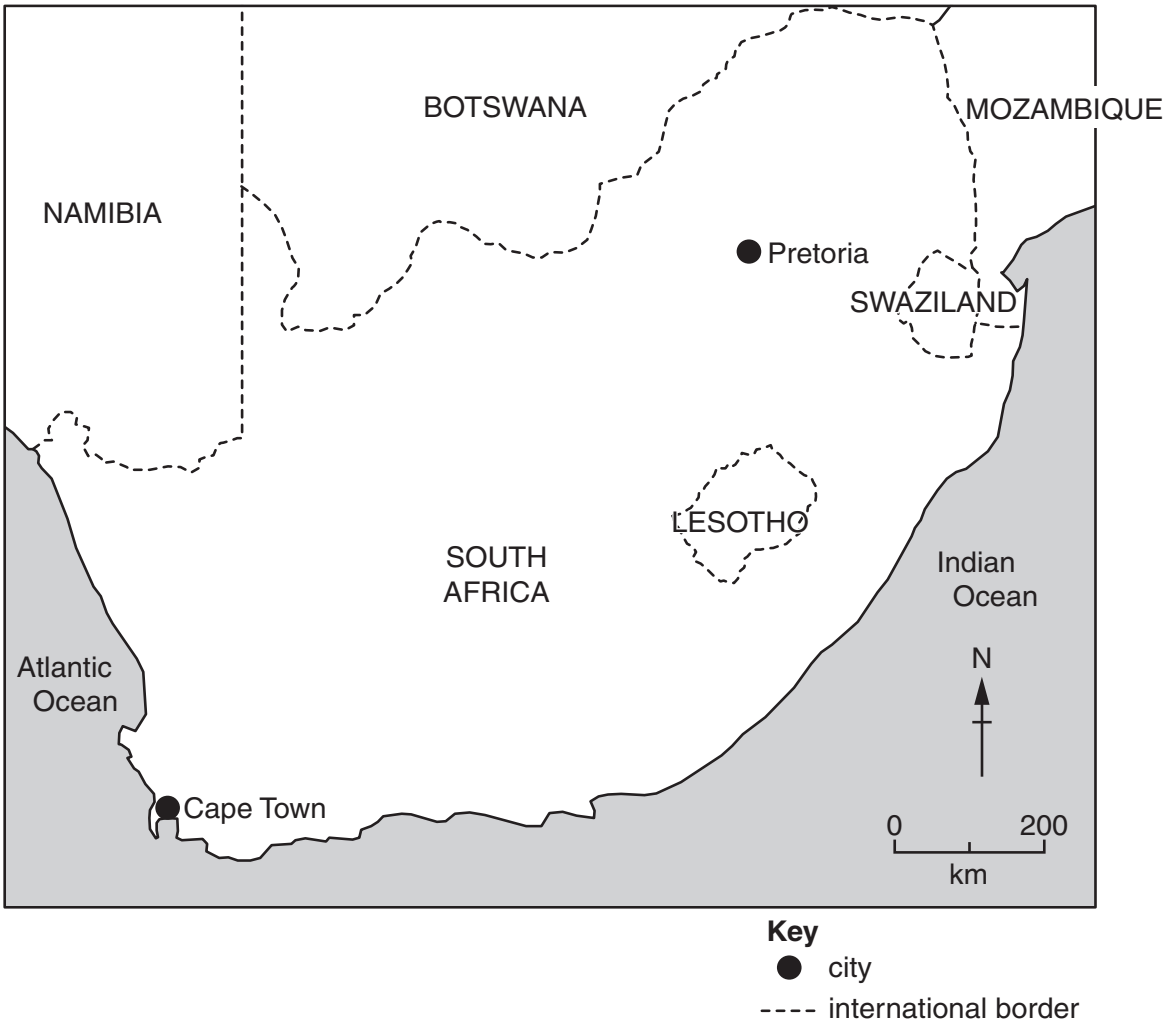

Photograph B for Question 7

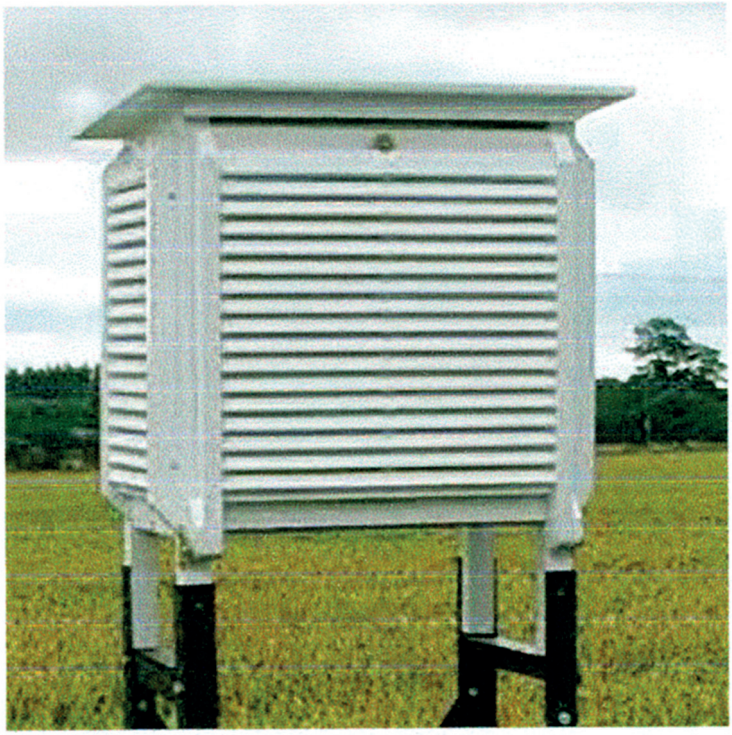

© UCLES 2014

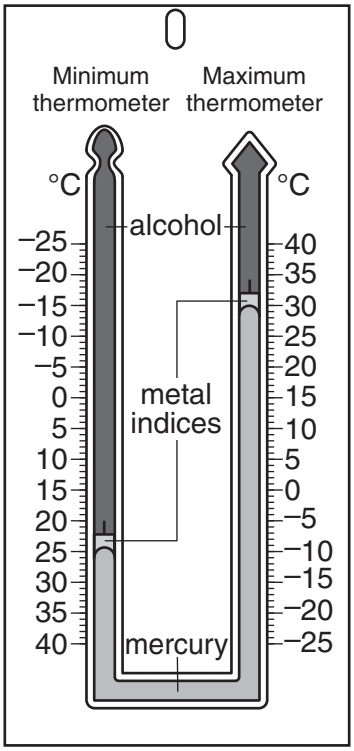

Fig. 10 for Question 7

Maximum-Minimum thermometer

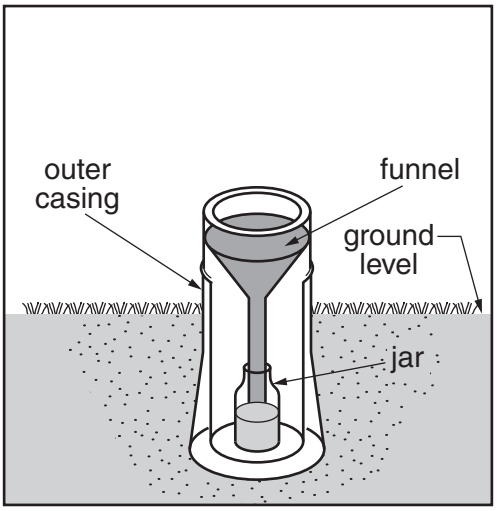

Fig. 11 for Question 7

Rain gauge

Table 2 for Question 7

Daily temperatures in July for Pretoria and Cape Town

Pretoria			Cape Town		
Date in July	Maximum temp °C	Minimum temp °C	Date in July	Maximum temp °C	Minimum temp °C
1	15.5	0.8	1	15.9	3.7
2	15.6	3.2	2	15.8	5.2
3	15.2	5.2	3	18.8	4.1
4	16.1	2.1	4	16.9	8.8
5	16.7	3.6	5	15.8	9.0
6	17.6	2.3	6	16.1	6.0
7	18.8	7.3	7	16.7	6.1
8	11.7	1.6	8	16.4	8.0
9	14.8	–2.8	9	16.0	11.7
10	15.9	0.8	10	16.1	7.6
11	17.4	0.7	11	16.7	6.0
12	18.0	5.1	12	17.6	6.3
13	18.7	7.8	13	17.2	6.2
14	11.6	2.1	14	13.5	12.2
15	10.0	–1.4	15	14.4	5.4
16	13.0	–4.7	16	13.5	5.3
17	11.5	1.8	17	15.8	2.8
18	8.9	1.5	18	18.3	2.1
19	13.5	–1.9	19	19.0	4.6
20	16.2	2.5	20	22.2	3.6
21	20.3	2.5	21	24.6	5.4
22	22.0	6.7	22	19.0	9.3
23	16.5	3.3	23	15.4	10.3
24	19.7	–2.0	24	15.7	11.6
25	22.1	7.8	25	16.4	11.5
26	23.2	6.2	26	15.8	10.1
27	24.0	11.0	27	15.4	11.6
28	22.2	8.2	28	15.7	9.3
29	17.5	0.5	29	16.2	10.8
30	19.0	**4.0**	30	13.1	7.4
31	19.5	**7.5**	31	19.5	8.5

© UCLES 2014

Table 3 for Question 7

Temperature and rainfall data in July for Cape Town

Date in July	Maximum temperature (°C)	Rainfall (mm)
1	15.9	0
2	15.8	0
3	18.8	0
4	16.9	0
5	15.8	1
6	16.1	0
7	16.7	3
8	16.4	13
9	16.0	1
10	16.1	2
11	16.7	0
12	17.6	0
13	17.2	2
14	13.5	12
15	14.4	7
16	13.5	1
17	15.8	0
18	18.3	0
19	19.0	0
20	22.2	0
21	24.6	0
22	19.0	3
23	15.4	20
24	15.7	3
25	16.4	1
26	15.8	9
27	15.4	2
28	15.7	**15**
29	16.2	**4**
30	13.1	2
31	19.5	0

© UCLES 2014

Table 4 for Question 8

Average number of storeys at selected points

		Distance away from centre of CBD			
Transect	CBD	1 km	2 km	3 km	4 km
North	7.5	**2.7**	1.5	1.2	1.0
East	10.3	1.7	5.9	1.5	0
South	6.3	2.5	1.5	1.2	1.8
West	8.2	2.3	**2.0**	1.3	1.0

Table 5 for Question 8

Land use percentages for the CBD and four transects

Land use		Transect			
	CBD	North	East	South	West
Residential	2	72	33	49	85
Commercial	63	7	34	24	5
Offices	25	9	9	7	0
Services	10	0	24	2	0
Industry	0	12	0	18	10

Permission to reproduce items where third-party owned material protected by copyright is included has been sought and cleared where possible. Every reasonable effort has been made by the publisher (UCLES) to trace copyright holders, but if any items requiring clearance have unwittingly been included, the publisher will be pleased to make amends at the earliest possible opportunity.

Cambridge International Examinations is part of the Cambridge Assessment Group. Cambridge Assessment is the brand name of University of Cambridge Local Examinations Syndicate (UCLES), which is itself a department of the University of Cambridge.

© UCLES 2014