Cambridge Assessment International Education

# Cambridge O Level

**GEOGRAPHY** **2217/32**

Paper 3 Geographical Investigations **October/November 2023**

INSERT **1 hour 30 minutes**

*6529855372–I*

**INFORMATION**

- This insert contains additional resources referred to in the questions.
- You may annotate this insert and use the blank spaces for planning. **Do not write your answers** on the insert.

This document has **12** pages. Any blank pages are indicated.

DC (SL) 338914/3 **R**
© UCLES 2023

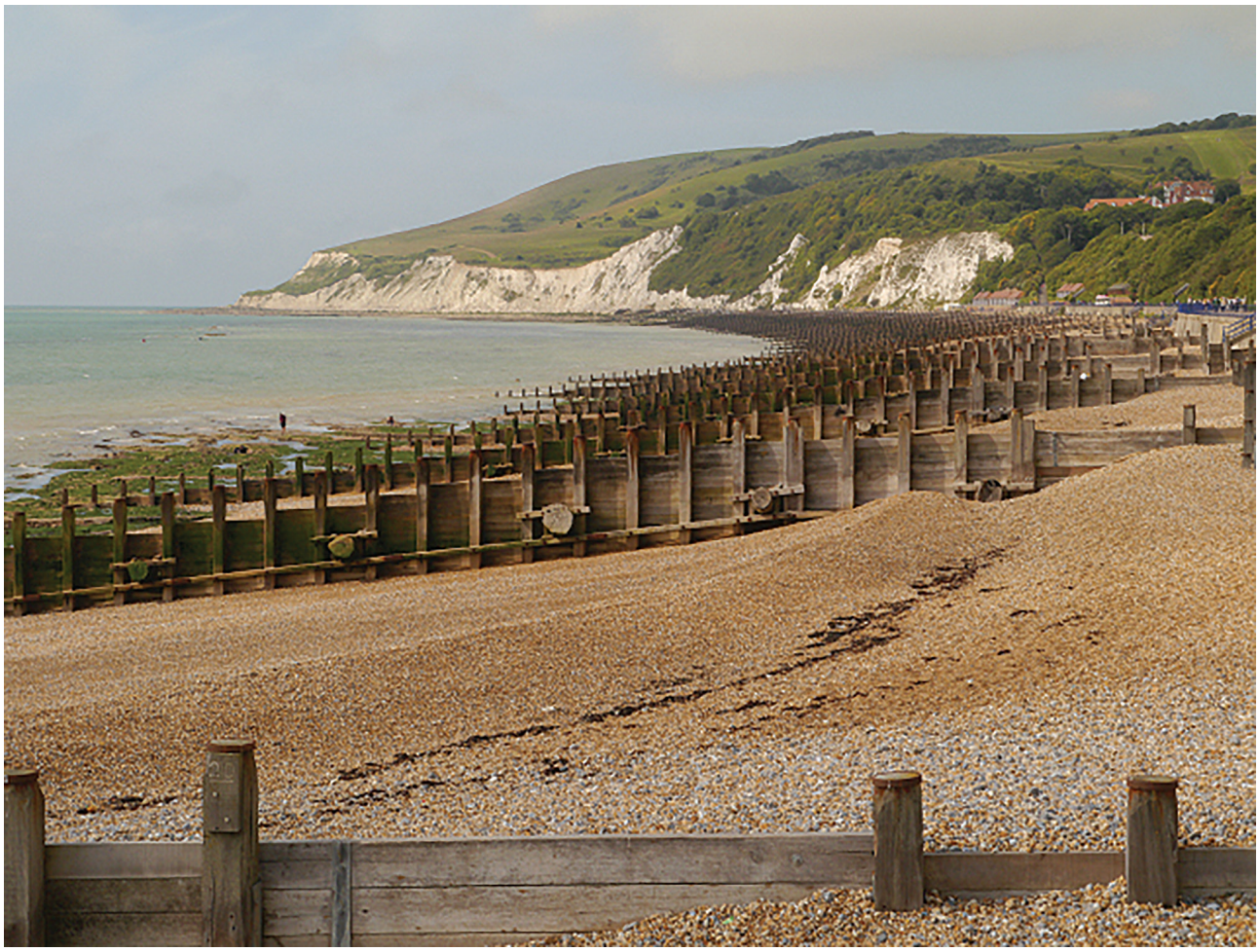

**Fig. 1.1 for Question 1**

**Beach where students did fieldwork**

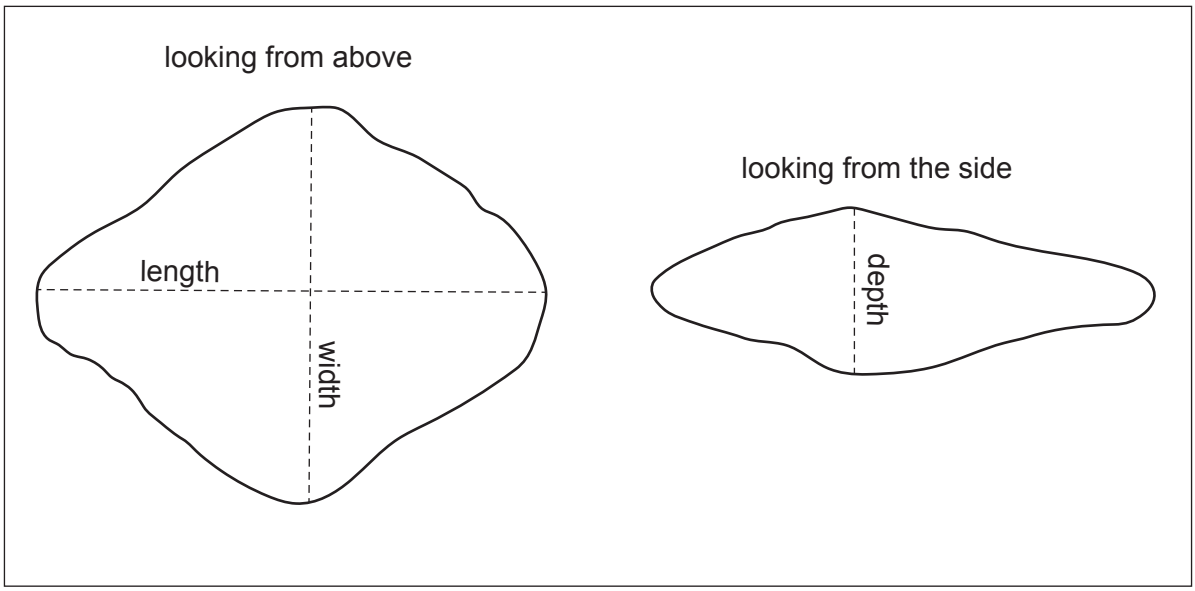

**Fig. 1.2 for Question 1**

**Example of measurements made by the students**

**Table 1.1 for Question 1**

**Average size of beach material at the ten sites**

north groyne

| distance from north groyne (m) | average size of beach material (mm) |
|---|---|
| | |
| 10 | 94 |
| **20** | **91** |
| 30 | 70 |
| 40 | 56 |
| 50 | 60 |
| 60 | 53 |
| 70 | 63 |
| 80 | 48 |
| 90 | 53 |
| 100 | 36 |
| | |

south groyne

**Table 1.2 for Question 1**

**Average size of beach material samples at site 3 which is 50 m from the sea**

| beach material sample number | average size (mm) |
|---|---|
| 1 | 103 |
| 2 | 127 |
| 3 | 125 |
| 4 | 86 |
| 5 | 123 |
| 6 | 81 |
| 7 | 32 |
| 8 | 90 |
| 9 | 125 |
| 10 | 170 |
| 11 | 81 |
| 12 | 24 |
| 13 | 19 |
| 14 | 176 |
| 15 | 147 |
| 16 | 96 |
| 17 | 71 |
| 18 | 120 |
| 19 | 52 |
| 20 | 97 |

© UCLES 2023

**Fig. 1.7 for Question 1**

**Fieldwork equipment used to measure the beach profile**

ranging poles

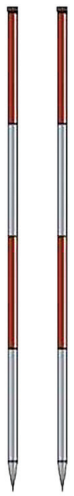

clinometer

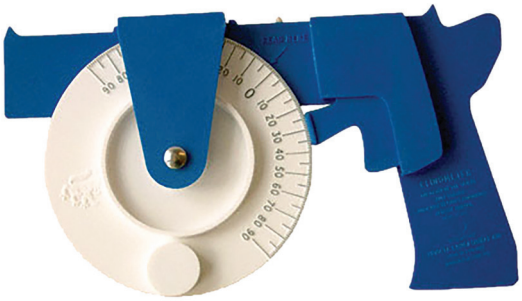

tape measure

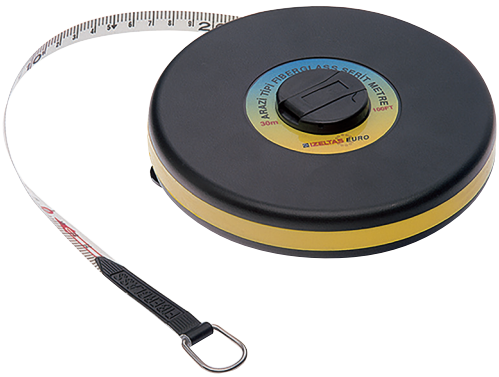

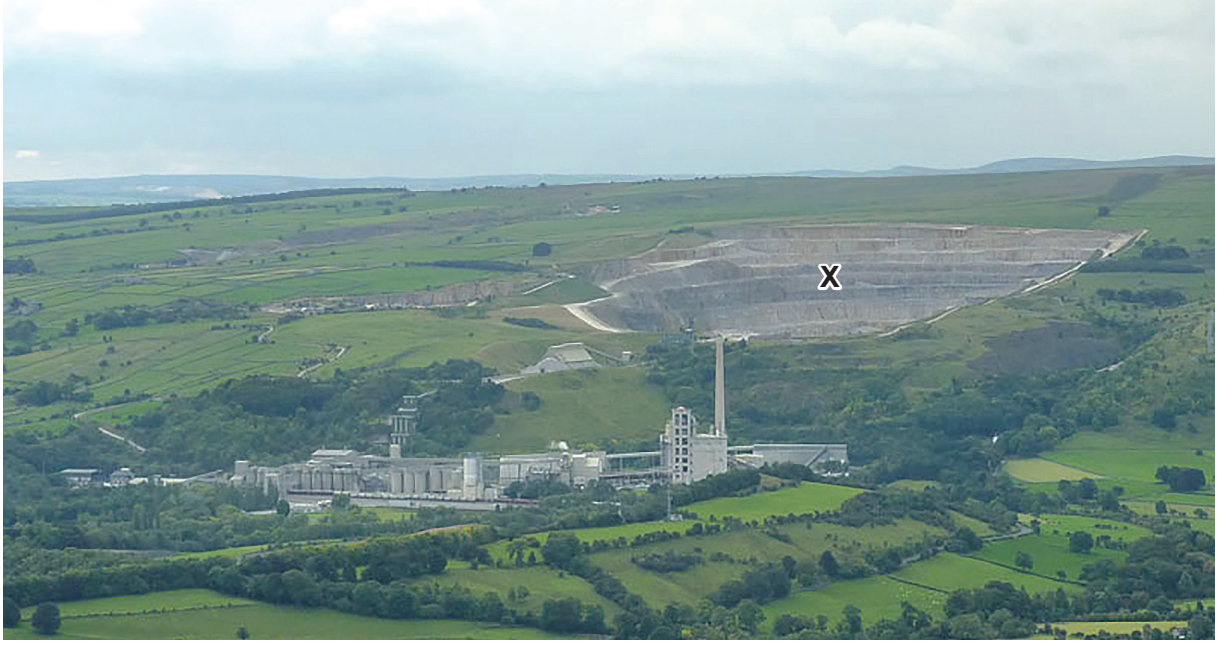

**Fig. 2.1 for Question 2**

**Quarry in the Peak District**

**Table 2.1 for Question 2**

**Employment in the Peak District**

| industry | people employed (%) |
|---|---|
| tourism | 24 |
| manufacturing | 19 |
| quarrying | 12 |
| agriculture | **12** |
| others (includes transport, services and offices) | **33** |

**Table 2.2 for Question 2**

**Impacts of the quarry on the local area**

| benefits of the quarry | number of answers | problems caused by the quarry | number of answers |
|---|---|---|---|
| It provides employment for local people. | 41 | Lorries going to and from the quarry are noisy. | 45 |
| Workers spend money in local shops. | 30 | Lorries are too big for local roads and damage the pavement. | 38 |
| The quarry owner supports the local community. | 17 | Dust from quarrying covers houses and cars. | **36** |
| Disused areas of the quarry are landscaped for leisure facilities. | 11 | The noise from blasting can be heard. | **20** |
| | | It spoils the view of the natural landscape. | **17** |
| total | 99 | total | 156 |

**Table 2.3 for Question 2**

**Overall opinion of residents**

| the quarry is | percentage (%) of answers | the quarry is | percentage (%) of answers |
|---|---|---|---|
| good for the local area | 37 | bad for the local area | 63 |

**Table 2.4 for Question 2**

**Effect of the quarry on different businesses**

| type of business | how much the business was affected (% of answers) | | |
|---|---|---|---|
| | **greatly** | **a little** | **not at all** |
| farming | 66 | 18 | 16 |
| hotels and restaurants | 73 | 15 | 12 |
| shops | 33 | 39 | 28 |
| transport | 51 | **30** | **19** |

**Fig. 2.6 for Question 2**

**Developments in a disused quarry**

Walking trail

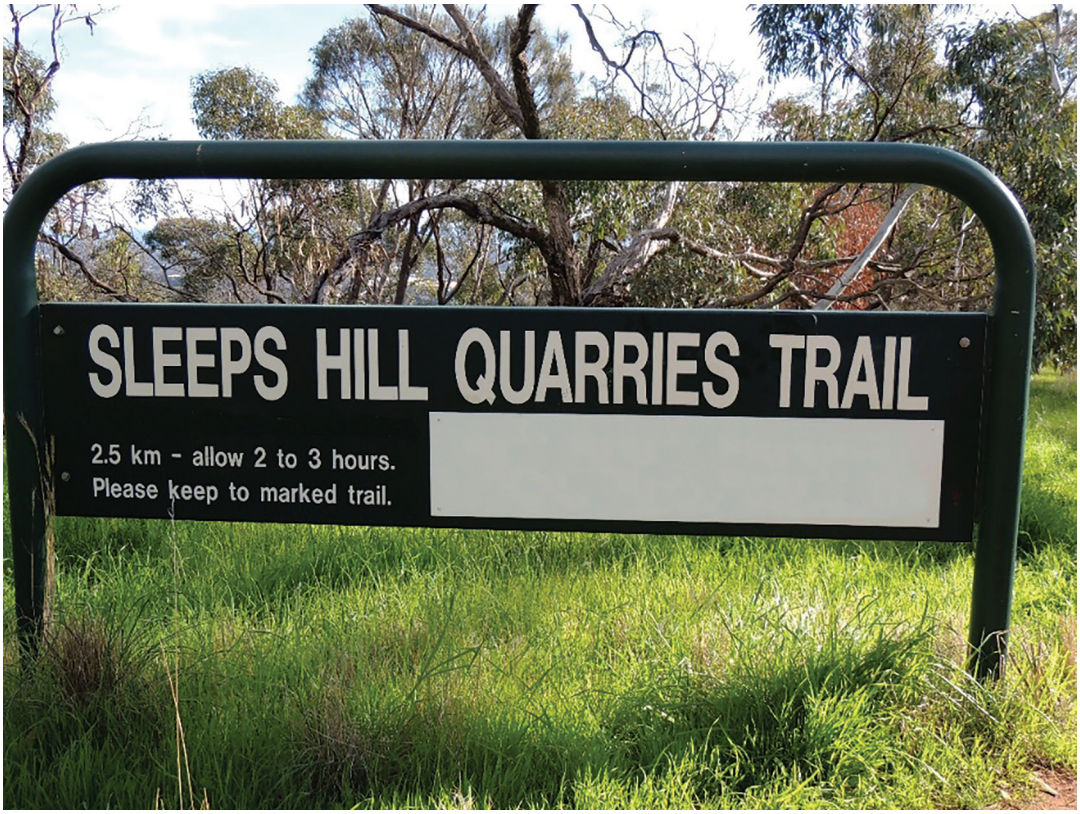


Caravan site

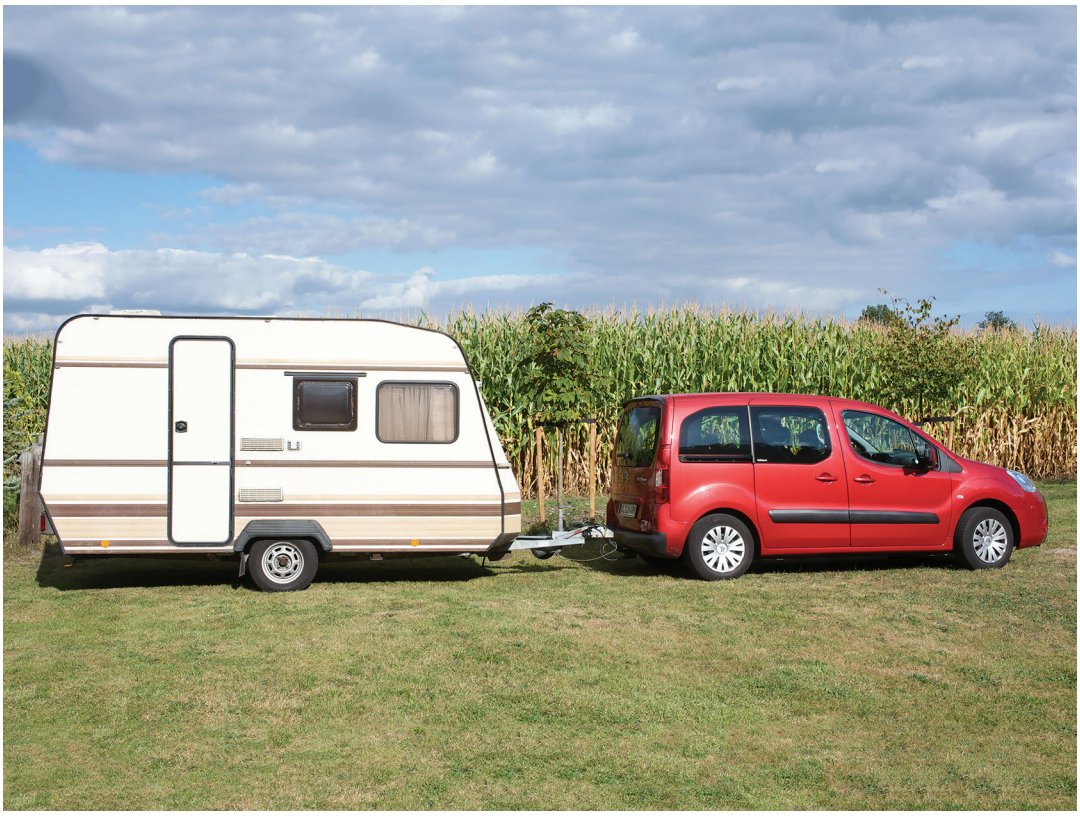

© UCLES 2023

Mountain biking

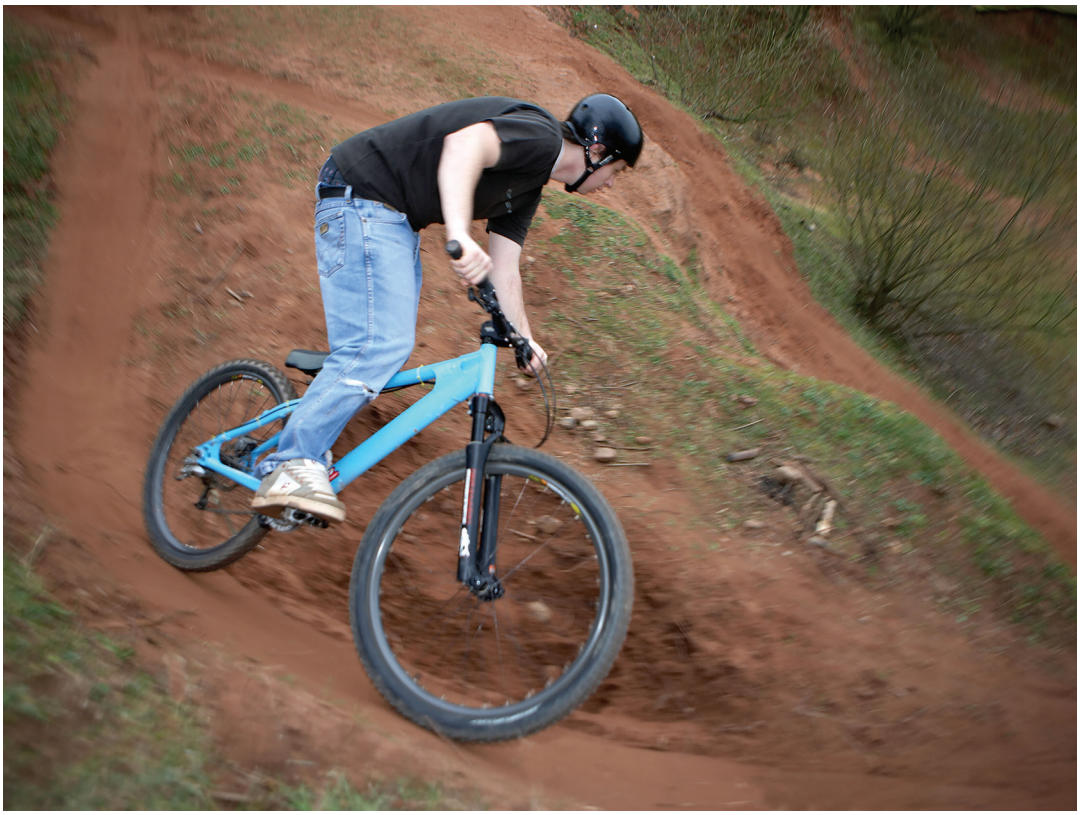

Fishing lake

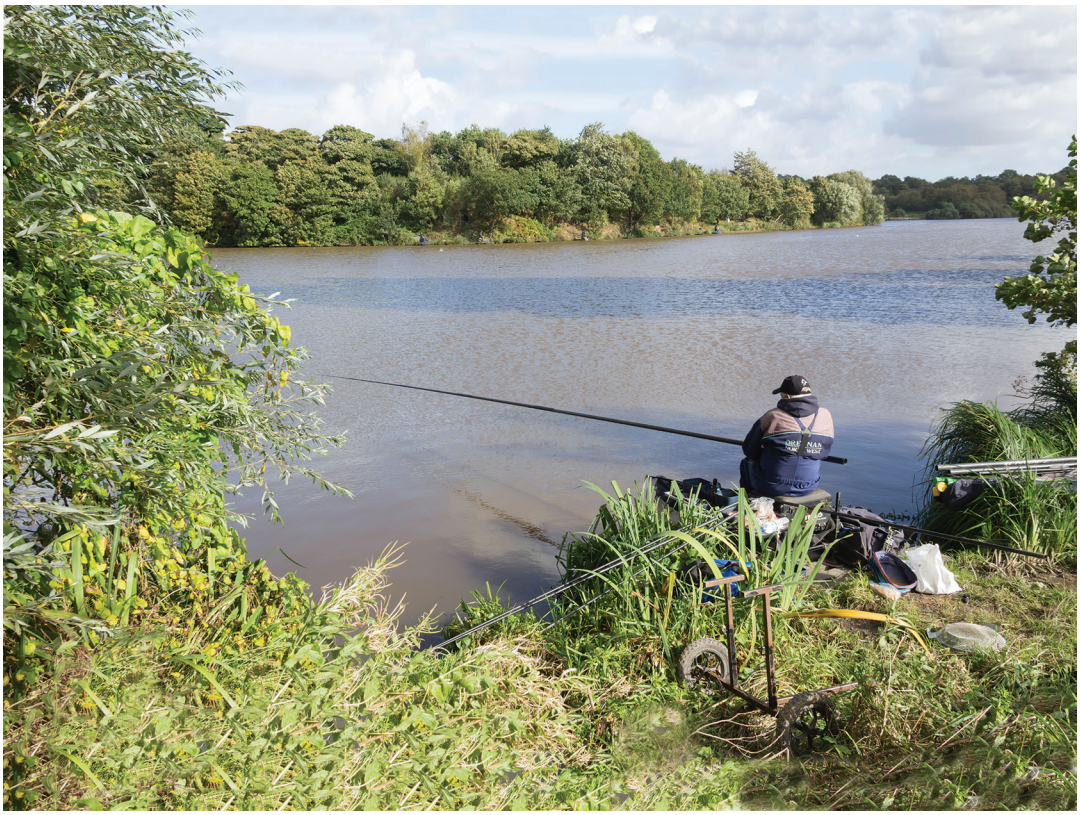

**BLANK PAGE**

**BLANK PAGE**

**BLANK PAGE**

The boundaries and names shown, the designations used and the presentation of material on any maps contained in this question paper/insert do not imply official endorsement or acceptance by Cambridge Assessment International Education concerning the legal status of any country, territory, or area or any of its authorities, or of the delimitation of its frontiers or boundaries.

Permission to reproduce items where third-party owned material protected by copyright is included has been sought and cleared where possible. Every reasonable effort has been made by the publisher (UCLES) to trace copyright holders, but if any items requiring clearance have unwittingly been included, the publisher will be pleased to make amends at the earliest possible opportunity.

To avoid the issue of disclosure of answer-related information to candidates, all copyright acknowledgements are reproduced online in the Cambridge Assessment International Education Copyright Acknowledgements Booklet. This is produced for each series of examinations and is freely available to download at www.cambridgeinternational.org after the live examination series.

Cambridge Assessment International Education is part of Cambridge Assessment. Cambridge Assessment is the brand name of the University of Cambridge Local Examinations Syndicate (UCLES), which is a department of the University of Cambridge.

© UCLES 2023