Cambridge Assessment International Education

Cambridge O Level

GEOGRAPHY **2217/32**

Paper 3 Geographical Investigations **October/November 2024**

INSERT **1 hour 30 minutes**

8585709962–I

INFORMATION

- This insert contains additional resources referred to in the questions.
- You may annotate this insert and use the blank spaces for planning. **Do not write your answers** on the insert.

This document has **12** pages. Any blank pages are indicated.

DC (EV) 349249
© UCLES 2024

Table 1.1 for Question 1

Results of traffic count

fieldwork site number	distance from CBD (km)	number of vehicles counted in 10 mins
1	0.5	409
2	1.5	425
3	2	376
4	**3.5**	**310**
5	4.5	616
6	5	200
7	6	243
8	6.5	74
9	7.5	18

© UCLES 2024

Fig. 1.2 for Question 1

Air Quality Index

Air Quality Index value	level of health concern	colour	advice
0 to 50	good	green	None
51 to 100	moderate	yellow	Very sensitive people should reduce prolonged outdoor exercise.
101 to 150	unhealthy for sensitive groups	orange	Children, active adults and people with respiratory diseases such as asthma should reduce prolonged outdoor exercise.
151 to 200	unhealthy	red	Children, active adults and people with respiratory diseases such as asthma should avoid prolonged outdoor exercise. Everyone else should reduce prolonged outdoor exercise.
201 to 300	very unhealthy	purple	Children, active adults and people with respiratory diseases such as asthma should avoid physical activity outdoors. Everyone else should avoid prolonged outdoor exercise.
301 to 500	hazardous	maroon	Everyone should avoid physical activity outdoors.

© UCLES 2024

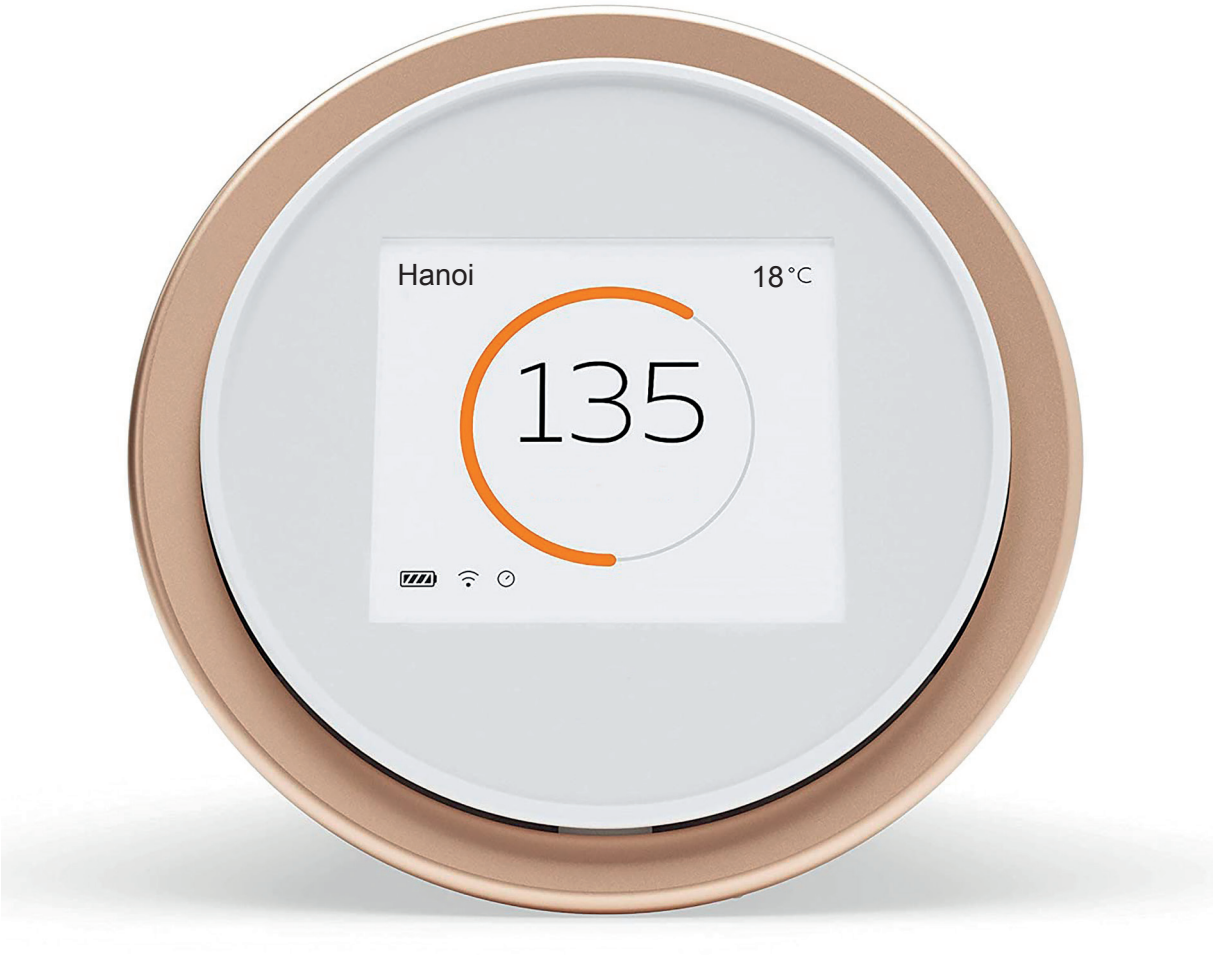

Fig. 1.3 for Question 1

Equipment used to measure the Air Quality Index

Table 1.2 for Question 1

Amount of traffic and Air Quality Index

fieldwork site number	number of vehicles counted in 10 minutes	Air Quality Index value
1	409	135
2	425	152
3	376	132
4	310	120
5	616	195
6	**200**	**105**
7	**243**	**120**
8	74	86
9	18	57

Fig. 1.5 for Question 1

Student's bipolar survey sheet

fieldwork site number _____ **date** _____ **time** _____

	score					
negative description	**–2**	**–1**	**0**	**+1**	**+2**	**positive description**
dirty with lots of litter						clean with no litter
poor-quality housing						high-quality housing
unattractive and derelict						attractive and well looked after
poor-quality roads and pavement						good-quality roads and pavement
many pedestrians						few pedestrians
little open or green space						plenty of open or green space
much noise from traffic						little noise from traffic
	total score =					

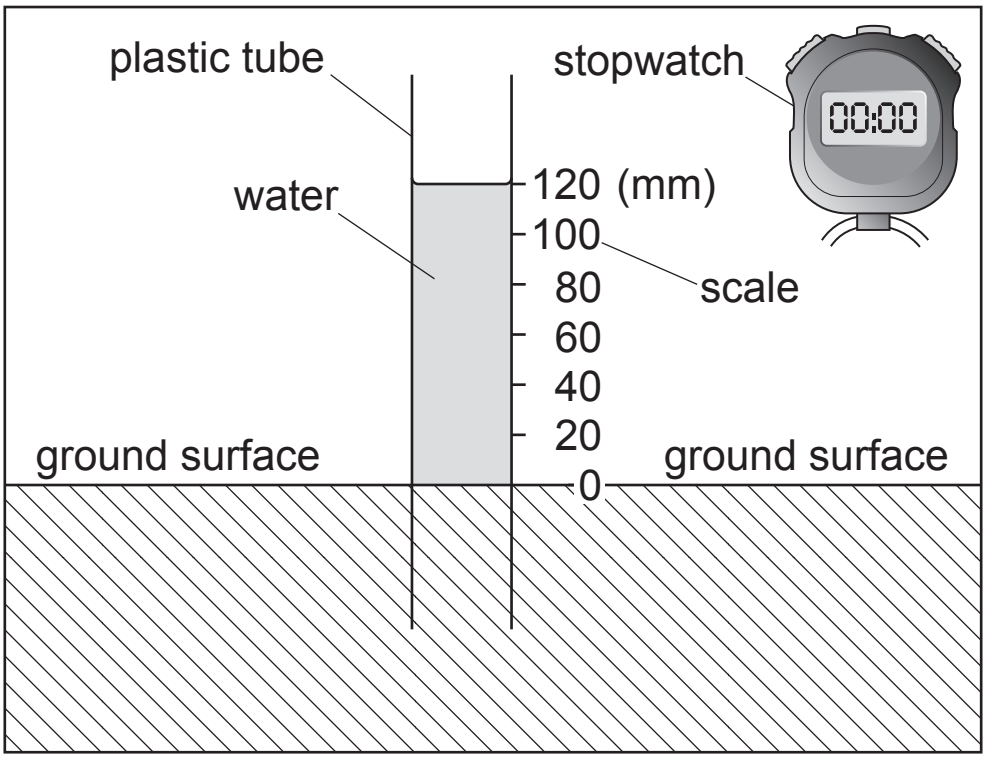

Fig. 2.1 for Question 2

Measuring infiltration

Table 2.1 for Question 2

Results of students' measurements of water level

time (mins)	water level in tube (mm)	
	site 1	**site 4**
0	120	120
1	120	115
2	119	111
3	118	111
4	118	91
5	116	75
6	115	51
7	113	28
8	110	**13**
9	108	**9**
10	105	**6**

Fig. 2.3 for Question 2

How to measure soil moisture content

Method 1

1. Take a sample of soil from each site.
2. Put each soil sample into separate plastic bags, and label the bag with the site number.
3. Take the soil samples back to school.
4. Empty each soil sample into a small dish, and weigh it to find out the weight of each sample.
5. Put the soil samples into an oven, and heat them at 250 °C for 30 minutes.
6. Take the soil samples from the oven, and weigh them again.
7. Calculate the soil moisture percentage by using the formula:

$$\frac{\text{original weight when wet} - \text{weight after being heated and dried}}{\text{original weight when wet}} \times 100$$

Method 2

1.

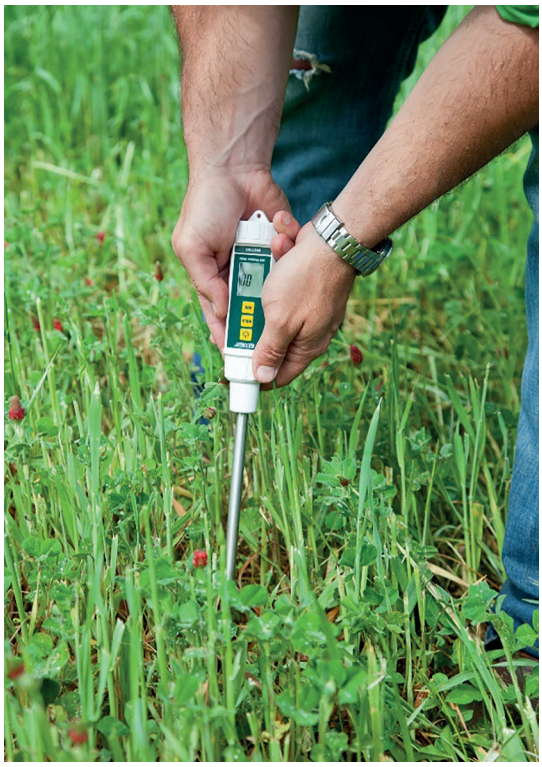

Switch on the digital soil moisture meter.
2. Put the sensor probe into the soil to a depth of about 10 cm.
3. Read the percentage display on the meter.

Table 2.2 for Question 2

Infiltration rate and soil moisture content

site	infiltration rate (mm per min)	soil moisture content (%)
1	1.5	37.3
2	1.6	34.8
3	**5.1**	**31.5**
4	11.4	27.7
5	13.3	24.9
6	17.1	22.4

Table 2.3 for Question 2

Gradient and infiltration results

site	slope gradient (°)	infiltration rate (mm per min)
1	9	1.5
2	4	1.6
3	**3**	**5.1**
4	6	11.4
5	2	13.3
6	7	17.1

Fig. 2.6 for Question 2

Vegetation at each fieldwork site

	site 1	site 2	site 3	site 4	site 5	site 6
infiltration rate (mm per min)	1.5	1.6	5.1	11.4	13.3	17.1
types of vegetation	scrub grass bare soil	patchy grass bare soil	grass	grass isolated bushes	dense grass isolated trees	dense grass bushes

© UCLES 2024

BLANK PAGE

BLANK PAGE

BLANK PAGE

The boundaries and names shown, the designations used and the presentation of material on any maps contained in this question paper/insert do not imply official endorsement or acceptance by Cambridge Assessment International Education concerning the legal status of any country, territory, or area or any of its authorities, or of the delimitation of its frontiers or boundaries.

Permission to reproduce items where third-party owned material protected by copyright is included has been sought and cleared where possible. Every reasonable effort has been made by the publisher (UCLES) to trace copyright holders, but if any items requiring clearance have unwittingly been included, the publisher will be pleased to make amends at the earliest possible opportunity.

To avoid the issue of disclosure of answer-related information to candidates, all copyright acknowledgements are reproduced online in the Cambridge Assessment International Education Copyright Acknowledgements Booklet. This is produced for each series of examinations and is freely available to download at www.cambridgeinternational.org after the live examination series.

Cambridge Assessment International Education is part of Cambridge Assessment. Cambridge Assessment is the brand name of the University of Cambridge Local Examinations Syndicate (UCLES), which is a department of the University of Cambridge.

© UCLES 2024