Symmetry – 2020 O Level Math D

1.

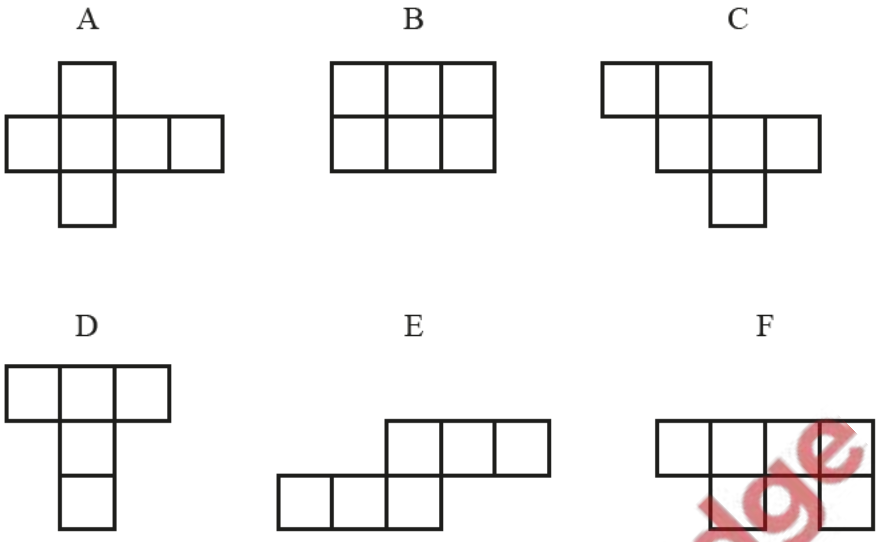

Nov/2020/Paper_11/No.12

Write the letter of each drawing that is the net of a cube.

..... [2]

PapaCambridge

2. June/2020/Paper_11/No.2

H A N G E R

From the word above, write down

(a) all the letters which have line symmetry,

..... [1]

(b) all the letters which have rotational symmetry.

..... [1]

PapaCambridge

3. June/2020/Paper_12/No.2

(a)

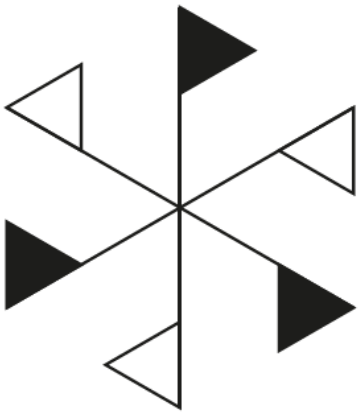

Write down the order of rotational symmetry of this shape.

..... [1]

(b) Samuel describes a special quadrilateral.

It has only one line of symmetry.
Its diagonals cross at right angles.

Write down the name of this special quadrilateral.

..... [1]

PapaCambridge