The four operations – 2020 O Level Math D

1. Nov/2020/Paper_11/No.1

(a) Evaluate $\frac{4}{7} - \frac{1}{3}$.

..... [1]

(b) Evaluate $2 - 1.2 \times 0.3$.

..... [1]

PapaCambridge

2. Nov/2020/Paper_12/No.1

(a) Evaluate $\frac{4}{5}-\frac{2}{3}$.

..... [1]

(b) Evaluate 2.7×0.2 .

..... [1]

PapaCambridge

3. Nov/2020/Paper_12/No.2

Find the fraction which lies exactly halfway between $\frac{3}{5}$ and $\frac{5}{7}$.
Give your answer in its simplest form.

..... [2]

PapaCambridge

4. June/2020/Paper_12/No.1

(a) Work out 0.05×0.3.

..... [1]

(b) Work out $2\frac{2}{3} - \frac{1}{5}$.

..... [2]

PapaCambridge