Symmetry – 2021 O Level Math D

1. Nov/2021/Paper_11/No.4

(a)

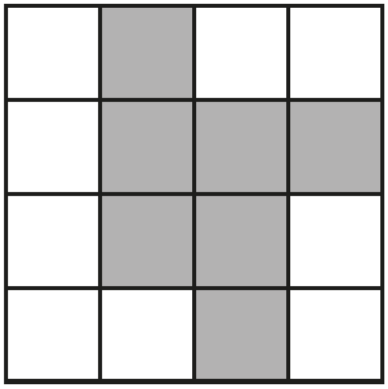

Shade **one** more small square so the diagram has rotational symmetry of order 4.

[1]

(b)

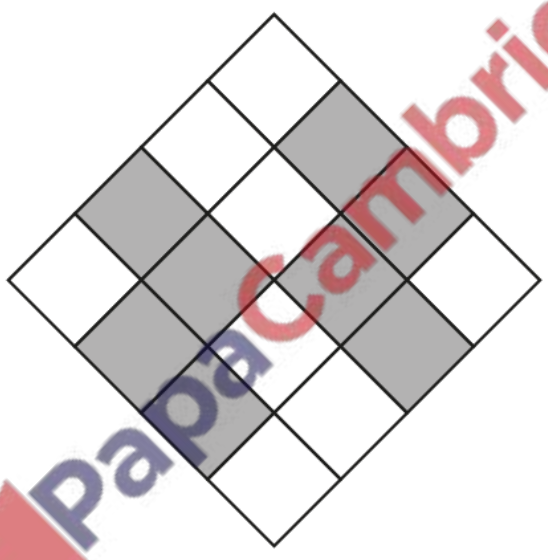

Shade **two** more small squares so the diagram has 2 lines of symmetry.

[1]

PapaCambridge

2. Nov/2021/Paper_12/No.3

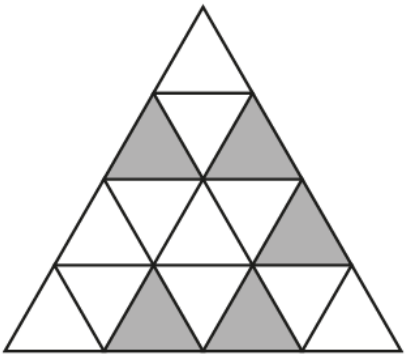

Shade **one** more small triangle so that the shape has rotational symmetry of order 3. [1]

PapaCambridge

3.

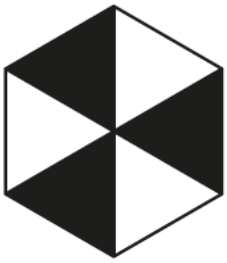

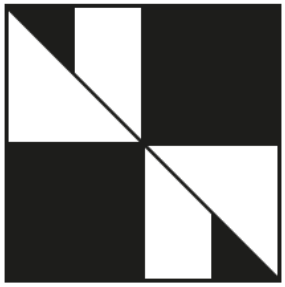

June/2021/Paper_12/No.2

Complete the description of the symmetry for each shape.

..... lines of symmetry

Rotational symmetry of order .....

..... lines of symmetry

Rotational symmetry of order .....

[2]

PapaCambridge