Cambridge O Level

Cambridge Assessment International Education
Cambridge Ordinary Level

PAKISTAN STUDIES **2059/02**

Paper 2 The Environment of Pakistan **May/June 2019**

INSERT

1 hour 30 minutes

2144532292-I

READ THESE INSTRUCTIONS FIRST

This Insert contains Figs. 4.2, 4.3, 4.4, 4.5 and 4.6 for Question 4 and Figs. 5.2 and 5.3 for Question 5.

This document consists of **6** printed pages and **2** blank pages.

DC (KS/SG) 168737/5
© UCLES 2019

Cambridge Assessment International Education

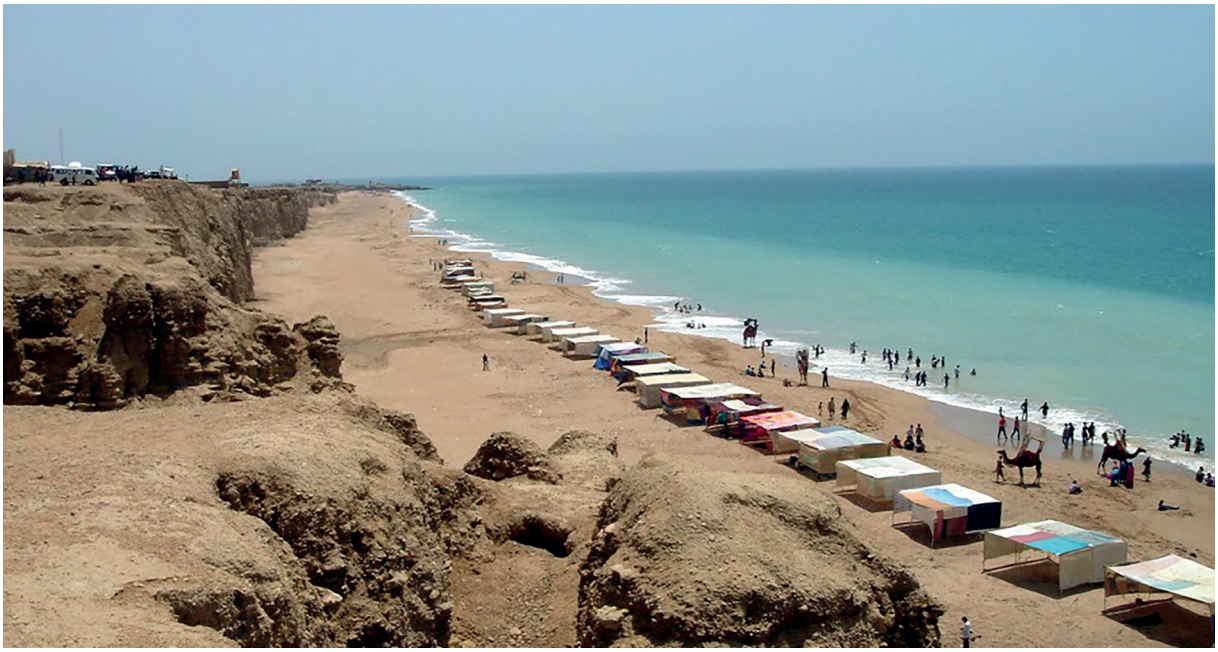

Fig. 4.2 for Question 4

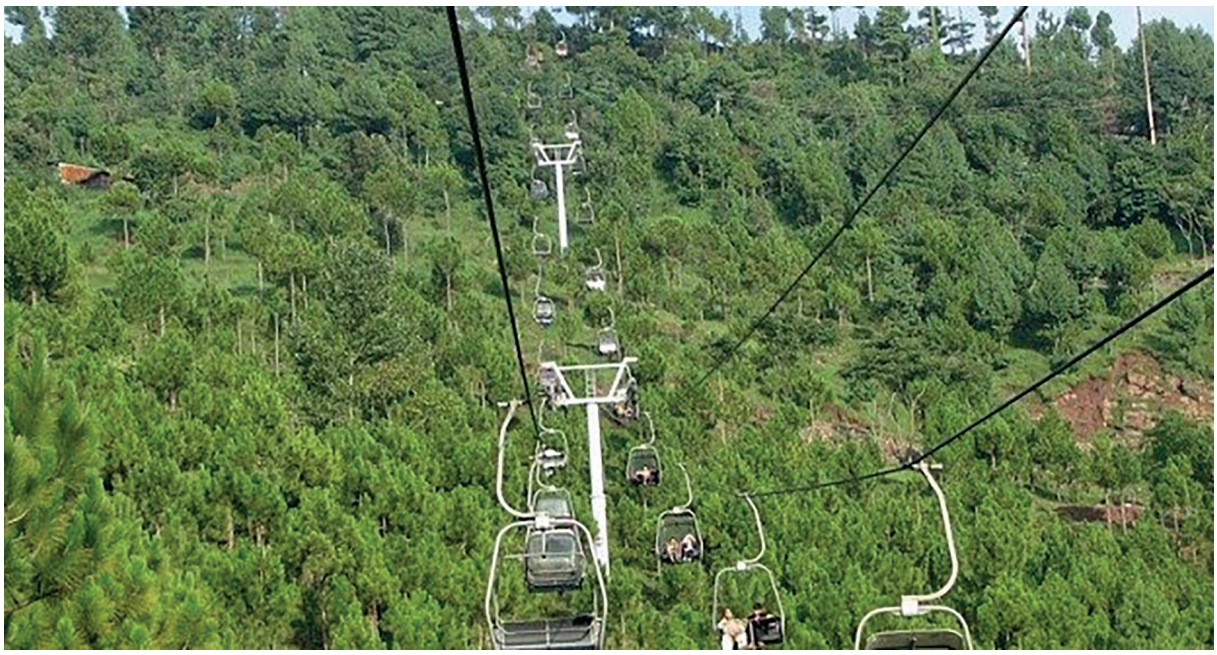

Fig. 4.3 for Question 4

© UCLES 2019

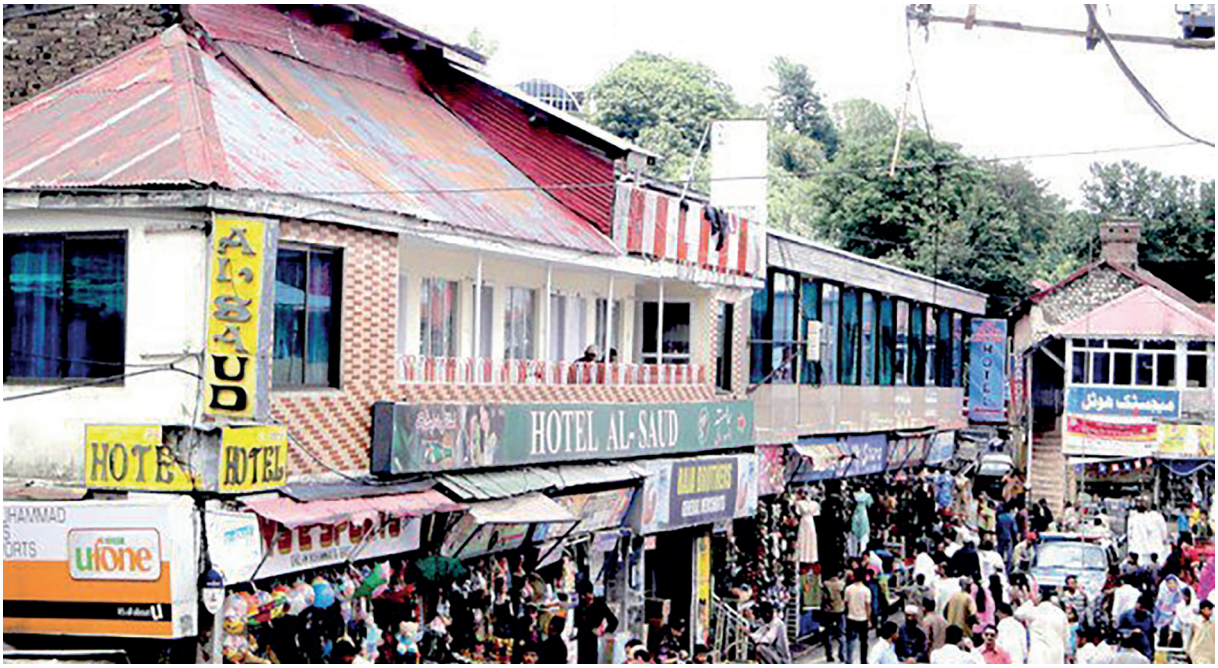

Fig. 4.4 for Question 4

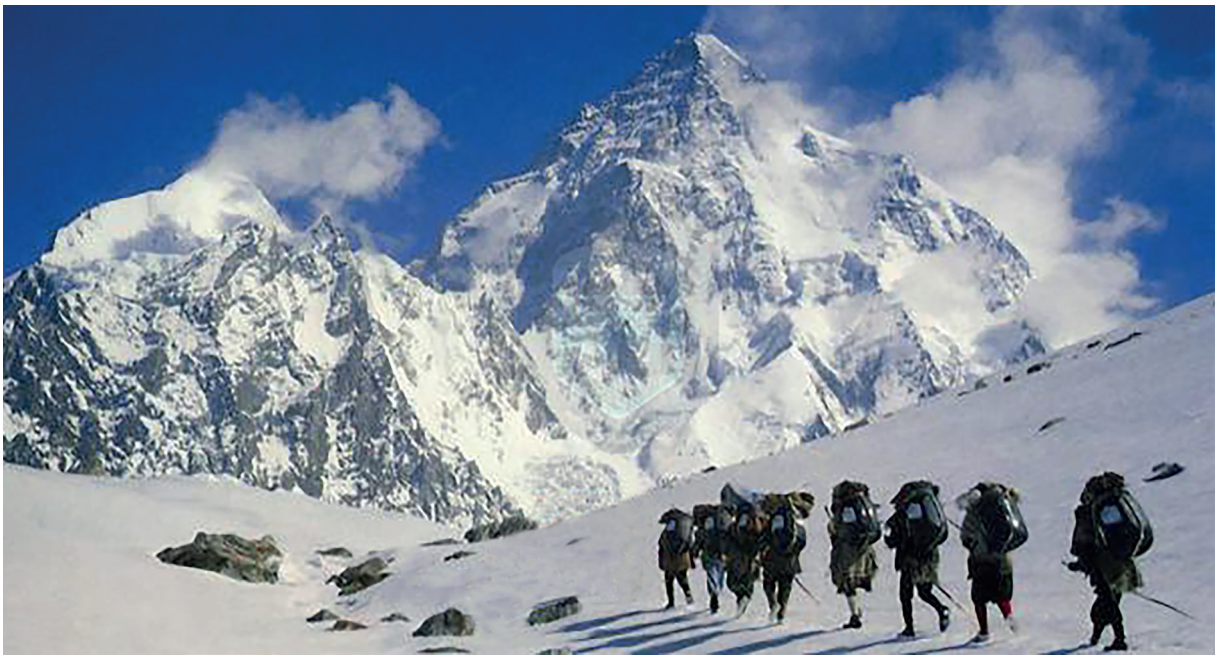

Fig. 4.5 for Question 4

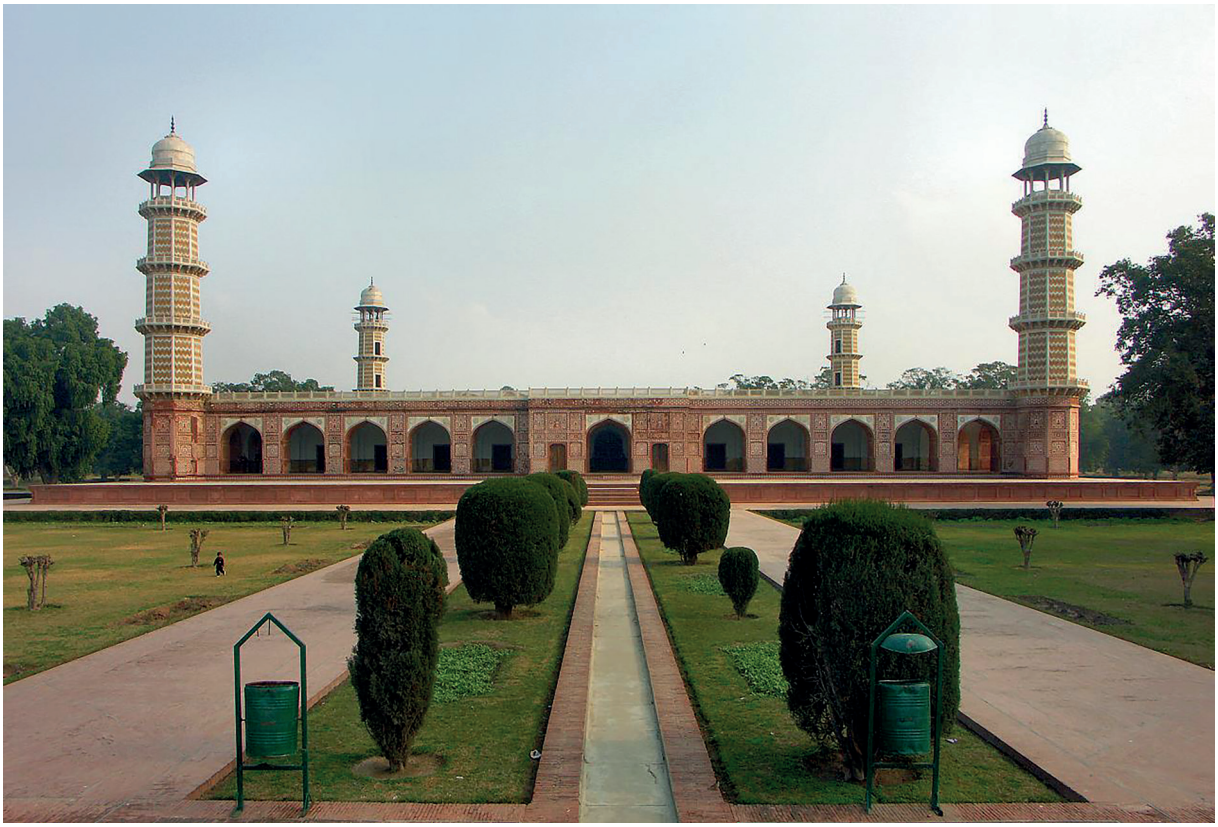

Fig. 4.6 for Question 4

BLANK PAGE

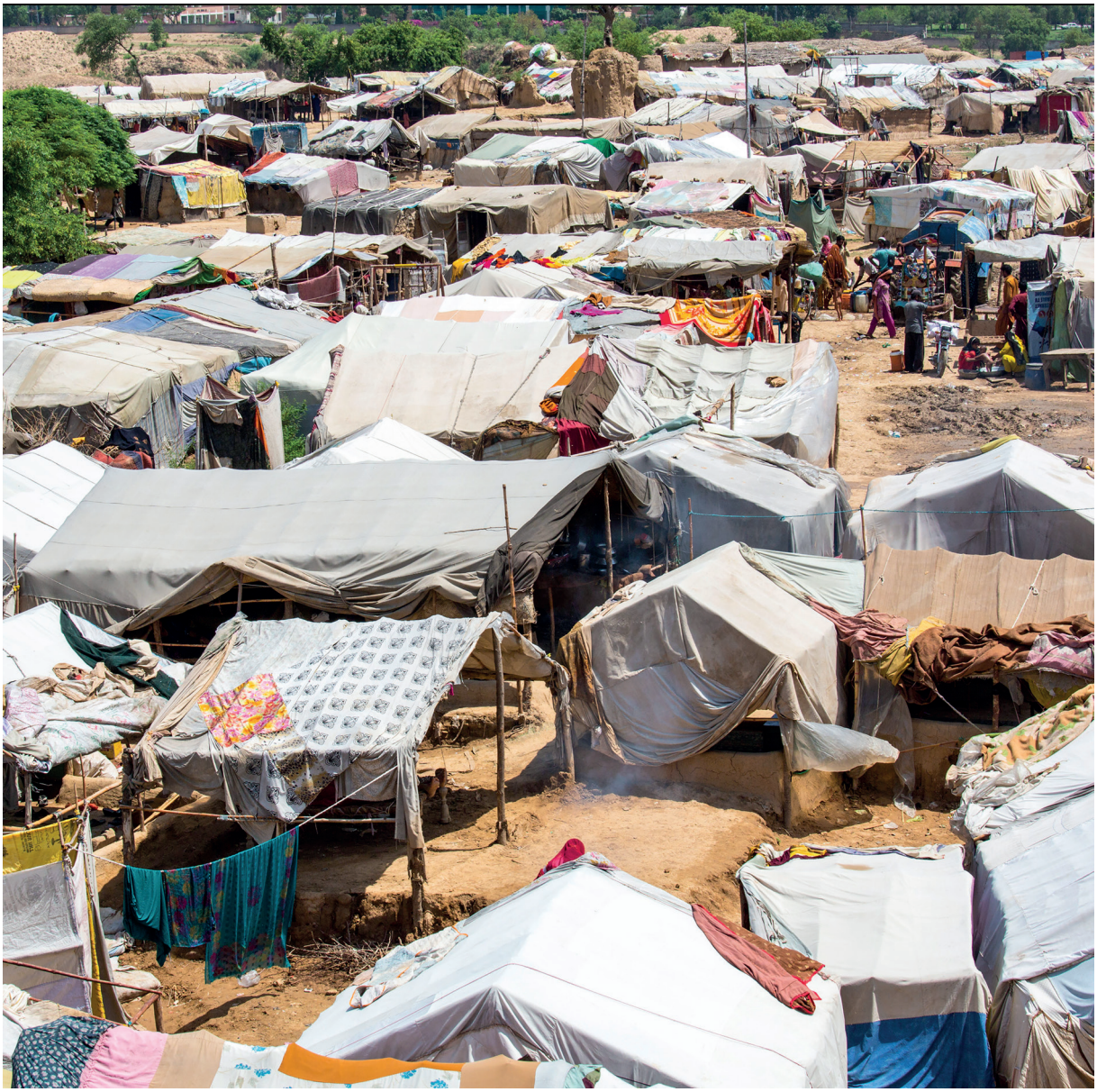

Fig. 5.2 for Question 5

© UCLES 2019

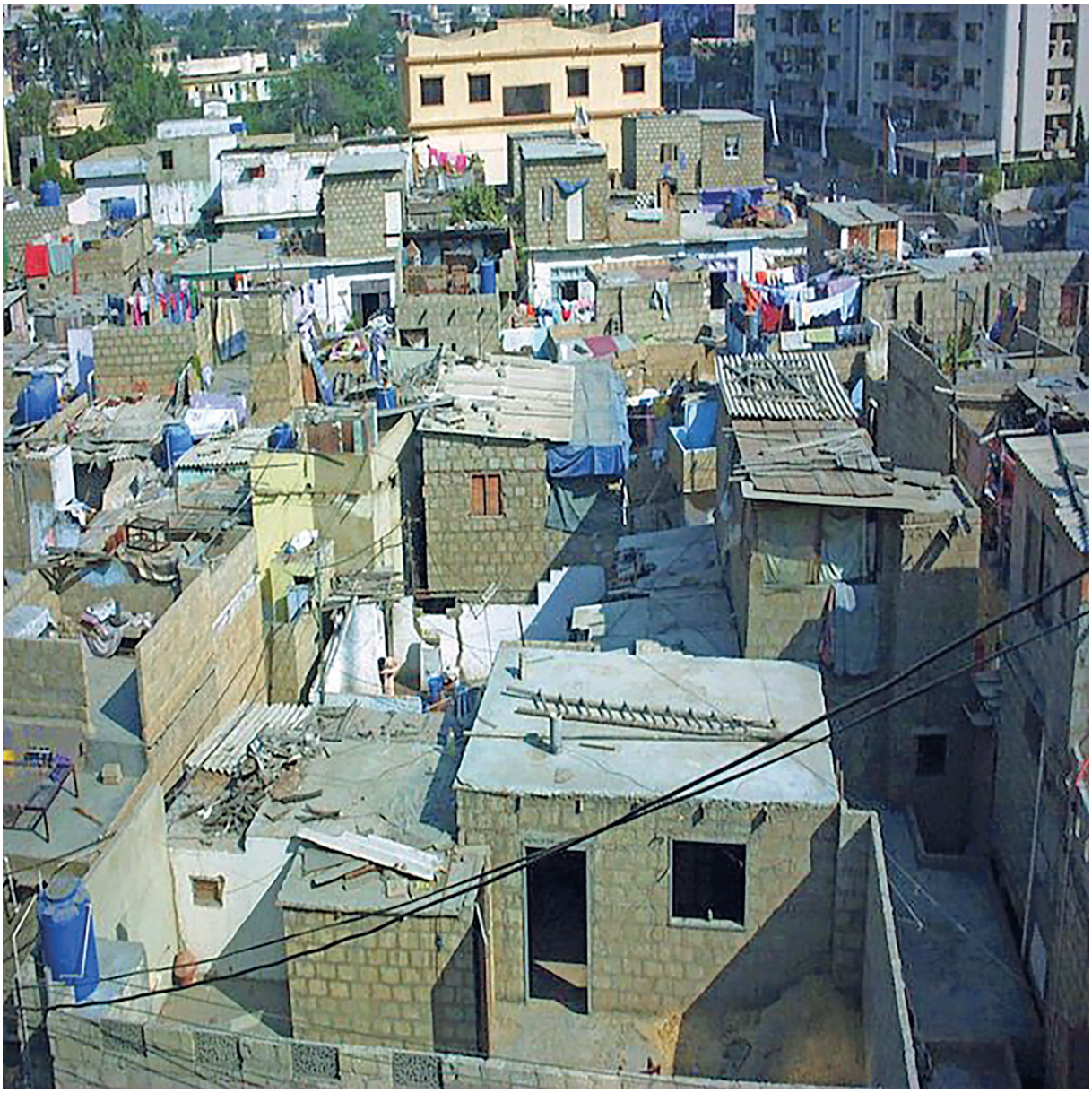

Fig. 5.3 for Question 5

BLANK PAGE

The boundaries and names shown, the designations used and the presentation of material on the maps contained in this question paper/insert do not imply official endorsement or acceptance by Cambridge Assessment International Education concerning the legal status of any country, territory, or area or any of its authorities, or of the delimitation of its frontiers or boundaries.

Permission to reproduce items where third-party owned material protected by copyright is included has been sought and cleared where possible. Every reasonable effort has been made by the publisher (UCLES) to trace copyright holders, but if any items requiring clearance have unwittingly been included, the publisher will be pleased to make amends at the earliest possible opportunity.

To avoid the issue of disclosure of answer-related information to candidates, all copyright acknowledgements are reproduced online in the Cambridge Assessment International Education Copyright Acknowledgements Booklet. This is produced for each series of examinations and is freely available to download at www.cambridgeinternational.org after the live examination series.

Cambridge Assessment International Education is part of the Cambridge Assessment Group. Cambridge Assessment is the brand name of the University of Cambridge Local Examinations Syndicate (UCLES), which itself is a department of the University of Cambridge.

© UCLES 2019