www.PapaCambridge.com

UNIVERSITY OF CAMBRIDGE INTERNATIONAL EXAMINATIONS
General Certificate of Education Ordinary Level

**COMBINED SCIENCE** **5129/01**

Paper 1 Multiple Choice **October/November 2009**

**1 hour**

Additional Materials: Multiple Choice Answer Sheet
Soft clean eraser
Soft pencil (type B or HB is recommended)

**READ THESE INSTRUCTIONS FIRST**

Write in soft pencil.
Do not use staples, paper clips, highlighters, glue or correction fluid.
Write your name, Centre number and candidate number on the Answer Sheet in the spaces provided unless this has been done for you.

There are **forty** questions on this paper. Answer **all** questions. For each question there are four possible answers **A**, **B**, **C** and **D**.
Choose the **one** you consider correct and record your choice in **soft pencil** on the separate Answer Sheet.

**Read the instructions on the Answer Sheet very carefully.**

Each correct answer will score one mark. A mark will not be deducted for a wrong answer.
Any rough working should be done in this booklet.
A copy of the Periodic Table is printed on page 16.

This document consists of **13** printed pages and **3** blank pages.

IB09 11_5129_01/4RP
© UCLES 2009

UNIVERSITY of CAMBRIDGE
International Examinations

www.PapaCambridge.com

**1** What gives the most accurate value for the internal diameter of a test tube?

**A** a measuring tape

**B** a metre rule

**C** a micrometer screw gauge

**D** vernier calipers

**2**

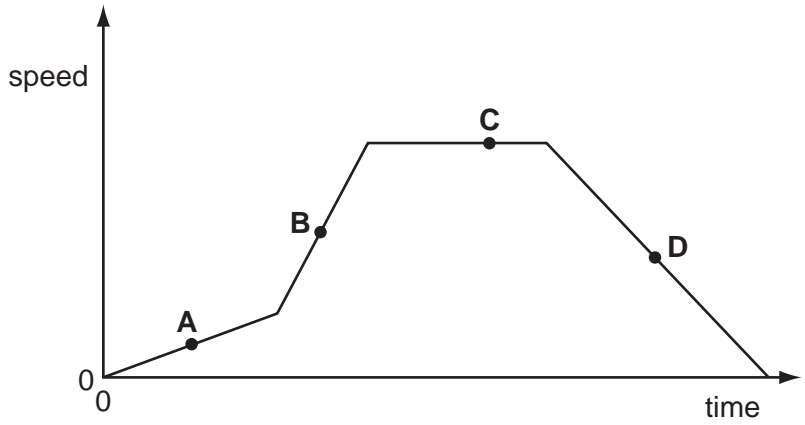

The speed-time graph shows the journey of a train.

At which point does the acceleration have its highest value?

**3** If a nut and bolt are difficult to undo, it may be easier to turn the nut by using a longer spanner.

This is because the longer spanner gives

**A** a larger turning moment.

**B** a smaller turning moment.

**C** less friction.

**D** more friction.

**4** A crane lifts a concrete block, whose weight is 60 000 N, to a height of 20 m in 30 s.

What power is achieved by the crane?

**A** 100 W **B** 4000 W **C** 40 000 W **D** 90 000 W

www.PapaCambridge.com

**5** The volume of a fixed mass of liquid can be used to measure temperature.

Why is this?

**A** It can be coloured.

**B** It expands when it is heated.

**C** It is a poor conductor of heat.

**D** It is cheap.

**6** The frequency of a certain v.h.f. radio transmitter is $2 \times 10^8$ Hz.

The speed of the waves is $3 \times 10^8$ m/s.

What is the wavelength?

**A** 0.67 m **B** 1.0 m **C** 1.5 m **D** 6.0 m

**7** A ray of light travels from air into glass. The refractive index of the glass is 1.5.

Which of the following pairs could be values of the angle of incidence and the angle of refraction?

| | angle of incidence | angle of refraction |
|---|---|---|
| **A** | 21.5° | 20.0° |
| **B** | 40.0° | 30.0° |
| **C** | 60.0° | 35.3° |
| **D** | 80.0° | 53.3° |

**8** An electrical quantity is defined as ‘the energy dissipated by a source in driving unit charge round a complete circuit.’

What is this quantity called?

**A** current

**B** electromotive force

**C** potential difference

**D** power

**9** A set of lights consists of 40 identical lamps connected in series to a 240 V mains supply.

What is the potential difference across each lamp?

**A** 6 V **B** 40 V **C** 240 V **D** 9600 V

www.PapaCambridge.com

**10** An electric kettle is plugged in and switched on. The fuse in the plug blows immediate

Which single fault could cause this?

**A** The earth wire is not connected to the kettle.

**B** The live wire and neutral wire connections in the plug are swapped around.

**C** The live wire touches the metal case of the kettle.

**D** The wires connected to the plug are too thin.

**11** Which statement about the action of a transformer is correct?

**A** An e.m.f. is induced in the secondary coil when an alternating voltage is applied to the primary coil.

**B** An e.m.f. is induced in the secondary coil when there is a steady direct current in the primary coil.

**C** The current in the secondary coil is always larger than the current in the primary coil.

**D** The voltage in the secondary coil is always larger than the voltage in the primary coil.

**12** Two nuclides of neon are represented by the symbols below.

$^{20}_{10}\text{Ne}$ $^{22}_{10}\text{Ne}$

One nuclide contains more particles than the other.

What are these extra particles?

**A** electrons

**B** ions

**C** neutrons

**D** protons

**13** The half-life of a radioactive material is 24 years.

The activity of a sample falls to a fraction of its initial value after 72 years.

What is the fraction?

**A** $\frac{1}{3}$ **B** $\frac{1}{4}$ **C** $\frac{1}{6}$ **D** $\frac{1}{8}$

www.PapaCambridge.com

**14**

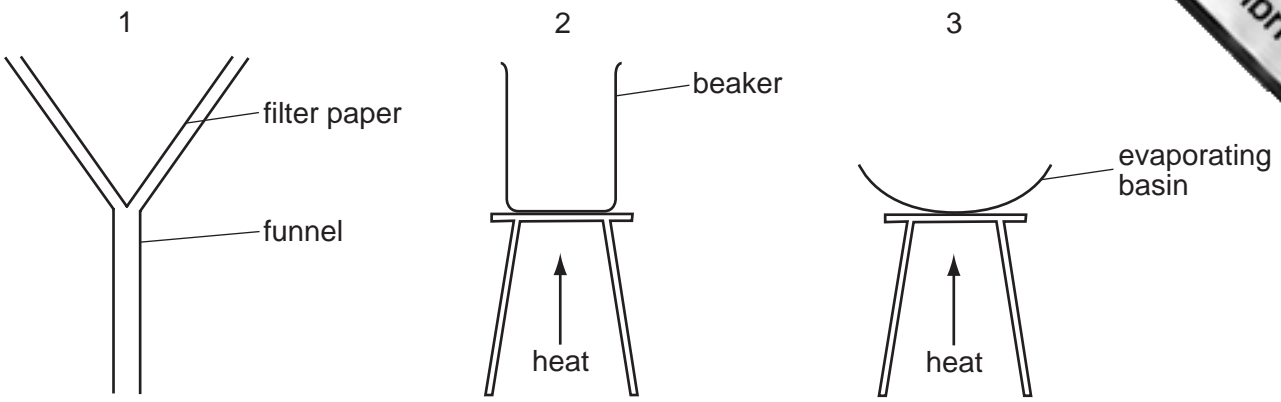

The diagrams show three sets of apparatus.

What apparatus would be used to obtain separate samples of sand and salt from a mixture of sand and seawater?

**A** 1 only **B** 1 and 3 **C** 2 and 3 **D** 3 only

**15** The symbol for an atom of potassium is $^{39}_{19}K$.

What does the number 39 represent for an atom of potassium?

**A** the number of nucleons

**B** the number of protons

**C** its position in the Periodic Table

**D** the number of electrons plus protons plus neutrons

**16** Which pair of elements form a compound by sharing electrons?

**A** carbon and chlorine

**B** lithium and iodine

**C** neon and oxygen

**D** potassium and bromine

**17** The following equation is incomplete.

$$2KOH + H_2SO_4 \rightarrow X$$

What is represented by X?

**A** $KSO_4 + H_2O$

**B** $K_2SO_4 + H_2O$

**C** $KSO_4 + 2H_2O$

**D** $K_2SO_4 + 2H_2O$

www.PapaCambridge.com

**18** Which reactants could be used safely to prepare potassium chloride?

**A** aqueous potassium hydroxide and dilute hydrochloric acid

**B** aqueous potassium sulfate and aqueous sodium chloride

**C** potassium and aqueous sodium chloride

**D** potassium and dilute hydrochloric acid

**19** Caesium is in the same group of the Periodic Table as sodium and potassium.

What is a property of caesium?

**A** It does not conduct electricity.

**B** It forms an acidic oxide.

**C** It forms an ionic chloride, $CsCl_2$.

**D** It reacts with water, forming hydrogen.

**20** Which row in the table gives a correct use for the metal stated?

| | metal | use |
|---|---|---|
| **A** | aluminium | manufacture of aircraft |
| **B** | copper | galvanising dustbins |
| **C** | mild steel | cutlery |
| **D** | zinc | cooking utensils |

**21** Nickel is placed between zinc and iron in the reactivity series.

Which metal reduces the oxide of nickel?

**A** copper

**B** iron

**C** lead

**D** magnesium

www.PapaCambridge.com

**22** Which shows both the correct source and the correct effect of the named pollutant?

| | pollutant | source | effect |
|---|---|---|---|
| **A** | carbon monoxide | incomplete combustion of carbon-containing materials | global warming |
| **B** | oxides of nitrogen | decaying vegetable matter | global warming |
| **C** | ozone | photochemical reactions | acid rain |
| **D** | sulfur dioxide | volcanoes | acid rain |

**23** Which compound provides two elements essential to plant growth?

**A** potassium chloride

**B** potassium nitrate

**C** sodium phosphate

**D** sodium sulfate

**24** Methane is the main constituent of

**A** diesel.

**B** naphtha.

**C** natural gas.

**D** petrol.

www.PapaCambridge.com

**25**

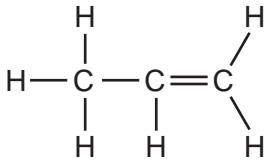

Propene is an unsaturated hydrocarbon. Its structure is shown.

What is produced when propene reacts with bromine?

**A**

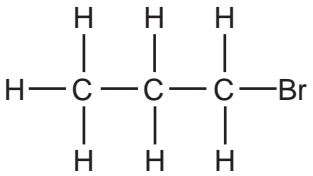

**B**

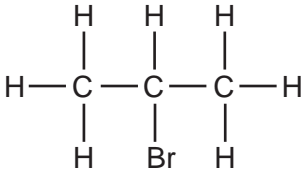

**C**

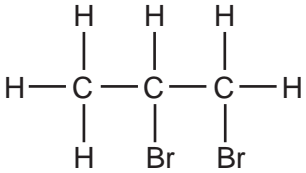

**D**

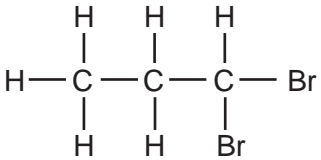

**26**

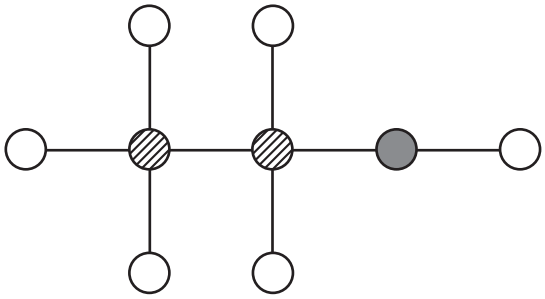

The diagram represents an organic compound that contains three different elements.

What could the compound be?

**A** ethanoic acid

**B** ethanol

**C** propane

**D** propene

www.PapaCambridge.com

**27** Which statement about a compound means that it **must** be an alkane?

**A** It burns easily in air or in oxygen.

**B** It contains carbon and hydrogen only.

**C** It has the general formula $C_nH_{2n+2}$.

**D** It is generally unreactive.

**28** The table shows some characteristics of four types of cell.

Which cell could be a root hair cell?

| | nucleus | chloroplast |
|---|---|---|
| **A** | ✓ | ✓ |
| **B** | ✓ | ✗ |
| **C** | ✗ | ✓ |
| **D** | ✗ | ✗ |

key
✓ = present
✗ = absent

**29**

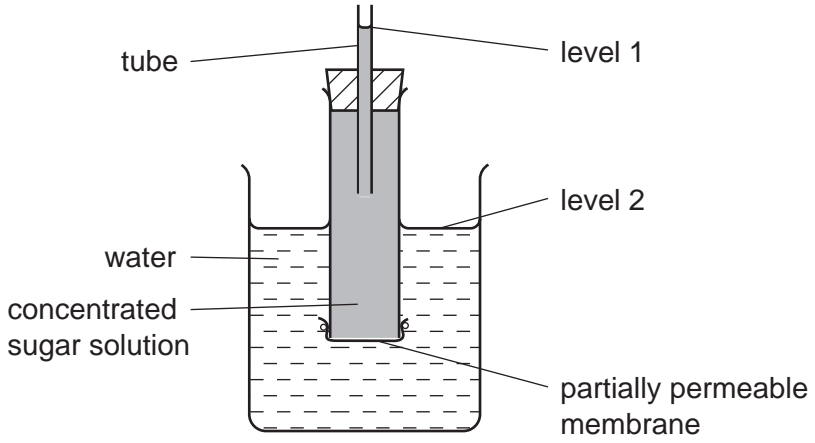

The diagram shows apparatus used to investigate osmosis.

Which molecules will move across the partially permeable membrane and which changes in levels will occur?

| | molecules | level 1 | level 2 |
|---|---|---|---|
| **A** | sugar | fall | rise |
| **B** | water | fall | rise |
| **C** | sugar | rise | fall |
| **D** | water | rise | fall |

www.PapaCambridge.com

**30**

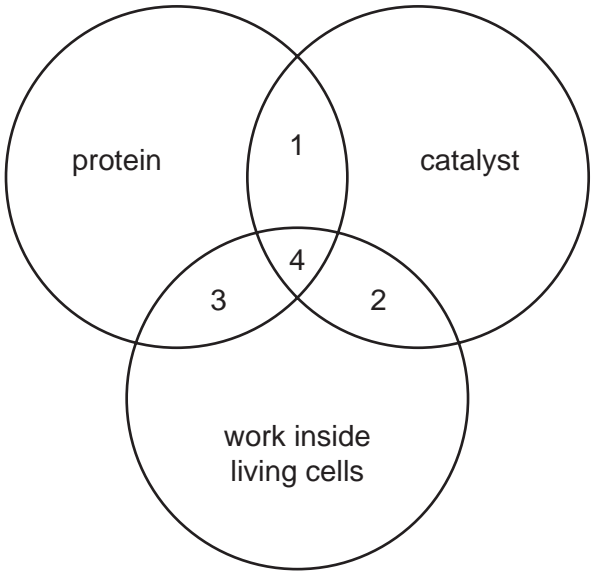

The diagram shows three properties of substances in living organisms.

Which numbered areas represent **most** enzymes?

**A** 1 and 2 **B** 1 and 4 **C** 2 and 3 **D** 3 and 4

**31** Some organisms live in the dark at the bottom of the seas and, to synthesise glucose, use energy from chemicals in the very hot water that comes out of volcanoes.

What is a distinguishing feature of these organisms?

**A** Their enzymes are easily denatured by heat.

**B** They do not need carbon dioxide.

**C** They do not need to be green.

**D** They obtain energy only as carnivores.

**32** What is the function of the gall bladder?

**A** absorption of fat

**B** digestion of fat

**C** production of bile

**D** storage of bile

**33** What is the correct route for blood flow in a human?

**A** left atrium → left ventricle → lungs → right ventricle → right atrium

**B** left atrium → left ventricle → right ventricle → right atrium → lungs

**C** right atrium → right ventricle → left ventricle → left atrium → lungs

**D** right atrium → right ventricle → lungs → left atrium → left ventricle

www.PapaCambridge.com

**34** What happens during vigorous exercise?

| | rate of breathing | depth of each breath |
|---|---|---|
| **A** | decreases | decreases |
| **B** | decreases | increases |
| **C** | increases | decreases |
| **D** | increases | increases |

**35**

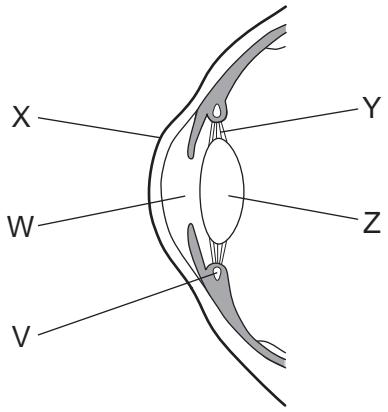

The diagram shows a section of a human eye focused on a near object.

Which parts will change to focus on a distant object?

**A** W, X and Y

**B** V, X and Z

**C** W, Y and Z

**D** V, Y and Z

**36** Which organ may be damaged as it breaks down alcohol?

**A** brain

**B** kidney

**C** liver

**D** stomach

www.PapaCambridge.com

**37** Which is a possible sequence for energy flowing through a food web?

| | lost as heat | present in glucose | present in protein | recycled for photosynthesis |
|---|---|---|---|---|
| **A** | – | 2 | 1 | 3 |
| **B** | 1 | – | 3 | 2 |
| **C** | 2 | 3 | – | 1 |
| **D** | 3 | 1 | 2 | – |

**38**

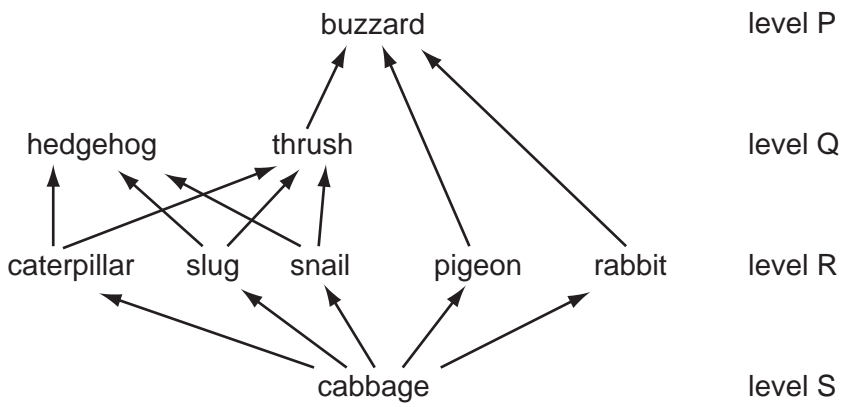

The diagram shows a food web.

Which levels represent carnivores?

**A** P and Q **B** P and R **C** Q and R **D** R and S

**39** In addition to water, what is essential for the germination of a seed?

**A** carbon dioxide and light

**B** oxygen and a suitable temperature

**C** oxygen and soil

**D** soil and a suitable temperature

**40** What substances are present in breast milk but not in bottled milk?

**A** antibodies

**B** carbohydrates

**C** minerals

**D** vitamins

BLANK PAGE

www.PapaCambridge.com

BLANK PAGE

www.PapaCambridge.com

BLANK PAGE

www.PapaCambridge.com

# DATA SHEET
## The Periodic Table of the Elements

| Group I | Group II | | | | | | | | | | | Group III | Group IV | Group V | Group VI | Group VII | Group 0 |
|---|---|---|---|---|---|---|---|---|---|---|---|---|---|---|---|---|---|
| | | | | | | | 1 H Hydrogen 1 | | | | | | | | | | 4 He Helium 2 |
| 7 Li Lithium 3 | 9 Be Beryllium 4 | | | | | | | | | | | 11 B Boron 5 | 12 C Carbon 6 | 14 N Nitrogen 7 | 16 O Oxygen 8 | 19 F Fluorine 9 | 20 Ne Neon 10 |
| 23 Na Sodium 11 | 24 Mg Magnesium 12 | | | | | | | | | | | 27 Al Aluminium 13 | 28 Si Silicon 14 | 31 P Phosphorus 15 | 32 S Sulfur 16 | 35.5 Cl Chlorine 17 | 40 Ar Argon 18 |
| 39 K Potassium 19 | 40 Ca Calcium 20 | 45 Sc Scandium 21 | 48 Ti Titanium 22 | 51 V Vanadium 23 | 52 Cr Chromium 24 | 55 Mn Manganese 25 | 56 Fe Iron 26 | 59 Co Cobalt 27 | 59 Ni Nickel 28 | 64 Cu Copper 29 | 65 Zn Zinc 30 | 70 Ga Gallium 31 | 73 Ge Germanium 32 | 75 As Arsenic 33 | 79 Se Selenium 34 | 80 Br Bromine 35 | 84 Kr Krypton 36 |
| 85 Rb Rubidium 37 | 88 Sr Strontium 38 | 89 Y Yttrium 39 | 91 Zr Zirconium 40 | 93 Nb Niobium 41 | 96 Mo Molybdenum 42 | Tc Technetium 43 | 101 Ru Ruthenium 44 | 103 Rh Rhodium 45 | 106 Pd Palladium 46 | 108 Ag Silver 47 | 112 Cd Cadmium 48 | 115 In Indium 49 | 119 Sn Tin 50 | 122 Sb Antimony 51 | 128 Te Tellurium 52 | 127 I Iodine 53 | 131 Xe Xenon 54 |
| 133 Cs Caesium 55 | 137 Ba Barium 56 | 139 La Lanthanum 57 * | 178 Hf Hafnium 72 | 181 Ta Tantalum 73 | 184 W Tungsten 74 | 186 Re Rhenium 75 | 190 Os Osmium 76 | 192 Ir Iridium 77 | 195 Pt Platinum 78 | 197 Au Gold 79 | 201 Hg Mercury 80 | 204 Tl Thallium 81 | 207 Pb Lead 82 | 209 Bi Bismuth 83 | Po Polonium 84 | At Astatine 85 | Rn Radon 86 |
| Fr Francium 87 | 226 Ra Radium 88 | 227 Ac Actinium 89 † | | | | | | | | | | | | | | | |

| | | | | | | | | | | | | | |
|---|---|---|---|---|---|---|---|---|---|---|---|---|---|
| 140 Ce Cerium 58 | 141 Pr Praseodymium 59 | 144 Nd Neodymium 60 | Pm Promethium 61 | 150 Sm Samarium 62 | 152 Eu Europium 63 | 157 Gd Gadolinium 64 | 159 Tb Terbium 65 | 162 Dy Dysprosium 66 | 165 Ho Holmium 67 | 167 Er Erbium 68 | 169 Tm Thulium 69 | 173 Yb Ytterbium 70 | 175 Lu Lutetium 71 |
| 232 Th Thorium 90 | Pa Protactinium 91 | 238 U Uranium 92 | Np Neptunium 93 | Pu Plutonium 94 | Am Americium 95 | Cm Curium 96 | Bk Berkelium 97 | Cf Californium 98 | Es Einsteinium 99 | Fm Fermium 100 | Md Mendelevium 101 | No Nobelium 102 | Lr Lawrencium 103 |

*58-71 Lanthanoid series
†90-103 Actinoid series

Key

| | |
|---|---|
| a / X / b | a = relative atomic mass |
| | X = atomic symbol |
| | b = proton (atomic) number |

The volume of one mole of any gas is 24 $dm^3$ at room temperature and pressure (r.t.p.).

www.PapaCambridge.com

Permission to reproduce items where third-party owned material protected by copyright is included has been sought and cleared where possible. Every reasonable effort has been made by the publisher (UCLES) to trace copyright holders, but if any items requiring clearance have unwittingly been included, the publisher will be pleased to make amends at the earliest possible opportunity.
University of Cambridge International Examinations is part of the Cambridge Assessment Group. Cambridge Assessment is the brand name of University of