www.PapaCambridge.com

UNIVERSITY OF CAMBRIDGE INTERNATIONAL EXAMINATIONS
General Certificate of Education Ordinary Level

COMBINED SCIENCE **5129/01**

Paper 1 Multiple Choice **May/June 2012**

1 hour

Additional Materials: Multiple Choice Answer Sheet
Soft clean eraser
Soft pencil (type B or HB is recommended)

READ THESE INSTRUCTIONS FIRST

Write in soft pencil.
Do not use staples, paper clips, highlighters, glue or correction fluid.
Write your name, Centre number and candidate number on the Answer Sheet in the spaces provided unless this has been done for you.

There are **forty** questions on this paper. Answer **all** questions. For each question there are four possible answers **A**, **B**, **C** and **D**.
Choose the **one** you consider correct and record your choice in **soft pencil** on the separate Answer Sheet.

Read the instructions on the Answer Sheet very carefully.

Each correct answer will score one mark. A mark will not be deducted for a wrong answer.
Any rough working should be done in this booklet.
A copy of the Periodic Table is printed on page 20.

This document consists of **16** printed pages.

IB12 06_5129_01/4RP
© UCLES 2012

UNIVERSITY of CAMBRIDGE International Examinations

www.PapaCambridge.com

1

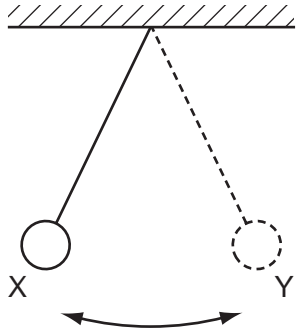

The bob of a simple pendulum is swinging between points X and Y.

It swings from X to Y and back to X again ten times in 8.65 s.

What is the period of the pendulum?

A 0.43 s **B** 0.87 s **C** 4.3 s **D** 86 s

2

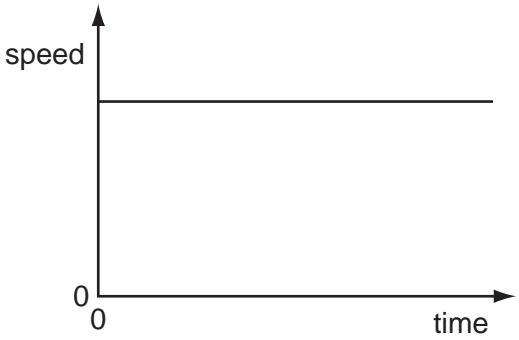

The motion of an object is represented by a speed-time graph.

Which statement about this object is correct?

A It is at rest.

B It is moving at uniform speed.

C It is moving with increasing speed.

D It is moving with uniform acceleration.

3 Which expression can be used to calculate force?

A mass = force / acceleration

B mass = force × acceleration

C power = force × time

D work = force / distance

www.PapaCambridge.com

4 50 cm^3 of a liquid has a mass of 40 g.

What is the density of the liquid?

A 0.80 g / cm^3 **B** 1.25 g / cm^3 **C** 10 g / cm^3 **D** 90 g / cm^3

5 Four people run up the same steps.

Which person produces the largest power?

	weight of person / N	time taken / s
A	300	4
B	400	5
C	500	10
D	600	15

6 What makes a liquid-in-glass thermometer sensitive to a small change of temperature?

A a bulb with a thin glass wall

B a shiny liquid in its bore

C a stem with a thick glass wall

D a very narrow bore

7 Which type of wave is longitudinal?

A light wave

B radio wave

C sound wave

D surface water wave

www.PapaCambridge.com

8 Which block is made from a material with a refractive index of 1.52?

A

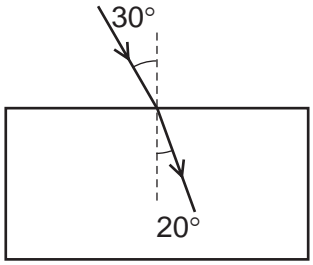

B

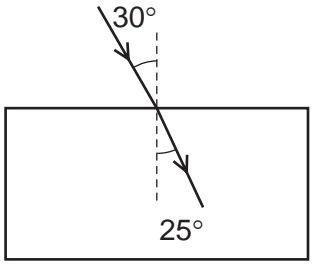

C

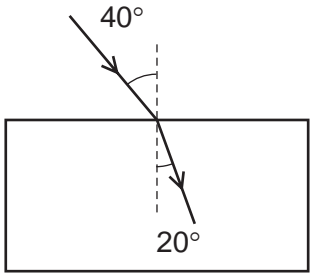

D

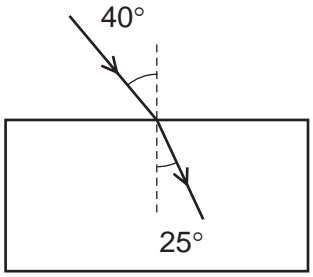

9

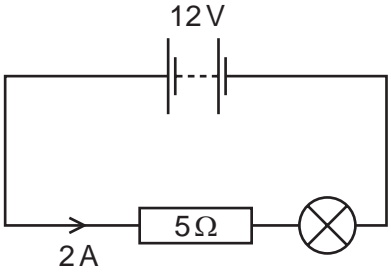

The diagram shows the value of various quantities in a circuit.

What is the potential difference across the resistor?

A 2 V **B** 5 V **C** 10 V **D** 12 V

www.PapaCambridge.com

10 Three identical cells and three identical lamps are connected in series. A voltmeter is connected.

In which arrangement will the voltmeter reading show the highest voltage?

A

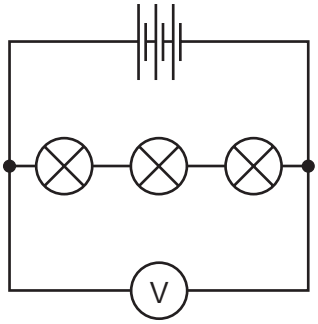

B

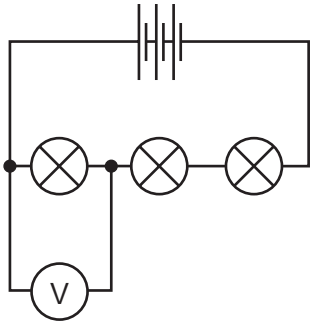

C

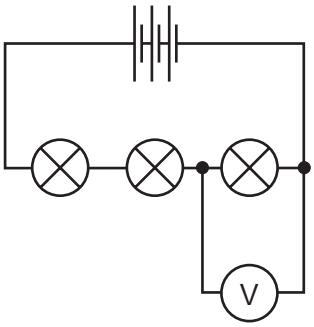

D

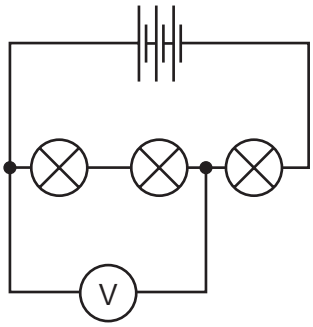

11 Which correctly describes the ease with which iron or steel can be magnetised and demagnetised?

A iron is difficult to magnetise and easy to demagnetise

B iron is easy to magnetise and difficult to demagnetise

C steel is difficult to magnetise and difficult to demagnetise

D steel is easy to magnetise and easy to demagnetise

12 What does the nucleus of an atom of carbon contain?

A electrons and protons

B electrons only

C neutrons and protons

D neutrons only

www.PapaCambridge.com

13

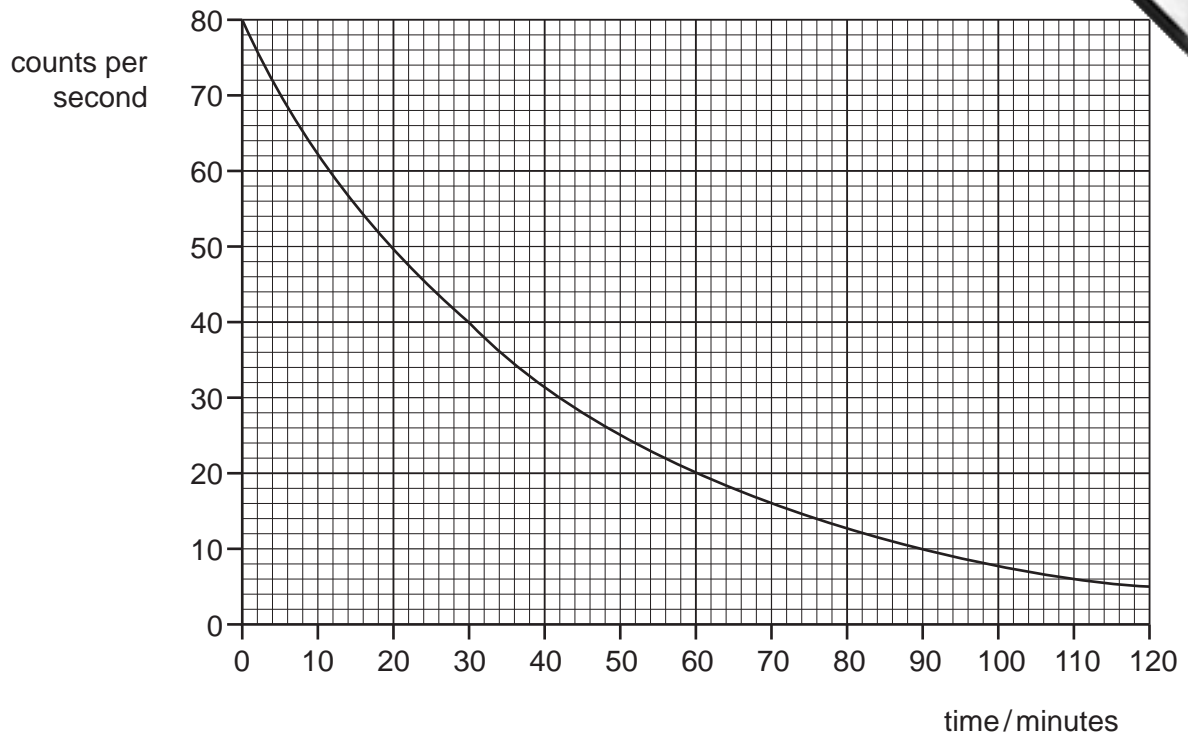

The graph shows how the count rate measured from a radioactive isotope changes w

What is the half-life of this isotope?

A 15 minutes

B 30 minutes

C 60 minutes

D 90 minutes

www.PapaCambridge.com

14

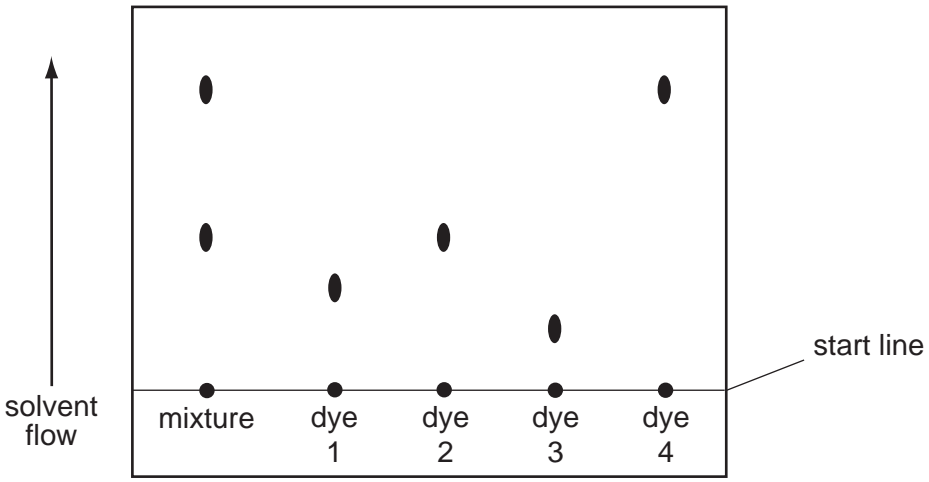

A mixture of two dyes was compared with four other dyes using chromatography.

The results are shown in the diagram.

Which two dyes does the mixture contain?

A 1 and 2 **B** 1 and 4 **C** 2 and 3 **D** 2 and 4

15 Which row represents an ion with a charge of 2^-?

	protons	neutrons	electrons
A	2	4	2
B	11	12	10
C	12	12	10
D	16	16	18

16 What is formed when an element X, proton number 19, reacts with an element Y, proton number 17?

A a covalent compound of formula XY

B a covalent of formula XY_2

C an ionic compound of formula XY

D an ionic compound of formula XY_2

www.PapaCambridge.com

17 Which pair of properties is typical of a covalent compound?

	melting point / °C	conductivity of aqueous solution
A	120	conducts
B	120	does not conduct
C	1610	conducts
D	1610	does not conduct

18 The following equation is incomplete.

$$2KOH + H_2SO_4 \rightarrow X$$

What is represented by X?

A $KSO_4 + H_2O$

B $K_2SO_4 + H_2O$

C $KSO_4 + 2H_2O$

D $K_2SO_4 + 2H_2O$

19 Which compound can form an aqueous solution with pH 14?

A carbon dioxide

B hydrogen chloride

C sodium chloride

D sodium hydroxide

20 The table shows the proton number of four elements.

element	W	X	Y	Z
proton number	9	11	17	19

Which statement is correct?

A W is a metal.

B W is more reactive than Y.

C X is more reactive than Z.

D Y and Z are in the same period.

www.PapaCambridge.com

21 Which row represents an alkali metal?

	melting point	conductivity of the solid	conductivity when molten
A	high	high	low
B	high	low	high
C	low	high	high
D	low	low	low

22

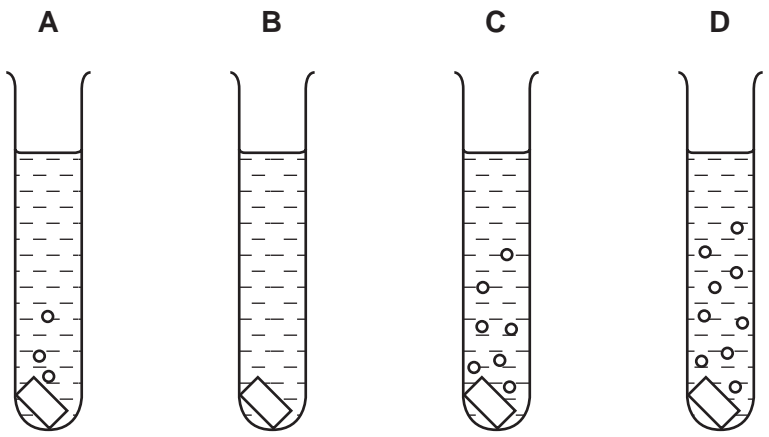

Pieces of copper, iron, magnesium and zinc are added to separate test-tubes containing dilute hydrochloric acid.

Which test-tube contains iron and dilute hydrochloric acid?

www.PapaCambridge.com

23

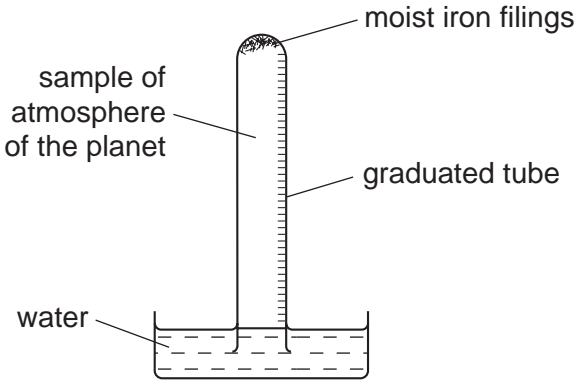

The atmosphere of a newly discovered planet contains the following gases.

carbon dioxide	20 %
nitrogen	40 %
noble gases	10 %
oxygen	30 %

A 100 cm^3 sample of the atmosphere of the planet was used in the apparatus below. The volume of the sample was measured at intervals until no further change in volume took place.

What volume of the sample of the atmosphere would remain?

A 10 cm^3 **B** 30 cm^3 **C** 40 cm^3 **D** 70 cm^3

24 Which row gives a correct use for the metal stated?

	metal	use
A	aluminium	manufacture of aircraft
B	copper	galvanising dustbins
C	mild steel	cutlery
D	zinc	cooking utensils

www.PapaCambridge.com

25

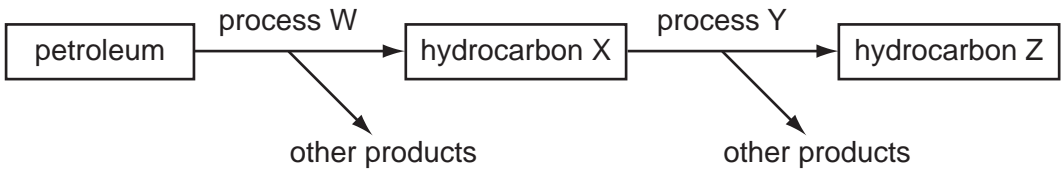

Hydrocarbon Z is obtained from petroleum by processes W and Y.

What are W, X, Y and Z?

	W	X	Y	Z
A	cracking	alkane	polymerisation	polyethene
B	cracking	alkene	cracking	alkane
C	fractional distillation	alkane	cracking	alkene
D	fractional distillation	alkene	polymerisation	polyethene

26 The structures of four organic compounds are shown.

1

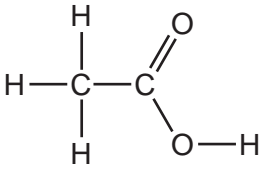

2

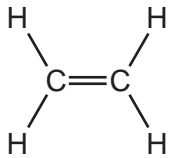

3

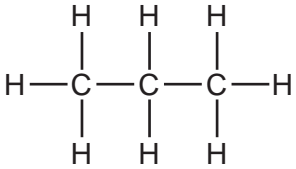

4

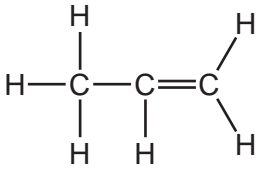

Which compounds decolourise aqueous bromine?

A 1 and 2 **B** 1 and 3 **C** 2 and 4 **D** 3 and 4

27 Which structural formula represents an alcohol?

A

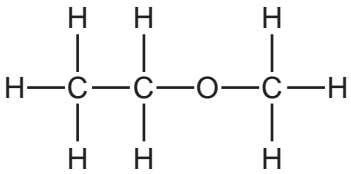

B

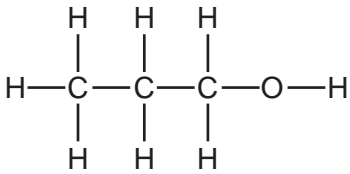

C

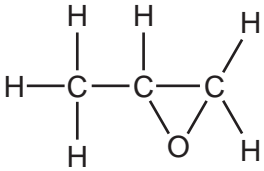

D

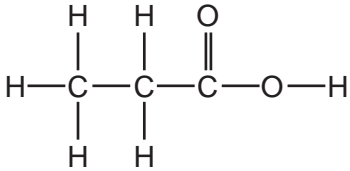

www.PapaCambridge.com

28 Which pair of statements explain why plant cells are more angular in shape than anim

	plant cells	animal cells
A	one or more large vacuoles	small or no vacuoles
B	partially permeable cell membrane	fully permeable cell membrane
C	rigid cell wall	no cell wall
D	thin layer of cytoplasm	dense cytoplasm throughout cell

29 A human red blood cell is placed into a concentrated salt solution.

In which direction does water move and what is the effect on the cell?

	movement of water	effect on cell
A	into the cell	small increase in size
B	into the cell	cell bursts
C	out of the cell	small decrease in size
D	out of the cell	no change in cell volume

30 Four tubes containing 10 cm^3 of 1 % starch solution were treated in different ways and then mixed with saliva. After 30 minutes, 1 cm^3 of iodine in potassium iodide solution was added to each tube.

In which tube did the contents remain a yellow-brown?

	temperature °C	pH
A	35	2.5
B	35	6.9
C	75	2.5
D	75	6.9

www.PapaCambridge.com

31

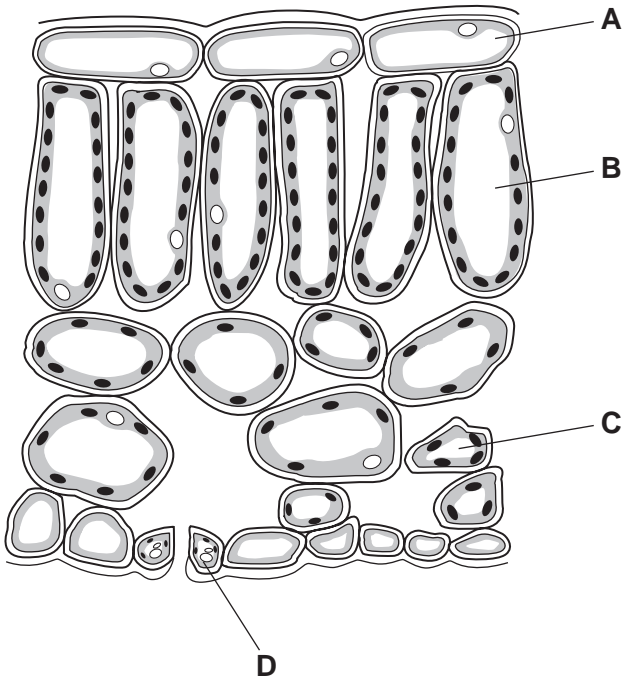

The diagram shows the cross-section of part of a leaf.

In which cell does most photosynthesis take place?

32

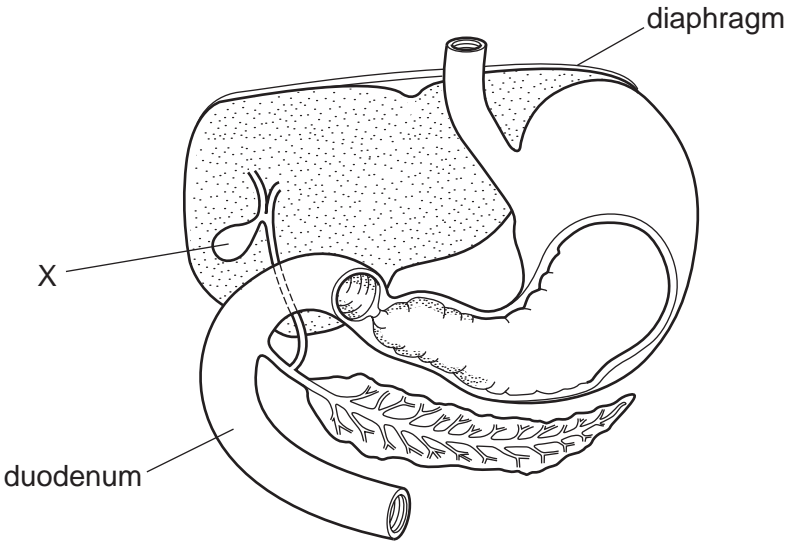

The diagram shows some organs in the human abdomen.

What is the function of X?

A to digest fats

B to make enzymes

C to store bile

D to store urine

www.PapaCambridge.com

33

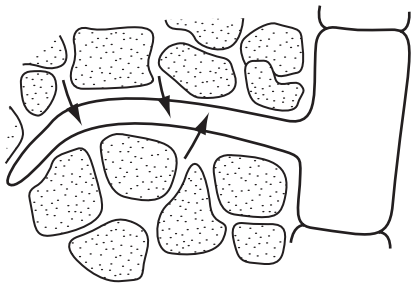

The diagram shows a root hair that is absorbing ions from the surrounding soil.

What assists the uptake of ions by the root hair?

A a high concentration of ions in the root hair

B a large surface area of the root hair

C a low temperature in the surrounding soil

D rapid uptake of water from the soil by osmosis

34 When blood is pumped out of the heart, which valves on the left side of the heart must be open and which must be closed?

	open	closed
A	bicuspid	semi-lunar
B	bicuspid	tricuspid
C	semi-lunar	bicuspid
D	semi-lunar	tricuspid

35 Which statement explains why, even when athletes have finished a race, they still carry on breathing more quickly and deeply than normal for several minutes?

A to remove carbon dioxide produced during anaerobic respiration

B to remove urea produced by breakdown of amino acids

C to replace stored glycogen in muscles

D to take in extra oxygen to breakdown lactic acid

36 Which action causes rays of light from a near object to be focused on the retina?

A ciliary muscles contract

B ciliary muscles relax

C circular iris muscles contract

D circular iris muscles relax

www.PapaCambridge.com

37 Which of these drugs can be both addictive and depressant?

	alcohol	heroin
A	✓	✓
B	✓	✗
C	✗	✓
D	✗	✗

key
✓ = yes
✗ = no

38 Which statement about food chains must be correct?

A Producers are the final stage in a food chain.

B There are more producers than consumers in a food chain.

C There is only one type of herbivore in a food chain.

D The third member of a food chain is a herbivore.

39 Which row shows the consequences of deforestation?

	makes soil less stable	increases natural biodiversity
A	✓	✓
B	✓	✗
C	✗	✓
D	✗	✗

40 Which method of contraception is most effective?

A hormonal

B mechanical

C natural

D surgical

DATA SHEET
The Periodic Table of the Elements

Group I	Group II											Group III	Group IV	Group V	Group VI	Group VII	Group 0
							1 **H** Hydrogen 1										4 **He** Helium 2
7 **Li** Lithium 3	9 **Be** Beryllium 4											11 **B** Boron 5	12 **C** Carbon 6	14 **N** Nitrogen 7	16 **O** Oxygen 8	19 **F** Fluorine 9	20 **Ne** Neon 10
23 **Na** Sodium 11	24 **Mg** Magnesium 12											27 **Al** Aluminium 13	28 **Si** Silicon 14	31 **P** Phosphorus 15	32 **S** Sulfur 16	35.5 **Cl** Chlorine 17	40 **Ar** Argon 18
39 **K** Potassium 19	40 **Ca** Calcium 20	45 **Sc** Scandium 21	48 **Ti** Titanium 22	51 **V** Vanadium 23	52 **Cr** Chromium 24	55 **Mn** Manganese 25	56 **Fe** Iron 26	59 **Co** Cobalt 27	59 **Ni** Nickel 28	64 **Cu** Copper 29	65 **Zn** Zinc 30	70 **Ga** Gallium 31	73 **Ge** Germanium 32	75 **As** Arsenic 33	79 **Se** Selenium 34	80 **Br** Bromine 35	84 **Kr** Krypton 36
85 **Rb** Rubidium 37	88 **Sr** Strontium 38	89 **Y** Yttrium 39	91 **Zr** Zirconium 40	93 **Nb** Niobium 41	96 **Mo** Molybdenum 42	**Tc** Technetium 43	101 **Ru** Ruthenium 44	103 **Rh** Rhodium 45	106 **Pd** Palladium 46	108 **Ag** Silver 47	112 **Cd** Cadmium 48	115 **In** Indium 49	119 **Sn** Tin 50	122 **Sb** Antimony 51	128 **Te** Tellurium 52	127 **I** Iodine 53	131 **Xe** Xenon 54
133 **Cs** Caesium 55	137 **Ba** Barium 56	139 **La** Lanthanum 57 *	178 **Hf** Hafnium 72	181 **Ta** Tantalum 73	184 **W** Tungsten 74	186 **Re** Rhenium 75	190 **Os** Osmium 76	192 **Ir** Iridium 77	195 **Pt** Platinum 78	197 **Au** Gold 79	201 **Hg** Mercury 80	204 **Tl** Thallium 81	207 **Pb** Lead 82	209 **Bi** Bismuth 83	**Po** Polonium 84	**At** Astatine 85	**Rn** Radon 86
Fr Francium 87	226 **Ra** Radium 88	227 **Ac** Actinium 89 †															

140 **Ce** Cerium 58	141 **Pr** Praseodymium 59	144 **Nd** Neodymium 60	**Pm** Promethium 61	150 **Sm** Samarium 62	152 **Eu** Europium 63	157 **Gd** Gadolinium 64	159 **Tb** Terbium 65	162 **Dy** Dysprosium 66	165 **Ho** Holmium 67	167 **Er** Erbium 68	169 **Tm** Thulium 69	173 **Yb** Ytterbium 70	175 **Lu** Lutetium 71
232 **Th** Thorium 90	**Pa** Protactinium 91	238 **U** Uranium 92	**Np** Neptunium 93	**Pu** Plutonium 94	**Am** Americium 95	**Cm** Curium 96	**Bk** Berkelium 97	**Cf** Californium 98	**Es** Einsteinium 99	**Fm** Fermium 100	**Md** Mendelevium 101	**No** Nobelium 102	**Lr** Lawrencium 103

*58-71 Lanthanoid series
†90-103 Actinoid series

Key

a	a = relative atomic mass
X	**X** = atomic symbol
b	b = proton (atomic) number

The volume of one mole of any gas is 24 dm^3 at room temperature and pressure (r.t.p.).

www.PapaCambridge.com

Permission to reproduce items where third-party owned material protected by copyright is included has been sought and cleared where possible. Every reasonable effort has been made by the publisher (UCLES) to trace copyright holders, but if any items requiring clearance have unwittingly been included, the publisher will be pleased to make amends at the earliest possible opportunity.

University of Cambridge International Examinations is part of the Cambridge Assessment Group. Cambridge Assessment is the brand name of University of