**Cambridge International Examinations**
Cambridge Ordinary Level

**COMBINED SCIENCE** **5129/11**

Paper 1 Multiple Choice **May/June 2015**

**1 hour**

Additional Materials: Multiple Choice Answer Sheet
Soft clean eraser
Soft pencil (type B or HB is recommended)

**READ THESE INSTRUCTIONS FIRST**

Write in soft pencil.
Do not use staples, paper clips, glue or correction fluid.
Write your name, Centre number and candidate number on the Answer Sheet in the spaces provided unless this has been done for you.
DO **NOT** WRITE IN ANY BARCODES.

There are **forty** questions on this paper. Answer **all** questions. For each question there are four possible answers **A**, **B**, **C** and **D**.
Choose the **one** you consider correct and record your choice in **soft pencil** on the separate Answer Sheet.

**Read the instructions on the Answer Sheet very carefully.**

Each correct answer will score one mark. A mark will not be deducted for a wrong answer.
Any rough working should be done in this booklet.
A copy of the Periodic Table is printed on page 16.
Electronic calculators may be used.

This document consists of **16** printed pages.


© UCLES 2015

**1**

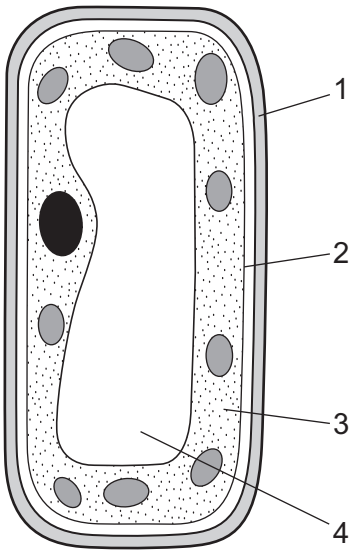

The diagram shows a plant cell.

Which structures are the cell membrane, cell wall and cytoplasm?

| | cell membrane | cell wall | cytoplasm |
|---|---|---|---|
| **A** | 1 | 2 | 3 |
| **B** | 1 | 2 | 4 |
| **C** | 2 | 1 | 3 |
| **D** | 2 | 1 | 4 |

**2** By which process does oxygen move into the blood from an alveolus?

**A** diffusion down a concentration gradient

**B** diffusion up a concentration gradient

**C** osmosis down a concentration gradient

**D** osmosis up a concentration gradient

**3** What is a function of enzymes in a seed during germination?

**A** to break down insoluble food into soluble substances

**B** to increase the rate of photosynthesis

**C** to increase water absorption

**D** to make starch for storage

© UCLES 2015

**4** Where do carbon dioxide and water enter a plant?

| | carbon dioxide | water |
|---|---|---|
| **A** | chloroplast | vacuole |
| **B** | chloroplast | root hair cell |
| **C** | stomata | vacuole |
| **D** | stomata | root hair cell |

**5** A student was studying animal nutrition.

He wrote down descriptions of some processes that take place.

1 break down of food into smaller pieces to increase the surface area

2 contraction of the circular and longitudinal muscles in the gut wall

3 movement of digested food products across the small intestine wall

4 production of enzymes for the chemical breakdown of food

Which two describe the processes of chewing and peristalsis?

**A** 1 and 2 **B** 1 and 4 **C** 2 and 3 **D** 3 and 4

**6**

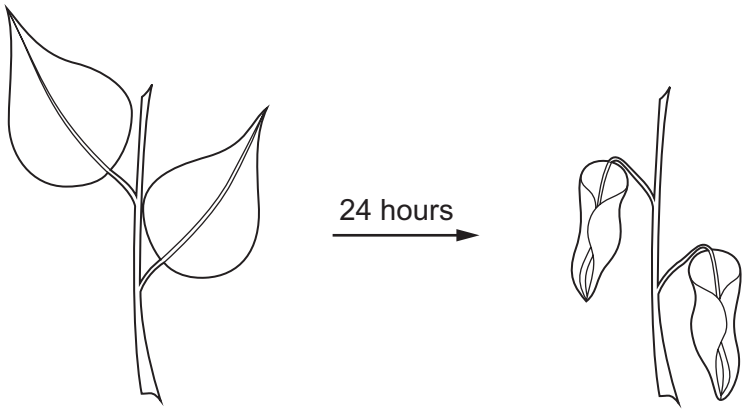

The diagram shows a plant before and after a period of 24 hours.

before after

Which row best explains what has happened during the 24 hours?

| | stomata | water vapour |
|---|---|---|
| **A** | closed | lost |
| **B** | closed | retained |
| **C** | open | lost |
| **D** | open | retained |

**7**

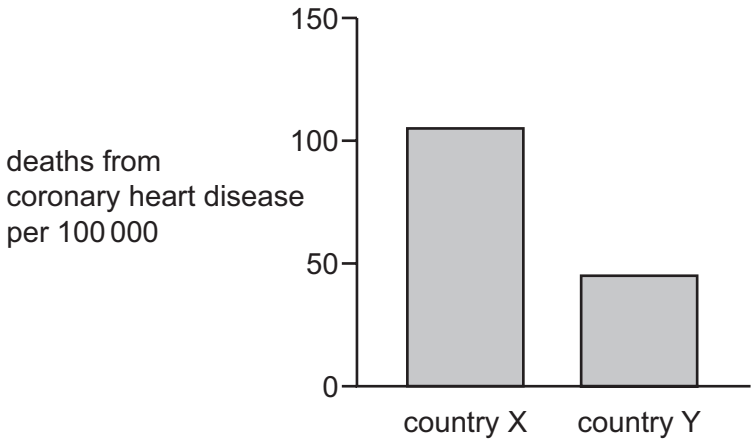

The graph shows the death rates from coronary heart disease in two different countries.

What could be an explanation for the difference between the two countries?

**A** Fewer people in country X are obese.

**B** People in country X eat more saturated fat.

**C** People in country Y smoke more.

**D** People in country Y take less exercise.

**8** Which row describes aerobic respiration?

| | requires oxygen | amount of energy released |
|---|---|---|
| **A** | no | large |
| **B** | no | small |
| **C** | yes | large |
| **D** | yes | small |

© UCLES 2015

**9** The body cannot store amino acids.

Which flow chart correctly shows what happens to excess amino acids in the body?

| | | | | | | | | | |
|---|---|---|---|---|---|---|---|---|---|
| **A** | amino acids in the blood | → | broken down in kidney | → | become urea in the urine | → | travel to liver | → | become urea in the blood |
| **B** | amino acids in the blood | → | broken down in kidney | → | become urea in the blood | → | travel to liver | → | become urea in the urine |
| **C** | amino acids in the blood | → | broken down in liver | → | become urea in the urine | → | travel to kidney | → | become urea in the blood |
| **D** | amino acids in the blood | → | broken down in liver | → | become urea in the blood | → | travel to kidney | → | become urea in the urine |

**10** Some statements about substances in the body are listed.

1 They are carried by the blood.

2 They are catalysts.

3 They are chemical messengers.

4 They can be reused.

Which statements are correct for hormones?

**A** 1, 2 and 3 **B** 1, 2 and 4 **C** 1 and 2 only **D** 1 and 3 only

**11** Which effect is **not** a result of alcohol abuse?

**A** addiction

**B** increased reaction times

**C** increased self-control

**D** severe withdrawal symptoms

**12**

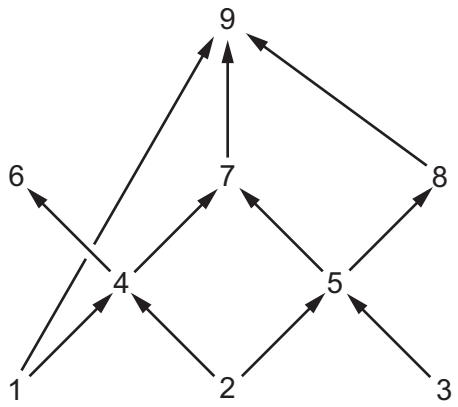

The diagram represents nine organisms in a food web.

Which of the organisms is a producer and which is a carnivore?

| | producer | carnivore |
|---|---|---|
| **A** | 1 | 4 |
| **B** | 2 | 6 |
| **C** | 9 | 1 |
| **D** | 9 | 8 |

**13** Which factors can affect a woman's menstrual cycle?

| | age | blood group | diet | stress |
|---|---|---|---|---|
| **A** | ✓ | ✓ | ✗ | ✓ |
| **B** | ✓ | ✗ | ✓ | ✓ |
| **C** | ✓ | ✗ | ✓ | ✗ |
| **D** | ✗ | ✓ | ✗ | ✓ |

key
✓ = can affect
✗ = cannot affect

**14**

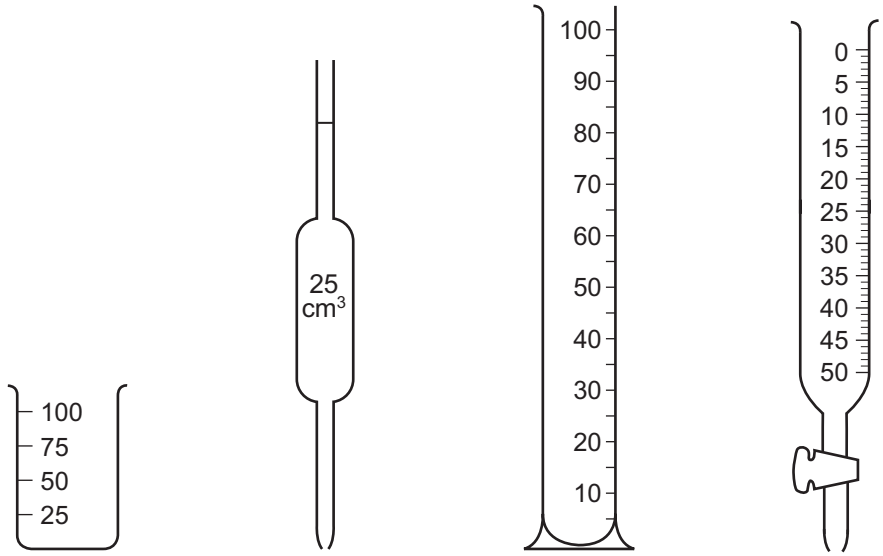

Which piece of apparatus would be most suitable to measure accurately the volume of acid needed to neutralise 25.0 $cm^3$ of an alkali?

**A** **B** **C** **D**

**15** Which statement correctly describes isotopes of an element?

**A** atoms with the same number of electrons but different number of protons

**B** atoms with the same number of neutrons but different numbers of protons

**C** atoms with the same number of protons but different numbers of electrons

**D** atoms with the same number of protons but different numbers of neutrons

**16** Magnesium chloride, $MgCl_2$, is an ionic compound.

In terms of atoms and electrons, which statement correctly describes the formation of the ionic bonds in this compound?

**A** A magnesium atom gains two electrons and two chlorine atoms each gain an electron.

**B** A magnesium atom gains two electrons and two chlorine atoms each lose an electron.

**C** A magnesium atom loses two electrons and two chlorine atoms each gain an electron.

**D** A magnesium atom loses two electrons and two chlorine atoms each lose an electron.

**17** Element X and element Y combine to form a covalent compound.

Atoms of element X have four outer electrons.

Atoms of element Y have six outer electrons.

Which dot-and-cross diagram for the compound of X and Y is correct?

**A**

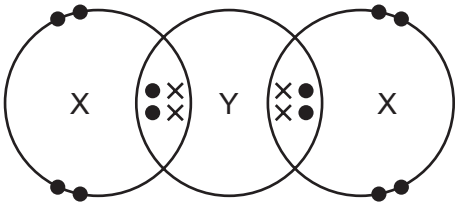


**B**

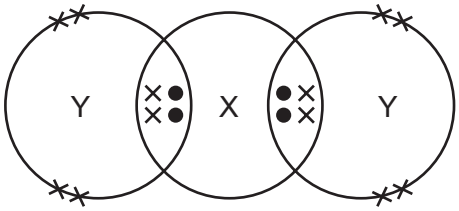


**C**

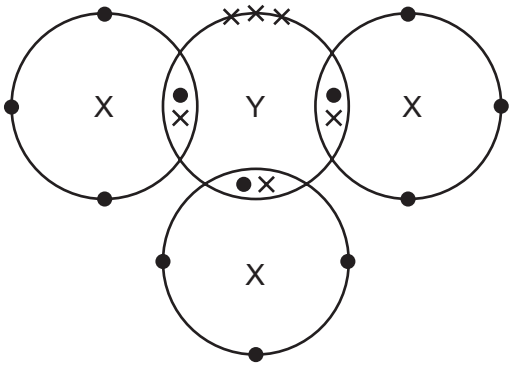


**D**

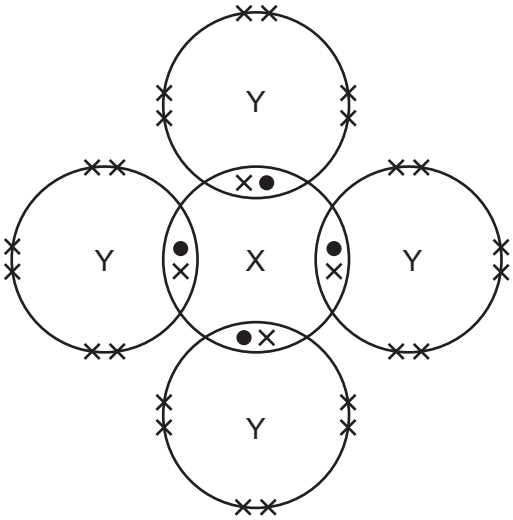


**18** Information about some chemical elements is given below.

| element | symbol | metal or non-metal | group in Periodic Table |
|---|---|---|---|
| rubidium | Rb | metal | I |
| indium | In | metal | III |
| sulfur | S | non-metal | VI |
| iodine | I | non-metal | VII |

Which formula is **not** correct?

**A** $In_2S_3$ **B** $InI_3$ **C** RbI **D** $RbS_2$

**19** P, Q, R and S are four different solutions.

P reacts with sodium hydroxide to form a salt and water.

Q reacts with hydrochloric acid to form a salt and water.

R reacts with ammonium chloride to form ammonia.

S reacts with potassium carbonate to form carbon dioxide.

Which row is correct?

| | acids | bases |
|---|---|---|
| **A** | P, R and S | Q |
| **B** | P and R | Q and S |
| **C** | P and S | Q and R |
| **D** | Q and R | P and S |

**20** Four elements in Group VII of the Periodic Table are shown.

chlorine bromine iodine astatine

Which row describes the properties of astatine?

| | state at r.t.p. | colour of vapour |
|---|---|---|
| **A** | gas | dark |
| **B** | liquid | pale |
| **C** | solid | dark |
| **D** | solid | pale |

**21** P, Q, R and S are four metals.

Results of some experiments are as follows.

- P reacts slowly with dilute hydrochloric acid to produce hydrogen.
- Q reacts very vigorously with water to produce hydrogen.
- R does not react with dilute hydrochloric acid.
- S reacts violently with water, producing flames.

What are P, Q, R and S?

| | P | Q | R | S |
|---|---|---|---|---|
| **A** | copper | potassium | copper | magnesium |
| **B** | copper | potassium | zinc | magnesium |
| **C** | iron | sodium | copper | potassium |
| **D** | iron | sodium | zinc | potassium |

**22** Garden tools are often galvanised to prevent the steel from rusting.

Galvanising involves coating the steel by dipping it in a molten metal.

Which metal is used?

**A** chromium

**B** lead

**C** tin

**D** zinc

**23** Argon, neon, nitrogen and oxygen are all present in air.

What is the order of volume composition (%) of these gases in the atmosphere?

| | highest % → | | | lowest % |
|---|---|---|---|---|
| **A** | nitrogen | argon | oxygen | neon |
| **B** | nitrogen | oxygen | argon | neon |
| **C** | oxygen | neon | nitrogen | argon |
| **D** | oxygen | nitrogen | neon | argon |

© UCLES 2015

**24** Which statement about hydrogen is **not** correct?

**A** It gives a loud squeaky pop with a glowing splint.

**B** It is formed when sodium metal reacts with cold water.

**C** It is manufactured by cracking of an alkane.

**D** It is used to make ammonia.

**25** A student suggested the following four statements about the members of a homologous series.

1 They have similar chemical properties.

2 They have the same melting points.

3 Their molecules all contain at least two carbon atoms.

4 They can be represented by the same general formula.

Which statements are correct?

**A** 1 and 3 **B** 1 and 4 **C** 2 and 3 **D** 3 and 4

**26** Which diagram represents a molecule of an alkane?

**A**

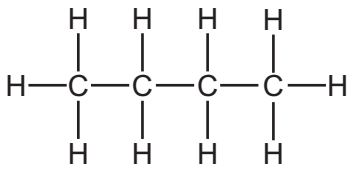

**B**

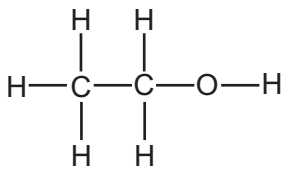

**C**

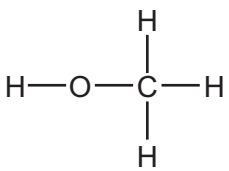

**D**

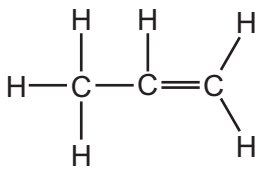

**27**

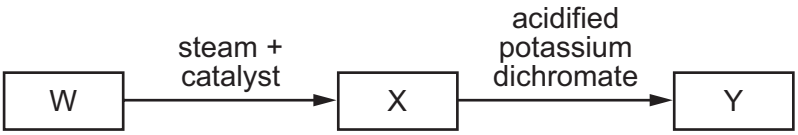

The diagram shows a reaction scheme.

The formulae of W is $C_2H_4$.

Which compounds do W, X and Y represent?

| | W | X | Y |
|---|---|---|---|
| **A** | ethane | ethanol | ethanoic acid |
| **B** | ethane | ethene | ethanol |
| **C** | ethene | ethanoic acid | ethanol |
| **D** | ethene | ethanol | ethanoic acid |

**28** What **cannot** be affected by the application of a force to an object at rest?

**A** acceleration

**B** direction of movement

**C** mass

**D** speed

**29** The gravitational field strength on the Moon is about a sixth of that on the surface of the Earth. On Earth, an astronaut weighs 900 N and the gravitational field strength is 10 N / kg.

What is the astronaut's mass on the Moon?

**A** 15 kg **B** 90 kg **C** 150 N **D** 900 N

**30**

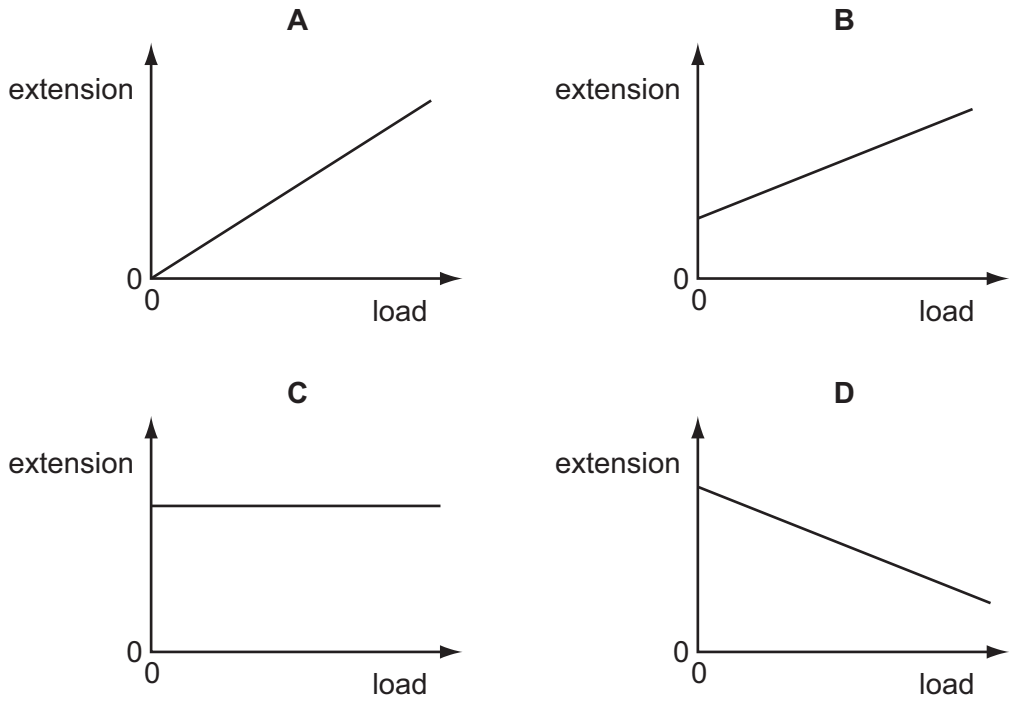

A student adds different loads to the end of a spring. She measures the extension in each case and plots a graph of extension against load.

Which graph is correct?

**31** A crane lifts a concrete block, whose weight is 60 000 N, to a height of 20 m in 30 s.

What useful power is achieved by the crane?

**A** 100 W **B** 4000 W **C** 40 000 W **D** 90 000 W

**32** A metal can containing hot water cools more quickly if its outer wall is painted dull black, rather than shiny white.

This is because black surfaces are better than white surfaces at

**A** absorbing radiation.

**B** conducting.

**C** convecting.

**D** emitting radiation.

**33**

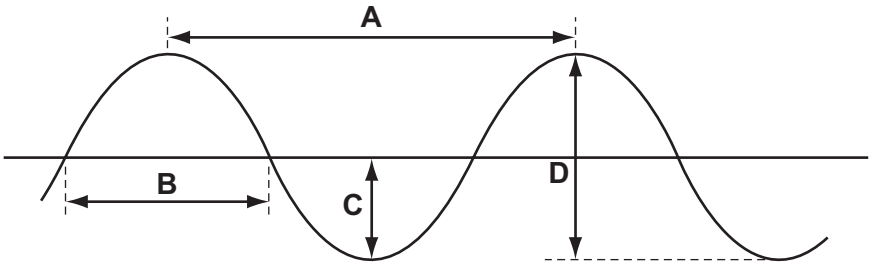

The diagram shows the cross-section of a water wave.

Which arrow shows the amplitude of the wave?

**34**

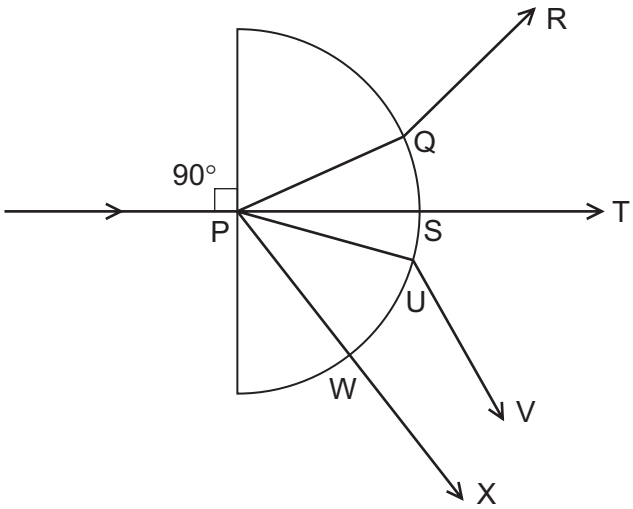

A ray of light enters a semicircular glass block at P as shown.

Which path is taken by the ray?

**A** PQR

**B** PST

**C** PUV

**D** PWX

**35**

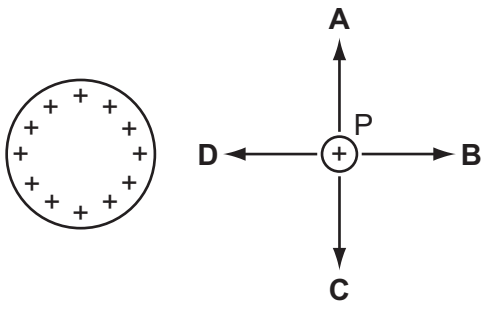

A small positive charge, P, is positioned close to a positively charged sphere.

What is the direction of the electrostatic force on P?

**36**

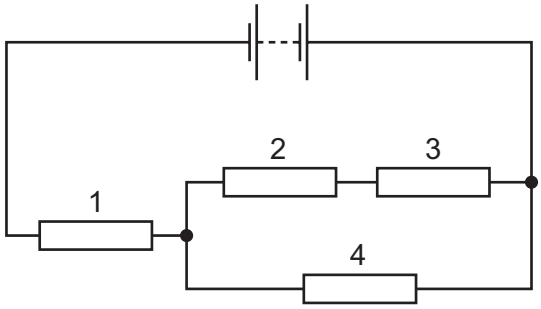

The diagram shows four resistors of equal resistance connected to a battery.

In which resistor does the current have the largest value?

**A** 1 **B** 2 **C** 3 **D** 4

**37** A mobile phone (cell phone) takes 4.0 hours to recharge from a 5.0 V power supply.

The current is 0.25 A.

How much electrical energy is taken from the power supply?

**A** 5.0 J **B** 300 J **C** 720 J **D** 18 000 J

**38** How does a student determine if a material is magnetic?

**A** Find out if the material is a metal or a non-metal.

**B** Find out if the material is a conductor or an insulator.

**C** Find out if the material can be given an electric charge.

**D** Find out if the material affects the direction in which a compass needle points.

© UCLES 2015

**39** Which particles are present in the oxygen nuclide $^{17}_{8}O$?

| | neutrons | protons |
|---|---|---|
| **A** | 8 | 9 |
| **B** | 9 | 17 |
| **C** | 9 | 8 |
| **D** | 17 | 8 |

**40** How do the ionising abilities of beta-particles and gamma-rays compare with the ionising ability of alpha-particles?

| | beta-particles | gamma-rays |
|---|---|---|
| **A** | less | less |
| **B** | less | more |
| **C** | more | less |
| **D** | more | more |

© UCLES 2015

# DATA SHEET
## The Periodic Table of the Elements

| Group I | Group II | | | | | | | | | | | Group III | Group IV | Group V | Group VI | Group VII | Group 0 |
|---|---|---|---|---|---|---|---|---|---|---|---|---|---|---|---|---|---|
| | | | | | | | 1 **H** Hydrogen 1 | | | | | | | | | | 4 **He** Helium 2 |
| 7 **Li** Lithium 3 | 9 **Be** Beryllium 4 | | | | | | | | | | | 11 **B** Boron 5 | 12 **C** Carbon 6 | 14 **N** Nitrogen 7 | 16 **O** Oxygen 8 | 19 **F** Fluorine 9 | 20 **Ne** Neon 10 |
| 23 **Na** Sodium 11 | 24 **Mg** Magnesium 12 | | | | | | | | | | | 27 **Al** Aluminium 13 | 28 **Si** Silicon 14 | 31 **P** Phosphorus 15 | 32 **S** Sulfur 16 | 35.5 **Cl** Chlorine 17 | 40 **Ar** Argon 18 |
| 39 **K** Potassium 19 | 40 **Ca** Calcium 20 | 45 **Sc** Scandium 21 | 48 **Ti** Titanium 22 | 51 **V** Vanadium 23 | 52 **Cr** Chromium 24 | 55 **Mn** Manganese 25 | 56 **Fe** Iron 26 | 59 **Co** Cobalt 27 | 59 **Ni** Nickel 28 | 64 **Cu** Copper 29 | 65 **Zn** Zinc 30 | 70 **Ga** Gallium 31 | 73 **Ge** Germanium 32 | 75 **As** Arsenic 33 | 79 **Se** Selenium 34 | 80 **Br** Bromine 35 | 84 **Kr** Krypton 36 |
| 85 **Rb** Rubidium 37 | 88 **Sr** Strontium 38 | 89 **Y** Yttrium 39 | 91 **Zr** Zirconium 40 | 93 **Nb** Niobium 41 | 96 **Mo** Molybdenum 42 | **Tc** Technetium 43 | 101 **Ru** Ruthenium 44 | 103 **Rh** Rhodium 45 | 106 **Pd** Palladium 46 | 108 **Ag** Silver 47 | 112 **Cd** Cadmium 48 | 115 **In** Indium 49 | 119 **Sn** Tin 50 | 122 **Sb** Antimony 51 | 128 **Te** Tellurium 52 | 127 **I** Iodine 53 | 131 **Xe** Xenon 54 |
| 133 **Cs** Caesium 55 | 137 **Ba** Barium 56 | 139 **La** Lanthanum 57 * | 178 **Hf** Hafnium 72 | 181 **Ta** Tantalum 73 | 184 **W** Tungsten 74 | 186 **Re** Rhenium 75 | 190 **Os** Osmium 76 | 192 **Ir** Iridium 77 | 195 **Pt** Platinum 78 | 197 **Au** Gold 79 | 201 **Hg** Mercury 80 | 204 **Tl** Thallium 81 | 207 **Pb** Lead 82 | 209 **Bi** Bismuth 83 | **Po** Polonium 84 | **At** Astatine 85 | **Rn** Radon 86 |
| **Fr** Francium 87 | 226 **Ra** Radium 88 | 227 **Ac** Actinium 89 † | | | | | | | | | | | | | | | |

| | | | | | | | | | | | | | |
|---|---|---|---|---|---|---|---|---|---|---|---|---|---|
| 140 **Ce** Cerium 58 | 141 **Pr** Praseodymium 59 | 144 **Nd** Neodymium 60 | **Pm** Promethium 61 | 150 **Sm** Samarium 62 | 152 **Eu** Europium 63 | 157 **Gd** Gadolinium 64 | 159 **Tb** Terbium 65 | 162 **Dy** Dysprosium 66 | 165 **Ho** Holmium 67 | 167 **Er** Erbium 68 | 169 **Tm** Thulium 69 | 173 **Yb** Ytterbium 70 | 175 **Lu** Lutetium 71 |
| 232 **Th** Thorium 90 | **Pa** Protactinium 91 | 238 **U** Uranium 92 | **Np** Neptunium 93 | **Pu** Plutonium 94 | **Am** Americium 95 | **Cm** Curium 96 | **Bk** Berkelium 97 | **Cf** Californium 98 | **Es** Einsteinium 99 | **Fm** Fermium 100 | **Md** Mendelevium 101 | **No** Nobelium 102 | **Lr** Lawrencium 103 |

*58-71 Lanthanoid series
†90-103 Actinoid series

Key

| a | |
|---|---|
| **X** | a = relative atomic mass |
| | **X** = atomic symbol |
| b | b = proton (atomic) number |

The volume of one mole of any gas is 24 $dm^3$ at room temperature and pressure (r.t.p.).

To avoid the issue of disclosure of answer-related information to candidates, all copyright acknowledgements are reproduced online in the Cambridge International Examinations Copyright Acknowledgements Booklet. This is produced for each series of examinations and is freely available to download at www.cie.org.uk after the live examination series.