Cambridge International Examinations
Cambridge Ordinary Level

COMBINED SCIENCE **5129/12**

Paper 1 Multiple Choice **May/June 2015**

1 hour

Additional Materials: Multiple Choice Answer Sheet
Soft clean eraser
Soft pencil (type B or HB is recommended)

READ THESE INSTRUCTIONS FIRST

Write in soft pencil.
Do not use staples, paper clips, glue or correction fluid.
Write your name, Centre number and candidate number on the Answer Sheet in the spaces provided unless this has been done for you.
DO **NOT** WRITE IN ANY BARCODES.

There are **forty** questions on this paper. Answer **all** questions. For each question there are four possible answers **A**, **B**, **C** and **D**.
Choose the **one** you consider correct and record your choice in **soft pencil** on the separate Answer Sheet.

Read the instructions on the Answer Sheet very carefully.

Each correct answer will score one mark. A mark will not be deducted for a wrong answer.
Any rough working should be done in this booklet.
A copy of the Periodic Table is printed on page 16.
Electronic calculators may be used.

This document consists of **16** printed pages.

© UCLES 2015

1

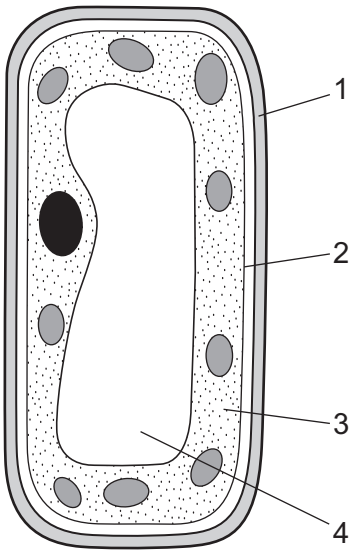

The diagram shows a plant cell.

Which structures are the cell membrane, cell wall and cytoplasm?

	cell membrane	cell wall	cytoplasm
A	1	2	3
B	1	2	4
C	2	1	3
D	2	1	4

2 By which process does oxygen move into the blood from an alveolus?

A diffusion down a concentration gradient

B diffusion up a concentration gradient

C osmosis down a concentration gradient

D osmosis up a concentration gradient

3 What is a function of enzymes in a seed during germination?

A to break down insoluble food into soluble substances

B to increase the rate of photosynthesis

C to increase water absorption

D to make starch for storage

© UCLES 2015

4 Where do carbon dioxide and water enter a plant?

	carbon dioxide	water
A	chloroplast	vacuole
B	chloroplast	root hair cell
C	stomata	vacuole
D	stomata	root hair cell

5 A student was studying animal nutrition.

He wrote down descriptions of some processes that take place.

1 break down of food into smaller pieces to increase the surface area

2 contraction of the circular and longitudinal muscles in the gut wall

3 movement of digested food products across the small intestine wall

4 production of enzymes for the chemical breakdown of food

Which two describe the processes of chewing and peristalsis?

A 1 and 2 **B** 1 and 4 **C** 2 and 3 **D** 3 and 4

6

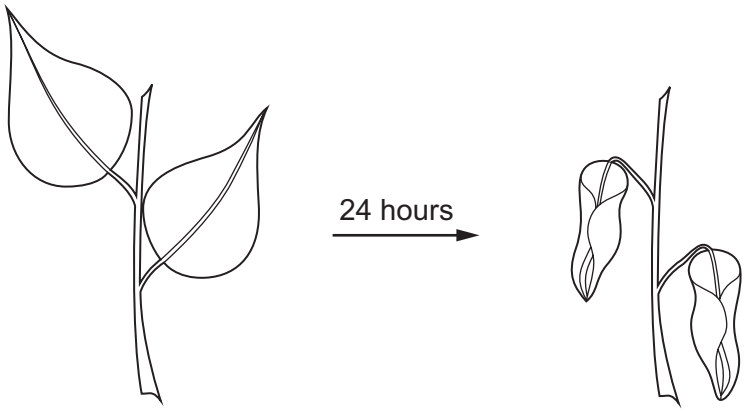

The diagram shows a plant before and after a period of 24 hours.

before after

Which row best explains what has happened during the 24 hours?

	stomata	water vapour
A	closed	lost
B	closed	retained
C	open	lost
D	open	retained

7

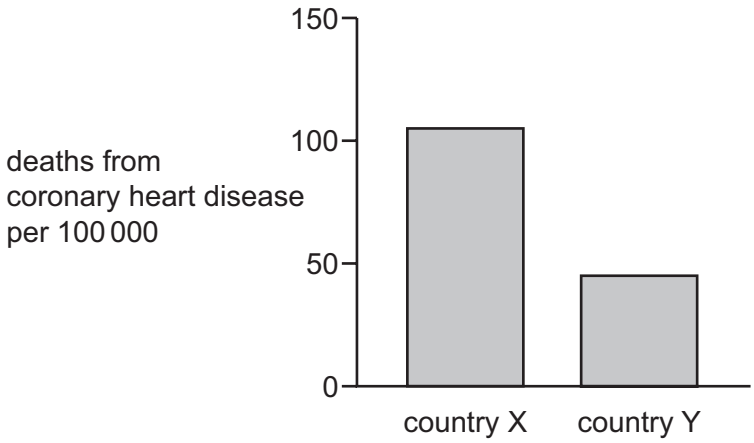

The graph shows the death rates from coronary heart disease in two different countries.

What could be an explanation for the difference between the two countries?

A Fewer people in country X are obese.

B People in country X eat more saturated fat.

C People in country Y smoke more.

D People in country Y take less exercise.

8 Which row describes aerobic respiration?

	requires oxygen	amount of energy released
A	no	large
B	no	small
C	yes	large
D	yes	small

© UCLES 2015

9 The body cannot store amino acids.

Which flow chart correctly shows what happens to excess amino acids in the body?

A	amino acids in the blood	→	broken down in kidney	→	become urea in the urine	→	travel to liver	→	become urea in the blood
B	amino acids in the blood	→	broken down in kidney	→	become urea in the blood	→	travel to liver	→	become urea in the urine
C	amino acids in the blood	→	broken down in liver	→	become urea in the urine	→	travel to kidney	→	become urea in the blood
D	amino acids in the blood	→	broken down in liver	→	become urea in the blood	→	travel to kidney	→	become urea in the urine

10 Some statements about substances in the body are listed.

1 They are carried by the blood.

2 They are catalysts.

3 They are chemical messengers.

4 They can be reused.

Which statements are correct for hormones?

A 1, 2 and 3 **B** 1, 2 and 4 **C** 1 and 2 only **D** 1 and 3 only

11 Which effect is **not** a result of alcohol abuse?

A addiction

B increased reaction times

C increased self-control

D severe withdrawal symptoms

12

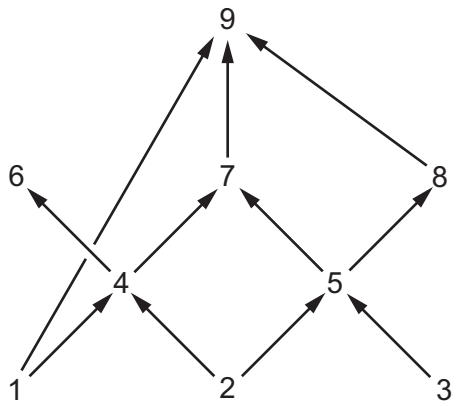

The diagram represents nine organisms in a food web.

Which of the organisms is a producer and which is a carnivore?

	producer	carnivore
A	1	4
B	2	6
C	9	1
D	9	8

13 Which factors can affect a woman's menstrual cycle?

	age	blood group	diet	stress
A	✓	✓	✗	✓
B	✓	✗	✓	✓
C	✓	✗	✓	✗
D	✗	✓	✗	✓

key
✓ = can affect
✗ = cannot affect

14

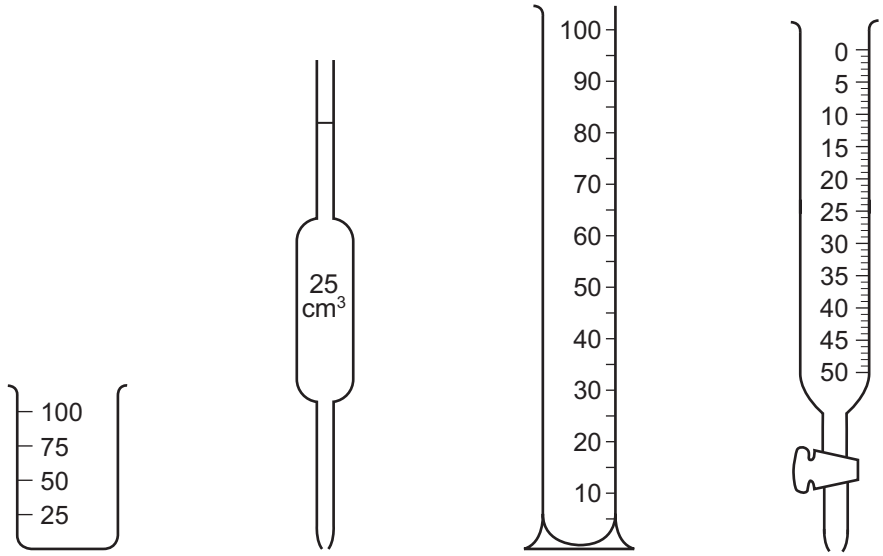

Which piece of apparatus would be most suitable to measure accurately the volume of acid needed to neutralise 25.0 cm^3 of an alkali?

A **B** **C** **D**

15 Which statement correctly describes isotopes of an element?

A atoms with the same number of electrons but different number of protons

B atoms with the same number of neutrons but different numbers of protons

C atoms with the same number of protons but different numbers of electrons

D atoms with the same number of protons but different numbers of neutrons

16 Magnesium chloride, $MgCl_2$, is an ionic compound.

In terms of atoms and electrons, which statement correctly describes the formation of the ionic bonds in this compound?

A A magnesium atom gains two electrons and two chlorine atoms each gain an electron.

B A magnesium atom gains two electrons and two chlorine atoms each lose an electron.

C A magnesium atom loses two electrons and two chlorine atoms each gain an electron.

D A magnesium atom loses two electrons and two chlorine atoms each lose an electron.

17 Element X and element Y combine to form a covalent compound.

Atoms of element X have four outer electrons.

Atoms of element Y have six outer electrons.

Which dot-and-cross diagram for the compound of X and Y is correct?

A

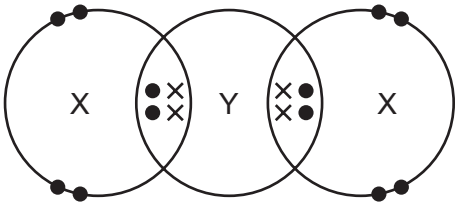

B

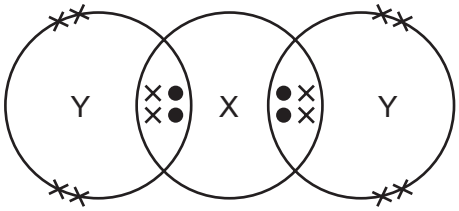

C

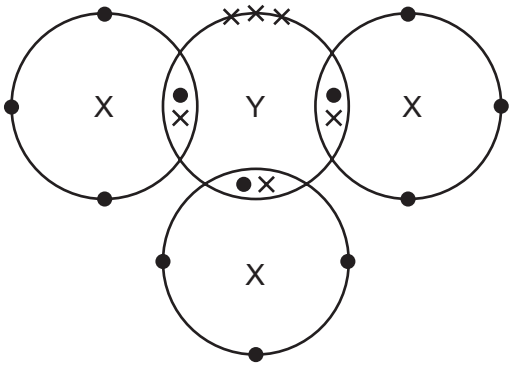

D

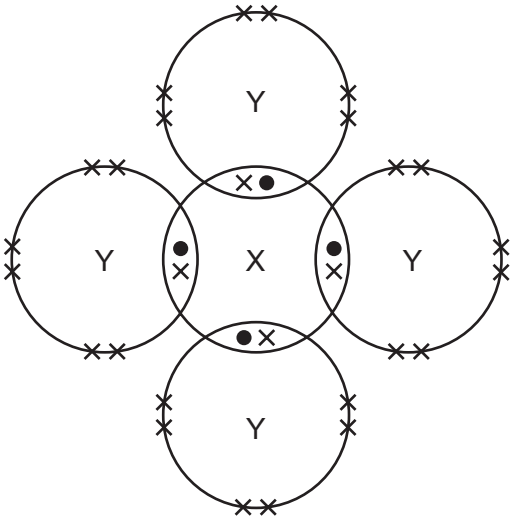

18 Information about some chemical elements is given below.

element	symbol	metal or non-metal	group in Periodic Table
rubidium	Rb	metal	I
indium	In	metal	III
sulfur	S	non-metal	VI
iodine	I	non-metal	VII

Which formula is **not** correct?

A In_2S_3 **B** InI_3 **C** RbI **D** RbS_2

19 P, Q, R and S are four different solutions.

P reacts with sodium hydroxide to form a salt and water.

Q reacts with hydrochloric acid to form a salt and water.

R reacts with ammonium chloride to form ammonia.

S reacts with potassium carbonate to form carbon dioxide.

Which row is correct?

	acids	bases
A	P, R and S	Q
B	P and R	Q and S
C	P and S	Q and R
D	Q and R	P and S

20 Four elements in Group VII of the Periodic Table are shown.

chlorine bromine iodine astatine

Which row describes the properties of astatine?

	state at r.t.p.	colour of vapour
A	gas	dark
B	liquid	pale
C	solid	dark
D	solid	pale

21 P, Q, R and S are four metals.

Results of some experiments are as follows.

- P reacts slowly with dilute hydrochloric acid to produce hydrogen.
- Q reacts very vigorously with water to produce hydrogen.
- R does not react with dilute hydrochloric acid.
- S reacts violently with water, producing flames.

What are P, Q, R and S?

	P	Q	R	S
A	copper	potassium	copper	magnesium
B	copper	potassium	zinc	magnesium
C	iron	sodium	copper	potassium
D	iron	sodium	zinc	potassium

22 Garden tools are often galvanised to prevent the steel from rusting.

Galvanising involves coating the steel by dipping it in a molten metal.

Which metal is used?

A chromium

B lead

C tin

D zinc

23 Argon, neon, nitrogen and oxygen are all present in air.

What is the order of volume composition (%) of these gases in the atmosphere?

	highest % →			lowest %
A	nitrogen	argon	oxygen	neon
B	nitrogen	oxygen	argon	neon
C	oxygen	neon	nitrogen	argon
D	oxygen	nitrogen	neon	argon

© UCLES 2015

24 Which statement about hydrogen is **not** correct?

A It gives a loud squeaky pop with a glowing splint.

B It is formed when sodium metal reacts with cold water.

C It is manufactured by cracking of an alkane.

D It is used to make ammonia.

25 A student suggested the following four statements about the members of a homologous series.

1 They have similar chemical properties.

2 They have the same melting points.

3 Their molecules all contain at least two carbon atoms.

4 They can be represented by the same general formula.

Which statements are correct?

A 1 and 3 **B** 1 and 4 **C** 2 and 3 **D** 3 and 4

26 Which diagram represents a molecule of an alkane?

A

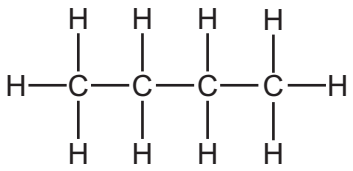

B

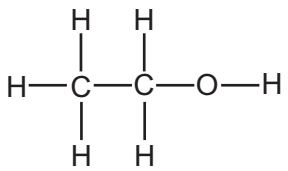

C

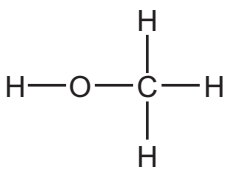

D

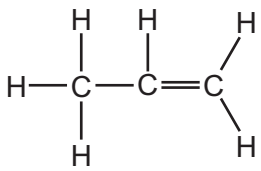

27

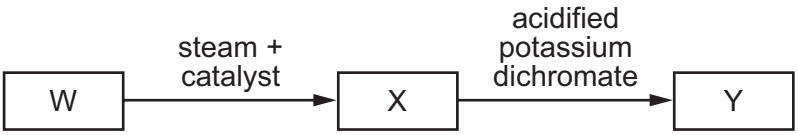

The diagram shows a reaction scheme.

The formulae of W is C_2H_4.

Which compounds do W, X and Y represent?

	W	X	Y
A	ethane	ethanol	ethanoic acid
B	ethane	ethene	ethanol
C	ethene	ethanoic acid	ethanol
D	ethene	ethanol	ethanoic acid

28 What **cannot** be affected by the application of a force to an object at rest?

A acceleration

B direction of movement

C mass

D speed

29 The gravitational field strength on the Moon is about a sixth of that on the surface of the Earth. On Earth, an astronaut weighs 900 N and the gravitational field strength is 10 N / kg.

What is the astronaut's mass on the Moon?

A 15 kg **B** 90 kg **C** 150 N **D** 900 N

30 A student adds different loads to the end of a spring. She measures the extension in each case and plots a graph of extension against load.

Which graph is correct?

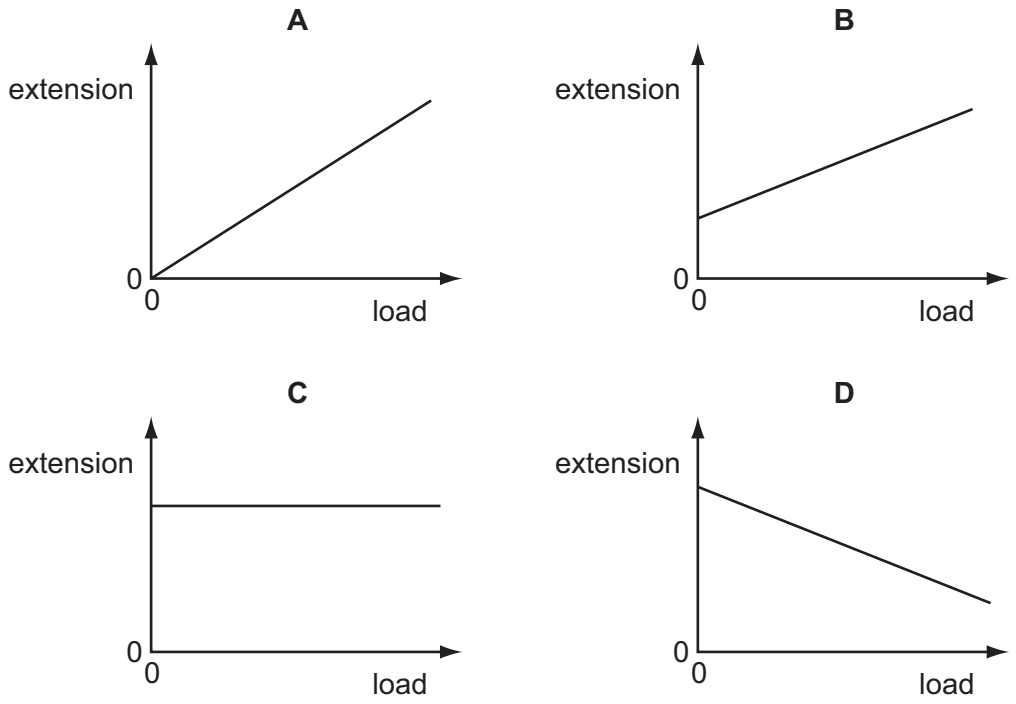

31 A crane lifts a concrete block, whose weight is 60 000 N, to a height of 20 m in 30 s.

What useful power is achieved by the crane?

A 100 W **B** 4000 W **C** 40 000 W **D** 90 000 W

32 A metal can containing hot water cools more quickly if its outer wall is painted dull black, rather than shiny white.

This is because black surfaces are better than white surfaces at

A absorbing radiation.

B conducting.

C convecting.

D emitting radiation.

33

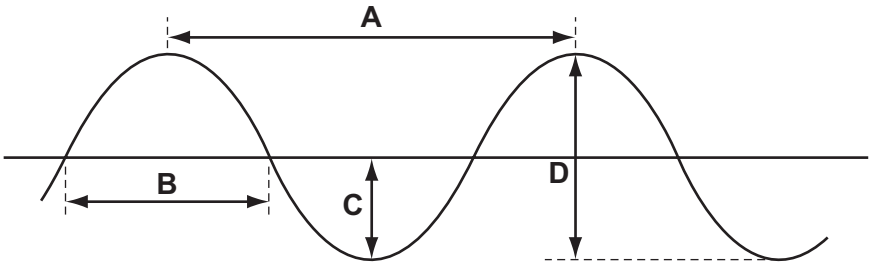

The diagram shows the cross-section of a water wave.

Which arrow shows the amplitude of the wave?

34

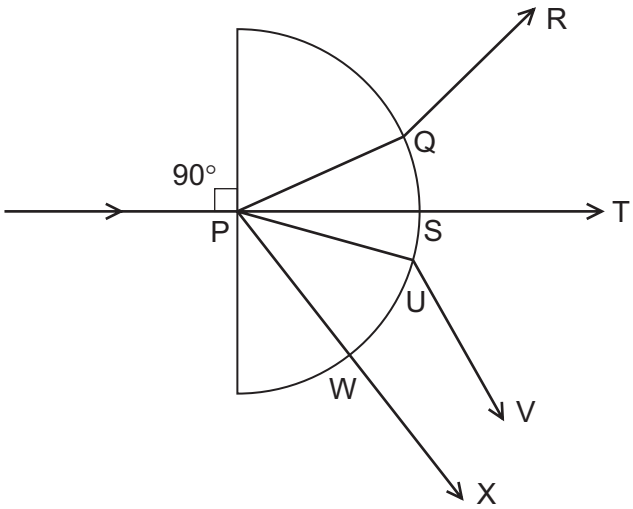

A ray of light enters a semicircular glass block at P as shown.

Which path is taken by the ray?

A PQR

B PST

C PUV

D PWX

35

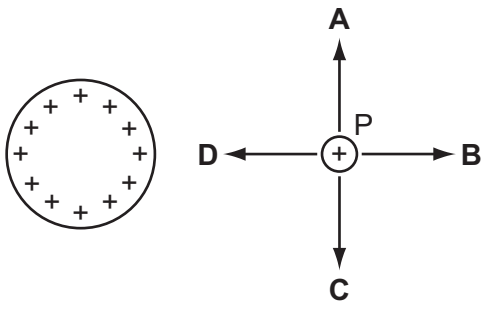

A small positive charge, P, is positioned close to a positively charged sphere.

What is the direction of the electrostatic force on P?

36

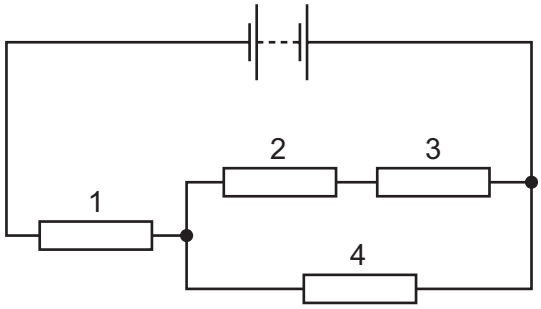

The diagram shows four resistors of equal resistance connected to a battery.

In which resistor does the current have the largest value?

A 1 **B** 2 **C** 3 **D** 4

37 A mobile phone (cell phone) takes 4.0 hours to recharge from a 5.0 V power supply.

The current is 0.25 A.

How much electrical energy is taken from the power supply?

A 5.0 J **B** 300 J **C** 720 J **D** 18 000 J

38 How does a student determine if a material is magnetic?

A Find out if the material is a metal or a non-metal.

B Find out if the material is a conductor or an insulator.

C Find out if the material can be given an electric charge.

D Find out if the material affects the direction in which a compass needle points.

© UCLES 2015

39 Which particles are present in the oxygen nuclide $^{17}_{8}O$?

	neutrons	protons
A	8	9
B	9	17
C	9	8
D	17	8

40 How do the ionising abilities of beta-particles and gamma-rays compare with the ionising ability of alpha-particles?

	beta-particles	gamma-rays
A	less	less
B	less	more
C	more	less
D	more	more

© UCLES 2015

DATA SHEET
The Periodic Table of the Elements

Group I	Group II											Group III	Group IV	Group V	Group VI	Group VII	Group 0
							1 **H** Hydrogen 1										4 **He** Helium 2
7 **Li** Lithium 3	9 **Be** Beryllium 4											11 **B** Boron 5	12 **C** Carbon 6	14 **N** Nitrogen 7	16 **O** Oxygen 8	19 **F** Fluorine 9	20 **Ne** Neon 10
23 **Na** Sodium 11	24 **Mg** Magnesium 12											27 **Al** Aluminium 13	28 **Si** Silicon 14	31 **P** Phosphorus 15	32 **S** Sulfur 16	35.5 **Cl** Chlorine 17	40 **Ar** Argon 18
39 **K** Potassium 19	40 **Ca** Calcium 20	45 **Sc** Scandium 21	48 **Ti** Titanium 22	51 **V** Vanadium 23	52 **Cr** Chromium 24	55 **Mn** Manganese 25	56 **Fe** Iron 26	59 **Co** Cobalt 27	59 **Ni** Nickel 28	64 **Cu** Copper 29	65 **Zn** Zinc 30	70 **Ga** Gallium 31	73 **Ge** Germanium 32	75 **As** Arsenic 33	79 **Se** Selenium 34	80 **Br** Bromine 35	84 **Kr** Krypton 36
85 **Rb** Rubidium 37	88 **Sr** Strontium 38	89 **Y** Yttrium 39	91 **Zr** Zirconium 40	93 **Nb** Niobium 41	96 **Mo** Molybdenum 42	**Tc** Technetium 43	101 **Ru** Ruthenium 44	103 **Rh** Rhodium 45	106 **Pd** Palladium 46	108 **Ag** Silver 47	112 **Cd** Cadmium 48	115 **In** Indium 49	119 **Sn** Tin 50	122 **Sb** Antimony 51	128 **Te** Tellurium 52	127 **I** Iodine 53	131 **Xe** Xenon 54
133 **Cs** Caesium 55	137 **Ba** Barium 56	139 **La** Lanthanum 57 *	178 **Hf** Hafnium 72	181 **Ta** Tantalum 73	184 **W** Tungsten 74	186 **Re** Rhenium 75	190 **Os** Osmium 76	192 **Ir** Iridium 77	195 **Pt** Platinum 78	197 **Au** Gold 79	201 **Hg** Mercury 80	204 **Tl** Thallium 81	207 **Pb** Lead 82	209 **Bi** Bismuth 83	**Po** Polonium 84	**At** Astatine 85	**Rn** Radon 86
Fr Francium 87	226 **Ra** Radium 88	227 **Ac** Actinium 89 †															

140 **Ce** Cerium 58	141 **Pr** Praseodymium 59	144 **Nd** Neodymium 60	**Pm** Promethium 61	150 **Sm** Samarium 62	152 **Eu** Europium 63	157 **Gd** Gadolinium 64	159 **Tb** Terbium 65	162 **Dy** Dysprosium 66	165 **Ho** Holmium 67	167 **Er** Erbium 68	169 **Tm** Thulium 69	173 **Yb** Ytterbium 70	175 **Lu** Lutetium 71
232 **Th** Thorium 90	**Pa** Protactinium 91	238 **U** Uranium 92	**Np** Neptunium 93	**Pu** Plutonium 94	**Am** Americium 95	**Cm** Curium 96	**Bk** Berkelium 97	**Cf** Californium 98	**Es** Einsteinium 99	**Fm** Fermium 100	**Md** Mendelevium 101	**No** Nobelium 102	**Lr** Lawrencium 103

*58-71 Lanthanoid series
†90-103 Actinoid series

Key

a
X
b

a = relative atomic mass
X = atomic symbol
b = proton (atomic) number

The volume of one mole of any gas is 24 dm^3 at room temperature and pressure (r.t.p.).

To avoid the issue of disclosure of answer-related information to candidates, all copyright acknowledgements are reproduced online in the Cambridge International Examinations Copyright Acknowledgements Booklet. This is produced for each series of examinations and is freely available to download at www.cie.org.uk after the live examination series.