Cambridge Assessment International Education
Cambridge Pre-U Certificate

GEOGRAPHY (PRINCIPAL) **9768/04**

Paper 4 Research Topic **May/June 2019**

INSERT **1 hour 30 minutes**

READ THESE INSTRUCTIONS FIRST

This Insert contains all the Figures referred to in the Question Paper.

This syllabus is regulated for use in England, Wales and Northern Ireland as a Cambridge International Level 3 Pre-U Certificate.

This document consists of **10** printed pages and **6** blank pages.

DC (ST/CT) 166898/5
© UCLES 2019

Cambridge Assessment International Education

[Turn over

Fig. 1.1 for Question 1

Temperature throughout a 24 hour period for a location in an urban area and a location in the surrounding rural area

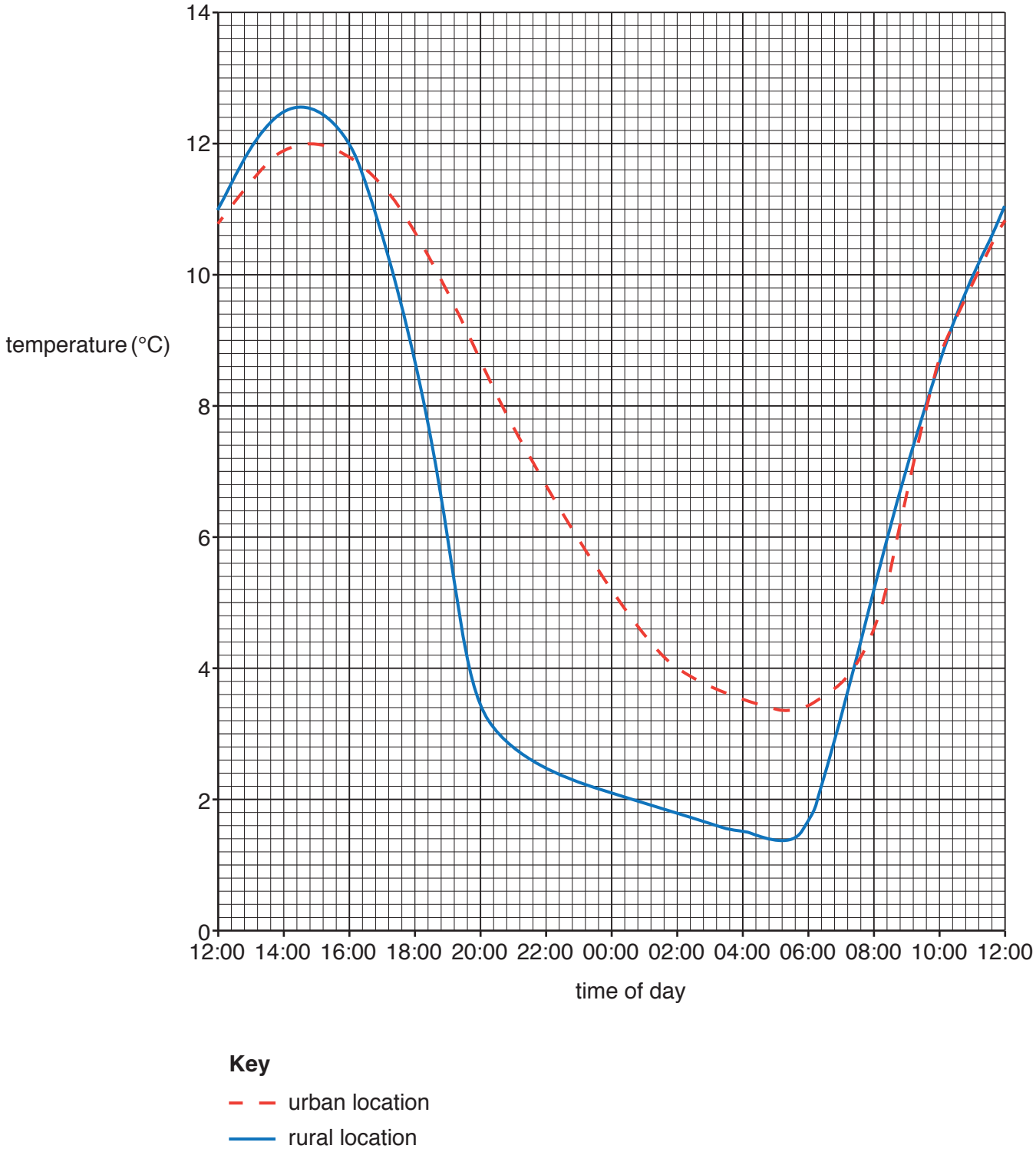

Fig. 1.2 for Question 1

Mean annual rainfall for selected weather stations in and around London, UK

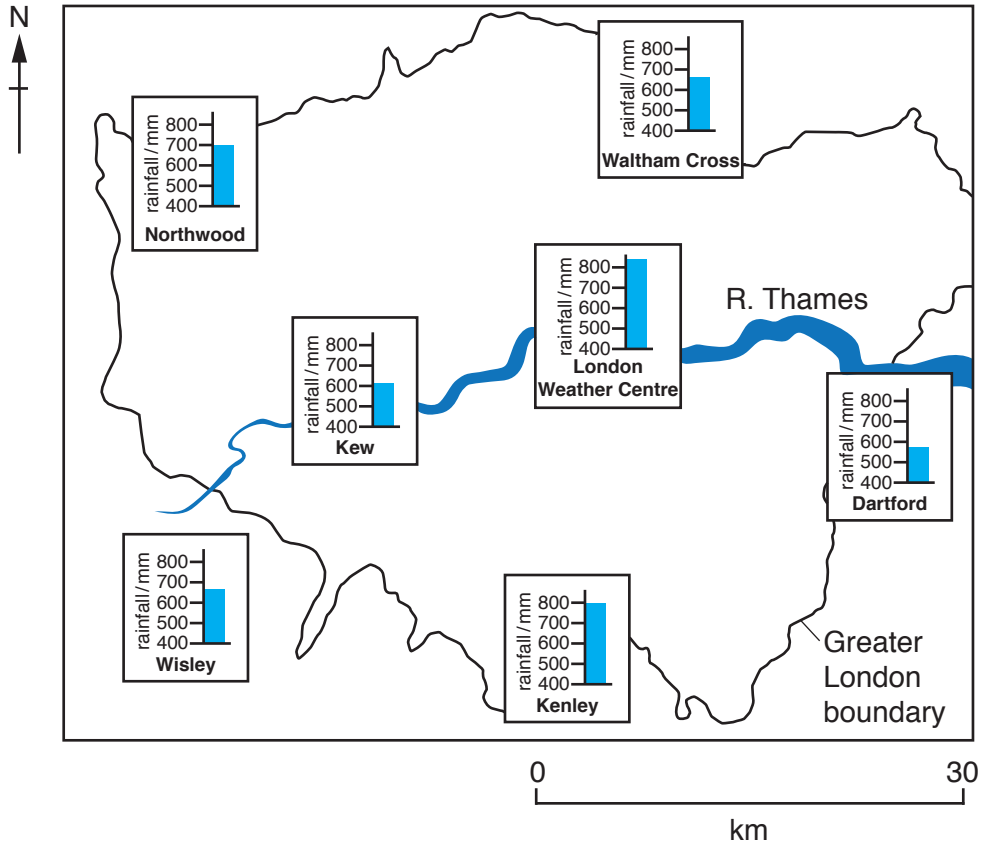

Fig. 1.3 for Question 1

Mean annual temperature for selected weather stations in and around London, UK

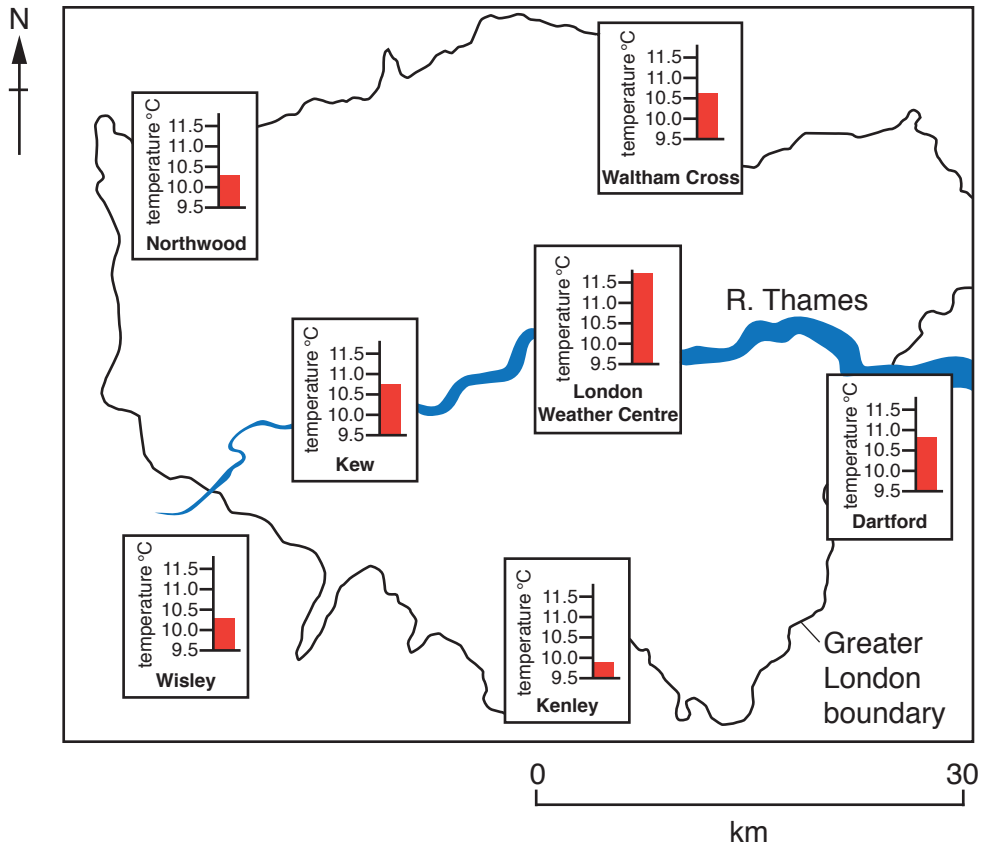

Fig. 2.1 for Question 2

Relative humidity at 06:00 and 15:00 in a forested area and a cleared area next to a stream

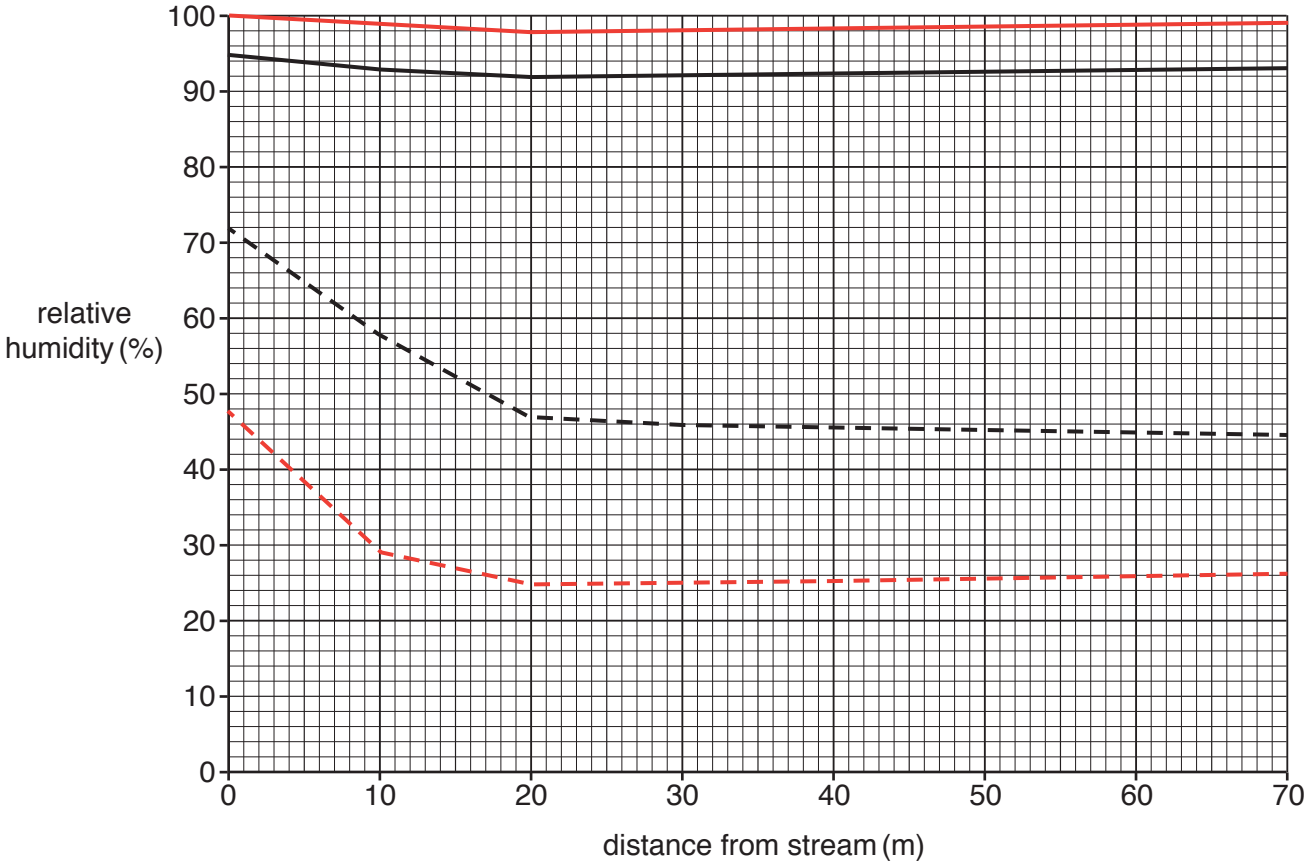

Key

forested area 06:00

forested area 15:00

cleared area 06:00

cleared area 15:00

BLANK PAGE

Fig. 5.1 for Question 5

Index of Multiple Deprivation (IMD) for census areas in North Somerset, England, for selected years from 2000 to 2015

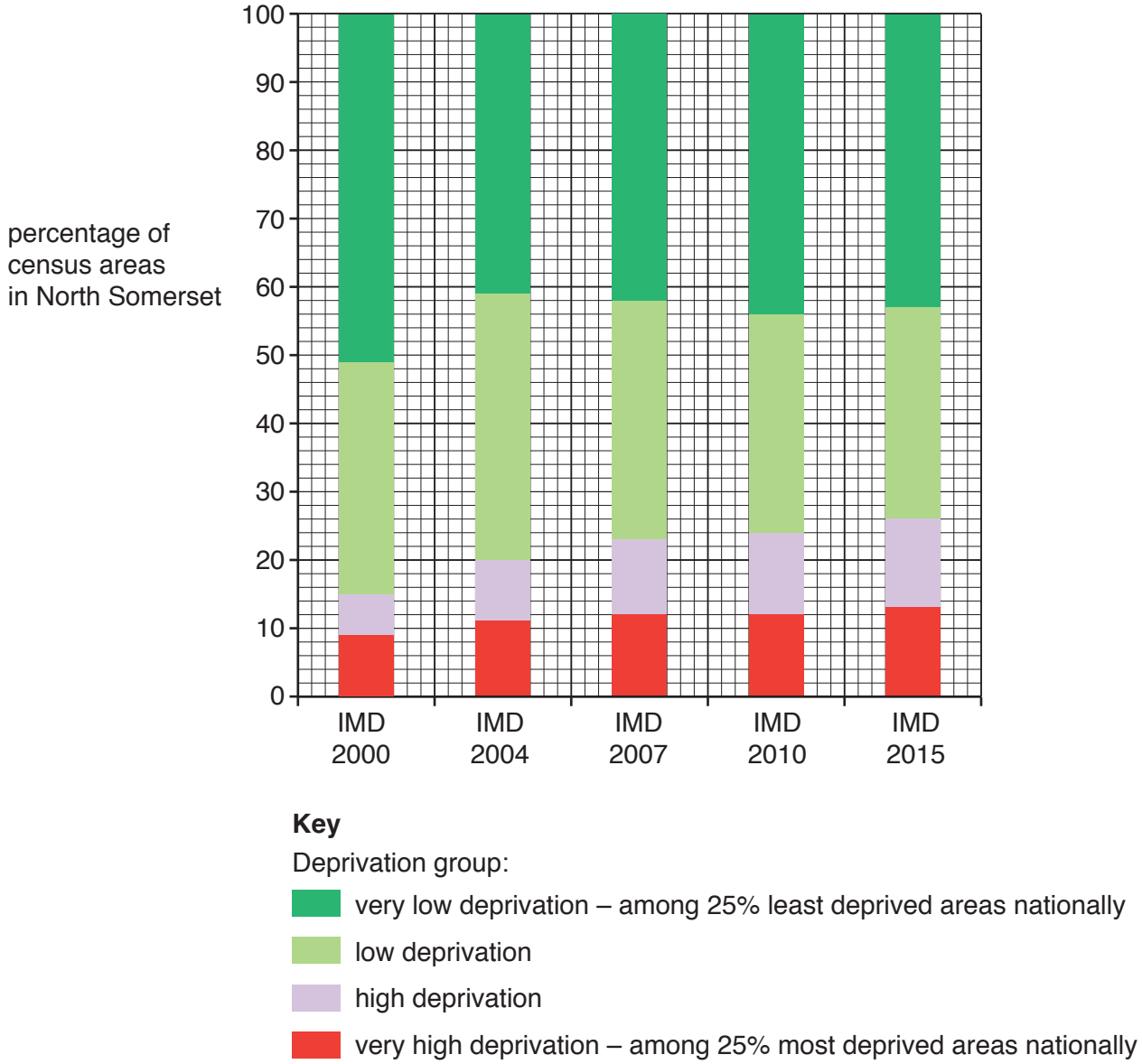

Fig. 5.2 for Question 5

Income deprivation in North Somerset, England, 2015

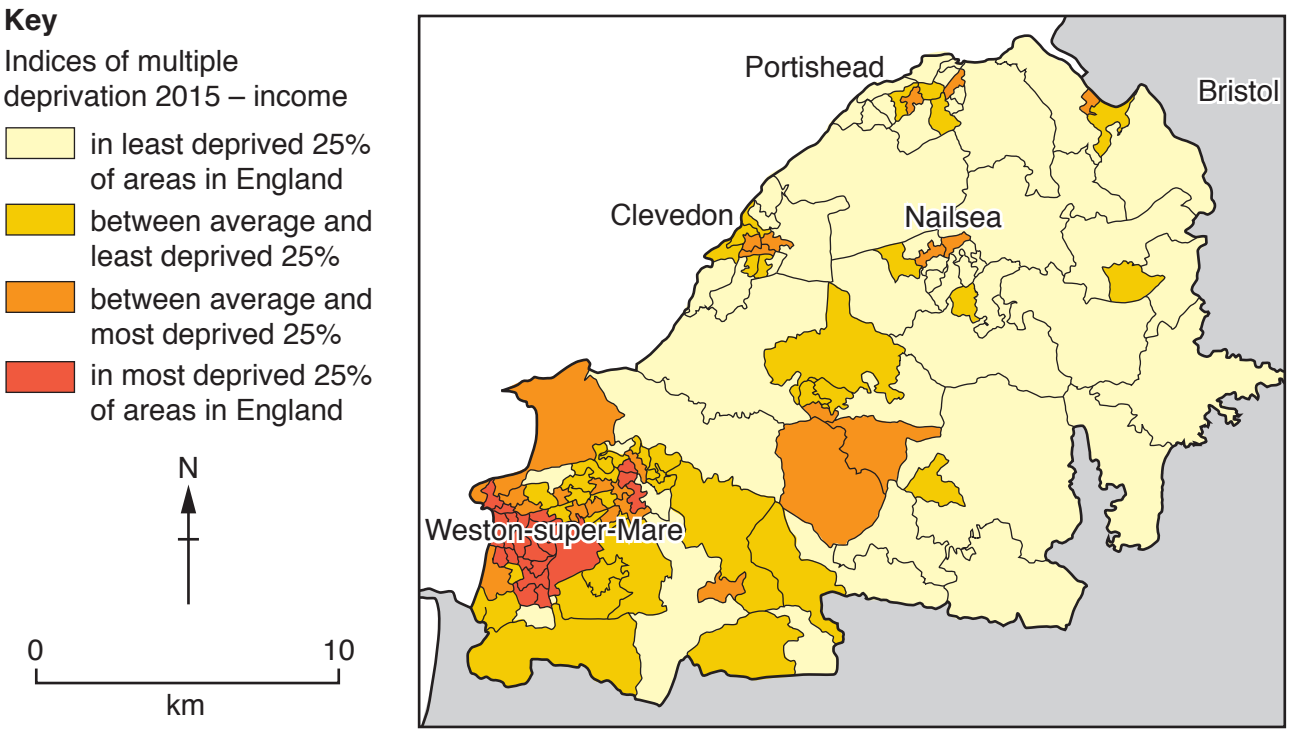

Fig. 5.3 for Question 5

Crime deprivation in North Somerset, England, 2015

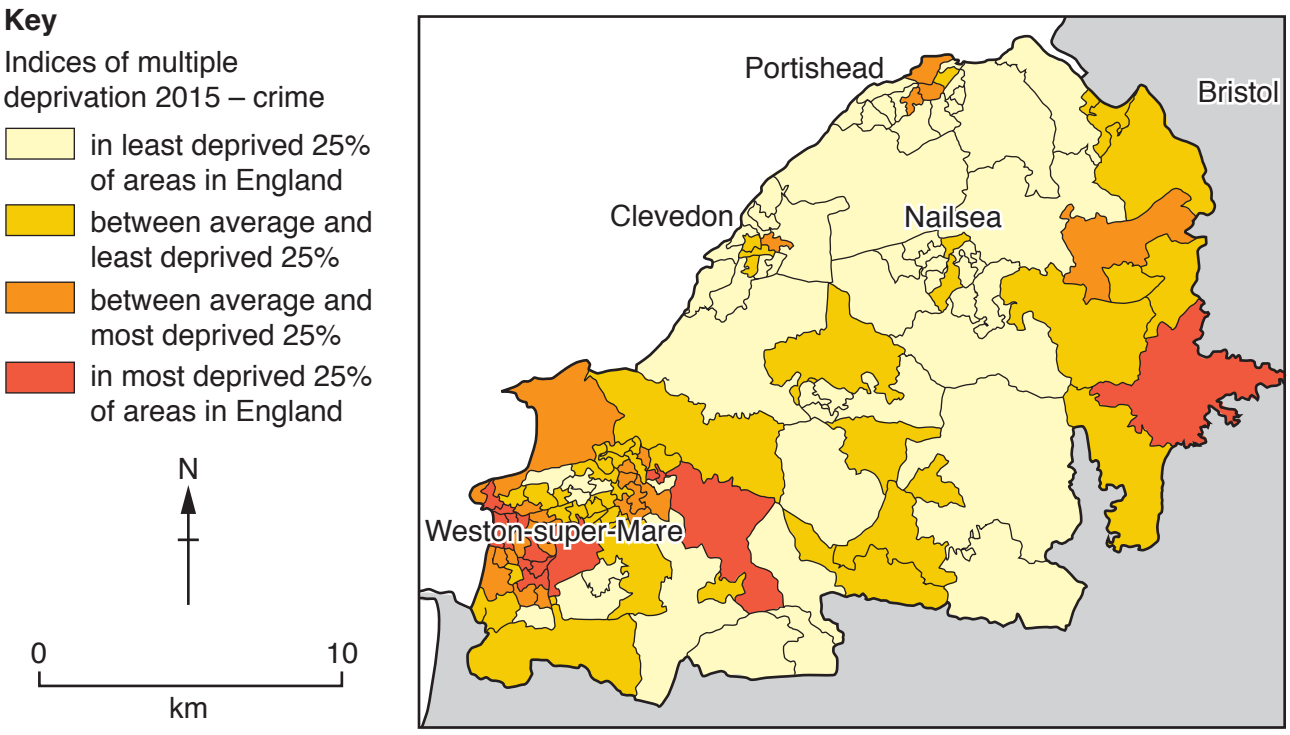

Fig. 6.1 for Question 6

Number of households by income group for rural and urban settlements in India, 2005

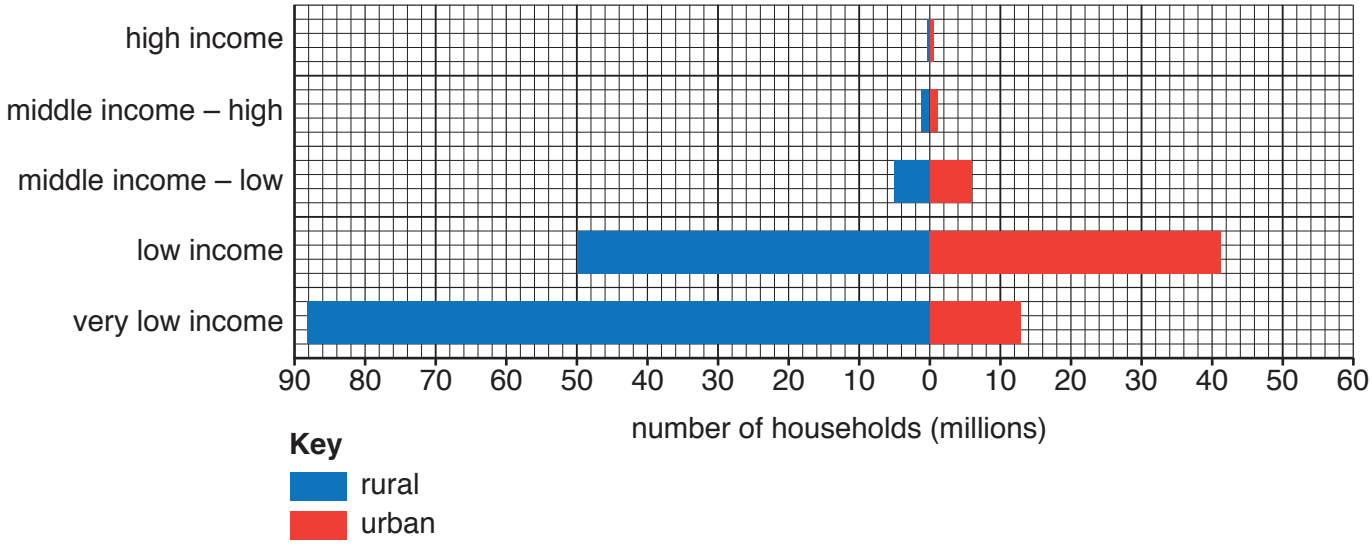

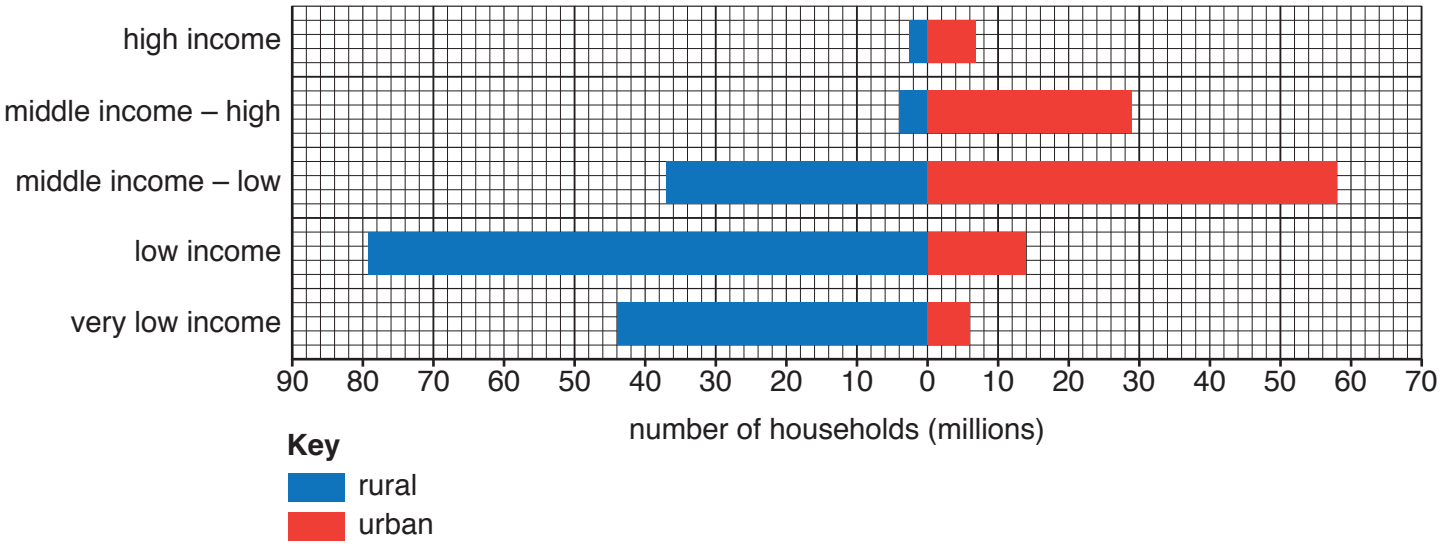

Fig. 6.2 for Question 6

Predicted number of households by income group for rural and urban settlements in India, 2025

© UCLES 2019

BLANK PAGE

Fig. 9.1 for Question 9

The condition of coral reefs in Mexico, Belize and Honduras, 2008 to 2012

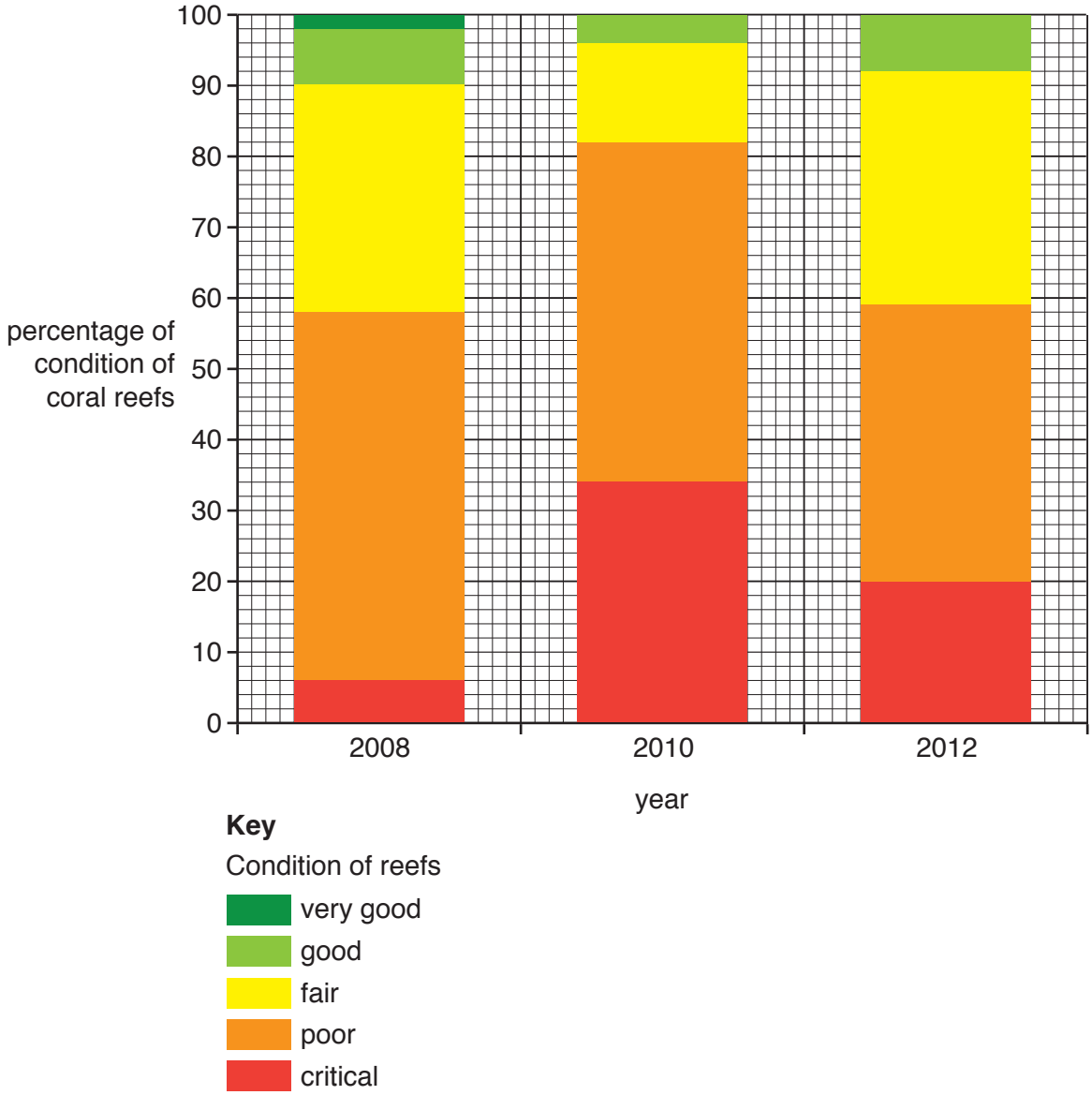

Fig. 9.2 for Question 9

Percentage change in the Reef Health Index (RHI) for selected coral reefs in Mexico, Belize and Honduras, 2006 to 2012

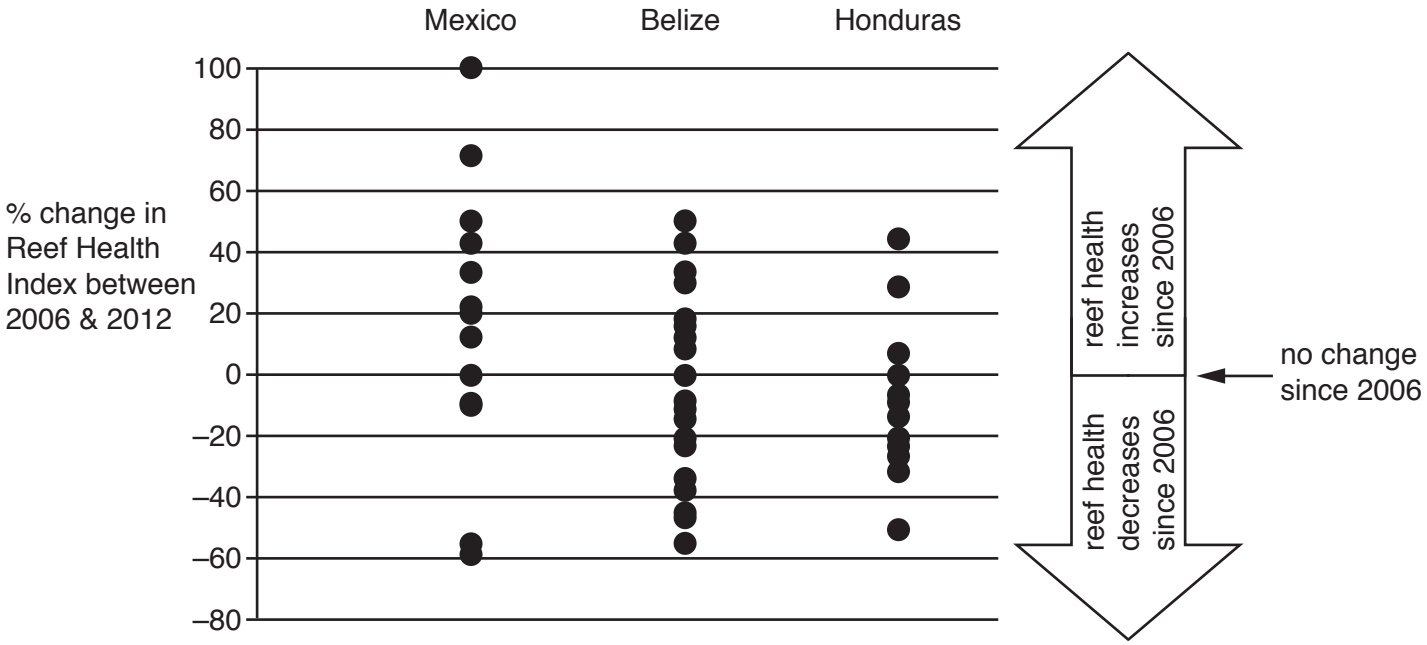

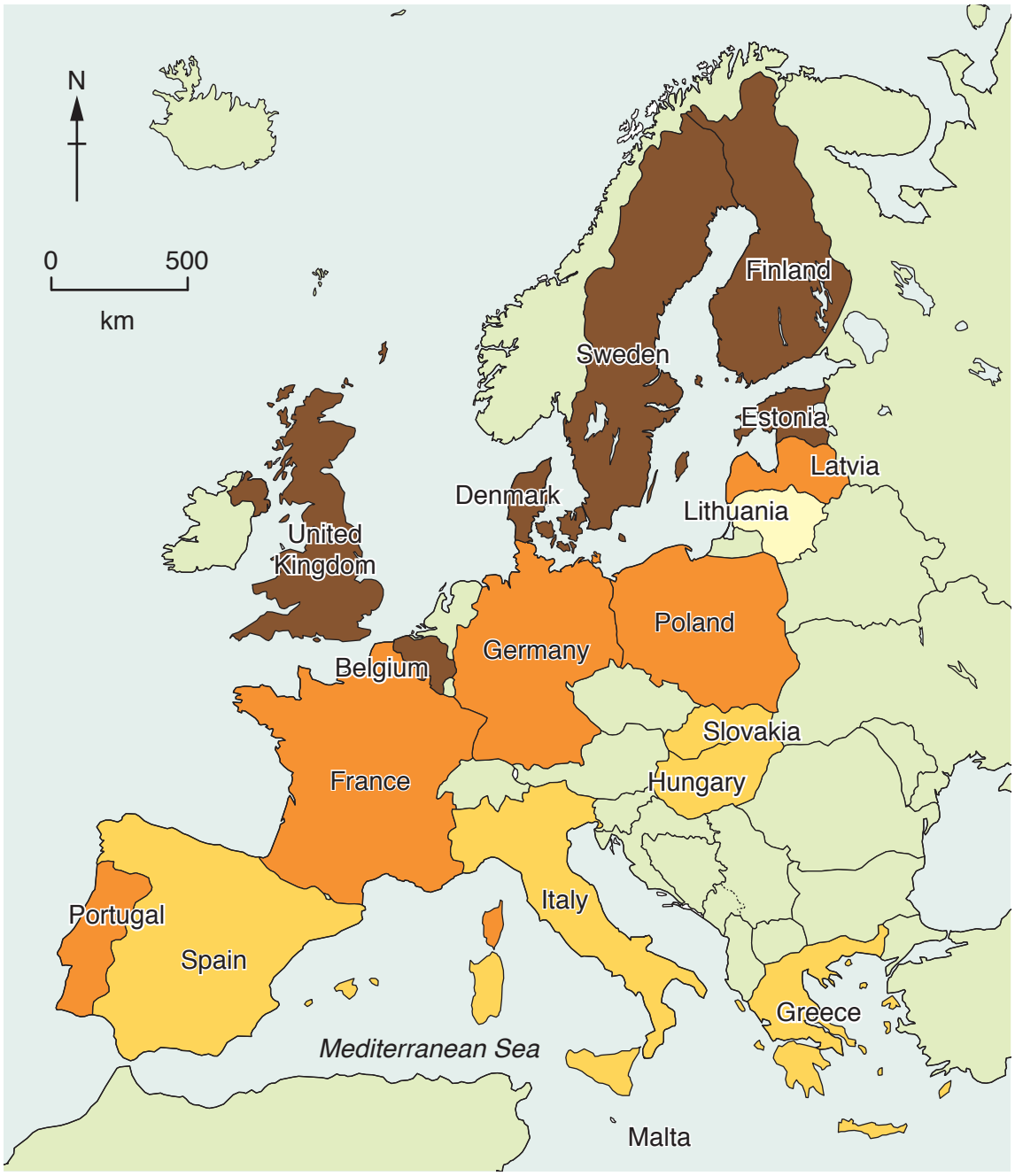

Fig. 10.1 for Question 10

Honeybee mortality for selected European countries in the winter of 2012–2013

Key

Mortality

- no data
- <5%
- 5–10%
- 10–20%
- >20%

BLANK PAGE

BLANK PAGE

© UCLES 2019

BLANK PAGE

BLANK PAGE

Permission to reproduce items where third-party owned material protected by copyright is included has been sought and cleared where possible. Every reasonable effort has been made by the publisher (UCLES) to trace copyright holders, but if any items requiring clearance have unwittingly been included, the publisher will be pleased to make amends at the earliest possible opportunity.

To avoid the issue of disclosure of answer-related information to candidates, all copyright acknowledgements are reproduced online in the Cambridge Assessment International Education Copyright Acknowledgements Booklet. This is produced for each series of examinations and is freely available to download at www.cambridgeinternational.org after the live examination series.

Cambridge Assessment International Education is part of the Cambridge Assessment Group. Cambridge Assessment is the brand name of the University of Cambridge Local Examinations Syndicate (UCLES), which itself is a department of the University of Cambridge.

© UCLES 2019