Cambridge Assessment International Education

Cambridge Pre-U

GEOGRAPHY **9768/03**

Paper 3 Geographical Issues **May/June 2023**

INSERT **2 hours 45 minutes**

2199343003-I

INFORMATION

- This insert contains all the resources referred to in the questions.
- You may annotate this insert and use the blank spaces for planning. **Do not write your answers** on the insert.

This syllabus is regulated for use in England, Wales and Northern Ireland as a Cambridge International Level 3 Pre-U Certificate.

This document has **8** pages. Any blank pages are indicated.

DC (CJ/SG) 310965/3
© UCLES 2023

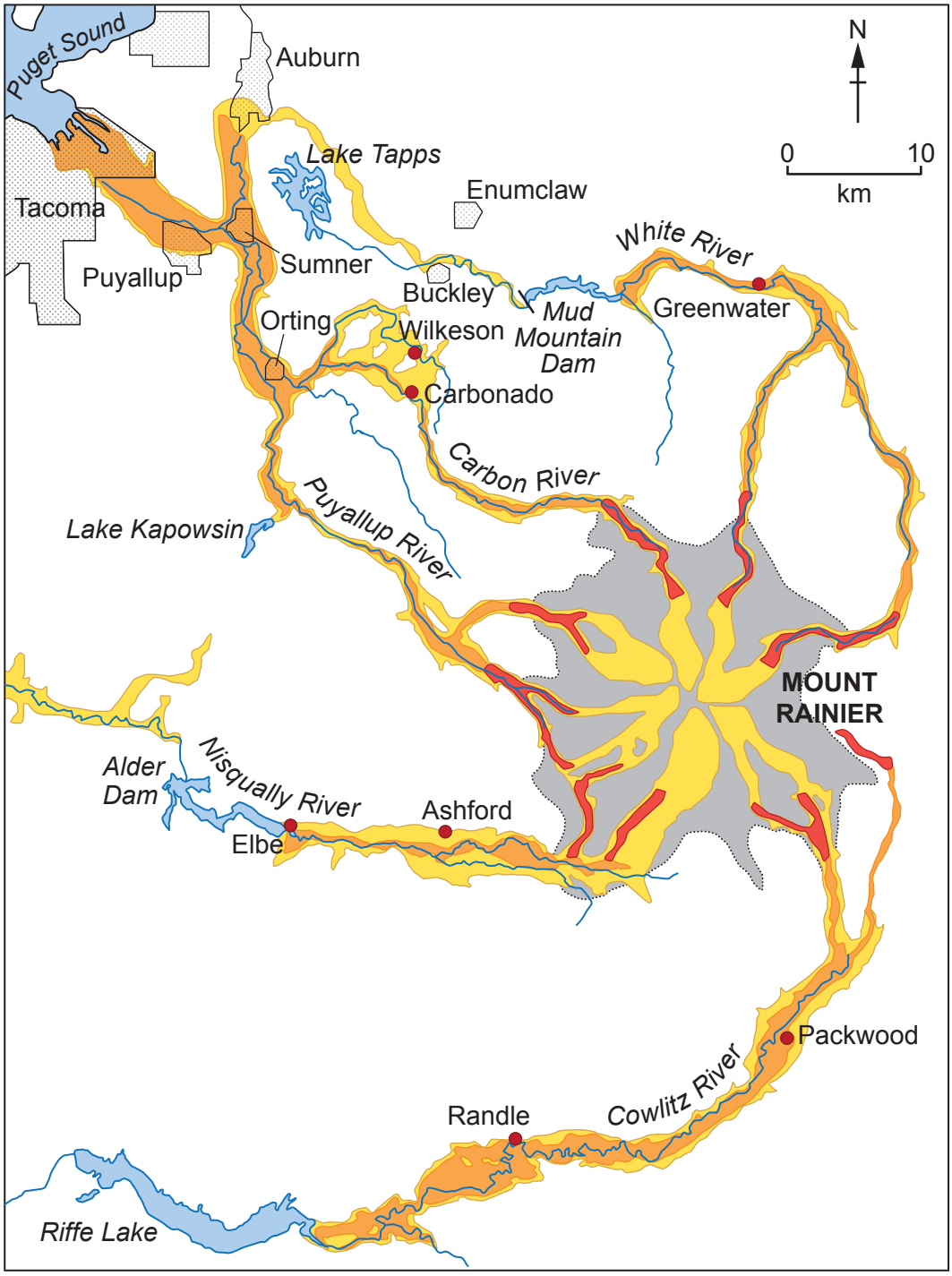

Fig. 1.1 for Question 1

The distribution and recurrence intervals of lahars from Mount Rainier volcano, Washington state, USA

Key

- small size lahars with recurrence interval <100 years
- moderate size lahars with recurrence interval 100–500 years
- large size lahars with recurrence interval 500–1000 years
- area most likely to be affected by lava flows and pyroclastic flows

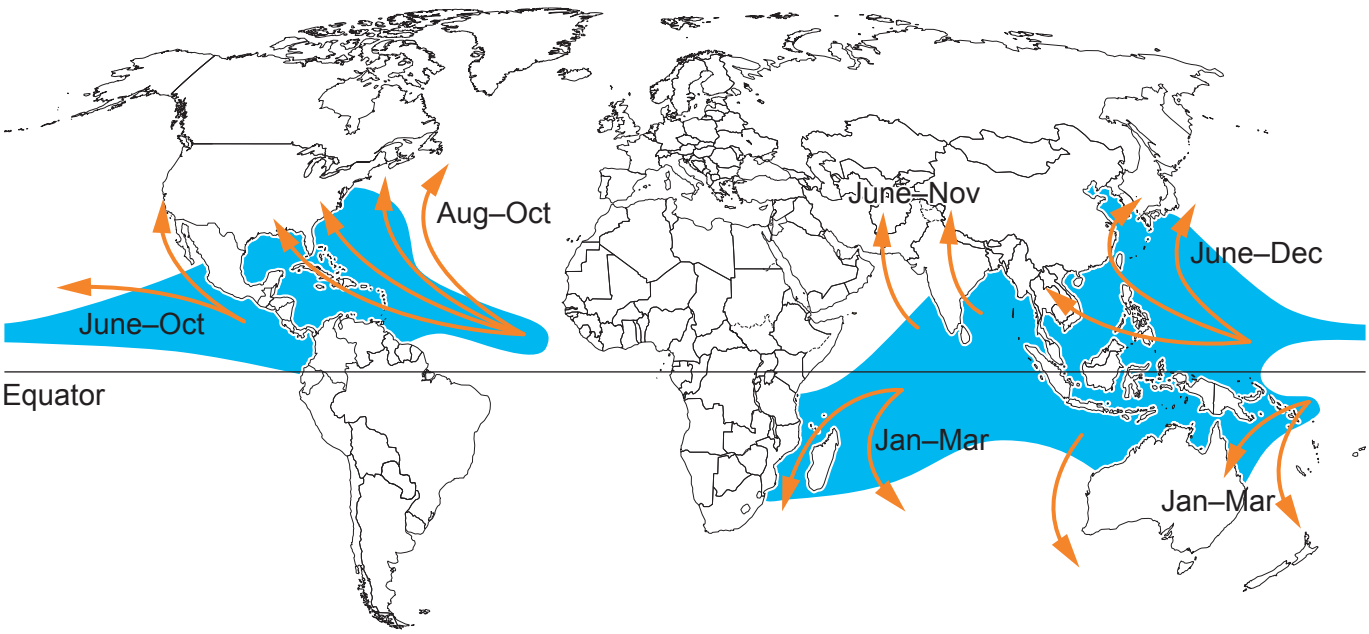

Fig. 2.1 for Question 2

The global distribution, tracks and timing of tropical cyclones

Key

areas where tropical cyclones usually develop

the tracks tropical cyclones usually follow

Fig. 3.1 for Question 3

Annual discharges of the River Don and River Derwent, England, 1960–2015

Content removed due to copyright restrictions.

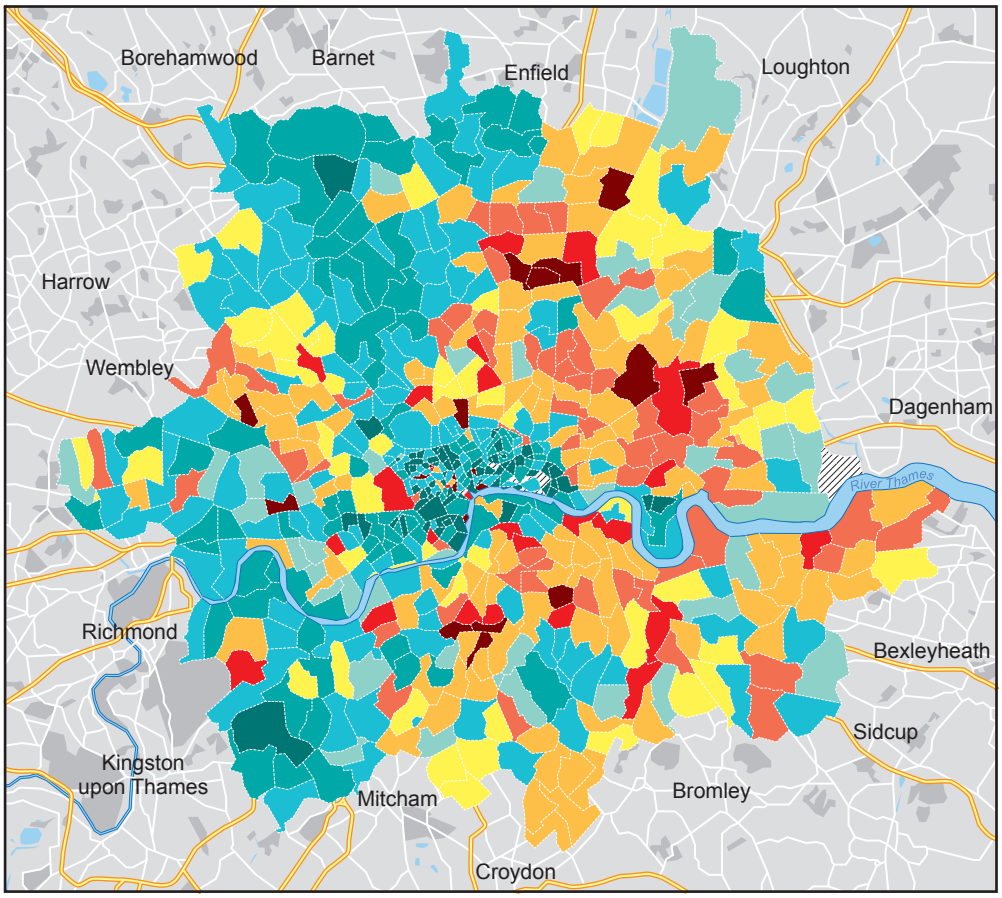

Fig. 4.1 for Question 4

Violent crime rate for the Metropolitan Police area, London, compared to the national violent crime rate, February 2018 to January 2019

Key

violent crime rate as a percentage of the national violent crime rate

- 200% and over
- 170 – 199%
- 140 – 169%
- 110 – 139%
- 100 – 109%
- 90 – 99%
- 60 – 89%
- 30 – 59%
- under 30%
- no data / crime

N

0 5 km

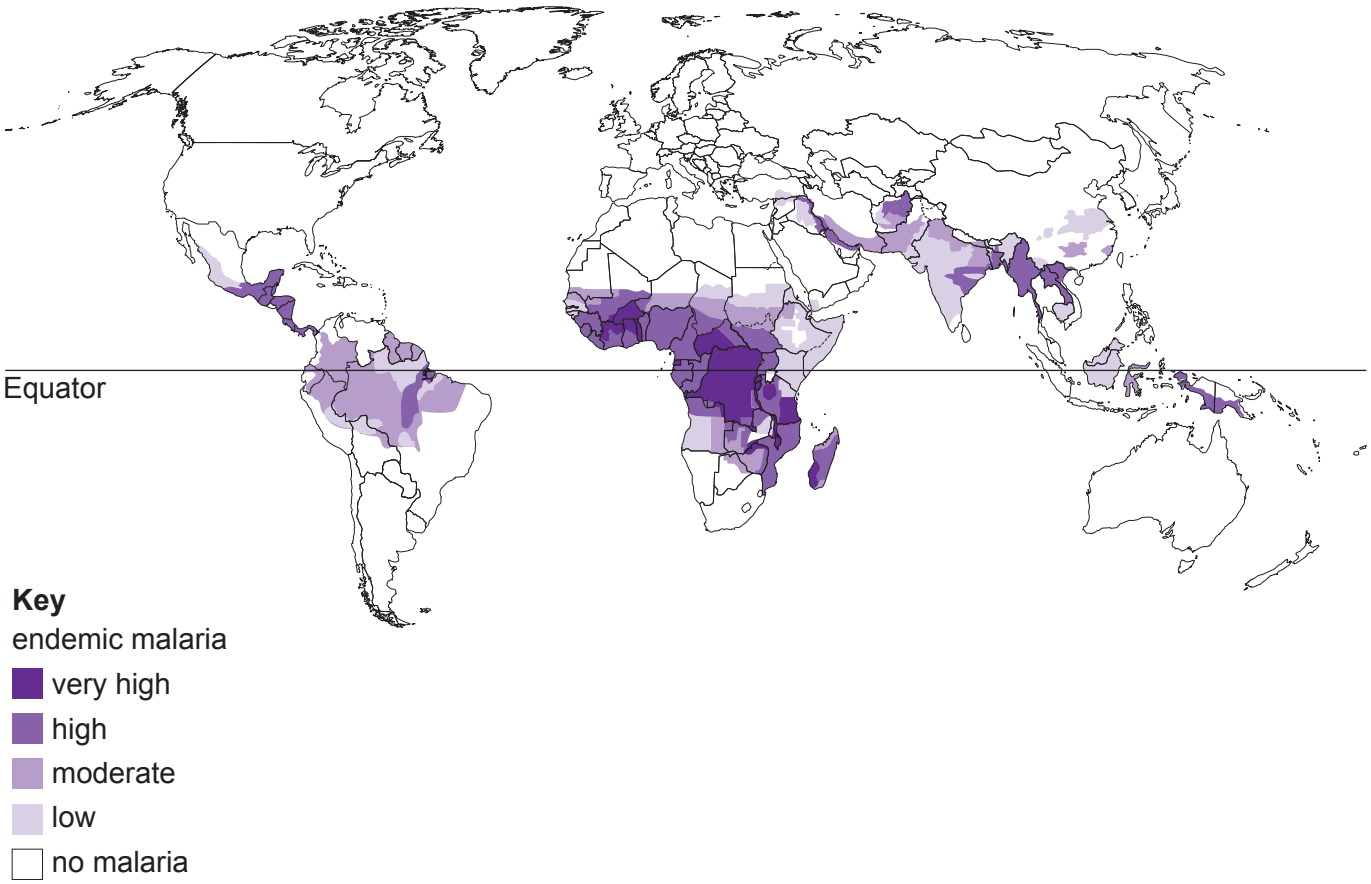

Fig. 5.1 for Question 5

Global distribution of endemic malaria

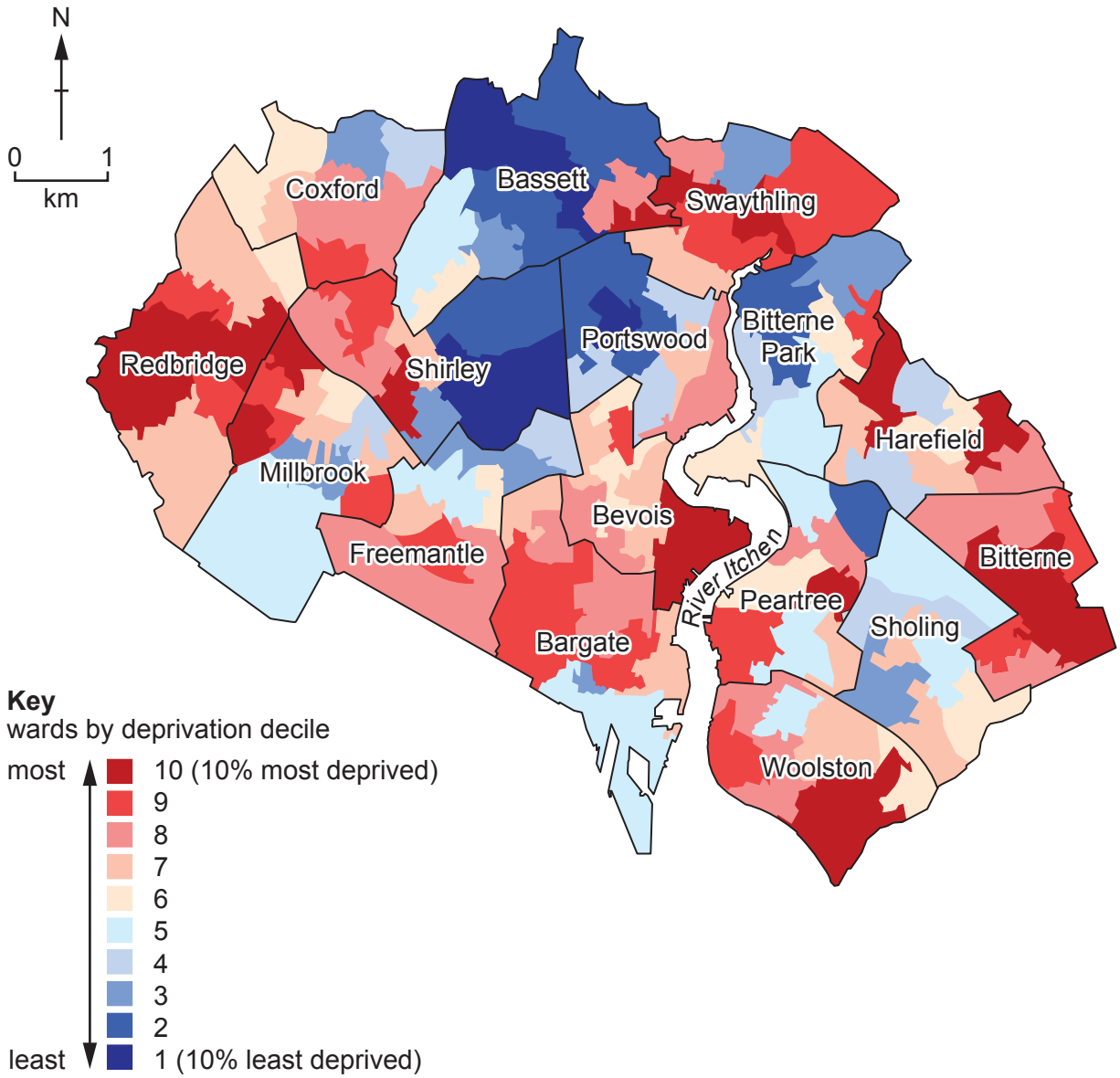

Fig. 6.1 for Question 6

Multiple deprivation in Southampton, 2015

BLANK PAGE

The boundaries and names shown, the designations used and the presentation of material on any maps contained in this question paper/insert do not imply official endorsement or acceptance by Cambridge Assessment International Education concerning the legal status of any country, territory, or area or any of its authorities, or of the delimitation of its frontiers or boundaries.

Permission to reproduce items where third-party owned material protected by copyright is included has been sought and cleared where possible. Every reasonable effort has been made by the publisher (UCLES) to trace copyright holders, but if any items requiring clearance have unwittingly been included, the publisher will be pleased to make amends at the earliest possible opportunity.

To avoid the issue of disclosure of answer-related information to candidates, all copyright acknowledgements are reproduced online in the Cambridge Assessment International Education Copyright Acknowledgements Booklet. This is produced for each series of examinations and is freely available to download at www.cambridgeinternational.org after the live examination series.

Cambridge Assessment International Education is part of Cambridge Assessment. Cambridge Assessment is the brand name of the University of Cambridge Local Examinations Syndicate (UCLES), which is a department of the University of Cambridge.

© UCLES 2023