Cambridge Assessment International Education

Cambridge Pre-U

GEOGRAPHY **9768/03**

Paper 3 Geographical Issues **For examination from 2020**

SPECIMEN INSERT **2 hours 45 minutes**

INFORMATION

- This insert contains all the resources referred to in the questions.
- You may annotate this insert and use the blank spaces for planning. **Do not write your answers** on the insert.

This specimen paper has been updated for assessments from 2020. The specimen questions and mark schemes remain the same. The layout and wording of the front covers have been updated to reflect the new Cambridge International branding and to make instructions clearer for candidates.

This syllabus is regulated for use in England, Wales and Northern Ireland as a Cambridge International Level 3 Pre-U Certificate.

This document has **8** pages. Blank pages are indicated.

© UCLES 2018

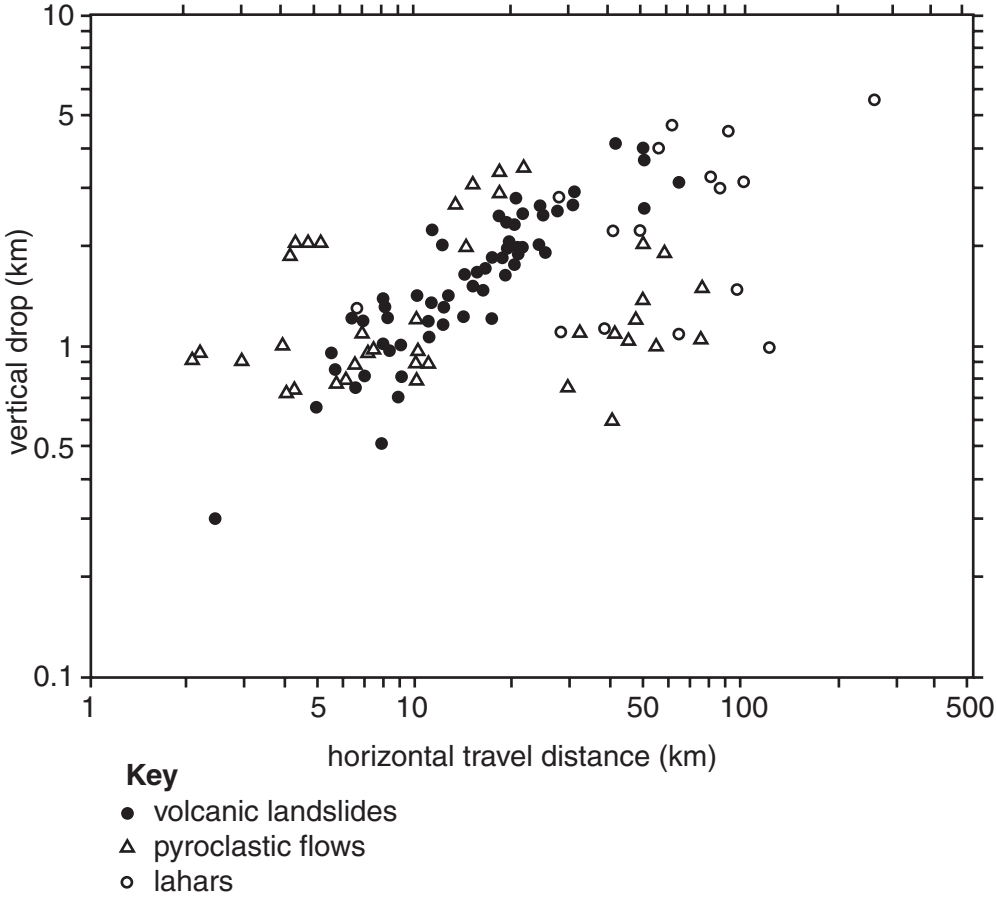

Fig. 1 for Question 1

The vertical drop and horizontal travel distance of three volcanic mass movement processes

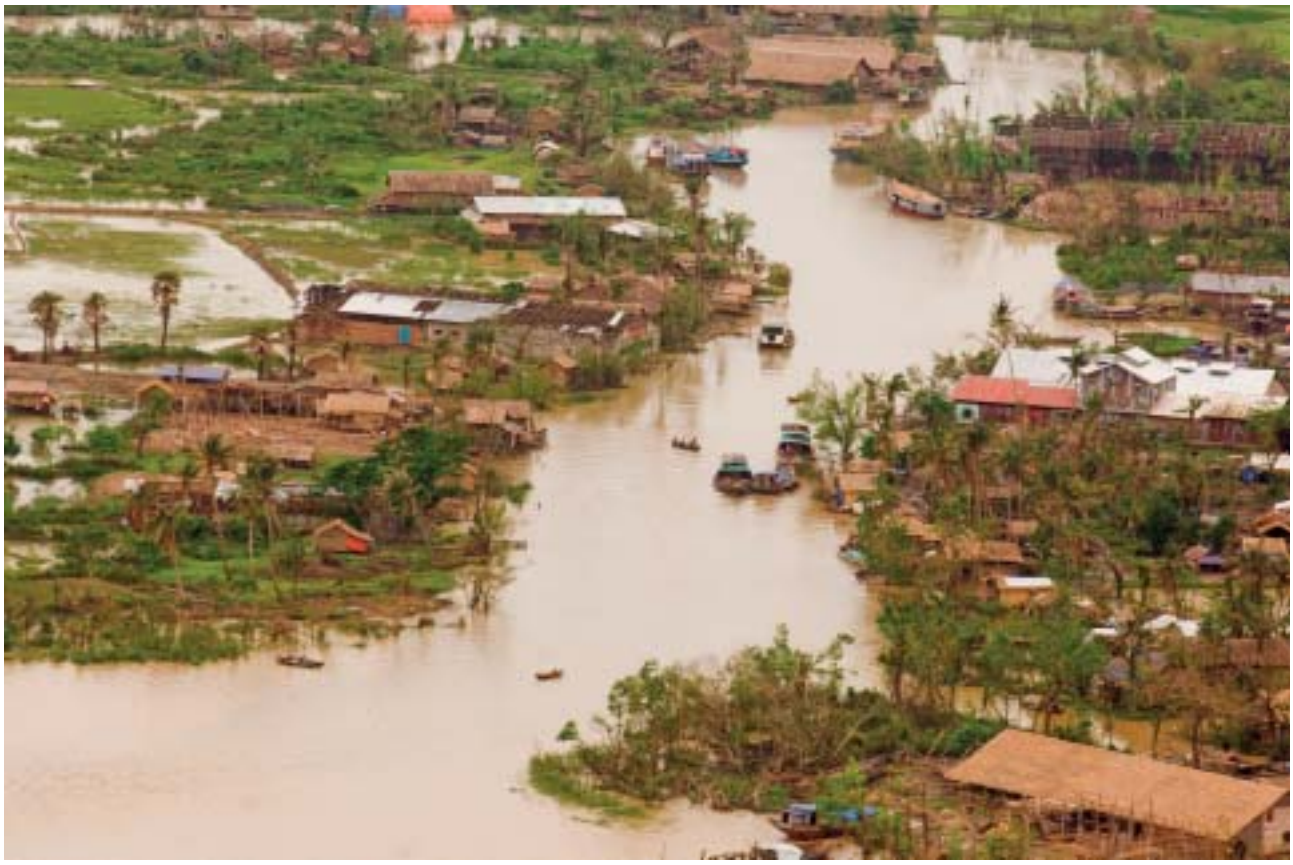

Photograph A for Question 2

Flooding in Myanmar caused by tropical storm Nargis, May 2008

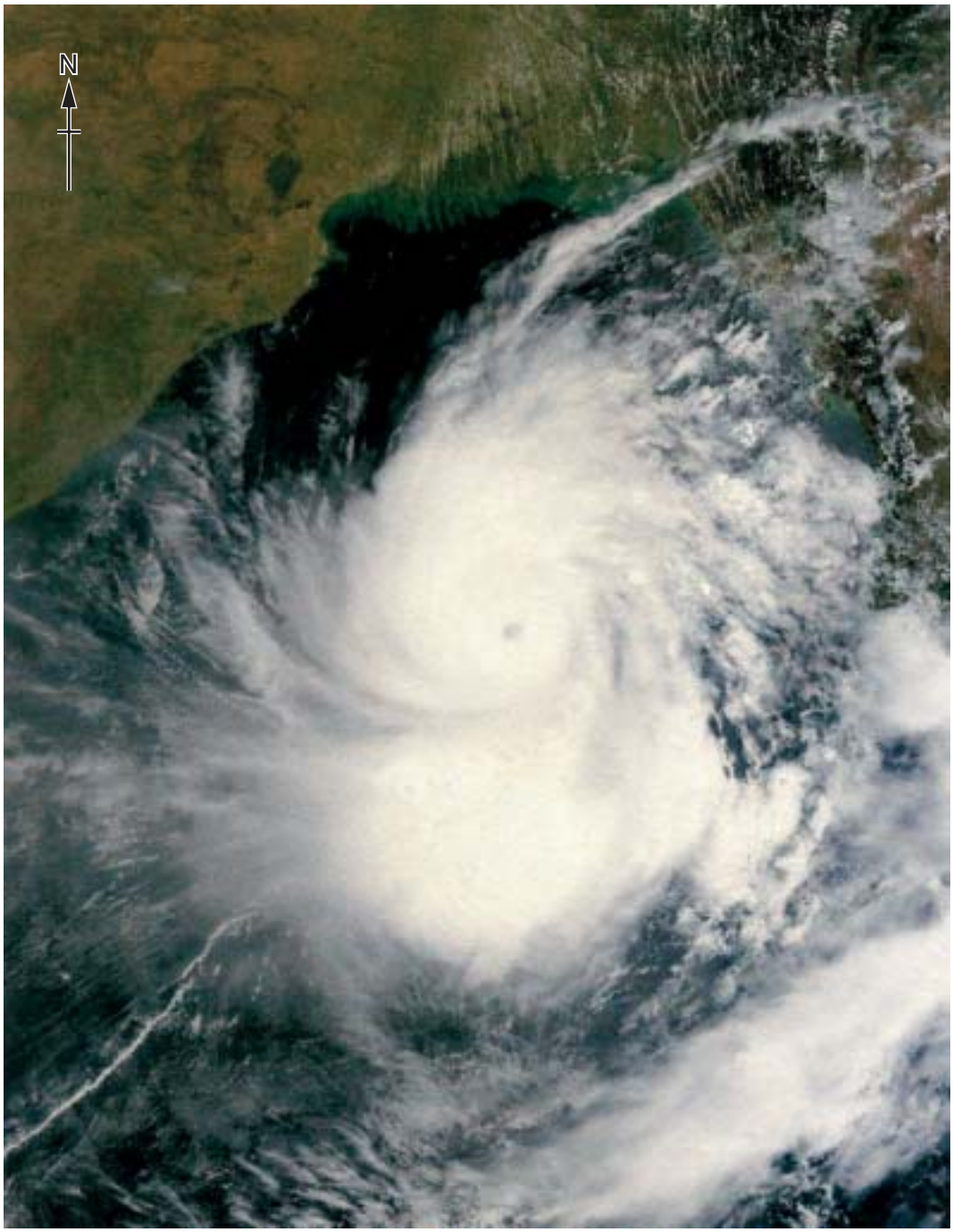

Photograph B for Question 2

Tropical storm Nargis heading towards land

0 100
km

Figs 2A and 2B for Question 3

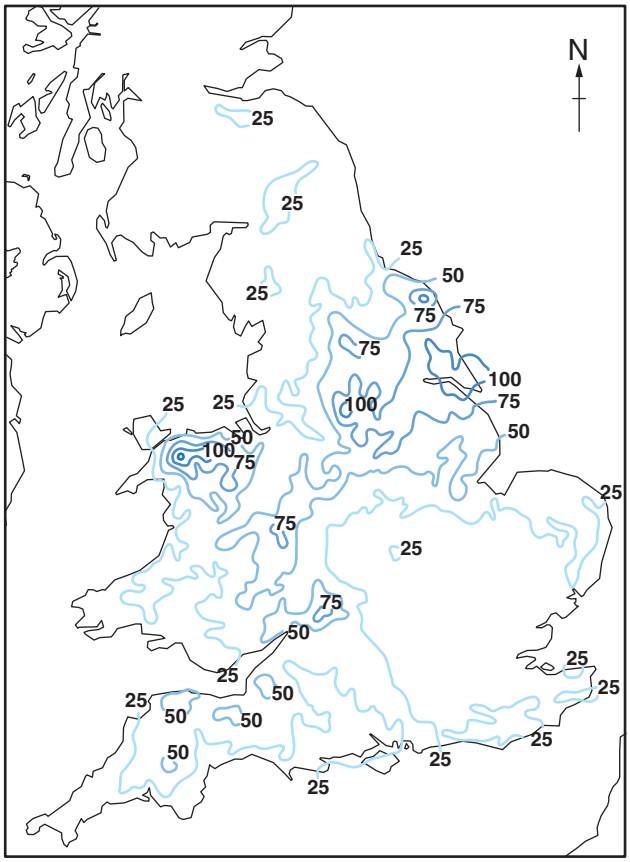

Fig. 2A

24–25 June 2007

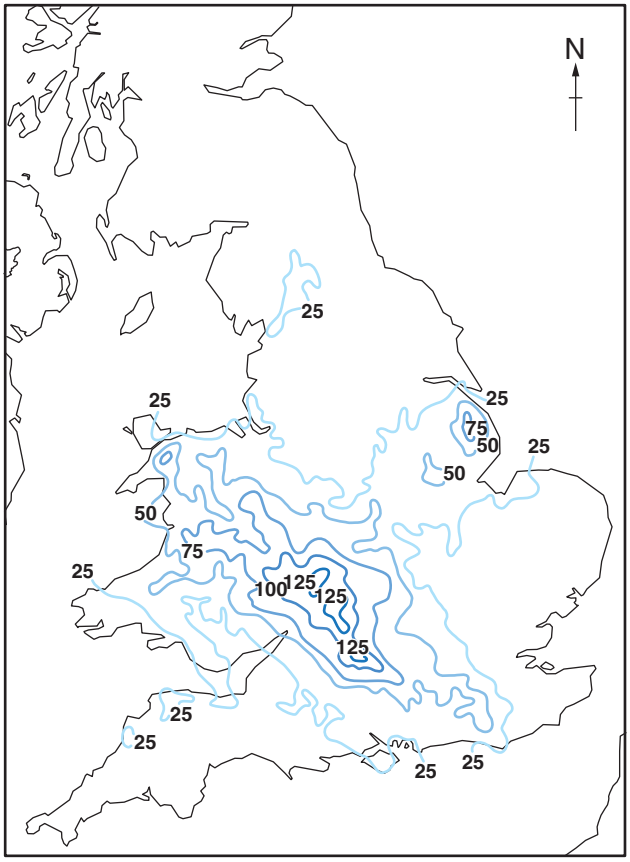

Fig. 2B

19–20 July 2007

48 hour rainfall in millimetres over England and Wales

Key

25 rainfall in millimetres

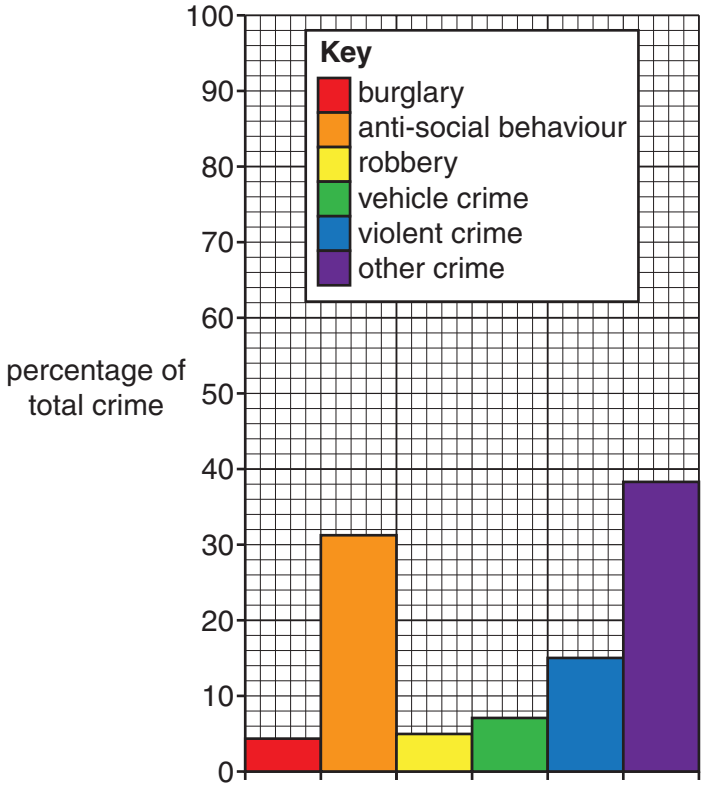

Fig. 3A for Question 4

Relative incidence of crime in an outer suburb of Birmingham, June 2011

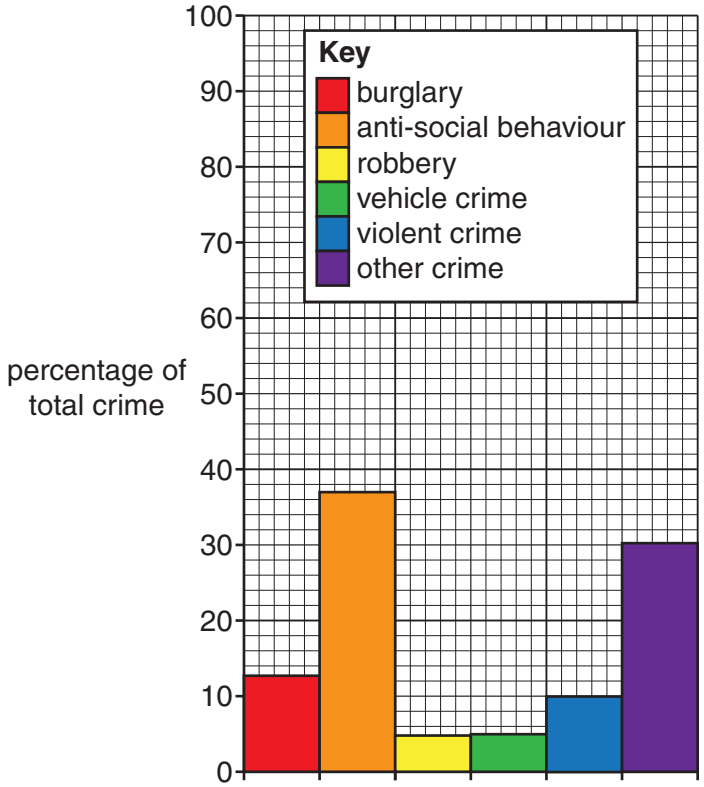

Fig. 3B for Question 4

Relative incidence of crime in the central business and entertainment centre of Birmingham, June 2011

© UCLES 2018

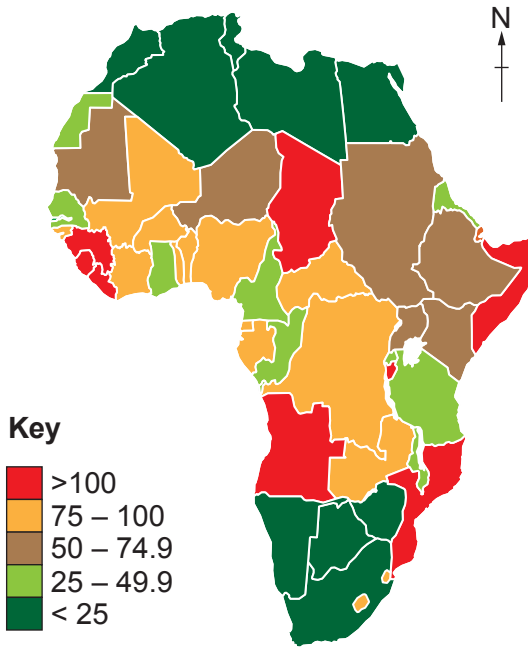

Fig. 4A for Question 5

Infant mortality rate for Africa, 2006

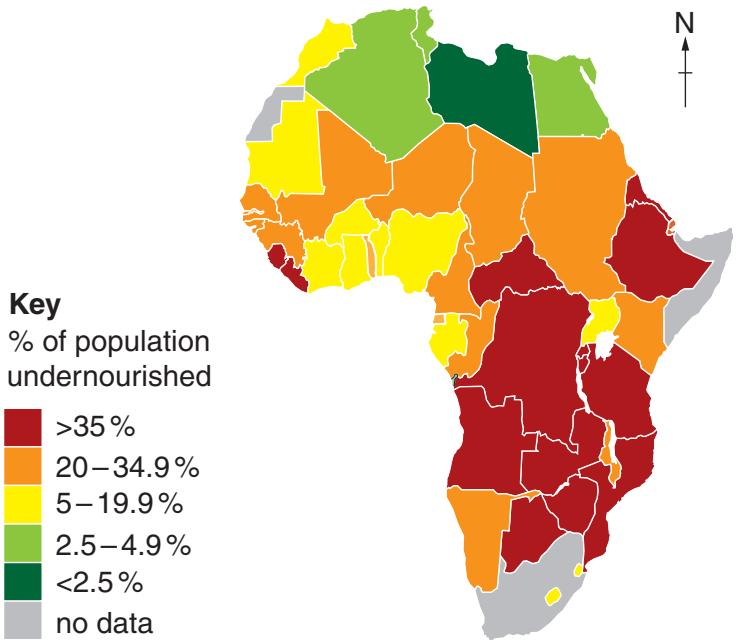

Fig. 4B for Question 5

Malnutrition rates for Africa, 2006

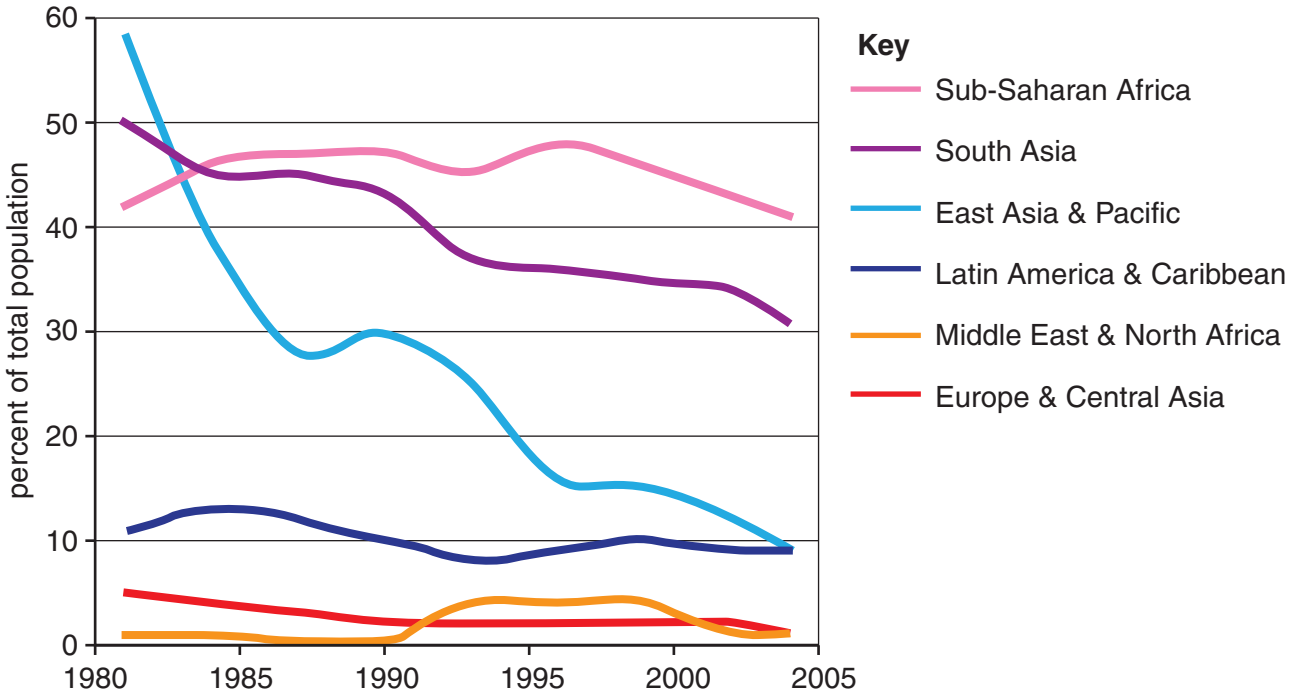

Fig. 5 for Question 6

Percentage of total population living on less than US$1.00 per day in selected regions of the world, 1981–2004

Copyright Acknowledgements:

Question 1	© A J Gerrard; *Mountain Environments: An Examination of the Physical Geography of Mountains*; The MIT Press; 1990.
Question 2 Photograph A	© Ref: BATCTX; Mark Pearson; *Junk boat travels up the Ayeyarwady Delta after Cyclone Nargis struck Myanmar between the 2nd and 3rd of May 2008*; www.alamy.com.
Question 2 Photograph B	© *Tropical Cyclone Nargis (01B) in the Bay of Bengal*; http://rapidfire.sci.gsfc.nasa.gov/gallery/?2008122-0501?Nargis.A2008122.0440.250m.jpg; 2008.
Question 3	© P Eden; *Great British Weather Disasters*; Bloomsbury Publishing; 2008.
Question 4	© http://www.police.co.uk/crime/?g=Birmingham%20B1,%20UK; 2 August 2013.
Question 5	© http://en.wikipedia.org/wiki/File:Infant_Mortality_Rate_World_map.png; 2 August 2013.
Question 5	© http://en.wikipedia.org/wiki/File:Percentage_population_undernourished_world_map.PNG; 2 August 2013.
Question 6	© http://www.wri.org/files/wri/images/page_21b.preview.png; 2 August 2012.

Permission to reproduce items where third-party owned material protected by copyright is included has been sought and cleared where possible. Every reasonable effort has been made by the publisher (UCLES) to trace copyright holders, but if any items requiring clearance have unwittingly been included, the publisher will be pleased to make amends at the earliest possible opportunity.

Cambridge Assessment International Education is part of the Cambridge Assessment Group. Cambridge Assessment is the brand name of the University of Cambridge Local Examinations Syndicate (UCLES), which itself is a department of the University of Cambridge.

© UCLES 2018